Name _____

Skating Shapes

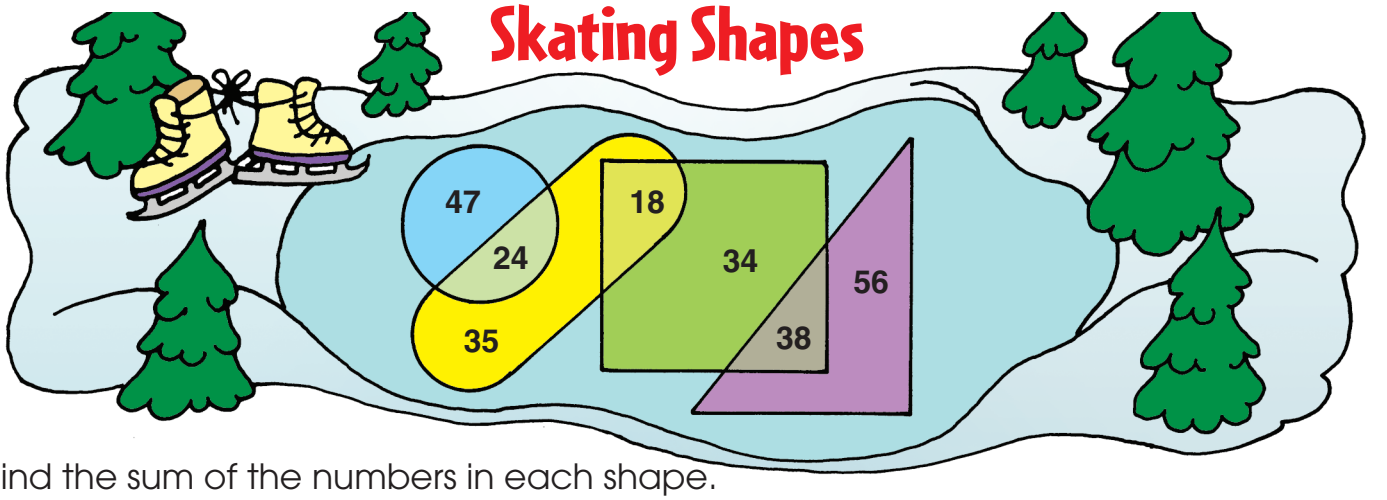

Find the sum of the numbers in each shape.

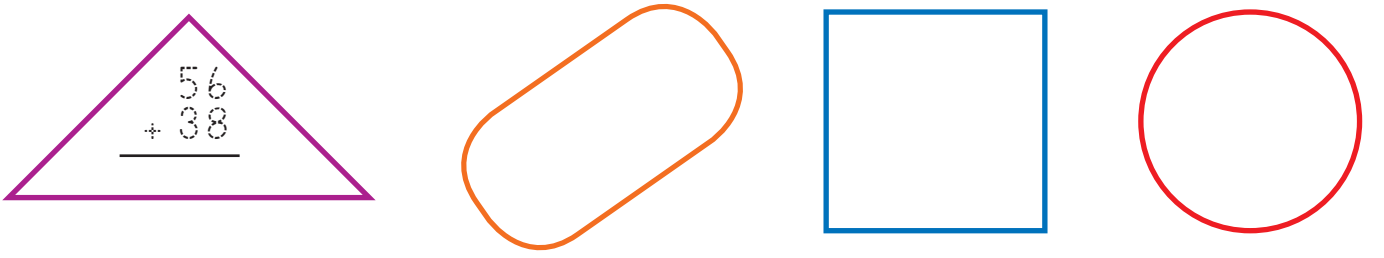

Use the sums from above to solve.

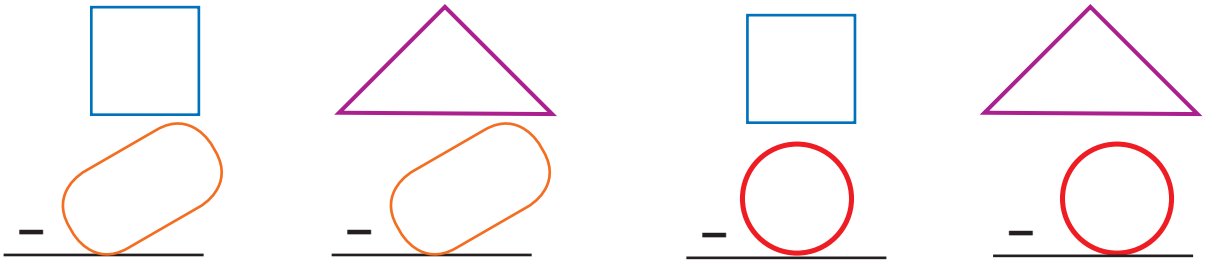

Find the difference between the greatest number in the ● and the greatest number in the ■.

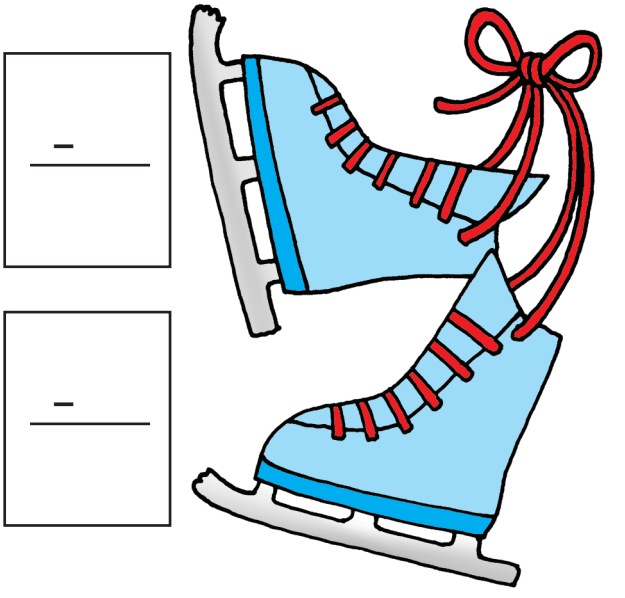

Find the difference between the greatest number in the ▲ and the smallest number in the ▬.

On a piece of paper, find the sum of all the numbers in the shapes on the skating pond.