Ocean Life

Use the math picture on page 301 to count and write the number in each box. Subtract the numbers.

1. 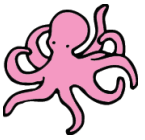 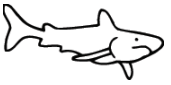 – ☐ ☐ ☐

2. 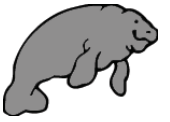 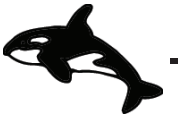 – ☐ ☐ ☐

3. 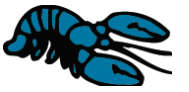 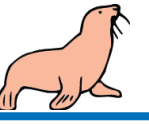 – ☐ ☐ ☐

4. 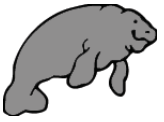 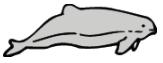 – ☐ ☐ ☐

5. 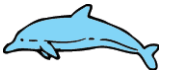 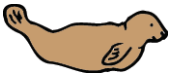 – ☐ ☐ ☐

6. 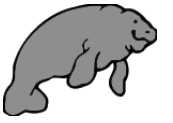 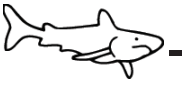 – ☐ ☐ ☐

7. 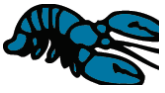 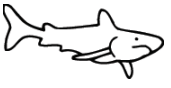 – ☐ ☐ ☐

8. 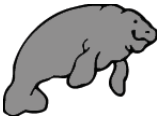 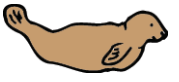 – ☐ ☐ ☐

9. 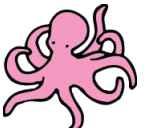 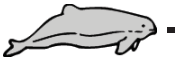 – ☐ ☐ ☐

Name _____

Subtracting from 10

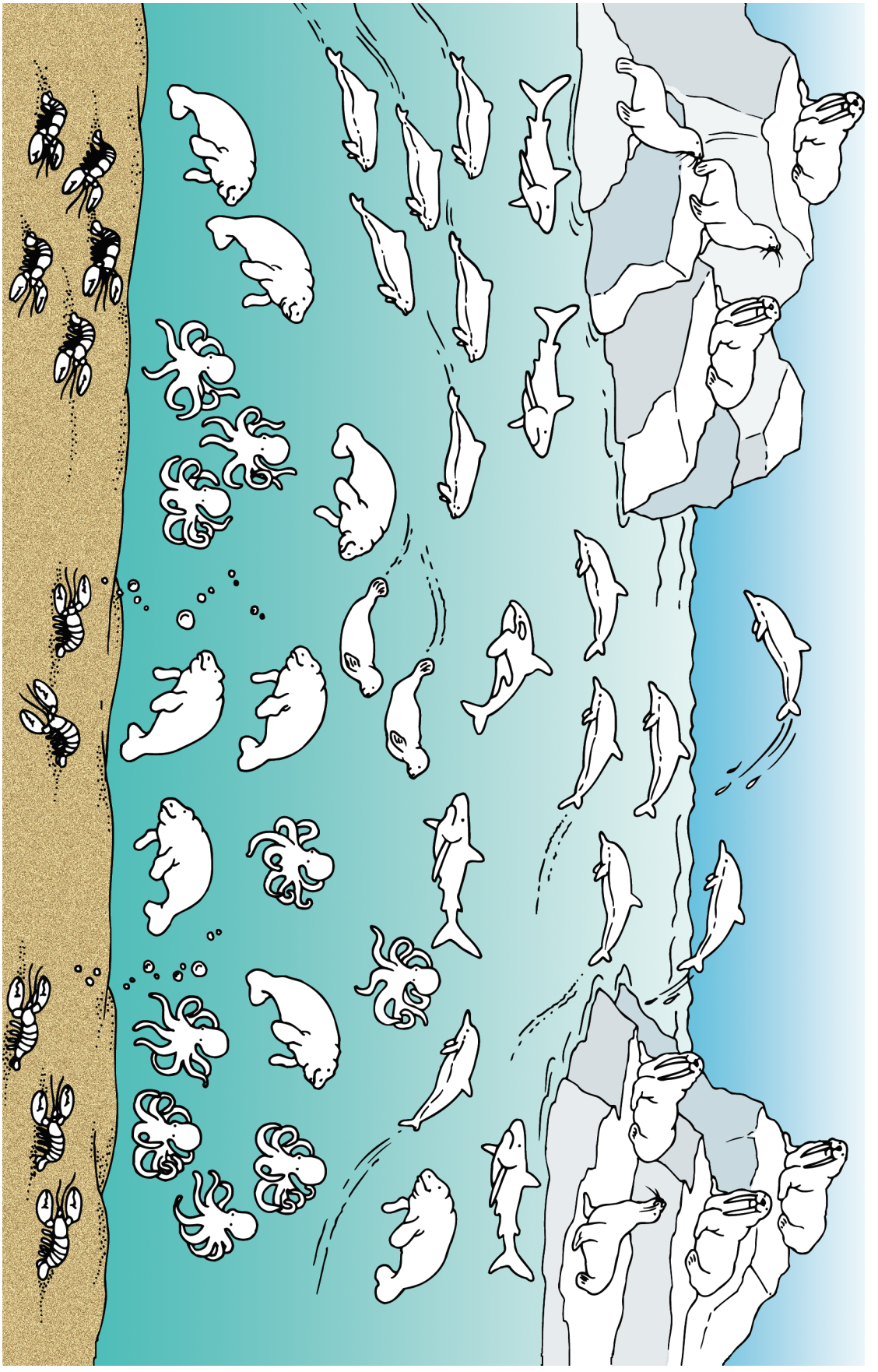

Colouring Key

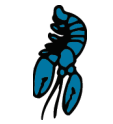
dark blue

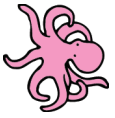
pink

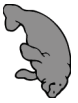
dark grey

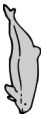
light grey

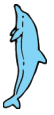
light blue

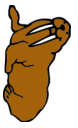
dark brown

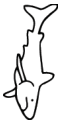
white

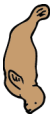
brown

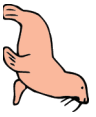
peach

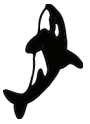
black