More and Less

Reception / P1

Explore LEARNING

Circle the group that has more balls.

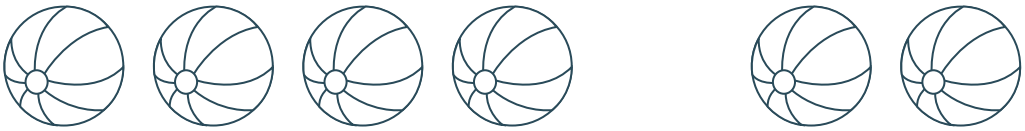

Colour in the group that has less balls.

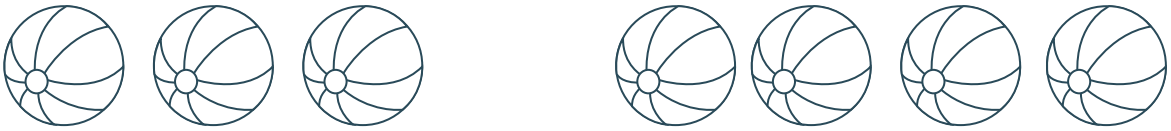

In the box below draw 3 balls. In the next box draw 1 more ball.

How many balls are there? _____

In the box below draw 5 balls. In the next box draw 1 less ball.

How many balls are there? _____

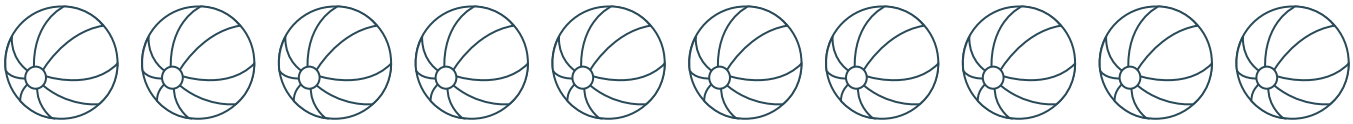

Write in the missing numbers.

1 ___ 3 ___ 5 6 ___ 8 ___ 10