Explore LEARNING

GL Test Book

Levels 4–6

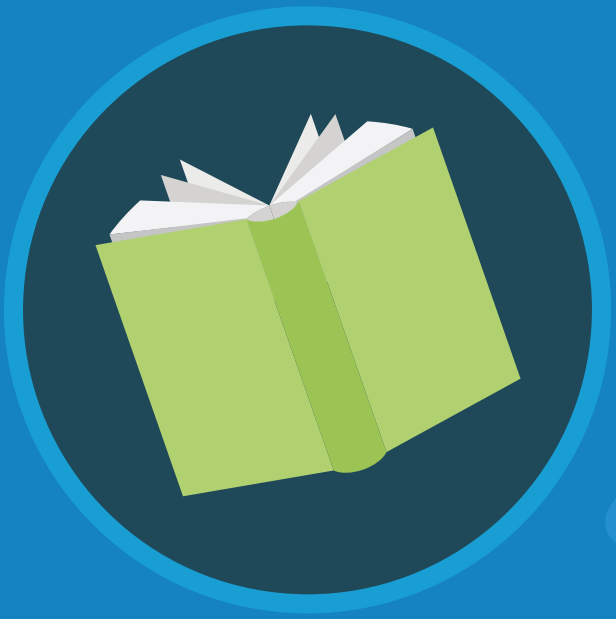

Name:

Contents Page

You will complete three interim tests throughout this course. Interim tests will be completed at home and will then be marked and reviewed with your tutor the following week.

Test	Content Covered	Page no.
Interim Test 1 Maths	Place Value, Function Machines, Factors & Multiples, Fractions, Decimals, Conversion & Measurement	5–6
Interim Test 1 English	Comprehension, Plurals, Commas, Hyphens, Parentheses & Dashes, Nouns, Verbs & Tenses	7–10
Interim Test 1 VR	Move a Letter, Missing Word, Opposite Meaning, Word Connection, Number Series, Reading for Information	11–14
Interim Test 1 NVR	Series, Odd One Out, Similarities, Codes, Analogies, Matrices	15–21
Interim Test 1 Answer Sheets		23–26
Interim Test 2 Maths	Percentages, Number Squares, Interpreting Data, Mean, Median, Mode & Range, Problem Solving, Perimeter & Area	28–30
Interim Test 2 English	Comprehension, Tricky Spellings, Colons, Semicolons & Apostrophes, Homophones	31–34
Interim Test 2 VR	Letter Connections, Compound Words, Coded Maths, Insert a Letter, Closest Meaning, Rhyming Synonyms	35–38
Interim Test 2 NVR	Odd-Shaped Matrices, Hidden Shapes, Merge Shapes, 2D Composite Shapes, 3D Plan Views, 3D Cube to Net	39–44
Interim Test 2 Answer Sheets		46–49
Interim Test 3 Maths	Volume & Capacity, Ratio, Probability, Special Numbers, Sequences, 2D Shapes, Symmetry, 3D Shapes, Transformations, Equations & Algebra	51–53
Interim Test 3 English	Comprehension, Silent Letters, Similes, Metaphors & Personification, Subject & Object, Sentences, Phrases & Clauses, Adverbs, Adverbials & Modal Verbs, Pronouns, Prepositions & Conjunctions	54–58
Interim Test 3 VR	Word Rules, Hidden Word, Make a Word, Complete the Sum, Number Logic, Same Meaning, Jumbled Sentences, Anagrams, Letter Series, Related Words, Word Letter Codes, Word Number Codes	59–61
Interim Test 3 NVR	Folded Paper, Identical Shapes, Corresponding Shapes, Triangle Series, Triangle Matrices	62–66
Interim Test 3 Answer Sheets		68–71
Maths Mock Paper A		73–84
English Mock Paper A		86–100
VR Mock Paper A		102–117
NVR Mock Paper A		119–145
Maths Mock Paper B		147–158
English Mock Paper B		159–175
VR Mock Paper B		176–191
NVR Mock Paper B		192–215

Information for Interim Tests

Interim papers have been scheduled in to the year-long 11Plus / Entrance Exam course planner and should be completed only when they appear in the course planner.

Each interim test is broken down into maths, English, verbal reasoning and non-verbal reasoning papers. Each paper includes a sample of questions from the topics taught in previous weeks.

ALL TESTS WILL BE COMPLETED AT HOME. Please make sure you bring your book to your lesson the week after a test has been completed, for marking and review.

Your tutor will inform you when a test should be completed.

Which tests should I complete?

Your tutor will direct you to **complete the relevant sections** depending on the course planner you are following and the exam you are preparing for.

Some children will complete all sections of each interim test if they cover maths, English, verbal-reasoning and non-verbal reasoning in their 'course planner sessions'. If one or more of these subjects has been omitted from your course planner, then you will not be required to complete the interim tests associated with these topics.

Just like in any exam, you may be faced with questions that you have not yet been taught. Have a good go at these questions and use the **'topic practice'** area of Compass for **further practice** if needed.

Exam 'Top Tips'

- **Listen carefully** – to any explanations or instructions you are given.
- **Work accurately** – you may have optional answers, so choose the most reasonable answer if you don't know for sure.
- **Move on if stuck** – if you are stuck on a question, move on. Remember, you need to complete enough questions to score well.
- **Read questions carefully** – including instructions on how to answer questions.
- **Work speedily** – often the biggest challenge in the exam is completing enough questions to gain top marks.
- **Don't stop!** – use all the time you are given. If you finish before the time is up, use this time to check your answers are accurate.

 © Explore Learning GL Levels 4-6 Test Book

Information for Interim Tests

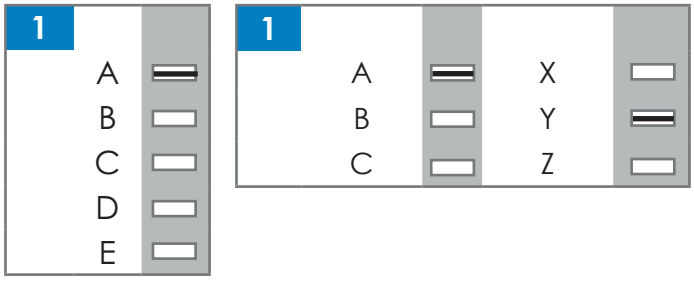

At the end of each set of interim tests there will be a perforated answer sheet per subject to mark the correct answer. These pages can be torn out and placed alongside the test paper to mark answers as children are working. Boxes should be marked with a **thin horizontal line**, as shown in the example below. When **two answers are required** for a question, mark an answer from each column of the box with a thin horizontal line.

The 11+ test will be marked by a computer, but it is important to learn how to use the answer boxes correctly in preparation for the exam. **Mistakes should be rubbed out** carefully, not crossed out, since in the real test this would not be recorded properly by a computer.

Marking and Feedback

Once you have completed an 'interim test' you will mark it alongside your tutor. Add your score next to each test on the score sheet on Page 4.

Reflecting helps you to develop your skills and review their effectiveness. To be self-aware is to be able to realistically assess your strengths, areas for development and set goals, while maintaining a positive mindset. You will get some time after each test for self-reflection and an opportunity to use Compass to work on any tricky topics from the test.

There is dedicated time within each course planner to mark and review each test. **If you would like access to the answers for each of the tests within this book, please scan the QR code below.**

Results Page

After completing and marking each interim test or mock paper, record your score in the table below.

Test	Content Covered	Score
Interim Test 1 Maths	Place Value, Function Machines, Factors & Multiples, Fractions, Decimals, Conversion & Measurement	
Interim Test 1 English	Comprehension, Plurals, Commas, Hyphens, Parentheses & Dashes, Nouns, Verbs & Tenses	
Interim Test 1 VR	Move a Letter, Missing Word, Opposite Meaning, Word Connection, Number Series, Reading for Information	
Interim Test 1 NVR	Series, Odd One Out, Similarities, Codes, Analogies, Matrices	
Interim Test 2 Maths	Percentages, Number Squares, Interpreting Data, Mean, Median, Mode & Range, Problem Solving, Perimeter & Area	
Interim Test 2 English	Comprehension, Tricky Spellings, Colons, Semicolons & Apostrophes, Homophones	
Interim Test 2 VR	Letter Connections, Compound Words, Coded Maths, Insert a Letter, Closest Meaning, Rhyming Synonyms	
Interim Test 2 NVR	Odd-Shaped Matrices, Hidden Shapes, Merge Shapes, 2D Composite Shapes, 3D Plan Views, 3D Cube to Net	
Interim Test 3 Maths	Volume & Capacity, Ratio, Probability, Special Numbers, Sequences, 2D Shapes, Symmetry, 3D Shapes, Transformations, Equations & Algebra	
Interim Test 3 English	Comprehension, Silent Letters, Similes, Metaphors & Personification, Subject & Object, Sentences, Phrases & Clauses, Adverbs, Adverbials & Modal Verbs, Pronouns, Prepositions & Conjunctions	
Interim Test 3 VR	Word Rules, Hidden Word, Make a Word, Complete the Sum, Number Logic, Same Meaning, Jumbled Sentences, Anagrams, Letter Series, Related Words, Word Letter Codes, Word Number Codes	
Interim Test 3 NVR	Folded Paper, Identical Shapes, Corresponding Shapes, Triangle Series, Triangle Matrices	
Maths Mock Paper A		
English Mock Paper A		
VR Mock Paper A		
NVR Mock Paper A		
Maths Mock Paper B		
English Mock Paper B		
VR Mock Paper B		
NVR Mock Paper B		

 © Explore Learning GL Levels 4-6 Test Book

INTERIM TEST 1 – MATHS

- Interim Test 1 – Maths includes 15 questions.
- You have **15 minutes** to complete this test.
- Answers should be marked on the answer sheet provided on Page 23, not on the test paper.

1. What is the numeral for twenty-two thousand, six hundred and fifty-four?

A. 22,064 B. 2,654 C. 22,654 D. 226,054 E. 22,645

2. What is the value of 8 in 78,321?

A. 8,000 B. 8 C. 80 D. 80,000 E. 18

3.

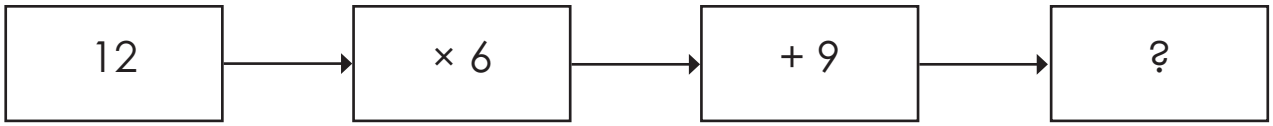

Complete the function machine below.

A. 72 B. 87 C. 63 D. 81 E. 83

4.

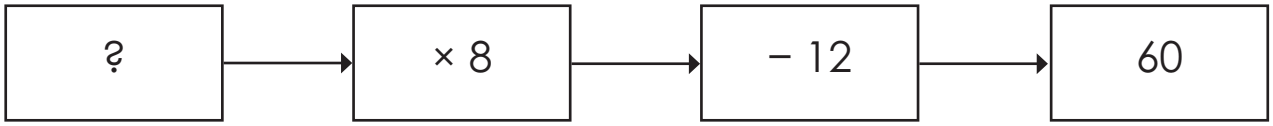

Complete the function machine below.

A. 6 B. 9 C. 7 D. 8 E. 5

5. Here is a list of factors of 24: 1, 2, 4, 6, 8, 12, 24.
Which factor is missing?

A. 5 B. 7 C. 13 D. 11 E. 3

6. What is the lowest common multiple of 6 and 9?

A. 18 B. 3 C. 12 D. 27 E. 21

7. What is the highest common factor of 12 and 18?

A. 3 B. 2 C. 9 D. 6 E. 4

8. Which fraction shows $\frac{28}{84}$ in its simplest form?

A. $\frac{4}{12}$ B. $\frac{7}{28}$ C. $\frac{14}{42}$ D. $\frac{12}{4}$ E. $\frac{1}{3}$

9. Which shows $\frac{31}{7}$ as a mixed number?

A. $4\frac{2}{7}$ B. $3\frac{6}{7}$ C. $4\frac{3}{7}$ D. $5\frac{1}{7}$ E. $3\frac{5}{7}$

10. A pair of trainers costs £56. A special offer means you can buy a second pair of trainers for $\frac{3}{7}$ of the original cost. How much does the second pair of trainers cost?

A. £48 B. £32 C. £24 D. £40 E. £16

11. Which decimal has the lowest value?

A. 0.378 B. 3.078 C. 0.873 D. 0.078 E. 0.387

12. 2.31 × 7 =

A. 1.617 B. 161.7 C. 16.71 D. 1.17 E. 16.17

13. I have two bags of sweets. One bag weighs 63.28g and the other bag weighs 52.65g. What is the difference in weight of the two bags of sweets?

A. 10.63g B. 10.36g C. 10.58g D. 10.65g E. 10.71g

14. Convert 2,549 grams into kilograms.

A. 254.9kg B. 2.549kg C. 2.459kg D. 25.49kg E. 0.2549kg

15. Alex ran 890cm. How far did they run in metres?

A. 89m B. 0.89m C. 8.9m D. 8,900m E. 1.89m

END OF INTERIM PAPER 1 MATHS

 © Explore Learning GL Levels 4-6 Test Book

INTERIM TEST 1 – ENGLISH

- Interim Test 1 – English test includes 15 questions.
- You have **15 minutes** to complete this test.
- Answers should be marked on the answer sheet provided on Page 24, not on the test paper.

Read the extract then answer the questions that follow.

The Old Gentleman

Here in the deep silence of the sleeping country the only things that went by were the trains. They seemed to be all that was left to link the children to the old life that had once been theirs.

Straight down the hill in front of Three Chimneys the daily passage of their six feet began to mark a path across the crisp, short turf. They began to know the hours when certain trains passed, and they gave names to them. The 9.15 up was called the Green Dragon. The 10.7 down was the Worm of Wantley. The midnight town express, whose shrieking rush they sometimes woke from their dreams to hear, was the Fearsome Fly-by-night. Peter got up once, in chill starshine, and, peeping at it through his curtains, named it on the spot.

It was by the Green Dragon that the old gentleman travelled. He was a very nice looking old gentleman, and he looked as if he were nice, too, which is not at all the same thing. He had a fresh-coloured, clean-shaven face and white hair, and he wore rather oddshaped collars and a top-hat that wasn't exactly the same kind as other people's. Of course the children didn't see all this at first. In fact the first thing they noticed about the old gentleman was his hand.

It was one morning as they sat on the fence waiting for the Green Dragon, which was three and a quarter minutes late by Peter's Waterbury watch that had been given him on his last birthday.

"The Green Dragon's going where Father is," said Phyllis; "if it were a really real dragon, we could stop it and ask it to take our love to Father."
"Dragons don't carry people's love," said Peter; "they'd be above it."
"Yes, they do, if you tame them thoroughly first. They fetch and carry like pet spaniels," said Phyllis, "and feed out of your hand. I wonder why Father never writes to us."

"Mother says he's been too busy," said Bobbie; "but he'll write soon, she says." "I say," Phyllis suggested, "let's all wave to the Green Dragon as it goes by. If it's a magic dragon, it'll understand and take our love to Father. And if it isn't, three waves aren't much. We shall never miss them."

So when the Green Dragon tore shrieking out of the mouth of its dark lair, which was the tunnel, all three children stood on the railing and waved their pocket-handkerchiefs without stopping to think whether they were clean handkerchiefs or the reverse. They were, as a matter of fact, very much the reverse.

And out of a first-class carriage a hand waved back. A quite clean hand. It held a newspaper. It was the old gentleman's hand.

The Railway Children by Edith Nesbit

1. What does the author suggest is the only link left to the children's old life?

A countryside

B trains

C the old gentleman

D Three Chimneys

E Green Dragon

2. What is the main subject of the second paragraph?

A It is about the arrival and departure times of the trains.

B It is about the noise of the trains passing.

C It is about the names the children gave the trains.

D It is about the number of trains that visit the station.

E It is about trains they had travelled on.

3. Where did the children stand to watch the trains arrive and leave the station?

A At the top of the hill.

B On the platform next to the waiting room.

C From a window.

D At the bottom of the hill in front of Three Chimneys.

E On the fence at the side of the railway tracks.

4. What was the first thing the children noticed about the old gentleman in the third paragraph? (Line 13)

A His hand.

B He travelled on the Green Dragon.

C He looked as if he were nice.

D He had a clean-shaven face and white hair.

E He wore odd-shaped collars and a top hat.

 © Explore Learning GL Levels 4-6 Test Book

5. 'It was one morning as they sat on the fence' (Line 14).

In the sentence above, which word is the verb?

A was

B one

C morning

D sat

E fence

6. Why do the children seem most interested in the Green Dragon?

A It makes a fantastic noise as it leaves the tunnel.

B It is the train that the old gentleman travels on.

C It travels to where their father is.

D The passengers wave to them as it leaves the station.

E It has magical powers.

7. Which word is closest in meaning to 'reverse' in line 27?

A Go backward

B Opposite

C Upturn

D Change

E Alter

Plurals

In the questions below, choose the correct plural for the word in brackets.

8. The friends visited six _____ **(country)** as they travelled through Europe.

A. countrys B. countres C. countryes D. countries E. country

9. The _____ **(child)** explored the museum on their school trip.

A. childron B. childs C. childes D. child E. children

10. The long-dormant _____ **(volcano)** have recently shown signs of erupting.

A. volcano B. volcanoes C. volcanos D. volcanes E. volcanoies

Punctuation: Commas, Hyphens, Parentheses & Dashes

In the questions below, look for a punctuation mistake in the sentence. Select the group of words with the mistake. If there is no mistake, mark N. Mark your answer on the answer sheet.

11. Thomas (the man who worked at the station hadn't seen the missing ticket.

A	B	C	D	N

12. Quick – we must set off for the airport immediately.

A	B	C	D	N

13. Mum asked us to buy eggs, milk, bread tomatoes and chicken.

A	B	C	D	N

Grammar: Nouns, Verbs, Tenses

In the questions below, choose the most appropriate word to complete the passage. Mark your answer on the answer sheet.

14. The Sydney Opera House is a world-renowned building found in Sydney, Australia. It is a place where famous shows and concerts take place. It is _____ on Bennelong Point directly next to the harbour, so it boasts fantastic views.

A. location B. locater C. locate D. located E. locates

15. Maggie Aderin-Pocock is a British space scientist and science _____. Her acclaimed work has ranged from making novel, bespoke, scientific instruments including hand-held land mine detectors and optical sub-systems for spacecraft, to co-hosting the BBC mainstay astronomy programme, The Sky at Night.

A. educator B. teaches C. education D. teach E. educations

END OF INTERIM PAPER 1 ENGLISH

 © Explore Learning GL Levels 4-6 Test Book

INTERIM TEST 1 – VR

- Interim Test 1 – VR test includes 20 questions.
- You have **10 minutes** to complete this test.
- Answers should be marked on the answer sheet provided on Page 25, not on the test paper.

In the questions below, move **one** letter from the word on the left to the word on the right, to create **two** new words. The letters **must not** be rearranged. Both new words must make sense. Choose the letter that moves.

1. pound moth

A. p B. o C. u D. n E. d

2. thrust sift

A. t B. r C. s D. h E. u

3. beaker state

A. b B. e C. a D. k E. r

4. shimmer tanks

A. s B. m C. i D. e E. h

In the sentence below, one word in capitals has had **three consecutive letters taken out**. These three letters on their own make **one correctly spelt word**, without changing the order. Choose the three-letter word from the options below.

5. Chicken, milk and cheese are all foods that are high in **PEIN**.

A. rat B. pat C. rot D. lap E. rip

6. The shop gives discount if you buy **MULLE** copies.

A. tip B. eat C. tap D. cap E. map

7. We were **SKING** to the teacher about upcoming exams.

A. oat B. eat C. pat D. pea E. tat

Find the **two** words, one from each group, that are most opposite in meaning. Select the **two** words from the options below.

8. (limited, sequence, sturdy) (indifferent, boundless, prepare)

A. limited X. indifferent

B. sequence Y. boundless

C. sturdy Z. prepare

9. (enthusiastic, advance, eager) (retreat, earnestly, lead)

A. enthusiastic X. retreat

B. advance Y. earnestly

C. eager Z. lead

10. (demonstrate, duty, integrated) (secluded, exhibit, manifest)

A. demonstrate X. secluded

B. duty Y. exhibit

C. integrated Z. manifest

Find the **two** words, one from each group, that will complete the sentence in the best way. Select the **two** words from the options below.

11. Scales is to (height, weight, length) as thermometer is to (width, depth, temperature)

A. height X. width

B. weight Y. depth

C. length Z. temperature

12. cat is to (cub, milk, kitten) as deer is to (Christmas, fawn, field)

A. cub X. Christmas

B. milk Y. fawn

C. kitten Z. field

13. knits is to (stink, scarf, socks) as live is to (evil, bad, gloves)

A. stink X. evil

B. scarf Y. bad

C. socks Z. gloves

In the questions below, find the number that continues the series in the most sensible way.

14. 1045, 820, 595, 370, 145, ?

A. -80 B. 120 C. -76 D. 80 E. 98

15. 2, 4, 6, 10, 14, ?

A. 8 B. 12 C. 16 D. 14 E. 10

16. -62, -36, -10, 16, 42, ?

A. 66 B. 48 C. 57 D. 62 E. 68

17. 6, 14, 30, 62, 126, ?

A. 260 B. 254 C. 258 D. 252 E. 261

18. Cara is triple the age that Hamza was last year. Denzel is four years older than Hamza was three years ago. Logan is double the age of Denzel. Hamza is 19 next year.

Who is the second oldest?

A. Cara B. Hamza C. Denzel D. Logan

19. Hassan, Poppy, Callie and Dillon all fancied a takeaway for dinner so they went to the drive-through. Hassan, Dillon and Callie all got fries. Poppy got mozzarella dippers. Poppy and Callie got a beef burger. Dillon got chicken nuggets as he doesn't like beef. Hassan got a fish burger. Everyone who got fries also got a fizzy drink.

Who got fries, a beef burger and a fizzy drink?

A. Hassan B. Poppy C. Callie D. Dillon E. Nobody

20. Matilda and Ruben together have 30 vinyl records. Matilda and Lucy have 24 vinyl records. Altogether the children have 42 vinyl records.

How many vinyl records does Matilda have?

A. 8 B. 11 C. 16 D. 12 E. 14

END OF INTERIM PAPER 1 VR

 © Explore Learning GL Levels 4-6 Test Book

INTERIM TEST 1 – NVR

- Interim Test 1 – NVR test includes 20 questions.
- You have **10 minutes** to complete this test.
- Answers should be marked on the answer sheet provided on Page 26, not on the test paper.

In the questions below, choose the figure that completes the series. Mark your answer on the answer sheet.

1.

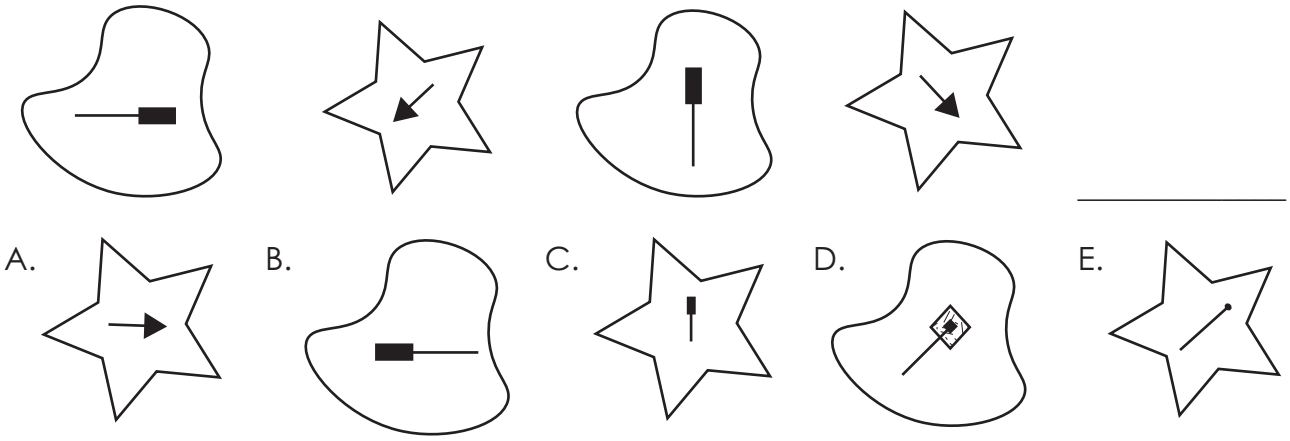

2.

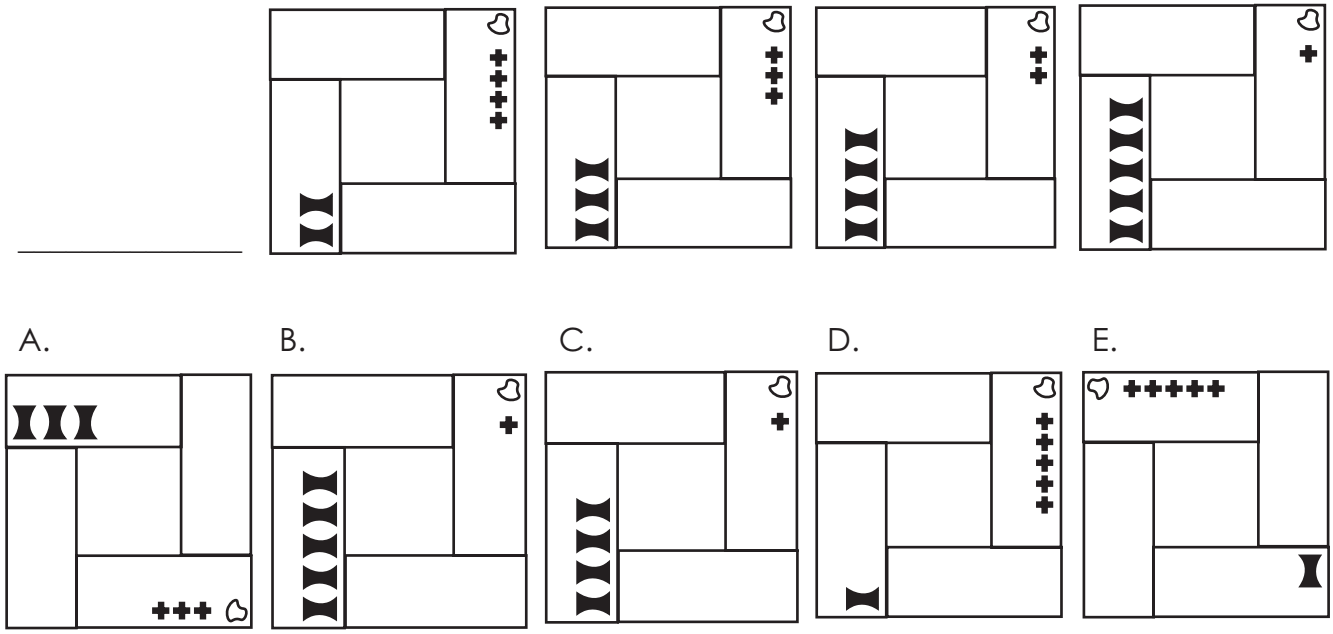

3.

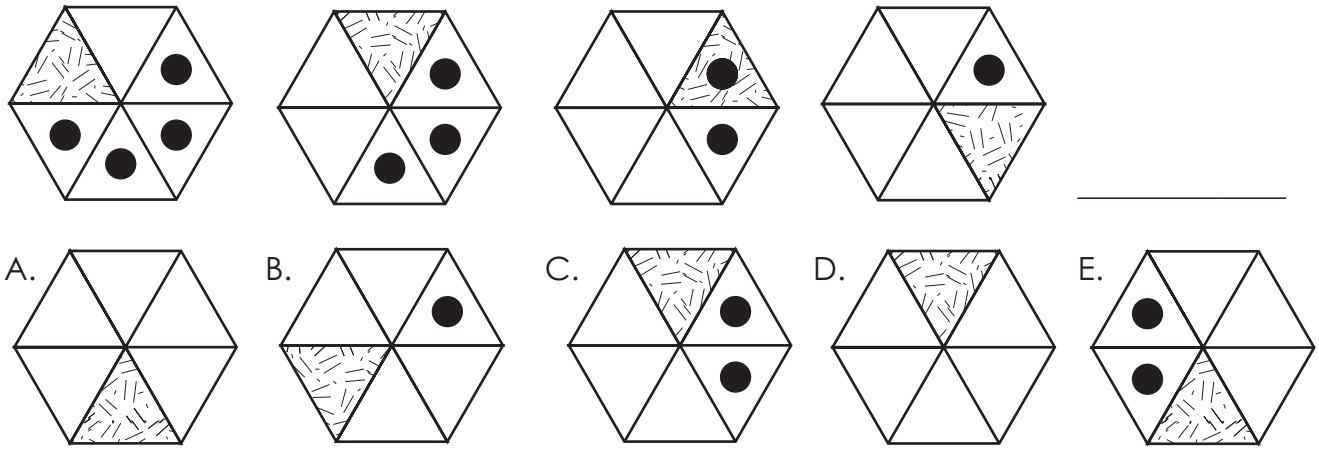

4.

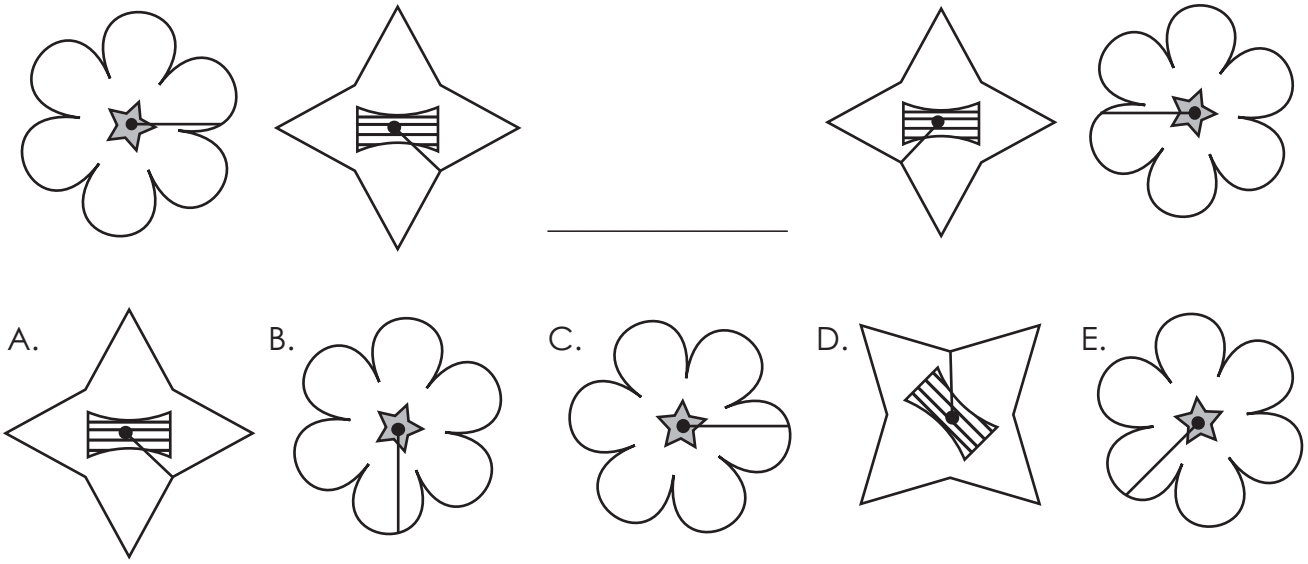

In the questions below, choose the figure that is the odd one out. Mark your answer on the answer sheet.

5.

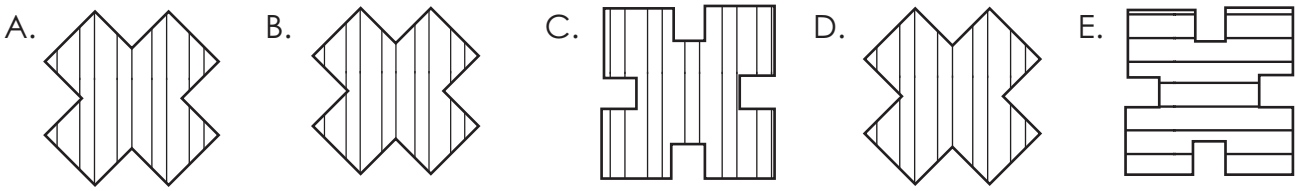

6.

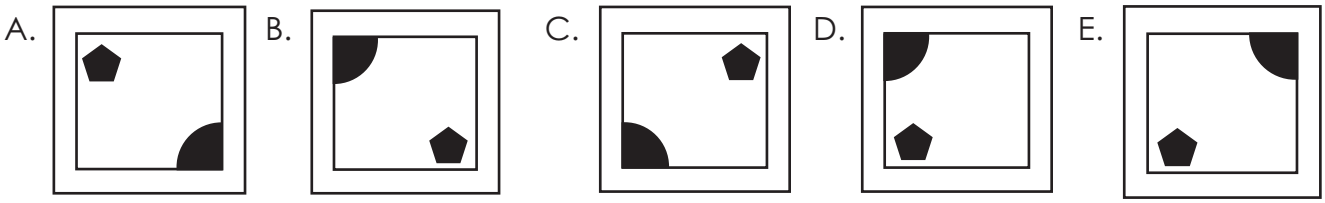

7.

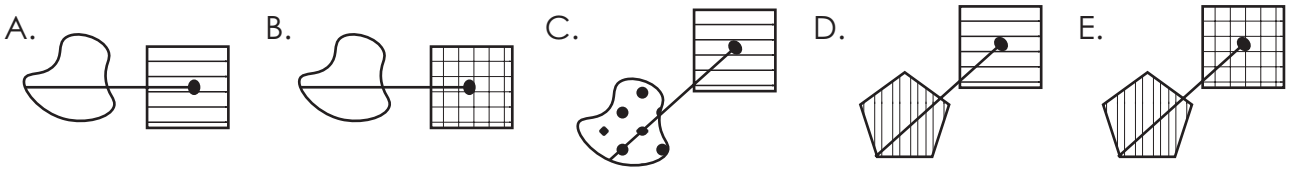

8.

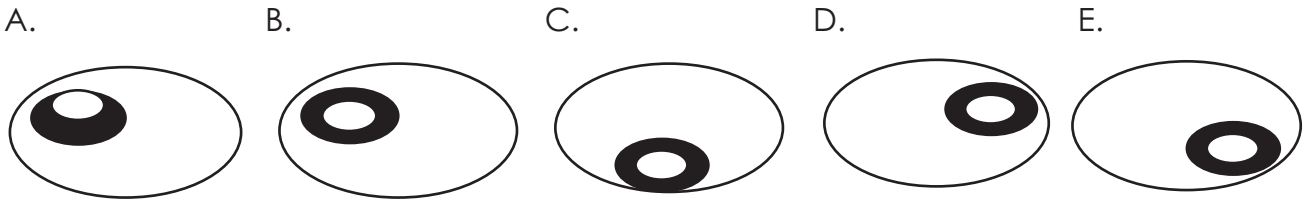

In the questions below, choose the answer option that is most similar to the figures in the question. Mark your answer on the answer sheet.

9.

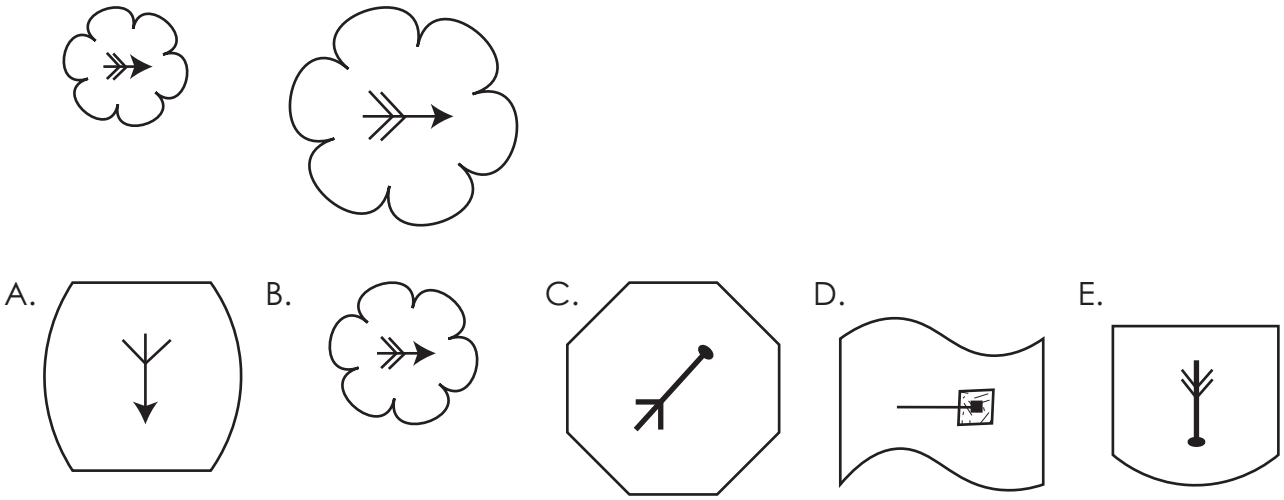

10.

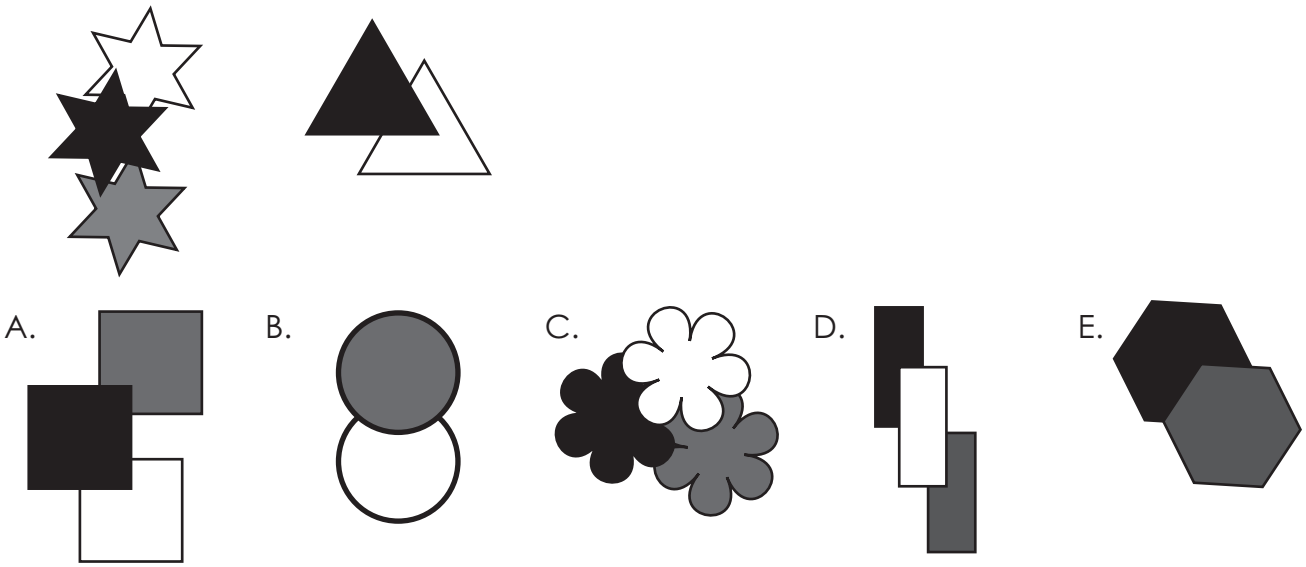

11.

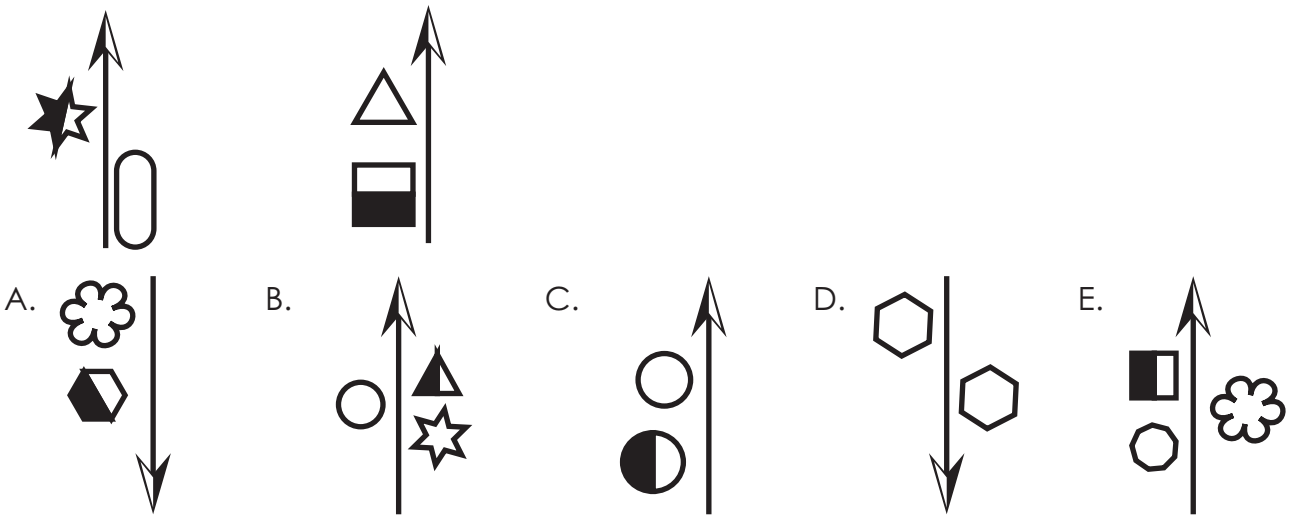

In the questions below, choose the missing code. Mark your answer on the answer sheet.

12.

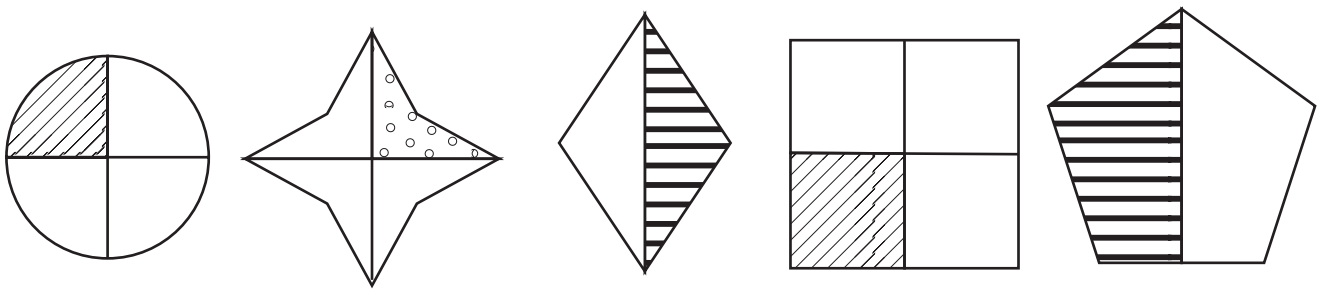

CZ **CY** **DQ** **CZ** **?**

A. CQ B. DY C. DQ D. ZC E. DZ

13.

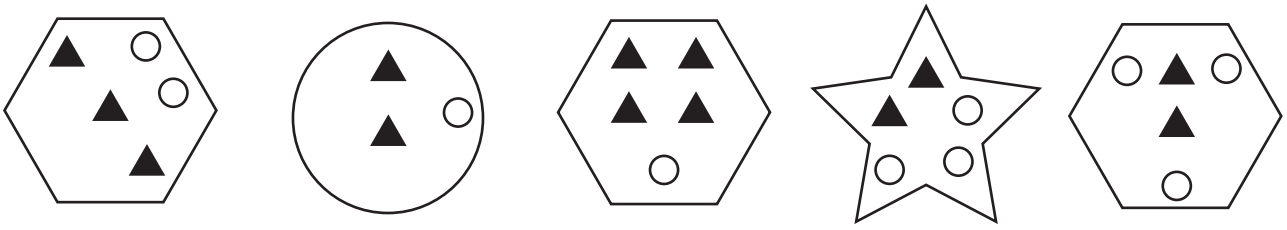

TC **RS** **FC** **RG** **?**

A. RC B. TG C. ST D. CR E. FS

14.

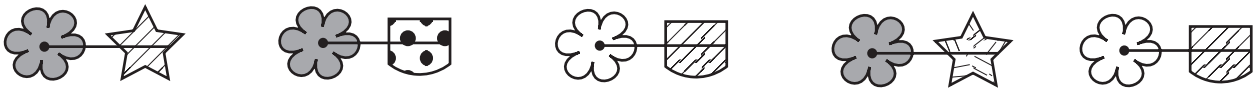

FAH **XDH** **XAL** **FVH** **?**

A. FAH B. XAH C. FAL D. XDL E. XAL

In the questions below, choose the figure that completes the second pair in the same way as the first pair. Mark your answer on the answer sheet.

15.

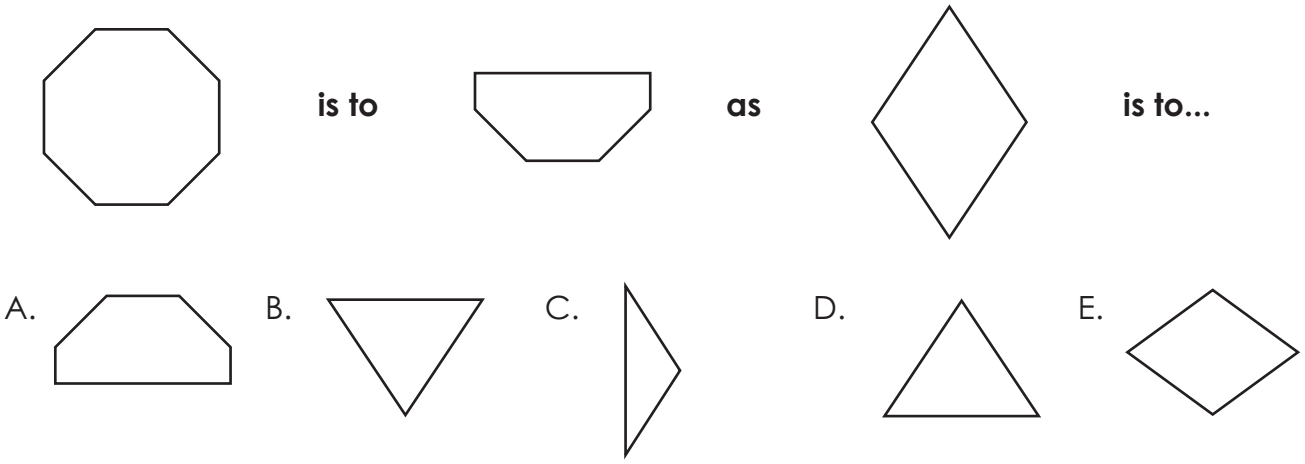

16.

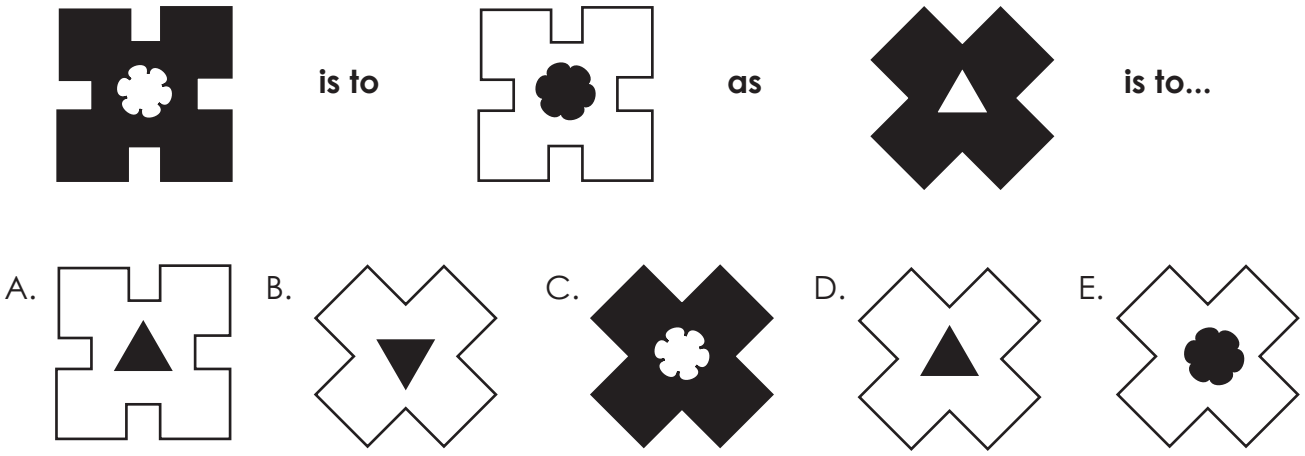

17.

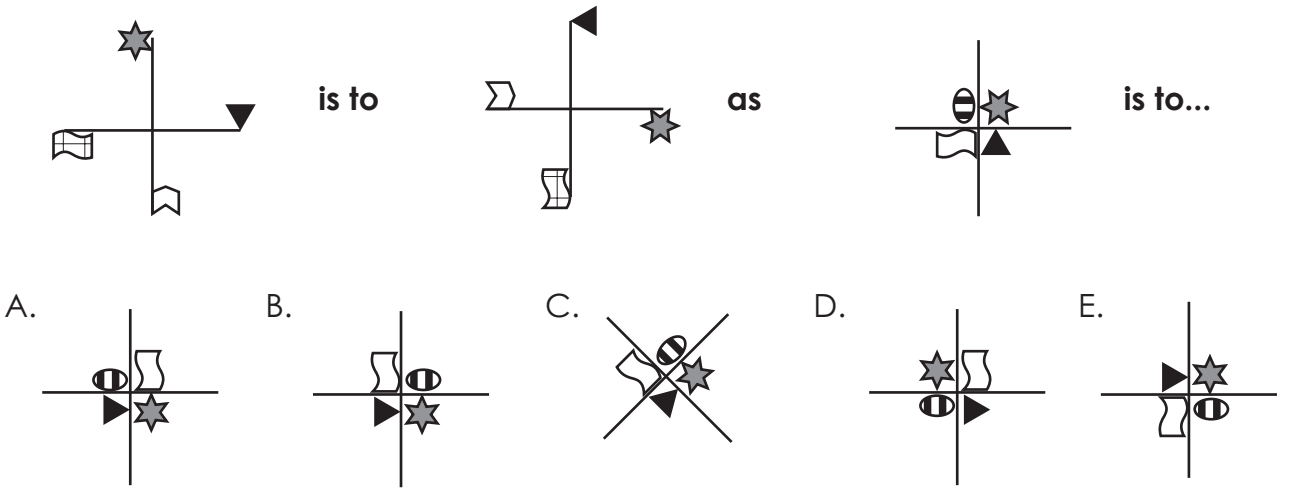

In the questions below, choose the figure that should fill the empty square. Mark your answer on the answer sheet.

18.

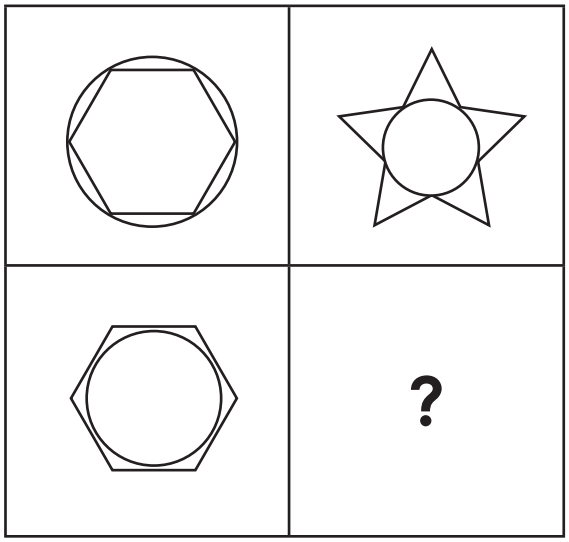

A. 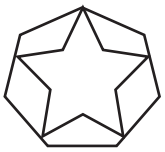
B. 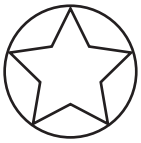
C. 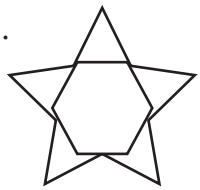
D. 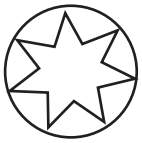
E. 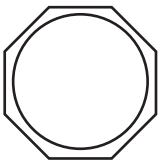

19.

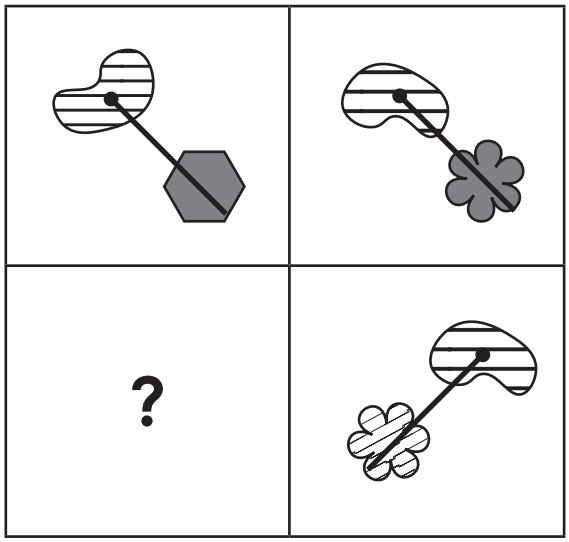

A. 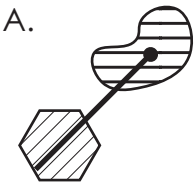
B. 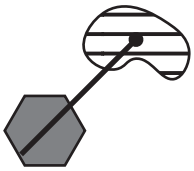
C. 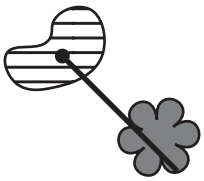
D. 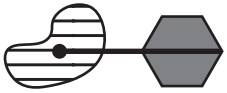
E. 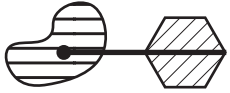

20.

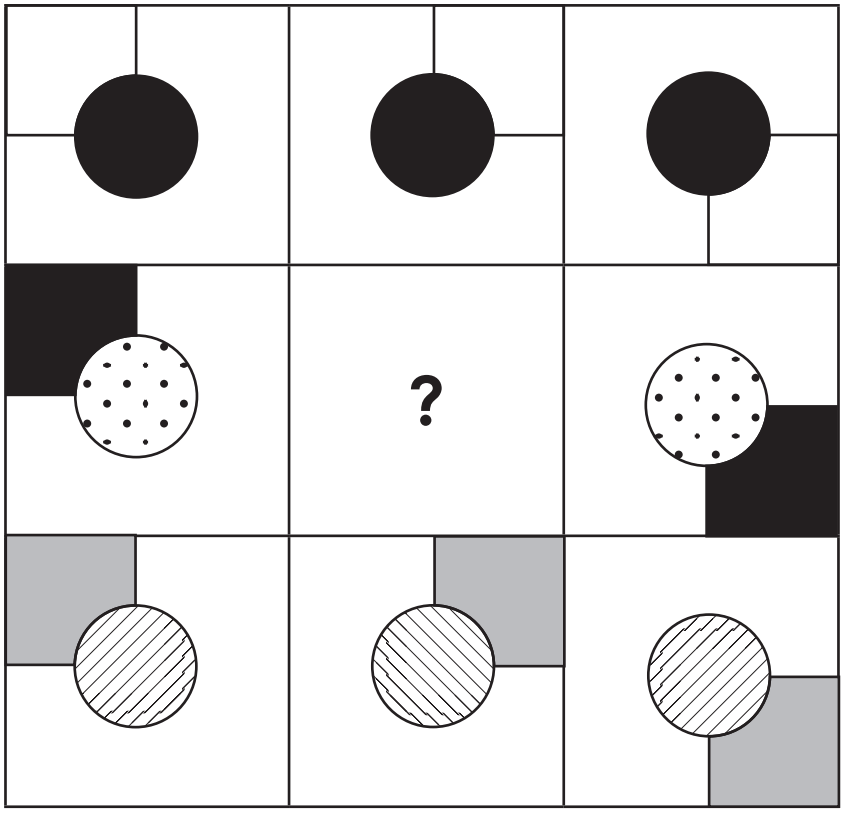

A. 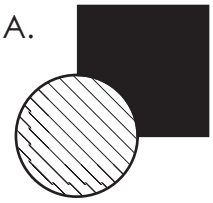

B. 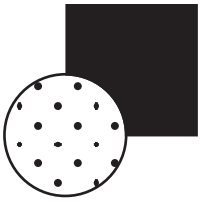

C. 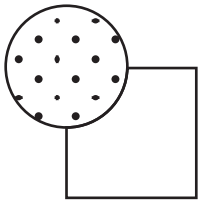

D. 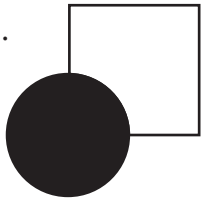

E. 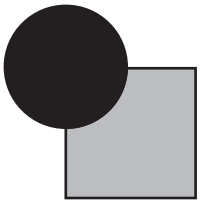

END OF INTERIM PAPER 1 NVR

Interim Test 1 Answer Sheets

- Answer sheets are perforated.
- Rip these pages out and complete them alongside your test questions.
- All answers should be marked with a thin horizontal line on the answer sheet and not on the test paper.

 © Explore Learning GL Levels 4-6 Test Book

Interim Test 1 Maths – Answer Sheet

Candidate's Name:

School Name:

DATE OF TEST					
Day		Month		Year	

DATE OF BIRTH					
Day		Month		Year	

Please mark the boxes with a thin horizontal line like this ▬. Rub out mistakes thoroughly.

1	2	3	4	5
A	A	A	A	A
B	B	B	B	B
C	C	C	C	C
D	D	D	D	D
E	E	E	E	E

6	7	8	9	10
A	A	A	A	A
B	B	B	B	B
C	C	C	C	C
D	D	D	D	D
E	E	E	E	E

11	12	13	14	15
A	A	A	A	A
B	B	B	B	B
C	C	C	C	C
D	D	D	D	D
E	E	E	E	E

Interim Test 1 English – Answer Sheet

Candidate's Name:

DATE OF TEST		
Day	Month	Year

School Name:

DATE OF BIRTH		
Day	Month	Year

Please mark the boxes with a thin horizontal line like this ▬. Rub out mistakes thoroughly.

The Old Gentleman

1	2	3	4	5
A	A	A	A	A
B	B	B	B	B
C	C	C	C	C
D	D	D	D	D
E	E	E	E	E

6	7
A	A
B	B
C	C
D	D
E	E

Spellings: Plurals

8	9	10
A	A	A
B	B	B
C	C	C
D	D	D
E	E	E

Punctuation: Commas, Hyphens, Parentheses & Dashes

11	12	13
A	A	A
B	B	B
C	C	C
D	D	D
N	N	N

Grammar: Nouns, Verbs, Tenses

14	15
A	A
B	B
C	C
D	D
E	E

 © Explore Learning GL Levels 4-6 Test Book

Interim Test 1 VR – Answer Sheet

Candidate's Name:

School Name:

DATE OF TEST					
Day		Month		Year	

DATE OF BIRTH					
Day		Month		Year	

Please mark the boxes with a thin horizontal line like this ▬. Rub out mistakes thoroughly.

1	2	3	4	5
A	A	A	A	A
B	B	B	B	B
C	C	C	C	C
D	D	D	D	D
E	E	E	E	E

6	7	8		9	
A	A	A	X	A	X
B	B	B	Y	B	Y
C	C	C	Z	C	Z
D	D				
E	E				

10		11		12		13	
A	X	A	X	A	X	A	X
B	Y	B	Y	B	Y	B	Y
C	Z	C	Z	C	Z	C	Z

14	15	16	17	18
A	A	A	A	A
B	B	B	B	B
C	C	C	C	C
D	D	D	D	D
E	E	E	E	E

19	20
A	A
B	B
C	C
D	D
E	E

Interim Test 1 NVR – Answer Sheet

Candidate's Name:

School Name:

DATE OF TEST		
Day	Month	Year

DATE OF BIRTH		
Day	Month	Year

Please mark the boxes with a thin horizontal line like this ▬. Rub out mistakes thoroughly.

1 A B C D E	**2** A B C D E	**3** A B C D E	**4** A B C D E	**5** A B C D E
6 A B C D E	**7** A B C D E	**8** A B C D E	**9** A B C D E	**10** A B C D E
11 A B C D E	**12** A B C D E	**13** A B C D E	**14** A B C D E	**15** A B C D E
16 A B C D E	**17** A B C D E	**18** A B C D E	**19** A B C D E	**20** A B C D E

 © Explore Learning GL Levels 4-6 Test Book

SELF REFLECTION

Take some time to reflect on your review test experience. Although they may sometimes feel stressful, exams can also be valuable learning opportunities.

Your preparation

How confident did you feel going into the exam?

Did you prepare / revise for the test in any way?

Your performance

Did you understand and follow the instructions given for the exam? ☐ yes ☐ no

Did you have enough time to answer all the questions in the exam? ☐ yes ☐ no

Which topics were you most confident answering?

Which topics were you least confident answering?

What emotions did you feel during the exam?

What might you do differently next time?

In preparation for your next exam, write down one thing you will keep doing and one thing you will change for next time.

Keep	Change

INTERIM TEST 2 – MATHS

- Interim Test 2 – Maths includes 17 questions.
- You have **15 minutes** to complete this test.
- Answers should be marked on the answer sheet provided on Page 46, not on the test paper.

1. What is 0.47 as a percentage?

A. 0.47% B. 4.7% C. 470% D. 47% E. 7.4%

2. Find 30% of 340.

A. 34 B. 102 C. 68 D. 136 E. 98

3. A clothes shop has a mid-season sale. A coat costing £45 has a 20% discount. What is the discounted price of the coat in £?

A. £36 B. £9 C. £38.50 D. £4.50 E. £28

In a number square, each row, column and diagonal must add up to the same total. In the questions below, identify the number that should be in place of the question mark.

4.

?		7
13	9	5
	1	

A. 9 B. 15 C. 5 D. 3 E. 17

5.

26	5	
	17	23
?		8

A. 14 B. 20 C. 11 D. 29 E. 19

 © Explore Learning GL Levels 4-6 Test Book

6.

	66	24
?		54
60	18	48

A. 36 B. 20 C. 42 D. 28 E. 30

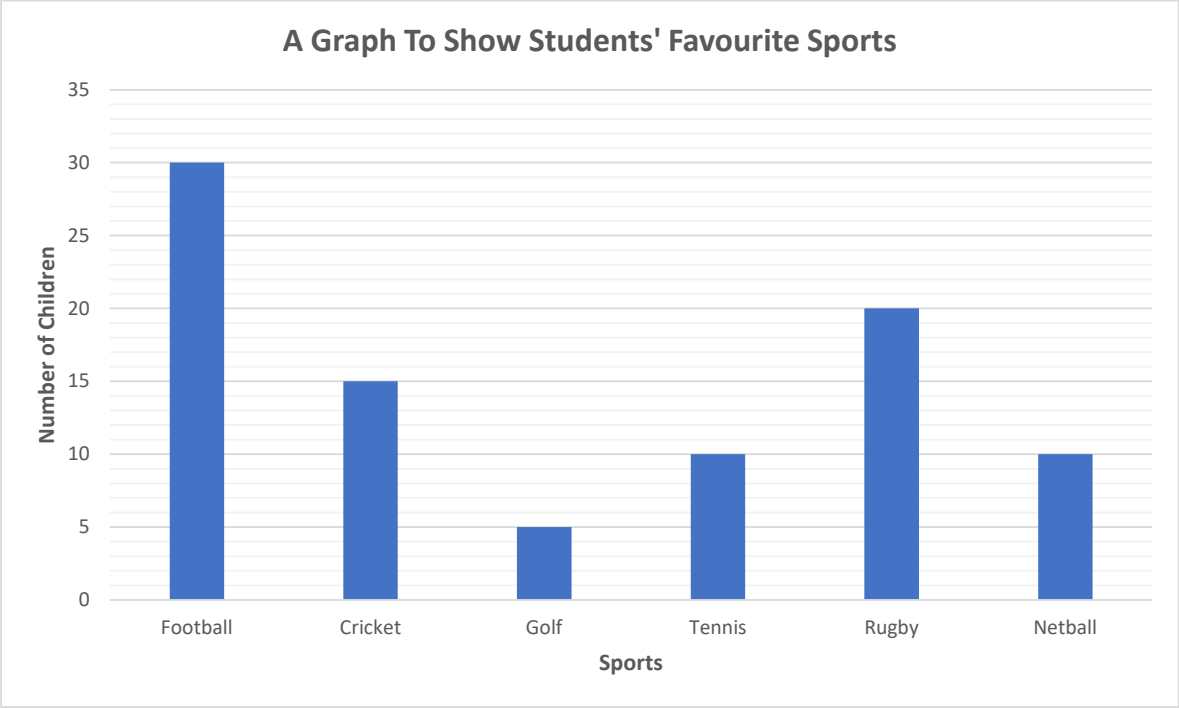

Use the graph below to answer questions 7–9.

A school asked all their students to vote for their favourite sport. The bar chart below shows the results.

7. How many students are in the school?

A. 105 B. 90 C. 70 D. 100 E. 98

8. How many more children voted for rugby than tennis?

A. 10 B. 5 C. 20 D. 15 E. 25

9. Which two sports received the same number of votes?

A. golf & netball B. tennis & cricket C. cricket & netball D. tennis & netball E. golf & tennis

10. What is the mean of the data below?

14, 8, 7, 18, 23

A. 70 B. 14 C. 17 D. 47 E. 12

11. What is the range of the data below?

50, 45, 39, 52, 65, 48, 33, 58, 52

A. 26 B. 25 C. 72 D. 32 E. 19

12. Anisa has recorded how long she spent revising for her exams each day after school. Here is a record of time spent revising:

Monday	Tuesday	Wednesday	Thursday	Friday
80 minutes	120 minutes	45 minutes	100 minutes	95 minutes

What is the median amount of time she spent revising in minutes?

A. 60 B. 80 C. 45 D. 100 E. 95

13. Fence panels are 1.5 metres wide. The perimeter of the garden is 45 metres. How many panels are needed to put a fence around the garden?

A. 30 B. 25 C. 68 D. 35 E. 40

14. Jessica needs to send 15 letters. A stamp costs £0.75. She only has £6. How many letters is she unable to send?

A. 11 B. 8 C. 3 D. 5 E. 7

15. Each luggage compartment on the train takes 12 suitcases. Today there are 80 suitcases on the train. How many compartments will be full?

A. 8 B. 4 C. 5 D. 7 E. 6

16.

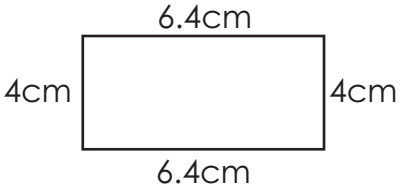

What is the area of this shape?

A. 24.8cm² B. 24.2cm² C. 20.8cm² D. 25.6cm² E. 25.2cm²

17. A rectangle has a length of 16cm and a breadth of 8cm. What is its perimeter?

A. 128cm B. 48cm C. 24cm D. 48m E. 128m

END OF INTERIM PAPER 2 MATHS

 © Explore Learning GL Levels 4-6 Test Book

INTERIM TEST 2 – ENGLISH

- Interim Test 2 – English test includes 15 questions.
- You have **15 minutes** to complete this test.
- Answers should be marked on the answer sheet provided on Page 47, not on the test paper.

Read the poem then answer the questions that follow.

***I Wandered Lonely as a Cloud* by William Wordsworth**

I wandered lonely as a cloud
That floats on high o'er vales and hills,
When all at once I saw a crowd,
A host, of golden daffodils;
Beside the lake, beneath the trees,
Fluttering and dancing in the breeze.

Continuous as the stars that shine
And twinkle on the milky way,
They stretched in never-ending line
Along the margin of a bay:
Ten thousand saw I at a glance,
Tossing their heads in sprightly dance.

The waves beside them danced; but they
Out-did the sparkling waves in glee:
A poet could not but be gay,
In such a jocund company:
I gazed – and gazed – but little thought
What wealth the show to me had brought:

For oft, when on my couch I lie
In vacant or in pensive mood,
They flash upon that inward eye
Which is the bliss of solitude;
And then my heart with pleasure fills,
And dances with the daffodils.

1. What word in the first stanza tells you there are a lot of daffodils?

A floats

B high

C vales

D host

E fluttering

2. Why does the speaker compare himself to a cloud in the first line?

A Because he is lost.

B Because he is happy.

C Because he is angry.

D Because he is sad.

E Because he is lonely.

3. Choose the word that is a synonym of 'wandered'.

A thought

B strolled

C remain

D settle

E float

4. What is being compared to the stars in the sky in stanza 2?

A the milky way

B the never-ending line

C the bay

D the daffodils

E the dance

5. **'Tossing their heads in sprightly dance' (line 12)**

What literary device is this an example of?

A Simile

B Metaphor

C Personification

D Hyperbole

E Irony

6. Using the context of the poem, choose the word that best defines the word 'jocund'. (Line 16)

A cheerful

B pensive

C curious

D admiration

E sullen

7. What is the significance of the phrase 'inward eye' in the fourth stanza?

A It refers to the speaker's imagination.

B It refers to the daffodils' beauty.

C It refers to the speaker's physical eyes.

D It refers to the daffodils' colour.

E It refers to the speaker analysing a daffodil.

Spelling: Tricky Words

In these sentences there are some spelling mistakes. In each question, there is either one mistake or no mistake. Find the group of words with the mistake in it and mark its letter on your answer sheet. If there is no mistake, mark N.

8. I guarante that you'll love this product or you'll get your money back!

A	B	C	D	N

9. We tried to get tickets, but unfortunatley they were already sold out.

A	B	C	D	N

10. You will receive a discount if you spend over £50.

A	B	C	D	N

Punctuation: Colons, Semicolons & Apostrophes

In these sentences there are some punctuation mistakes. In each question, there is either one mistake or no mistake. Find the group of words with the mistake in it and mark its letter on your answer sheet. If there is no mistake, mark N.

11. The two brothers' toy cars were lost in the garden.

A	B	C	D	N

12. I have lived in a range of places: Madrid, Rome and Manchester.

A	B	C	D	N

Homophones

In the questions below, choose the correct homophone to complete the sentence. Mark the letter on your answer sheet.

13. I stood in _____ of their courage and determination.

A. or B. awe C. oar

14. The _____ of the flowers was very strong and made me sneeze.

A. scent B. sent C. cent

15. The doctor advised rest to give the injury time to _____.

A. he'll B. heel C. heal

END OF INTERIM PAPER 2 ENGLISH

 © Explore Learning GL Levels 4-6 Test Book

INTERIM TEST 2 – VR

- Interim Test 2 – VR test includes 20 questions.
- You have **10 minutes** to complete this test.
- Answers should be marked on the answer sheet provided on Page 48, not on the test paper.

In the questions below, find the letters that will complete the sentence in the best way. There is an alphabet line below to help you.

A B C D E F G H I J K L M N O P Q R S T U V W X Y Z

1. QR is to AH as AZ is to __

A. LP B. KP C. JQ D. JO E. JP

2. KJ is to VI as AB is to __

A. LA B. KA C. MB D. MZ E. KZ

3. SS is to UA as FF is to __

A. GO B. IN C. HO D. GN E. HN

In the questions below, find **two** words, **one** from each group, that together make **one** correctly spelt word, without changing the order of the letters. The word from the first group always comes first. Choose **both** words from the options below and mark them on your answer sheet.

4. (sent straw book) (berry house word)

A. sent X. berry

B. straw Y. house

C. book Z. word

5. (over bottom sure) (word some coat)

A. over X. word

B. bottom Y. some

C. sure Z. coat

6. (new crest proud) (found front foul)

A. new X. found

B. crest Y. front

C. proud Z. foul

7. (scar weak ten) (flow fold frown)

A. scar X. flow

B. weak Y. fold

C. ten Z. frown

In these question, letters stand for numbers. Use the code to work out the answer to the calculation. Choose the correct letter as your answer and mark it on your answer sheet.

8. A = 5 B = 1 C = 8 D = 3 E = 6

(E × C) + (2 × B) ÷ 10 =

9. A = 18 B = 12 C = 19 D = 11 E = 14

B + D + E - C =

10. A = 38 B = 7 C = 3 D = 6 E = 8

Subtract the sum of B and C from the product of D and E.

11. A = 4 B = 3 C = 105 D = 9 E = 108

Find the product of ADB and subtract B.

In the questions below, find **one** letter that will complete the word in front of the brackets and begin the word after the brackets. The **same letter** must fit into both sets of brackets.

12. CLAS (____) EAT FIS (____) OPE

A. P B. T C. H D. M E. S

13. MEA (____) APE CAR (____) UNE

A. T B. K C. P D. S E. L

14. KINDRE (____) ROVE KIN (____) EVISE

A. E B. T C. S D. A E. D

Find the **two** words, one from each group, that are most similar in meaning. Select the **two** words from the options below and mark them on your answer sheet.

15. (incessant durable sturdy) (continual season alternative)

A. incessant X. continual

B. durable Y. season

C. sturdy Z. alternative

16. (ebullient athletic sluggish) (lazy competitive exuberant)

A. ebullient X. lazy

B. athletic Y. competitive

C. empathetic Z. exuberant

17. (sociable amiable withdrawn) (unfriendly introverted silent)

A. sociable X. unfriendly

B. amiable Y. introverted

C. withdrawn Z. silent

Work out the correct word to complete the sentence. The word on the left in bold is a clue. It rhymes with a synonym of the missing word, but not the word itself.

18. **empower** It rained last night but it was just a _____.

A. season B. shower C. flower D. sprinkle E. flood

19. **thrive** He was not sure if the fire was still _____ after dousing the flames.

A. alive B. flourishing C. extinct D. president E. drive

20. **squeal** They're convinced that the painting is _____.

A. real B. counterfeit C. genuine D. surreal E. bogus

END OF INTERIM PAPER 2 VR

 © Explore Learning GL Levels 4-6 Test Book

INTERIM TEST 2 – NVR

- Interim Test 2 – NVR test includes 20 questions.
- You have **10 minutes** to complete this test.
- Answers should be marked on the answer sheet provided on Page 49, not on the test paper.

In the questions below, choose the figure that should fill the empty space. Mark your answer on the answer sheet.

1.

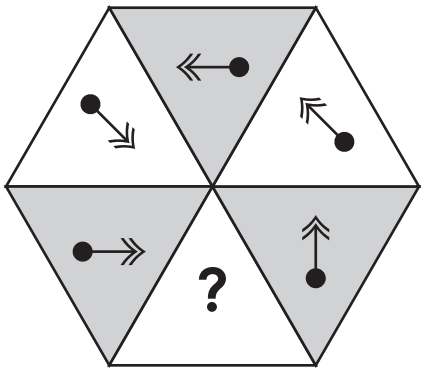

A. 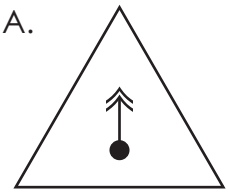

B. 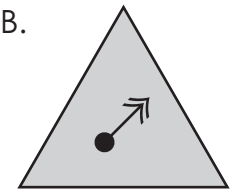

C. 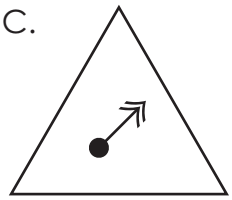

D. 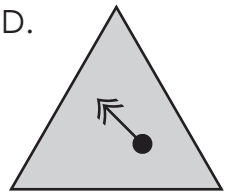

E. 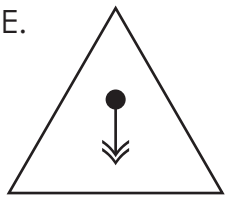

2.

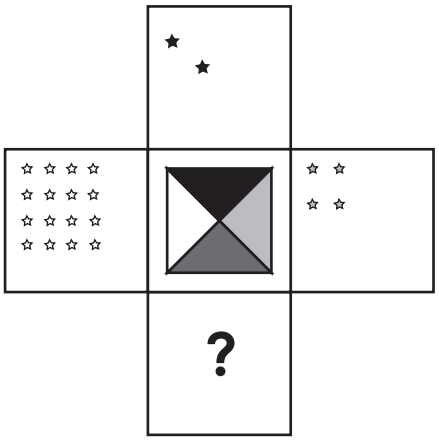

A. 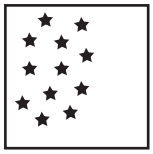

B. 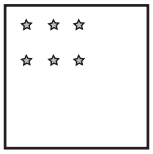

C. 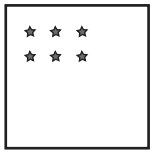

D. 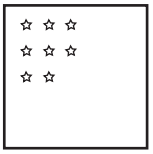

E. 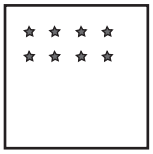

In the questions below, look at the shape on the left. In which drawing on the right is it hidden? (Note: it is the same size and is facing the same direction.)

3.

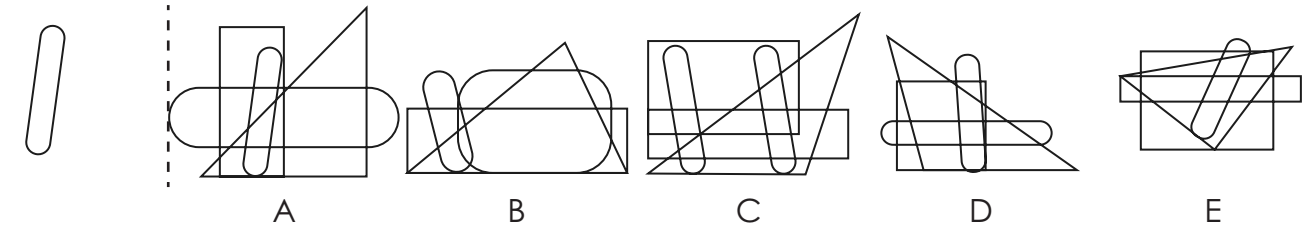

4.

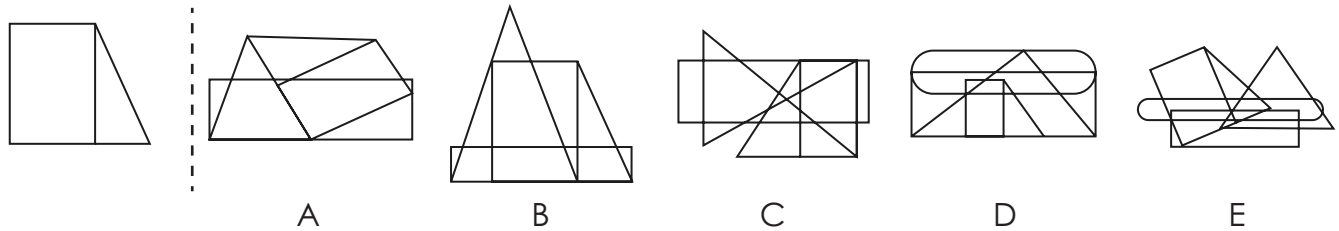

5.

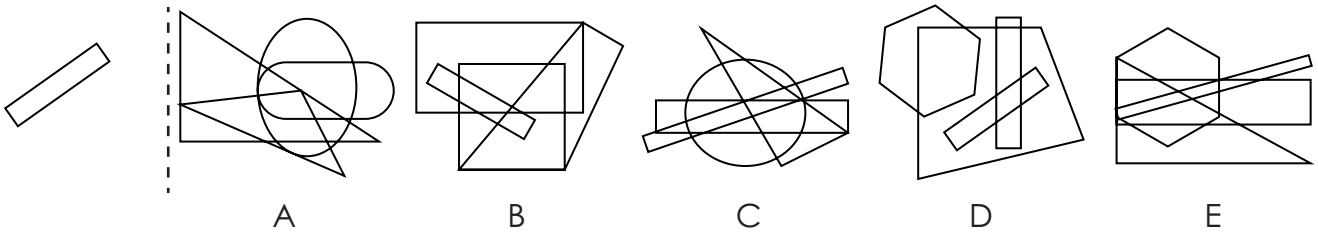

In the questions below, choose the answer option that combines the two figures. The figures may change position, but will not rotate.

6.

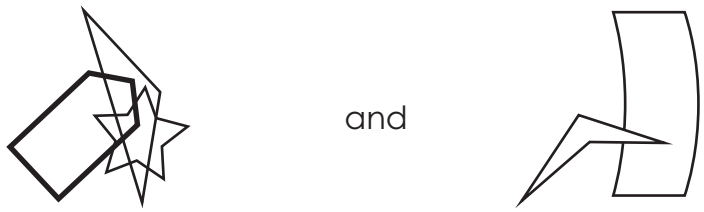

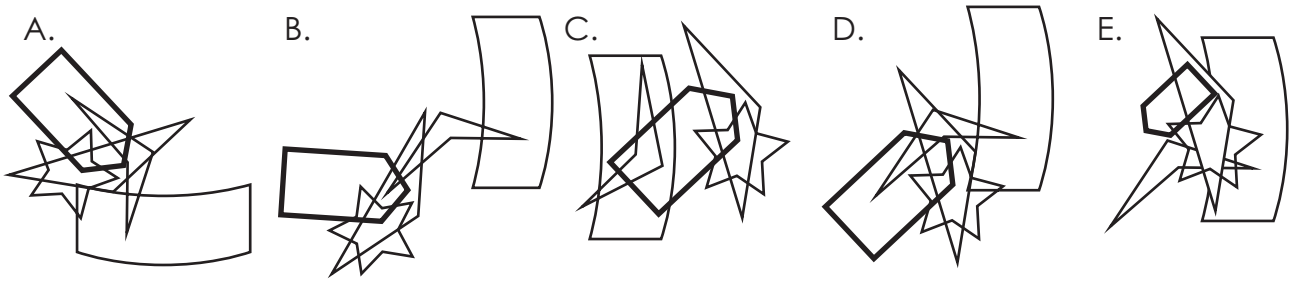

7.

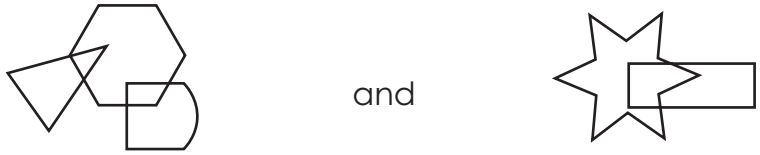

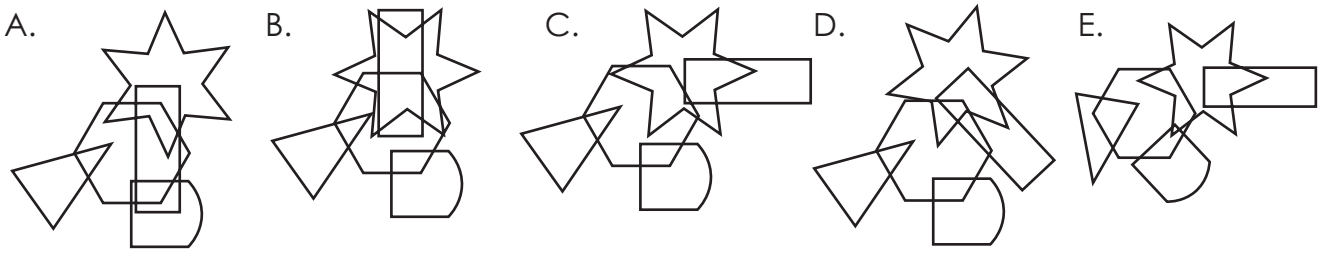

8.

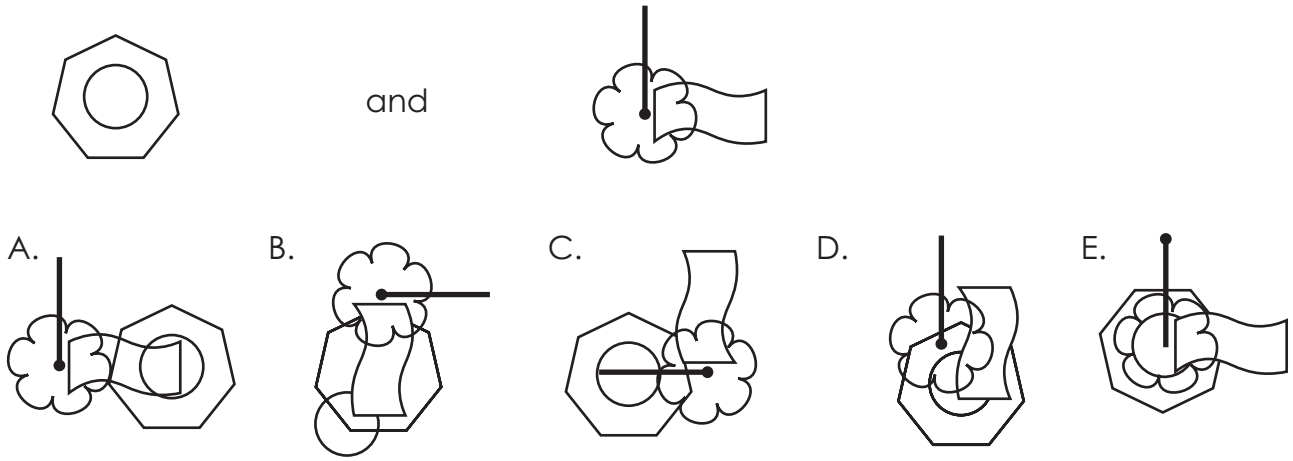

In the questions below, which composite shape is created when all the shapes are joined by the corresponding letters?

9.

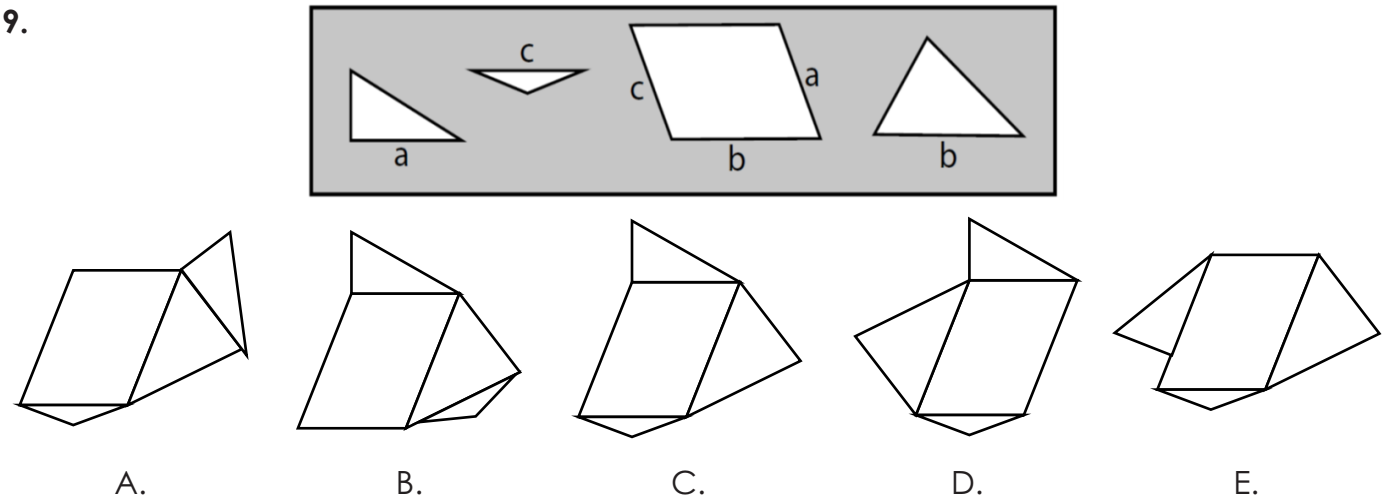

10.

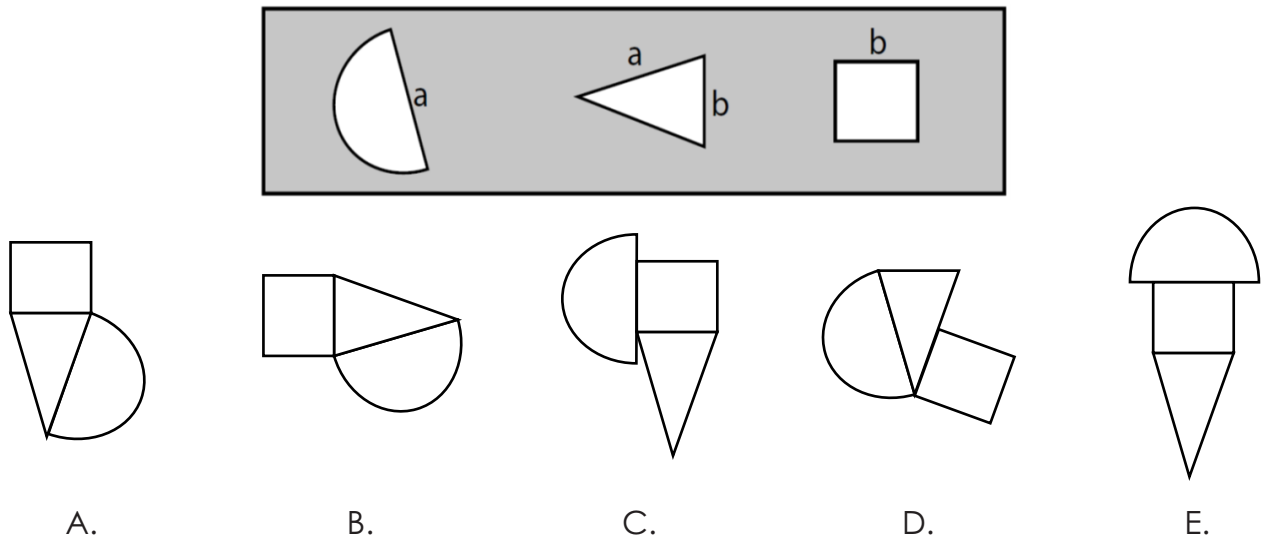

11.

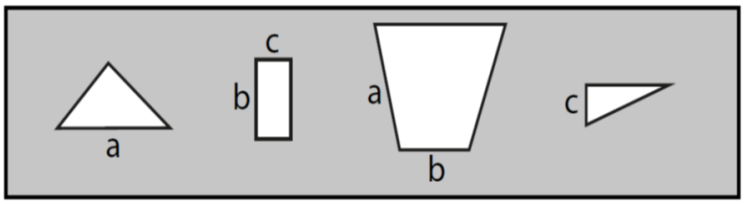

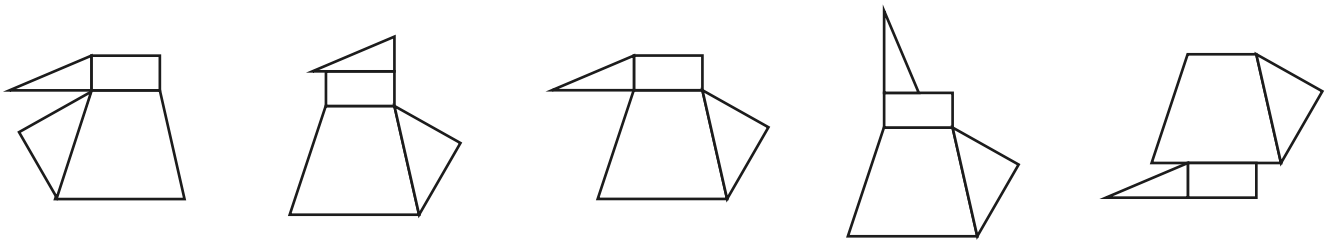

A. B. C. D. E.

12.

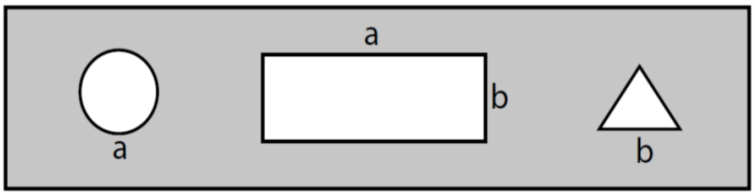

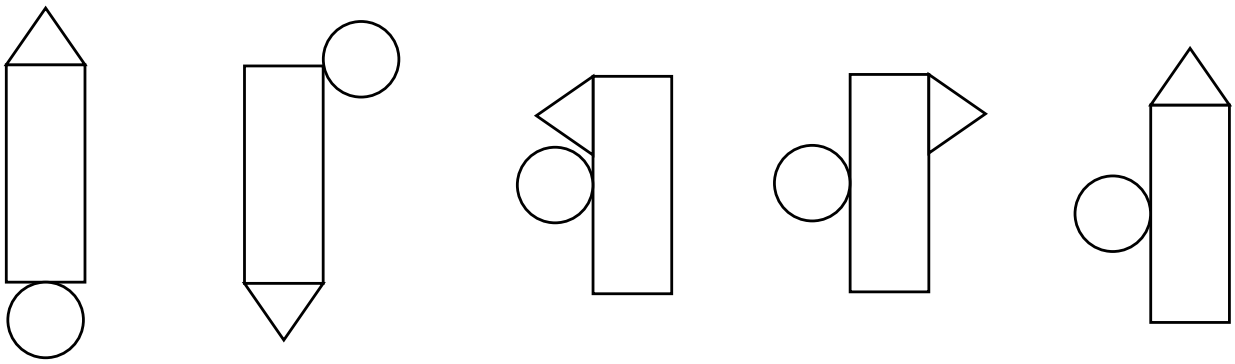

A. B. C. D. E.

Which option is a plan view of the 3D shape on the left?

13.

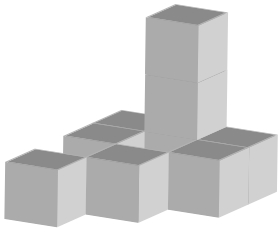

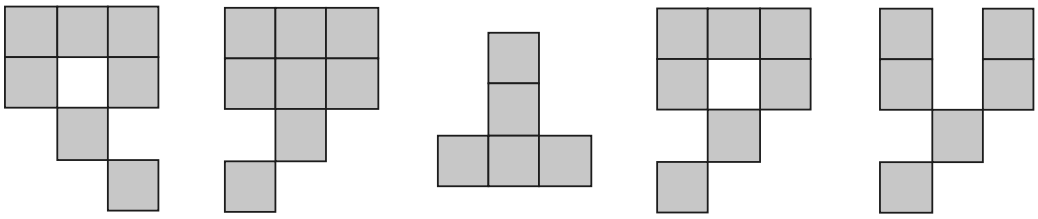

A. B. C. D. E.

14.

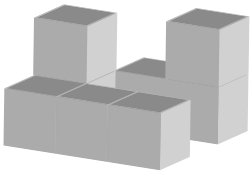

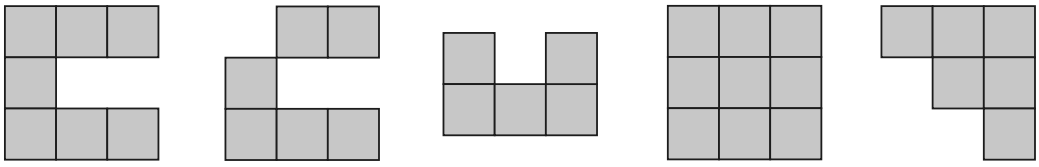

A. B. C. D. E.

15.

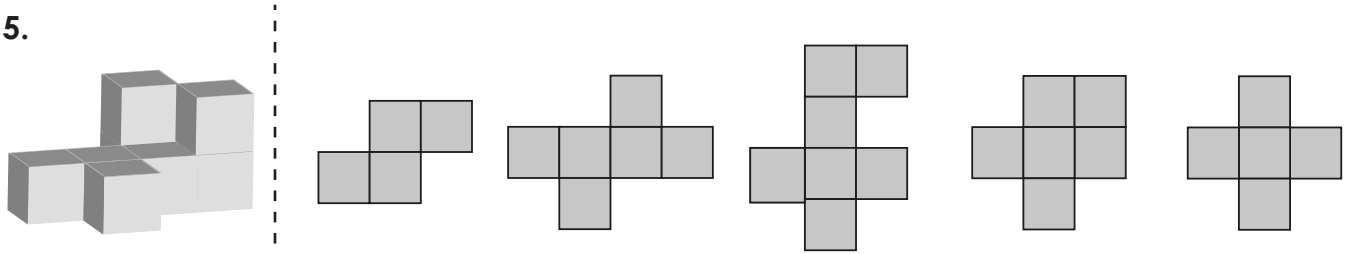

A. B. C. D. E.

16.

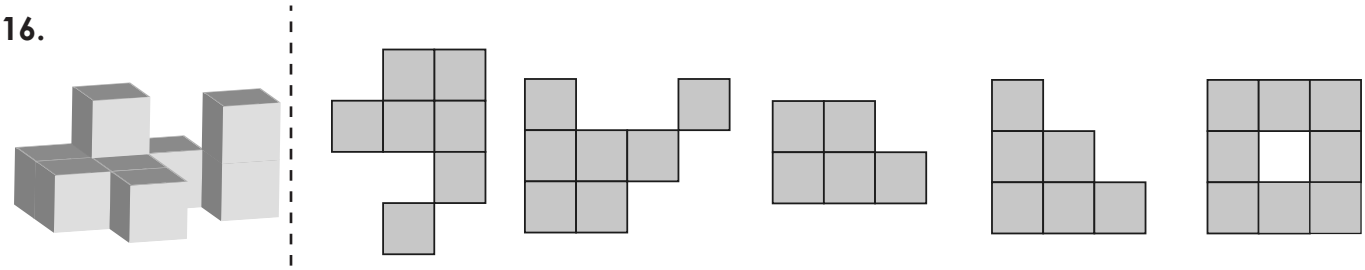

A. B. C. D. E.

Look at the cube on the left. Which net matches the cube?

17.

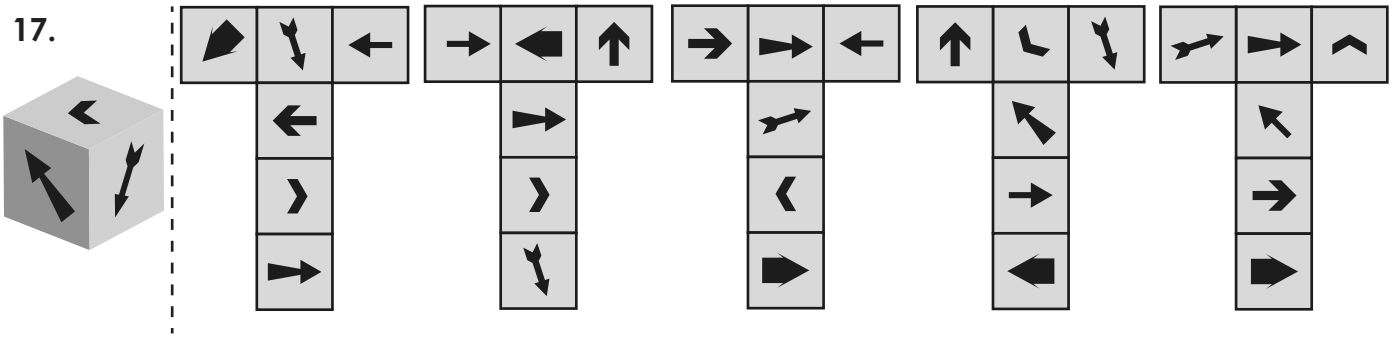

A. B. C. D. E.

18.

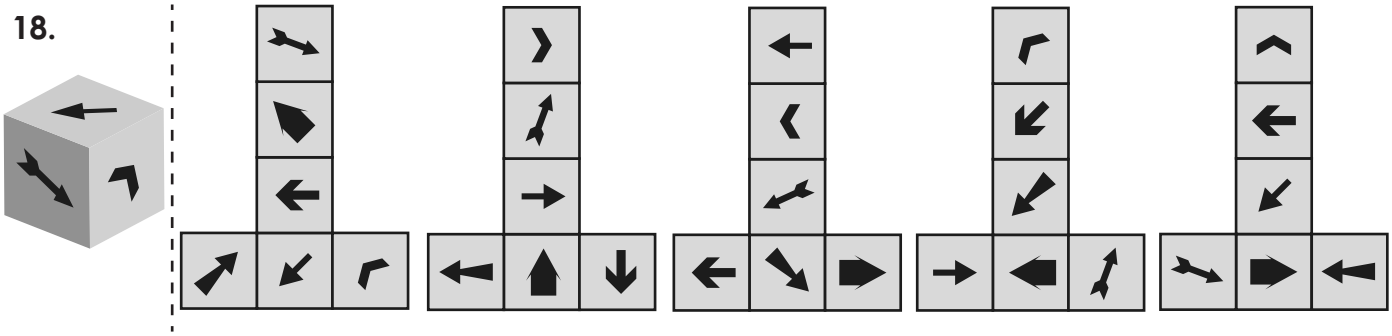

A. B. C. D. E.

19.

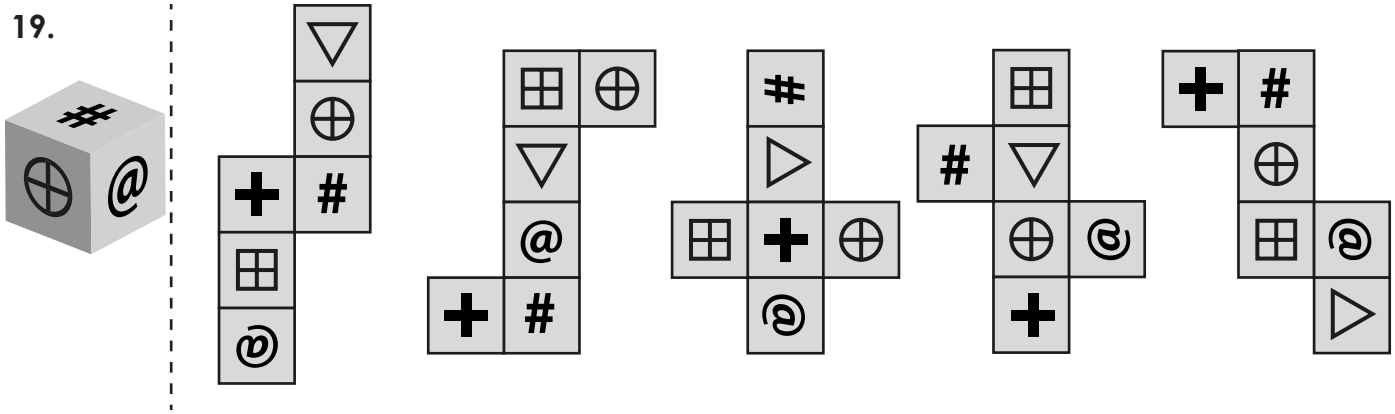

A. B. C. D. E.

20.

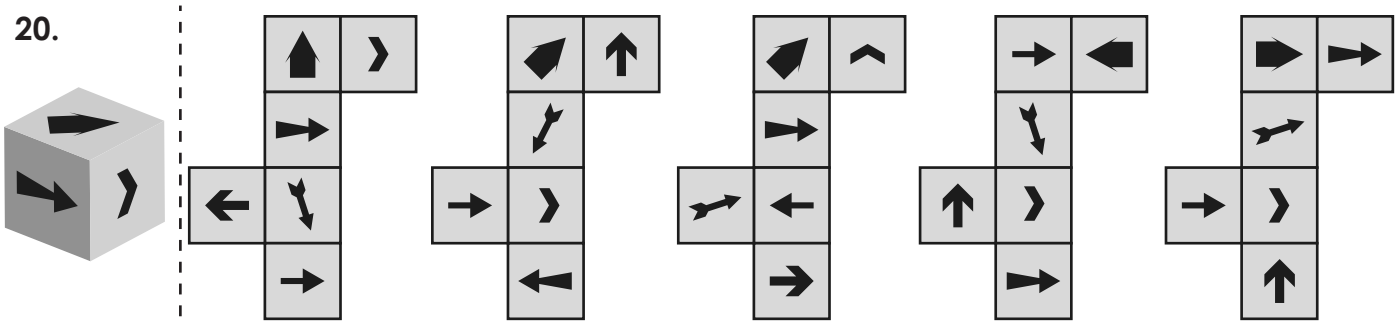

A. B. C. D. E.

END OF INTERIM PAPER 2 NVR

 © Explore Learning GL Levels 4-6 Test Book

Interim Test 2 Answer Sheets

- Answer sheets are perforated.
- Rip these pages out and complete them alongside your test questions.
- All answers should be marked with a thin horizontal line on the answer sheet and not on the test paper.

Interim Test 2 Maths – Answer Sheet

Candidate's Name:

School Name:

DATE OF TEST					
Day		Month		Year	

DATE OF BIRTH					
Day		Month		Year	

Please mark the boxes with a thin horizontal line like this ▬. Rub out mistakes thoroughly.

1	**2**	**3**	**4**	**5**	**6**	**7**	**8**	**9**	**10**	**11**	**12**	**13**	**14**	**15**
A	A	A	A	A	A	A	A	A	A	A	A	A	A	A
B	B	B	B	B	B	B	B	B	B	B	B	B	B	B
C	C	C	C	C	C	C	C	C	C	C	C	C	C	C
D	D	D	D	D	D	D	D	D	D	D	D	D	D	D
E	E	E	E	E	E	E	E	E	E	E	E	E	E	E

16	**17**
A	A
B	B
C	C
D	D
E	E

 © Explore Learning GL Levels 4-6 Test Book

Interim Test 2 English – Answer Sheet

Candidate's Name:

DATE OF TEST					
Day		Month		Year	

School Name:

DATE OF BIRTH					
Day		Month		Year	

Please mark the boxes with a thin horizontal line like this ▬. Rub out mistakes thoroughly.

I Wandered Lonely as a Cloud

1	2	3	4	5
A	A	A	A	A
B	B	B	B	B
C	C	C	C	C
D	D	D	D	D
E	E	E	E	E

6	7
A	A
B	B
C	C
D	D
E	E

Spellings: Tricky Words

8	9	10
A	A	A
B	B	B
C	C	C
D	D	D
N	N	N

Punctuation: Colons, Semicolons & Apostrophes

11	12
A	A
B	B
C	C
D	D
N	N

Homophones

13	14	15
A	A	A
B	B	B
C	C	C

Interim Test 2 VR – Answer Sheet

Candidate's Name:

School Name:

DATE OF TEST					
Day		Month		Year	

DATE OF BIRTH					
Day		Month		Year	

Please mark the boxes with a thin horizontal line like this ▬. Rub out mistakes thoroughly.

1	A	2	A	3	A
	B		B		B
	C		C		C
	D		D		D
	E		E		E

4	A	X	5	A	X	6	A	X	7	A	X
	B	Y		B	Y		B	Y		B	Y
	C	Z		C	Z		C	Z		C	Z

8	A	9	A	10	A	11	A	12	A	13	A
	B		B		B		B		B		B
	C		C		C		C		C		C
	D		D		D		D		D		D
	E		E		E		E		E		E

14	A	15	A	X	16	A	X	17	A	X	
	B		B	Y		B	Y		B	Y	
	C		C	Z		C	Z		C	Z	
	D										
	E										

18	A	19	A	20	A
	B		B		B
	C		C		C
	D		D		D
	E		E		E

 © Explore Learning GL Levels 4-6 Test Book

Interim Test 2 NVR – Answer Sheet

Candidate's Name:

School Name:

DATE OF TEST		
Day	Month	Year

DATE OF BIRTH		
Day	Month	Year

Please mark the boxes with a thin horizontal line like this ▬. Rub out mistakes thoroughly.

1 A B C D E	**2** A B C D E	**3** A B C D E	**4** A B C D E	**5** A B C D E
6 A B C D E	**7** A B C D E	**8** A B C D E	**9** A B C D E	**10** A B C D E
11 A B C D E	**12** A B C D E	**13** A B C D E	**14** A B C D E	**15** A B C D E
16 A B C D E	**17** A B C D E	**18** A B C D E	**19** A B C D E	**20** A B C D E

SELF REFLECTION

Take some time to reflect on your review test experience. Although they may sometimes feel stressful, exams can also be valuable learning opportunities.

Your preparation

How confident did you feel going into the exam?

Did you prepare / revise for the test in any way?

_____

_____

Your performance

Did you understand and follow the instructions given for the exam? ☐ yes ☐ no

Did you have enough time to answer all the questions in the exam? ☐ yes ☐ no

Which topics were you most confident answering?

_____

_____

Which topics were you least confident answering?

_____

_____

What emotions did you feel during the exam?

_____

_____

What might you do differently next time?

In preparation for your next exam, write down one thing you will keep doing and one thing you will change for next time.

Keep	Change

 © Explore Learning GL Levels 4-6 Test Book

INTERIM TEST 3 – MATHS

- Interim Test 3 – Maths includes 15 questions.
- You have **15 minutes** to complete this test.
- Answers should be marked on the answer sheet provided on Page 68, not on the test paper.

1. A jug contains 1.5 litres of juice. If you pour out 650 millilitres, how much juice is left in the jug?

A. 1.15 litres B. 1 litre C. 0.65 litres D. 0.85 litres E. 0.90 litres

2. The volume of a rectangular box is 240 cm^3. Its length is 8cm and its width is 5cm. What is the height of the box?

A. 5cm B. 6cm C. 7cm D. 8cm E. 9cm

3.

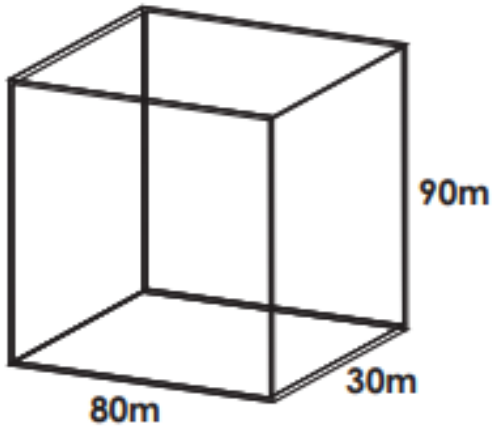

What is the volume of the cuboid below?

A. 216,000m^3 B. 22,600m^3 C. 162,000m^3 D. 218,000m^3 E. 20,000m^3

4. The ratio of red balls to blue balls in a ball pit is 9:4. If there are 20 blue balls, how many red balls will there be?

A. 36 B. 80 C. 50 D. 64 E. 45

5. What is the probability you will pick a hearts card from a deck of 52 cards, in its simplest form?

A. $\frac{1}{8}$ B. $\frac{1}{4}$ C. $\frac{39}{52}$ D. $\frac{2}{4}$ E. $\frac{13}{52}$

6. Which of these is the next triangular number: **1, 3, 6, 10, 15, 21, ?**

A. 28 B. 26 C. 36 D. 40 E. 45

7. What is the next number in this sequence: **4, 9, 19, 39, 79, ?**

A. 157 B. 159 C. 162 D. 164 E. 158

8. What is the next number in this sequence: **1 ½, 2 ¼, 3, 3 ¾, 4 ½, ?**

A. 5 ¼ B. 5 ½ C. 5 ¾ D. 6 E. 6 ¼

9.

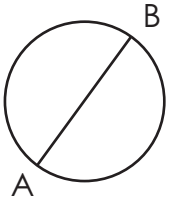

The radius of this circle is 46mm. What is the length of AB in mm?

A. 23mm B. 89mm C. 46mm D. 92mm E. 56mm

10. One of the angles in a right-angled triangle is 64˚. What is the size of the smallest angle in degrees?

A. 20˚ B. 26˚ C. 16˚ D. 32˚ E. 43˚

11.

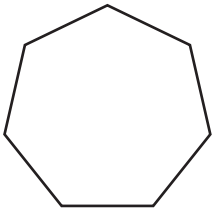

What is the order of rotational symmetry of the shape below?

A. 4 B. 5 C. 6 D. 7 E. 8

12. How many edges does a square-based pyramid have?

A. 4 B. 5 C. 6 D. 7 E. 8

13.

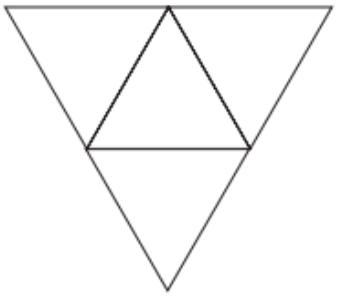

Which 3D shape can be formed from the net below?

A. square-based pyramid

B. cuboid

C. triangular-based pyramid

D. triangular prism

E. cone

14.

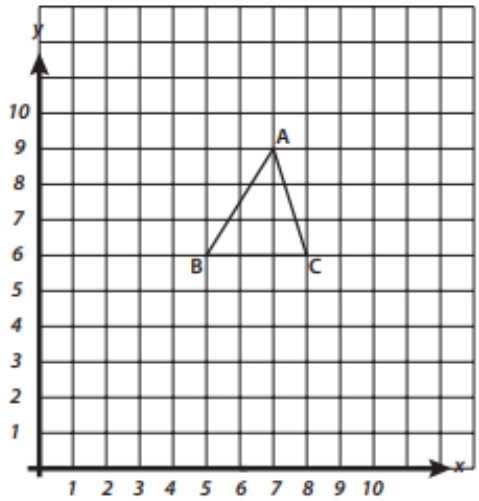

Triangle ABC is translated three squares down and two squares left. What are the coordinates of the new position of A?

A. (4,7) B. (3,3) C. (7,6) D. (6,5) E. (5,6)

15. If a = 6, b = 5 and c = 2 **(4a-3b) + 7c =**

A. 35 B. 28 C. 27 D. 23 E. 36

END OF INTERIM PAPER 3 MATHS

INTERIM TEST 3 – ENGLISH

- Interim Test 3 – English test includes 16 questions.
- You have **15 minutes** to complete this test.
- Answers should be marked on the answer sheet provided on Page 69, not on the test paper.

Read the extract then answer the questions that follow.

The Incredible Machine
Everyone has a favourite attraction at an amusement park, and I am no different. However, unlike most people, who seem to prefer roller coasters, my favourite ride is a little more gentle. Every time I go to an amusement park, I absolutely have to ride the Ferris wheel.

The Ferris wheel is simple and yet also quite complex. That is, riding it is easy, but how it works is complicated. A series of carts are attached to a wheel, which is attached to a rim. That rim rotates vertically around an axis, and gravity keeps the carts upright. As simple as the ride seems, only advanced engineers can make Ferris wheels that are both safe and fun.

What it Lacks in Thrills…
While the Ferris wheel is not as thrilling as a roller coaster, it is still very exciting. The fact of being high in the air makes it so much more entertaining than a lot of rides. I mean, how often do you hang that high up in daily life?

Nevertheless, I have to admit, I don't seek Ferris wheels out because of their excitement. Rather, I find them very relaxing. At the top of the Ferris wheel you get beautiful sights of the park. You also get a sense of calm that you don't get in the hustle and bustle of the park below.

It Happened at the World's Fair
The first Ferris wheel was made by and named after George Washington Gale Ferris, Jr. He designed it for the Chicago World's Fair in 1893. It was the tallest attraction there, standing 264 feet high.

However, visitors to the fair were impressed by the size of the ride, as well as the mechanics of it. In 1893, anything that was not turned by hand was considered a sight to see. And the wheel, which was a machine, was truly incredible to see. Furthermore, as one visitor put it, the wheel was amazing because it seemed to be missing support. That is, it did not look like it could stand on its own. And yet it did and even rotated!

They Keep Reaching Higher and Higher
Ferris wheel technology has only improved since then. Most of today's Ferris wheels are much larger than that first one. The largest in the world is the Singapore Flyer, which stands slightly more than twice as tall as George Ferris's wheel.

Today, the Ferris wheel is the most common amusement park ride. But that does not mean you should take them for granted. Instead, be thankful for Ferris's invention. The next time you're at an amusement park, don't just look up at the impressive wheel in the sky on your way to a newer attraction, take it for a spin!

 © Explore Learning GL Levels 4-6 Test Book

1. Choose a synonym for the word 'attraction'. (Line 1)

A sense

B park

C ride

D vision

E appeal

2. Choose the best antonym for the word 'complex'. (Line 4)

A impressive

B beautiful

C exciting

D simple

E intricate

3. What does the author like best about Ferris wheels?

A The impressive engineering and beauty of them.

B The excitement and thrills they guarantee.

C The beautiful sights and relaxation they allow.

D The fact that most amusement parks have one.

E They were designed as much to be seen as to be ridden.

4. The passage was most likely written to:

A Describe the author's favourite amusement park rides.

B Explain the original design of Ferris wheels and how they work today.

C Describe the history of Ferris wheels and why they are so popular.

D Inform the reader where they can find Ferris wheels.

E Explain the history of Ferris wheels and why the author likes them.

5. Using the information in the passage, the tallest Ferris wheel in the world is:

A Under 250 feet tall.

B Between 250 and 400 feet tall.

C Between 250 and 500 feet tall.

D Between 500 and 750 feet tall.

E Over 750 feet tall.

6. What does the heading: **'They Keep Reaching Higher and Higher'** suggest?

A That Ferris wheels have technology within them to make them grow.

B That Ferris wheels may be even taller in the future as technology improves.

C That Ferris wheels are the tallest structures in the world.

D That children can now reach the top of Ferris wheels.

E That Ferris wheels are now the main attraction at all amusement parks.

7. What does the author advise you to do at the end of the passage?

A Ride the Ferris wheel next time you visit an amusement park.

B Invest in technology to improve Ferris wheels.

C Visit the tallest Ferris wheel in the world.

D Look up at the tallest Ferris wheel.

E Avoid amusement parks that have a Ferris wheel.

Spelling: Silent Letters

The words below each have a silent letter in them. Choose the silent letter from each word and mark it on your answer sheet.

8. scenery

A. s B. c C. e D. n E. r

9. design

A. d B. e C. s D. i E. g

Similes, Metaphors & Personification

In the questions below, the sentences contain either a simile, a metaphor or personification. Choose the best explanation for the simile, metaphor or personification. If there is no simile, metaphor or personification, mark N on your answer grid.

10. He is a shining star.

A. He has very shiny skin.

B. His clothes glow in the dark.

C. He is very polite and positive.

D. He is misbehaving and rude.

11. The light danced on the surface of the water.

A. The sunlight is reflecting off the water, making it sparkle.

B. The sun is having dance lessons in the water.

C. The light is plunging into the water and making it bright.

D. The light is making the water rough and choppy.

12. The sky was as dark as coal.

A. The sky was completely black, without any light.

B. The sky was full of stars, shining brightly.

C. The sky was a mixture of light and dark colours.

D. The sky was a bright blue colour.

Identify the part of the sentence that contains the **object**. If there is no object, mark N on your answer sheet.

13. Joe played his first game of rugby since breaking his arm.

A	B	C	D	N

Identify the part of the sentence that contains the **subordinate clause**. If there is no subordinate clause, mark N on your answer sheet.

14. On sports day Freddie won a medal for the race although he didn't win.

A	B	C	D	N

Identify the part of the sentence that contains the **adverbial**. If there is no adverbial, mark N on your answer sheet.

15. Bobbi eats toast and jam for their breakfast every day.

A	B	C	D	N

Identify the part of the sentence that contains the **relative pronoun**. If there is no relative pronoun, mark N on your answer sheet.

16. Can you take me to gymnastics, which is in the next village?

A	B	C	D	N

 © Explore Learning GL Levels 4-6 Test Book

INTERIM TEST 3 – VR

- Interim Test 3 – VR test includes 20 questions.
- You have **10 minutes** to complete this test.
- Answers should be marked on the answer sheet provided on Page 70, not on the test paper.

There are three pairs of words. Complete the third pair so they have the same connection as the first two pairs.

1. (eager, age) (start, tar) (tower, _____)

A. owe B. tow C. row D. too E. rot

2. (robust, sob) (rather, eat) (beasts, _____)

A. bat B. tab C. tea D. set E. beat

A four-letter word is hidden at the end of one word and the beginning of the next word in the sentence. Find the pair of words that contains the hidden word.

3. The local milkman is very busy.

A. The local B. local milkman C. milkman is D. is very E. very busy

The three words in the second group should go together in the same way as the three in the first group. Choose the missing word.

4. agency (change) banish / entity (____) enable

A. ninety B. talent C. tenant D. neaten E. niblet

Find the number that will complete the sum correctly.

5. 33 ÷ 11 + 15 = 56 - (____)

A. 36 B. 38 C. 34 D. 37 E. 39

The three numbers in each group are related to each other in the same way as the other two groups. Find the number that completes the last group.

6. (3, [10] , 1) (2, [11] , 5) (3, [_] ,4)

A. 11 B. 12 C. 14 D. 7 E. 13

7. (6, [10] , 14) (12, [17] , 22) (9, [ ] ,23)

A. 14 B. 16 C. 32 D. 18 E. 7

8. (2, [8] , 2) (3, [9] , 1) (1, [_] , 6)

A. 12 B. 7 C. 5 D. 8 E. 6

There are two pairs of words. You must select a word from the options below that will go equally well with both pairs.

9. (perfume, scent) (anger, infuriate)

A. smell B. crazy C. floral D. fragrance E. incense

The words below are a jumbled sentence with one extra word. Identify the superfluous word from the sentence.

10. peanut toast one I butter on my like

A. peanut B. toast C. one D. butter E. like

11. moor pouring ran mud the I rain over the in

A. moor B. pouring C. ran D. mud E. over

12. read had I time I music to wish more

A. read B. had C. time D. music E. more

Two words have had one letter removed and their remaining letters mixed up. The same letter has been removed from both words. Unscramble the letters and work out which letter is missing.

13. The atrwe kept the tips from their htfs at the restaurant.

A. i B. e C. w D. d E. v

14. If we bniome the ingredients we will be able to make the aesk.

A. e B. c C. b D. s E. m

The alphabet is given to help you. Find the pair of letters that continues the series in the most sensible way. Choose one pair from the answers below.

A B C D E F G H I J K L M N O P Q R S T U V W X Y Z

15. AE BF CG DH EI

A. SB B. FG C. GH D. AR E. FJ

16. AC DD GF JI MM

A. PR B. MO C. NN D. ON E. PQ

Three of the **five** words listed below are related in some way. Find the **two** words that do not go with these three.

17. (calf, cow, puppy, dog, kitten)

A. calf B. cow C. puppy D. dog E. kitten

A B C D E F G H I J K L M N O P Q R S T U V W X Y Z

18. If the code for MEANT is JCBQX, what does BYUHR mean?

A. AGENT B. EATEN C. TAKEN D. TALES E. ENACT

19. If MGEAX means LEASH, what does XJETU mean?

A. WHILE B. WHEEL C. WHALE D. WHOLE E. WELSH

20. There are four words below and only three codes provided. Three of the four words are given in code. The codes are not written in the same order as the words. What is the word for the code 16432?

AMUSE PAUSE CAUSE SPACE

15632 36412 56412

A. CASES B. PAINT C. LONER D. PEACH E. SAUCE

END OF INTERIM PAPER 3 VR

INTERIM TEST 3 – NVR

- Interim Test 3 – NVR test includes 16 questions.
- You have **10 minutes** to complete this test.
- Answers should be marked on the answer sheet provided on Page 71, not on the test paper.

Look at the folded piece of paper with holes punched in it. Which option shows what the paper will look like when it is unfolded?

1.

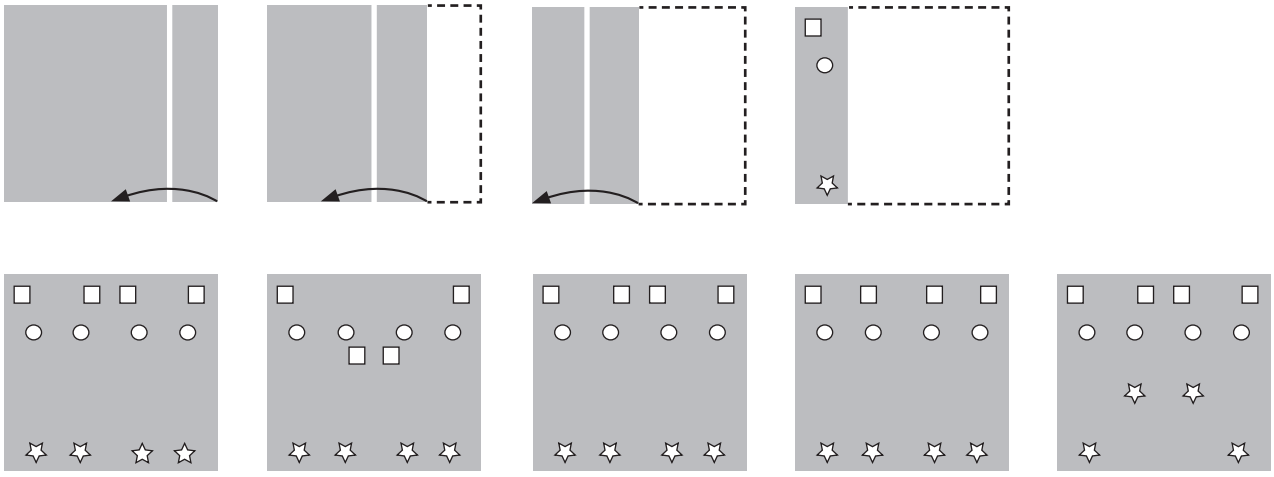

A B C D E

2.

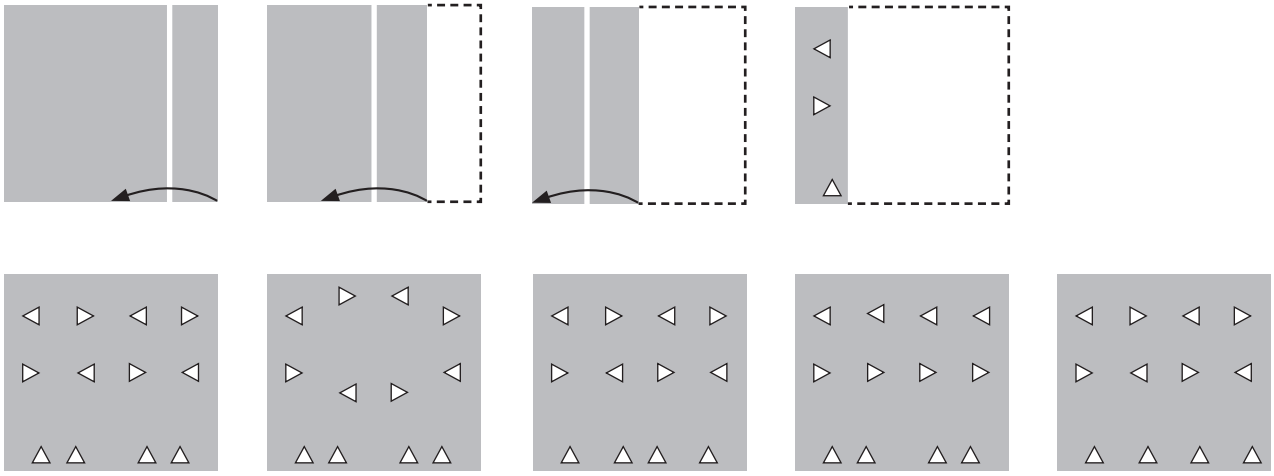

A B C D E

3.

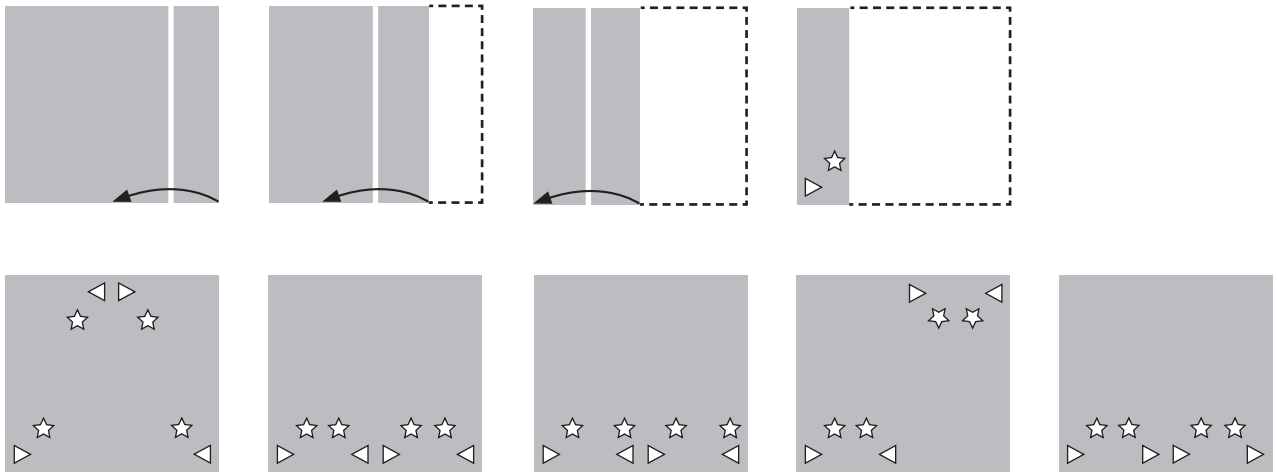

A B C D E

4.

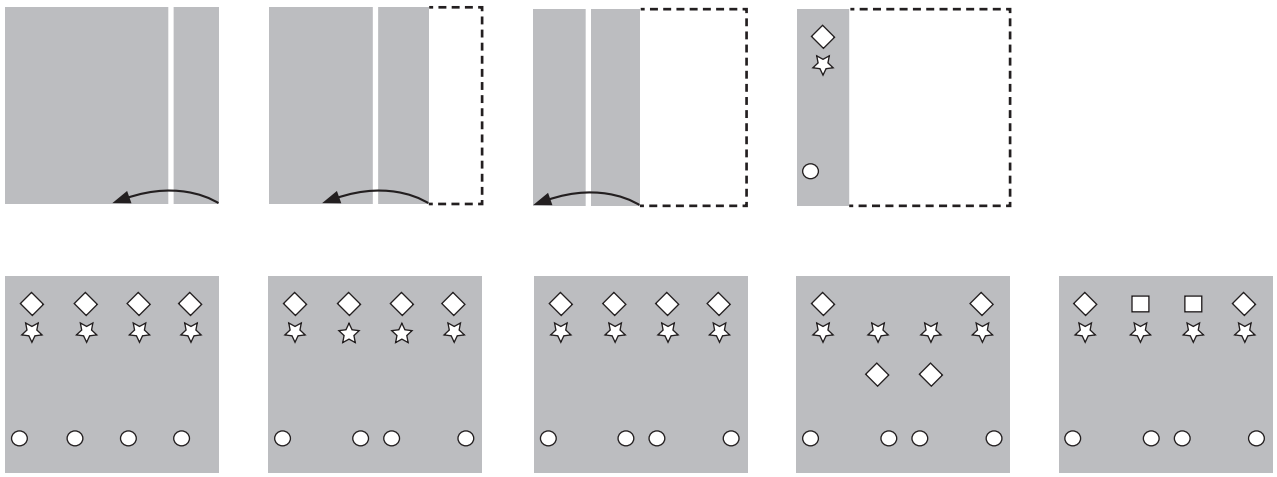

A B C D E

In the questions below, look at the shape on the left. Identify the identical shape on the right. Mark your answer on the answer sheet.

5.

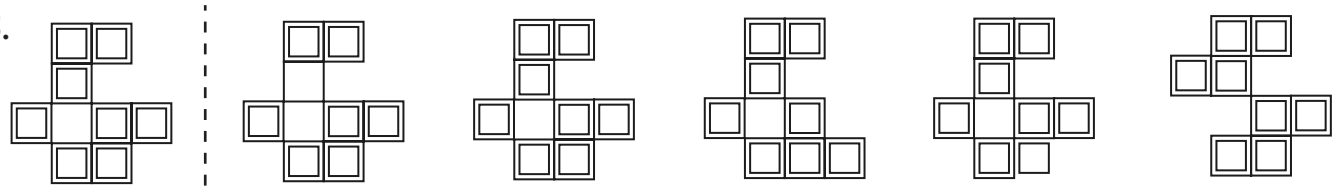

A B C D E

6.

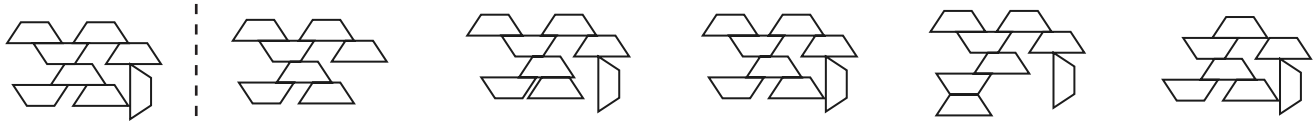

A B C D E

7.

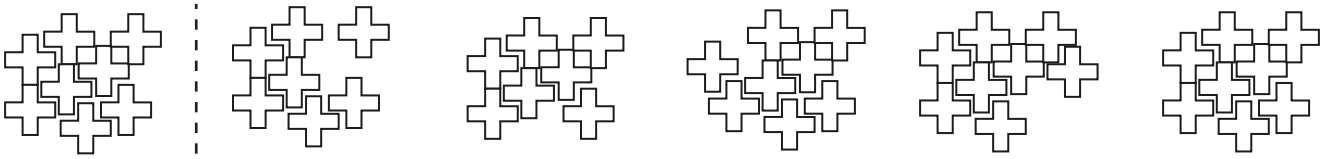

A B C D E

8.

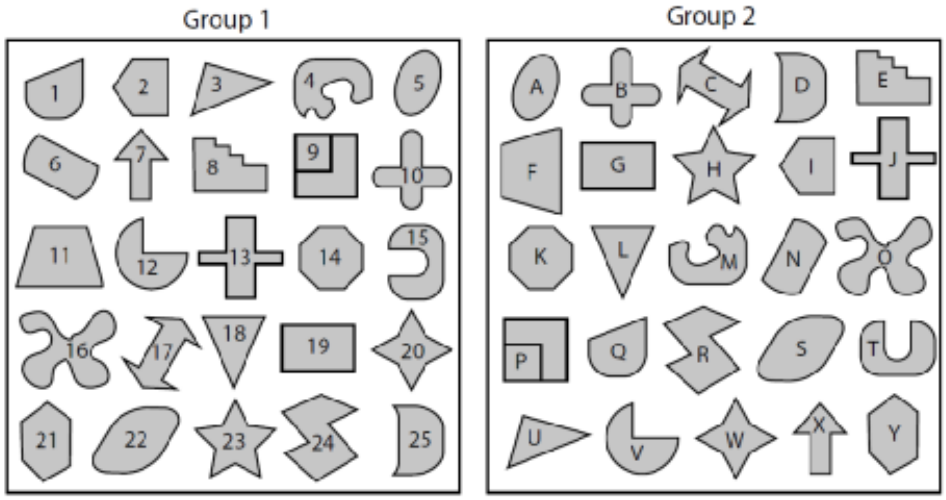

Which shape in Group 2 corresponds to shape number 3 from Group 1?

A. Y B. L C. U D. J E. D

9.

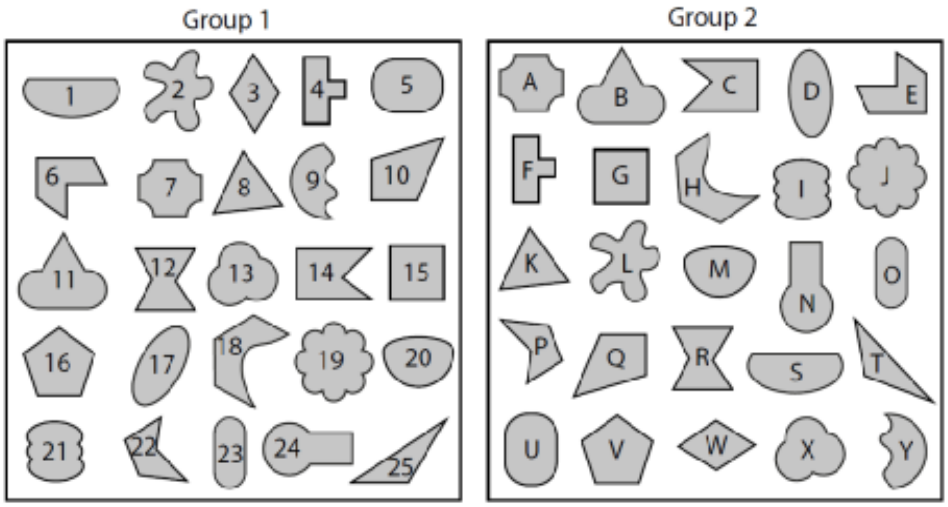

Which shape in Group 2 corresponds to shape number 21 from Group 1?

A. I B. J C. L D. X E. Y

10.

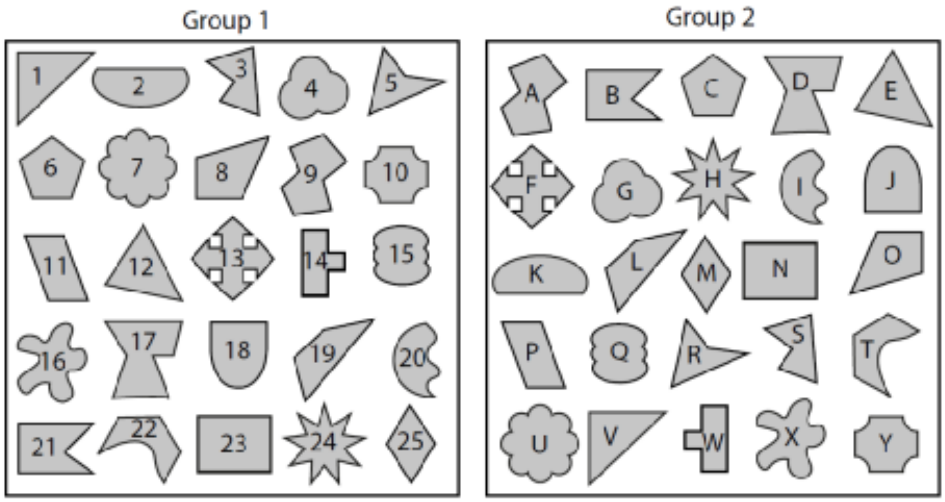

Which shape in Group 2 corresponds to shape number 14 from Group 1?

A. R B. F C. I D. W E. T

On the left of each question, there are five triangles arranged in order. One of these triangles has been left empty.

Decide which of the five triangles on the right should take the place of the empty triangle and mark its letter on your answer sheet.

11.

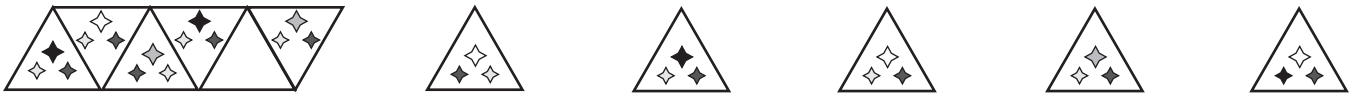

A B C D E

12.

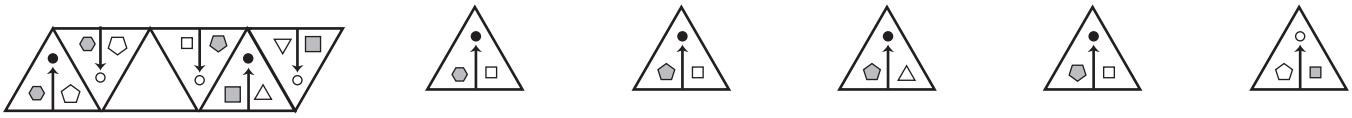

A B C D E

13.

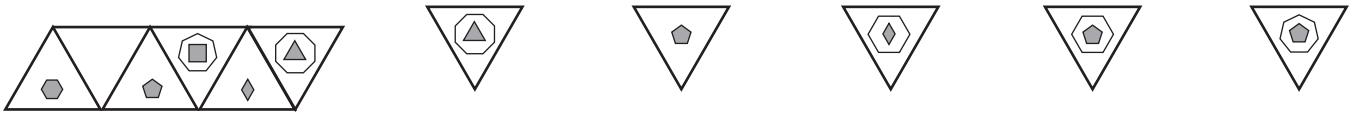

A B C D E

In each question, there are two large triangles, each made up of four small triangles. One of the small triangles has been left empty.

Decide which of the five figures should fill the empty triangle and mark its letter on your answer sheet.

14.

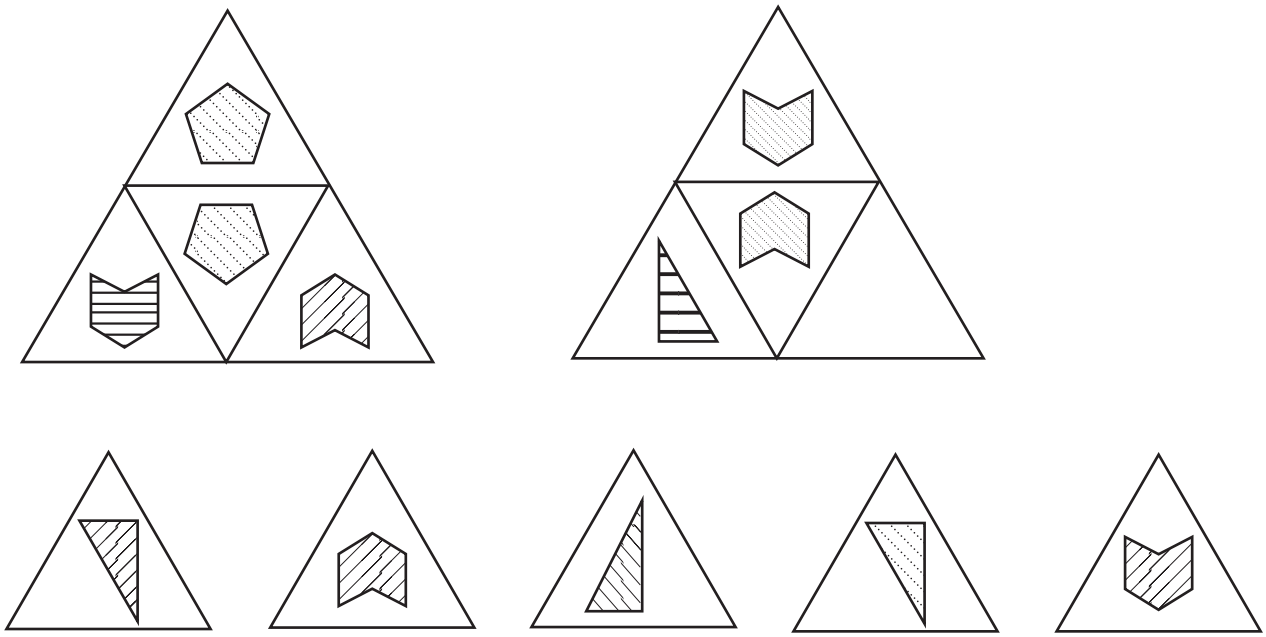

A B C D E

15.

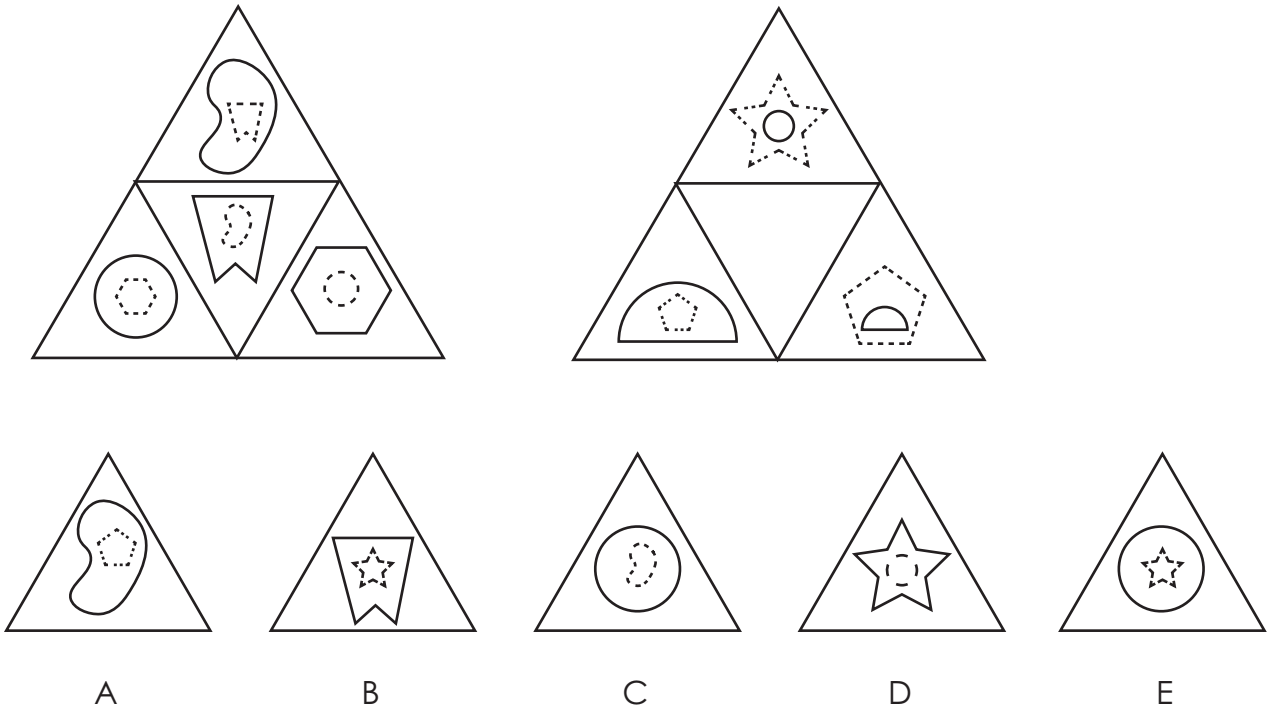

16.

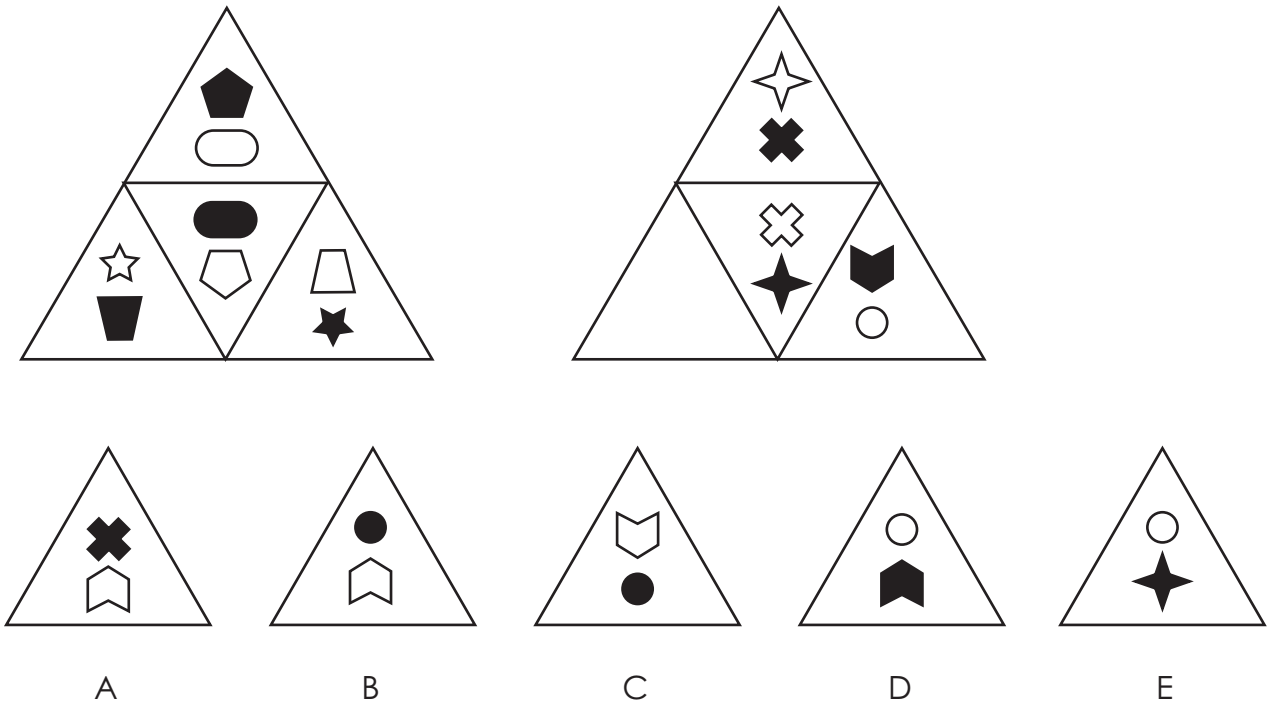

END OF INTERIM PAPER 3 NVR

 © Explore Learning GL Levels 4-6 Test Book

Interim Test 3 Answer Sheets

- Answer sheets are perforated.
- Rip these pages out and complete them alongside your test questions.
- All answers should be marked with a thin horizontal line on the answer sheet and not on the test paper.

Interim Test 3 Maths – Answer Sheet

Candidate's Name:

DATE OF TEST					
Day		Month		Year	

School Name:

DATE OF BIRTH					
Day		Month		Year	

Please mark the boxes with a thin horizontal line like this ▬. Rub out mistakes thoroughly.

1	2	3	4	5
A ▭	A ▭	A ▭	A ▭	A ▭
B ▭	B ▭	B ▭	B ▭	B ▭
C ▭	C ▭	C ▭	C ▭	C ▭
D ▭	D ▭	D ▭	D ▭	D ▭
E ▭	E ▭	E ▭	E ▭	E ▭

6	7	8	9	10
A ▭	A ▭	A ▭	A ▭	A ▭
B ▭	B ▭	B ▭	B ▭	B ▭
C ▭	C ▭	C ▭	C ▭	C ▭
D ▭	D ▭	D ▭	D ▭	D ▭
E ▭	E ▭	E ▭	E ▭	E ▭

11	12	13	14	15
A ▭	A ▭	A ▭	A ▭	A ▭
B ▭	B ▭	B ▭	B ▭	B ▭
C ▭	C ▭	C ▭	C ▭	C ▭
D ▭	D ▭	D ▭	D ▭	D ▭
E ▭	E ▭	E ▭	E ▭	E ▭

 © Explore Learning GL Levels 4-6 Test Book

Interim Test 3 English – Answer Sheet

Candidate's Name:

DATE OF TEST		
Day	Month	Year

School Name:

DATE OF BIRTH		
Day	Month	Year

Please mark the boxes with a thin horizontal line like this ▬. Rub out mistakes thoroughly.

The Incredible Machine

1	2	3	4	5
A	A	A	A	A
B	B	B	B	B
C	C	C	C	C
D	D	D	D	D
E	E	E	E	E

6	7
A	A
B	B
C	C
D	D
E	E

Spellings: Silent Letters

8	9
A	A
B	B
C	C
D	D
E	E

Similes, Metaphors & Personification

10	11	12
A	A	A
B	B	B
C	C	C
D	D	D
N	N	N

Grammar

13	14	15	16
A	A	A	A
B	B	B	B
C	C	C	C
D	D	D	D
N	N	N	N

Interim Test 3 VR – Answer Sheet

Candidate's Name:

School Name:

DATE OF TEST					
Day		Month		Year	

DATE OF BIRTH					
Day		Month		Year	

Please mark the boxes with a thin horizontal line like this ▬. Rub out mistakes thoroughly.

1 A B C D E	**2** A B C D E	**3** A B C D E	**4** A B C D E	**5** A B C D E	**6** A B C D E
7 A B C D E	**8** A B C D E	**9** A B C D E	**10** A B C D E	**11** A B C D E	**12** A B C D E
13 A B C D E	**14** A B C D E	**15** A B C D E	**16** A B C D E	**17** A B C D E	**18** A B C D E
19 A B C D E	**20** A B C D E				

 © Explore Learning GL Levels 4-6 Test Book

Interim Test 3 NVR – Answer Sheet

Candidate's Name:

School Name:

DATE OF TEST					
Day		Month		Year	

DATE OF BIRTH					
Day		Month		Year	

Please mark the boxes with a thin horizontal line like this ▬. Rub out mistakes thoroughly.

1	A	B	C	D	E
2	A	B	C	D	E
3	A	B	C	D	E
4	A	B	C	D	E
5	A	B	C	D	E
6	A	B	C	D	E
7	A	B	C	D	E
8	A	B	C	D	E
9	A	B	C	D	E
10	A	B	C	D	E
11	A	B	C	D	E
12	A	B	C	D	E
13	A	B	C	D	E
14	A	B	C	D	E
15	A	B	C	D	E
16	A	B	C	D	E

SELF REFLECTION

Take some time to reflect on your review test experience. Although they may sometimes feel stressful, exams can also be valuable learning opportunities.

Your preparation

How confident did you feel going into the exam?

Did you prepare / revise for the test in any way?

Your performance

Did you understand and follow the instructions given for the exam? ☐ yes ☐ no

Did you have enough time to answer all the questions in the exam? ☐ yes ☐ no

Which topics were you most confident answering?

Which topics were you least confident answering?

What emotions did you feel during the exam?

What might you do differently next time?

In preparation for your next exam, write down one thing you will keep doing and one thing you will change for next time.

Keep	Change

 © Explore Learning GL Levels 4-6 Test Book

Mock Paper A – Maths

Read the instructions carefully.

1. This is a multiple-choice paper in which you have to mark your answer to each question on the separate answer sheet.
2. Draw a firm line clearly through the rectangle next to your answer like this ▬. If you make a mistake, rub it out completely and put in your new answer.
3. You will have **50 minutes to answer 50 questions.**
4. You may find some of the questions difficult. If you cannot do a question, do not waste time on it, but go on to the next questions. If you are not sure of an answer, choose the one you think is best.
5. Work as quickly and as carefully as you can.
6. Make sure you can see a clock.
7. Allocate enough time to check your answers at the end.

1. Mr Wiggin's supermarket bill is £22.38. At the checkout the bill is reduced by £1.77 by using a voucher. What is the new amount he has to pay?

A. £24.15 B. £22.16 C. £20.61 D. £24.51 E. £20.16

2. Which number is divisible by both 6 and 9?

A. 6 B. 16 C. 18 D. 24 E. 30

3.

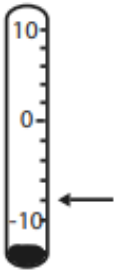

Look at this thermometer. What temperature does the arrow point to in Celsius?

A. 12º B. 8º C. -9º D. 9º E. -8º

4. On Tuesday night at 7pm there were 167 people in the Olympiad Sports Hall. 102 people came by car. The rest walked or got the bus. How many walked or got the bus in total?

A. 270 B. 67 C. 102 D. 65 E. 167

5. Light bulbs cost 79p each. How much will 6 light bulbs cost?

A. 69p B. £4.74 C. £2.37 D. £4.47 E. £3.95

6. Which of the letters below has 2 lines of symmetry?

A. S B. A C. T D. X E. N

7. Laura is decorating cupcakes. She needs 36 chocolate sprinkles per cupcake. How many sprinkles does she need for 100 cupcakes?

A. 3,600 B. 36,000 C. 360 D. 7,200 E. 360,000

8. The local library is moving into a new building. Each packing box holds 80 books. They have 780 books in the non-fiction section. How many boxes will they need?

A. 9 B. 10 C. 11 D. 70 E. 80

9. Chandni has one £2 coin, two £1 coins, three 50 pence coins, four 5 pence coins and three pennies. How much money does she have altogether?

A. £7.73 B. £6.20 C. £5.93 D. £5.53 E. £5.73

10. What is the numeral for eight hundred and seventy-two thousand?

A. 872,000 B. 87,200 C. 8,720 D. 8,720,000 E. 872

11. What is 4^3 equivalent to?

A. 4 × 3 B. 3 × 3 × 3 × 3 C. 4 × 4 × 4 D. 100 E. 4 × 3 × 3

12. At a pie-eating contest, each of the 9 contestants ate ⅓ of a huge pie each. How many pies were eaten in total?

A. 1 B. 2 C. 3 D. 5 E. 9

13. Complete the sequence: 12, 24, ___, 48, 60, 72.

A. 28 B. 30 C. 34 D. 36 E. 40

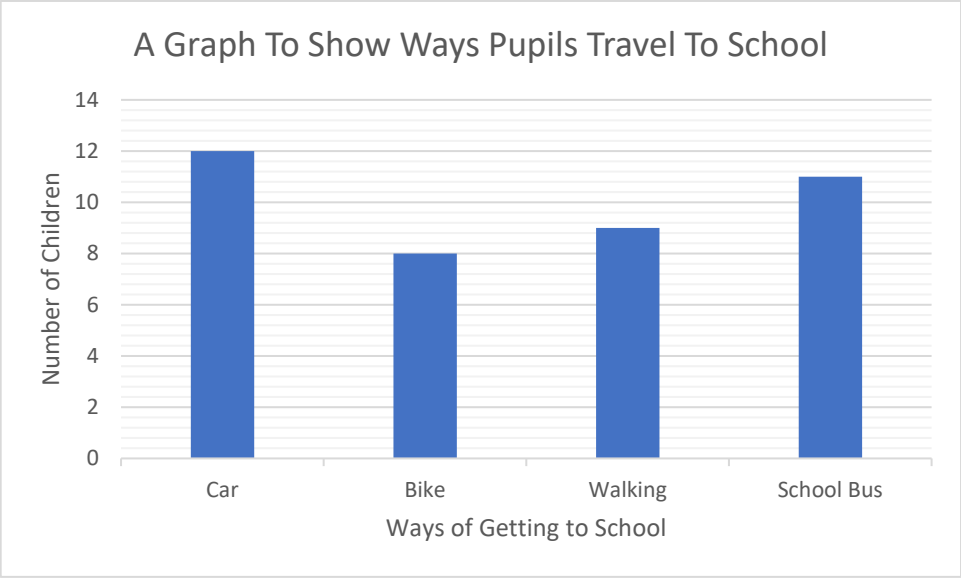

As part of a school's safety campaign, children in a class were asked how they got to school.

14. How many children got the school bus?

A. 12 B. 8 C. 9 D. 10 E. 11

15. What was the total number of children surveyed?

A. 40 B. 32 C. 38 D. 43 E. 47

16. When surveyed the following year, double the amount of children walked to school. How many children is that?

A. 16 B. 18 C. 19 D. 15 E. 20

17. When every box is filled in on this grid, each row, each column and each diagonal adds up to 15. Which number should be in the box with the question mark?

2	9	4
	1	?

A. 5 B. 7 C. 11 D. 10 E. 8

18.

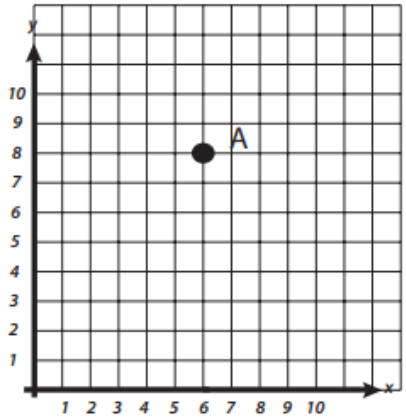

Give the coordinates of point A on the grid below

A. (5,7) B. (6,6) C. (6,8) D. (8,6) E. (8,5)

19.

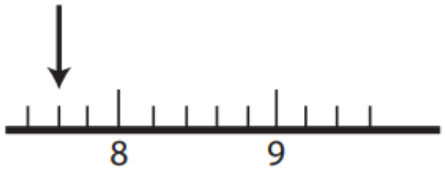

What number is shown on the number line below?

A. 7.8 B. 7.3 C. 8.6 D. 7.6 E. 8.8

20. These are the months of the year:

January	February	March	April
May	June	July	August
September	October	November	December

What fraction of the months end with the letter Y?

A. ⅓ B. ½ C. ⅕ D. ⅙ E. ⅔

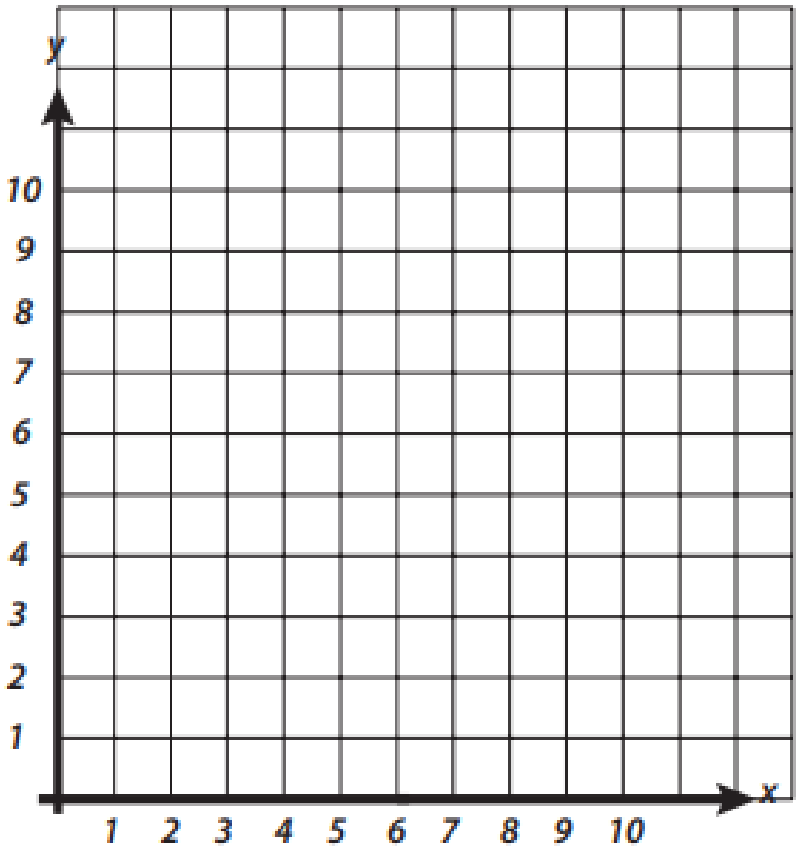

Use the graph below to answer questions 21 and 22.

Plot and name the coordinates: A (2,2) B (4,5) C (7,5) D (9,2). Join the points.

21. What is the name of the shape you have drawn?

A. rectangle B. square C. trapezium D. parallelogram E. rhombus

22. Which of the following statements is correct about the shape you have just drawn?

A. Line AB is perpendicular to Line CD.

B. Line AD is parallel to Line BC.

C. Line AD is perpendicular to Line BC.

D. Line AB is a horizontal line.

E. Line BC is the same length as Line AD.

23. 200 families visit an adventure park. ⅖ of them pay by card. How many families is that?

A. 40 B. 100 C. 50 D. 120 E. 80

24.

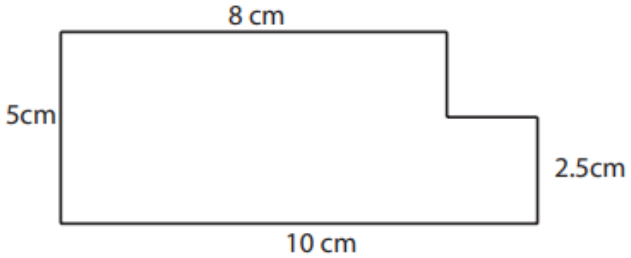

What is the perimeter of the shape below?

A. 25.5cm B. 28cm C. 30cm D. 36cm E. 30cm²

25. What is the area of the shape above?

A. 45cm² B. 30cm² C. 40cm D. 45cm E. 40cm²

26.

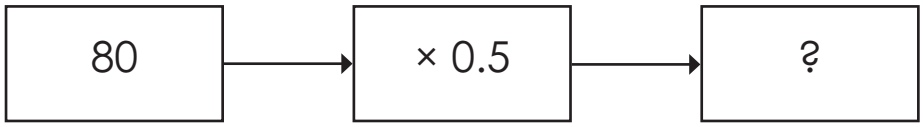

Complete the function machine below

A. 160 B. 80 C. 20 D. 40 E. 60

27.

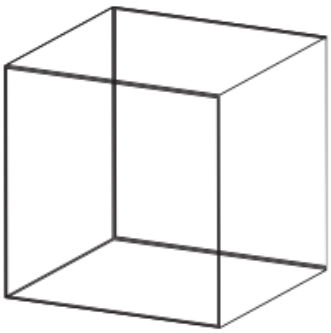

How many faces and edges does this cube have?

A. 4 faces, 8 edges.

B. 6 faces, 12 edges.

C. 8 faces, 12 edges.

D. 6 faces, 10 edges.

E. 6 faces, 14 edges.

28. Abi, Belinda, Carol and Diane are all sisters. Diane is the eldest by 2 years and is also double the age of Belinda, the youngest sister. Carol is 10, which is 4 years older than Belinda. Abi is 7. Which statement is true?

A. Diane is the youngest.

B. Belinda is older than Abi.

C. Diane is 12 years old.

D. Abi is 10.

E. Carol is 4 years old.

29.

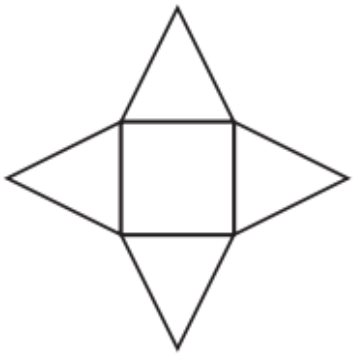

The image below is the net for which shape?

A. cuboid B. square-based pyramid C. hexagonal prism D. cube E. cylinder

30. Which shape does not have reflectional symmetry?

A. 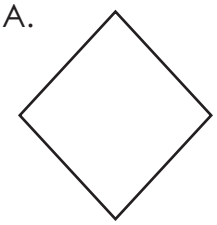

B. 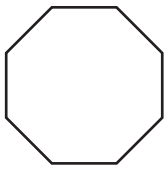

C. 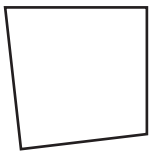

D. 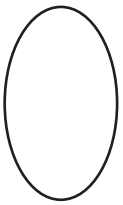

E. 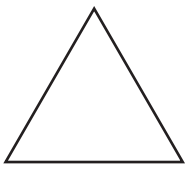

31. Which of these numbers is not a multiple of 7?

A. 35 B. 84 C. 62 D. 77 E. 21

32. Solve the equation: $5x + y = z$ $z = 110$ $y = 10$ $x = ?$

A. 10 B. 15 C. 18 D. 20 E. 22

33. Which is the equivalent ratio to 3:36?

A. 2:10 B. 1:18 C. 6:60 D. 4:5 E. 1:12

34. Which has the largest value?

A. 10% of 100 B. 90% of 40 C. 25% of 80 D. 75% of 60 E. 20% of 50

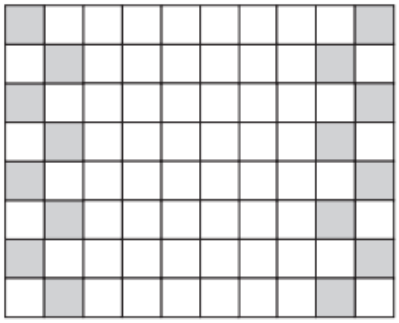

Use the image below to answer questions 35 and 36.

35. What is the area of the whole shape above?

A. 90cm² B. 80cm² C. 85cm² D. 80cm E. 70cm²

36. What percentage of the shape above is shaded grey?

A. 10% B. 5% C. 18% D. 15% E. 20%

37. The product of two numbers is 44. The difference between the two numbers is 20. What are the two numbers?

A. 2 and 22 B. 4 and 24 C. 2 and 20 D. 0 and 20 E. 8 and 28

38. The table below shows the number of miles covered each day on a walking tour of the Scottish Highlands.

Day	Number of miles
Mon	?
Tues	6
Wed	6
Thurs	5
Fri	6
Sat	4
Sun	3

The mean is 5. The mode is 6. How many miles did they walk on Monday?

A. 4 B. 6 C. 7 D. 5 E. 3

39. Complete the following equation.

$25 \times 5 - 20 = 10 \times y + 5$ $\quad y =$

A. 10 B. 16 C. 12 D. 8 E. 14

40. Approximately how much water would you need to fill an average bath?

A. 80 centilitres B. 800 litres C. 80 litres D. 8,000 litres E. 8,000 millilitres

Below are the results of a group in a science test.

77%	45%	66%	75%	90%	81%	69%	88%

41. What is the range of the results shown?

A. 24 B. 43 C. 42 D. 45 E. 34

42. If the pass mark for the group above is 70%, what fraction of the group passed the test?

A. ½ B. ¼ C. ¾ D. ⅓ E. ⅝

43. Cups cost £2.25 and spoons cost £0.50. How much will Jasleen need to pay altogether to get 8 of each?

A. £20 B. £22 C. £22.50 D. £24.50 E. £23

44. Which of the numbers below has the lowest value?

A. 82.35 B. 82.035 C. 82.305 D. 82.005 E. 82.03

45. The temperature yesterday lunchtime was 4°C. Last night at its coldest point the temperature had fallen by 11°C. What was the lowest temperature last night?

A. -11°C B. 7°C C. -7°C D. 4°C E. -4°C

46. There are 640 scouts in the town of Gwentle. ⅝ of the scouts have camped out at night. How many of the scouts haven't?

A. 240 B. 120 C. 400 D. 200 E. 320

47. A bus due to arrive at 10:20a.m. is 14 minutes late on Monday. The bus arrives a further 14 minutes late per day. What time does the bus arrive on Friday?

A. 11:30am B. 10:50am C. 11:30pm D. 10:40am E. 10:54am

48.

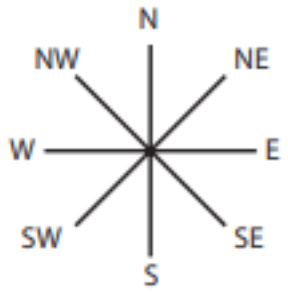

If you are facing NE and you turn 90º clockwise, in which direction are you facing now?

A. NW B. NE C. N D. SE E. S

49. What is the square root of 64?

A. 4 B. 7 C. 8 D. 9 E. 12

50.

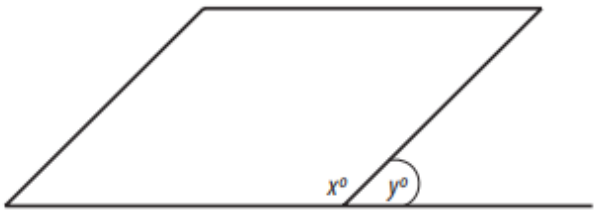

The parallelogram below has two angles marked. If x measures 125º, what is the size of angle y?

A. 45º B. 25º C. 10º D. 125º E. 55º

END OF TEST

 © Explore Learning GL Levels 4-6 Test Book

Mock Paper A Maths – Answer Sheet

Candidate's Name:

DATE OF TEST					
Day		Month		Year	

School Name:

DATE OF BIRTH					
Day		Month		Year	

Please mark the boxes with a thin horizontal line like this ▬. Rub out mistakes thoroughly.

1 A B C D E	**2** A B C D E	**3** A B C D E	**4** A B C D E	**5** A B C D E
6 A B C D E	**7** A B C D E	**8** A B C D E	**9** A B C D E	**10** A B C D E
11 A B C D E	**12** A B C D E	**13** A B C D E	**14** A B C D E	**15** A B C D E
16 A B C D E	**17** A B C D E	**18** A B C D E	**19** A B C D E	**20** A B C D E
21 A B C D E	**22** A B C D E	**23** A B C D E	**24** A B C D E	**25** A B C D E

26	**27**	**28**	**29**	**30**
A	A	A	A	A
B	B	B	B	B
C	C	C	C	C
D	D	D	D	D
E	E	E	E	E
31	**32**	**33**	**34**	**35**
A	A	A	A	A
B	B	B	B	B
C	C	C	C	C
D	D	D	D	D
E	E	E	E	E
36	**37**	**38**	**39**	**40**
A	A	A	A	A
B	B	B	B	B
C	C	C	C	C
D	D	D	D	D
E	E	E	E	E
41	**42**	**43**	**44**	**45**
A	A	A	A	A
B	B	B	B	B
C	C	C	C	C
D	D	D	D	D
E	E	E	E	E
46	**47**	**48**	**49**	**50**
A	A	A	A	A
B	B	B	B	B
C	C	C	C	C
D	D	D	D	D
E	E	E	E	E

 © Explore Learning GL Levels 4-6 Test Book

SELF REFLECTION

Take some time to reflect on your review test experience. Although they may sometimes feel stressful, exams can also be valuable learning opportunities.

Your preparation

How confident did you feel going into the exam?

Did you prepare / revise for the test in any way?

Your performance

Did you understand and follow the instructions given for the exam? ☐ yes ☐ no

Did you have enough time to answer all the questions in the exam? ☐ yes ☐ no

Which topics were you most confident answering?

Which topics were you least confident answering?

What emotions did you feel during the exam?

What might you do differently next time?

In preparation for your next exam, write down one thing you will keep doing and one thing you will change for next time.

Keep	Change

Mock Paper A – English

Read the instructions carefully.

1. You have a passage to read and then answer some questions about it. You can look back at the passage to check your answers as many times as you want.
2. There are three sections of spelling, punctuation and grammar exercises to do.
3. This is a multiple-choice paper in which you have to mark your answer to each question on the separate answer sheet.
4. Draw a firm line clearly through the rectangle next to your answer like this ▬ . If you make a mistake, rub it out completely and put in your new answer.
5. You have **50 minutes to answer 56 questions.**
6. You may find some of the questions difficult. If you cannot do a question, do not waste time on it, but go on to the next questions. If you are not sure of an answer, choose the one you think is best.
7. Work as quickly and as carefully as you can.
8. Make sure you can see a clock.
9. Allocate enough time to check your answers at the end.

 © Explore Learning GL Levels 4-6 Test Book

Read the extract then answer the questions that follow.

Schools' Step-By-Step Guide to Fairtrade

Fairtrade is a way of buying and selling products that help make the world a better place. It is a system that ensures that the people who produce the products we buy are treated fairly. It started in the 1960s when people became concerned about the way farmers and workers were being treated in developing countries. Fairtrade helps these farmers and workers get a fair price for their products, so they can have better working conditions and a better life for themselves and their families. When a product is labelled as 'Fairtrade', it means that the farmers or workers who produced it were paid a fair price for their work. This price is determined by the Fairtrade organisation, and it takes into account the cost of living in that country. Fairtrade also ensures that the workers have safe working conditions and that they are not being exploited. According to the Fairtrade Foundation's annual report for 2019–2020, sales of Fairtrade products in the UK reached £1.7 billion, representing a 20% increase from the previous year. We've made a great start towards a better trade system for farmers in the developing world. But we've still got a long way to go, and we need more people to come with us in making the small steps towards a fairer world.

The World's Biggest Fairtrade Breakfast

Did you know that your breakfast has travelled a long way before it reaches your plate? Every year, people all over the world come together to celebrate Fairtrade by participating in the 'World's Biggest Fairtrade Breakfast'. This event is a way for people to enjoy a delicious breakfast while supporting Fairtrade products. By participating in this event, people can show their support for Fairtrade and help raise awareness about the importance of fair trade practices. World Fair Trade Day is the annual celebration for the whole Fairtrade movement internationally and is held on the second Saturday in May every year. We will be taking part in the World's Biggest Fairtrade Breakfast and we hope you will too! Start your day of Fairtrade as soon as you get up, with as many Fairtrade products as possible for breakfast! You could include products such as Fairtrade certified coffee, tea, sugar, juice, jams, chocolate spread and honey.

Fairtrade in School

Fairtrade is not only important for farmers and workers in developing countries but also for students like you! Many schools across the world have become Fairtrade schools, which means they have made a commitment to support Fairtrade products. By supporting Fairtrade in schools, students can help promote fairness, social responsibility and sustainable farming practices. School uniforms are a requirement for many students around the world, but have you ever thought about where they come from? By choosing to buy Fairtrade school uniforms, we can ensure that the cotton used to make them was produced in a fair and sustainable way. Cotton is one of the most widely traded commodities in the world, but cotton farmers often face challenges in getting a fair price for their products. Many cotton farmers live in developing countries and approximately 75% live in poverty. Fairtrade helps cotton farmers to reduce their environmental impact and increase their yields. Due to the high demand for Fairtrade cotton, its cultivation uses about 50% of all chemical pesticides used in agriculture.

Some schools have even made a commitment to use Fairtrade uniforms, helping to create a more socially responsible and sustainable learning environment for students. School uniforms with Fairtrade cotton are now in many stores. But we can do more:

- Make a display about the difference Fairtrade makes to the lives of producers. Put it somewhere prominent so students, staff, parents / carers and visitors can see it.
- Ask your local uniform shop or retailer to stock Fairtrade cotton uniforms.
- Show them your school is interested in Fairtrade. You could do this with letters, a visit or even a presentation, to explain to them what Fairtrade means and how important it is to you.

Section 1

1. What is Fairtrade?

A A type of clothing brand.

B A sustainable farming practice.

C A movement promoting ethical trade.

D A type of coffee.

E A type of chocolate.

2. From what you have read, who does Fairtrade benefit?

A Shopkeepers

B Farmers in poor countries

C Factory owners

D Schools

E Developed countries

3. When did Fairtrade start?

A 1940s

B 1950s

C 1960s

D 1970s

E 1980s

4. According to the text, what does the Fairtrade organisation take into account when determining price?

A Cost of living in that country.

B How many farmers produce in that country.

C How ethical farmers' processes have been.

D The demand for the product they are pricing.

E How fairly the staff have been treated in production.

 © Explore Learning GL Levels 4-6 Test Book

5. According to the Fairtrade Foundation's annual report for 2019–2020, sales of Fairtrade products in the UK reached £1.7 billion. What percentage increase was this on the previous year?

A 5%

B 10%

C 15%

D 20%

E 25%

6. What is meant by 'your breakfast has travelled a long way before it reached your plate'? (Line 14)

A You live a long way from the supermarket.

B Your dining room is a long way from the fridge.

C The food is produced by farmers in developing countries miles away.

D Your supermarket home delivery takes a long time to arrive.

E You order food items that are delivered direct, from all around the world.

7. When is World Fair Trade Day?

A The second Saturday in May every year.

B Every Tuesday in May.

C The 5th of every month.

D The third Monday in March every year.

E The last day of June each year.

8. Which of these products is not listed in the text as being available under the Fairtrade mark?

A coffee

B tea

C sugar

D flour

E honey

9. Which material is described as 'one of the most widely traded commodities in the world'?

A silk

B cotton

C chocolate

D coffee

E school uniforms

10. How does Fairtrade help cotton farmers?

A By ensuring they have enough chemical pesticides.

B By ensuring they can make school uniforms.

C By ensuring they can participate in World Fairtrade Day.

D By ensuring they can continue to increase the price of cotton.

E By ensuring they receive a fair price for their cotton.

11. Use the context of the text to choose the most suitable definition for 'commodity'? (Line 31)

A material

B cotton

C farmer

D production

E essential

12. What percentage of cotton farmers live in poverty?

A 50%

B 75%

C 25%

D 10%

E 90%

 © Explore Learning GL Levels 4-6 Test Book

13. What does the term 'sustainable farming practices' mean?

A Farming practices that are harmful to the environment.

B Farming practices that are not economically viable.

C Farming practices that meet the needs of the present without compromising the ability of future generations to meet their own needs.

D Farming practices that are not compatible with modern technology.

E Farming practices that do not consider the impact on local communities.

14. Which of these is not a step the article recommends that schools take to encourage buying Fairtrade cotton?

A Make a display about Fairtrade.

B Force all parents / carers to buy only Fairtrade uniforms.

C Give a presentation on Fairtrade.

D Ask local uniform shops to stock Fairtrade cotton uniforms.

E Write letters on Fairtrade.

15. What type of writing is this extract?

A Fiction

B Autobiography

C Fairy tale

D Informative text

E Fable

16. Which of these words is a synonym for 'annual'? (Line 19)

A yearly

B weekly

C daily

D monthly

E every other year

17. Use the context of the text to choose the best definition for 'yields'. (Line 34)

A revenue

B crops

C produce

D money

E reputation

18. In the context of the extract, which of the words below is the closest synonym for 'cultivate'?

A grow

B picked

C consumed

D sold

E retail

19. What is meant by 'put it somewhere prominent'? (Line 40)

A Put it somewhere high up.

B Make the font large.

C Make it brightly coloured.

D Put it somewhere lots of people will see.

E Put it in the middle of a display.

20. Who is the text written for?

A businesses

B schools

C after-school clubs

D adults

E school uniform shops

Section 2: Spelling

In these sentences there are some spelling mistakes. In each question there is either one mistake or no mistake. Find the group of words with the mistake in it and mark its letter on your answer sheet. If there is no mistake, mark N.

21. "Wear are you going at this time of night?" asked the police officer.

A	B	C	D	N

22. Sylvia has been the lead danser at the Lancet Dance School for 3 years.

A	B	C	D	N

23. The auther, Roald Dahl, wrote more than fifty books in his lifetime.

A	B	C	D	N

24. She had a mischievous sense of humour and a broad smile.

A	B	C	D	N

25. He started moving to the rhythm of the music, swaying across the room.

A	B	C	D	N

26. As winter hit, the trees started to loose their leaves.

A	B	C	D	N

27. At the farm, I saw horses poking there heads over their stable doors.

A	B	C	D	N

28. It's pouring down and I've forgotten my umbrella – what a nuisance!

A	B	C	D	N

29. I couldn't believe my luck – the offer was to good to refuse!

A	B	C	D	N

30. They booked an expensive Italian restarant to celebrate their anniversary.

A	B	C	D	N

31. February is the only month that can have 28 days.

A	B	C	D	N

32. Even though he was exhausted, he perseved and finished the marathon.

A	B	C	D	N

Section 3: Punctuation

In these sentences there are some punctuation errors. In each question there is either one mistake or one piece of missing punctuation. Find the group of words with the mistake in it and mark its letter on your answer sheet. If there is no mistake, mark N.

33. "Oli has a set routine in the morning" Mrs Davis explained to the dog walker.

A	B	C	D	N

34. We needed to buy bananas strawberries and yoghurt to make smoothies.

A	B	C	D	N

35. "Stop" cried the instructor. "You are too close to the edge of the cliff."

A	B	C	D	N

36. Why do airports pose a risk to our environment?

A	B	C	D	N

37. We're looking for a dog friendly hotel in the Lake District.

A	B	C	D	N

38. She is coming to our house after work around 5 o clock.

A	B	C	D	N

 © Explore Learning GL Levels 4-6 Test Book

39. Theyre planning a family holiday in Europe in the summer.

A	B	C	D	N

40. You are required to bring the following items, socks, hat and gloves.

A	B	C	D	N

41. I went to the cinema with Lara (my sister) to see the new action movie.

A	B	C	D	N

42. How many days are there in one year!

A	B	C	D	N

43. The dogs fur was dirty and matted after jumping in the pond.

A	B	C	D	N

44. We could go fishing on Saturday; you could borrow a rod from my dad.

A	B	C	D	N

Section 4: Grammar

Choose the correct word or short phrase to complete each sentence. Each sentence must make sense and use Standard English.

45. The hikers had _____ it was late before they had set off.

A. no B. now C. know D. known E. knowing

46. The dog was chasing _____ own tail.

A. it B. it's C. its D. is E. it is

47. Yesterday, Miles and his brother _____ like cat and dog.

A. fight B. fighted C. fought D. had fighted E. fught

48. Mount Everest is the _____ mountain in the world.

A. tall B. taller C. tallest D. most tall E. mostest tall

49. While the children were walking, _____ feet got wet in the puddles.

A. they B. theyre C. they're D. their E. its

50. The Christmas lights in town _____ going to be switched on on Saturday.

A. we're B. were C. where D. was E. will

Identify the part of the sentence that contains the **subject**.

51. The firefighter reached the scene in time to extinguish the fire.

A	B	C	D	E

52. After lunch, I will do some shopping for my elderly neighbours.

A	B	C	D	E

Identify the part of the sentence that contains a **preposition**.

53. Mr Patel poured the steaming hot chocolate into his flask.

A	B	C	D	E

54. We rode along the seashore on our new bicycles.

A	B	C	D	E

 © Explore Learning GL Levels 4-6 Test Book

Identify the part of the sentence that contains an **onomatopoeic word**.

55. The lightning flashed and the thunder rumbled in the distance.

A	B	C	D	E

56. He sprayed the paint evenly over the surface.

A	B	C	D	E

END OF TEST

Mock Paper A English – Answer Sheet

Candidate's Name:

DATE OF TEST					
Day		Month		Year	

School Name:

DATE OF BIRTH					
Day		Month		Year	

Please mark the boxes with a thin horizontal line like this ▬. Rub out mistakes thoroughly.

Section 1: Comprehension

1	**2**	**3**	**4**	**5**	**6**	**7**	**8**	**9**	**10**
A	A	A	A	A	A	A	A	A	A
B	B	B	B	B	B	B	B	B	B
C	C	C	C	C	C	C	C	C	C
D	D	D	D	D	D	D	D	D	D
E	E	E	E	E	E	E	E	E	E

11	**12**	**13**	**14**	**15**	**16**	**17**	**18**	**19**	**20**
A	A	A	A	A	A	A	A	A	A
B	B	B	B	B	B	B	B	B	B
C	C	C	C	C	C	C	C	C	C
D	D	D	D	D	D	D	D	D	D
E	E	E	E	E	E	E	E	E	E

Section 2: Spelling

21 A B C D N	**22** A B C D N	**23** A B C D N	**24** A B C D N	**25** A B C D N	**26** A B C D N
27 A B C D N	**28** A B C D N	**29** A B C D N	**30** A B C D N	**31** A B C D N	**32** A B C D N

Section 3: Punctuation

33 A B C D N	**34** A B C D N	**35** A B C D N	**36** A B C D N	**37** A B C D N	**38** A B C D N
39 A B C D N	**40** A B C D N	**41** A B C D N	**42** A B C D N	**43** A B C D N	**44** A B C D N

Section 3: Grammar

45 A B C D E	**46** A B C D E	**47** A B C D E	**48** A B C D E	**49** A B C D E	**50** A B C D E
51 A B C D E	**52** A B C D E	**53** A B C D E	**54** A B C D E	**55** A B C D E	**56** A B C D E

 © Explore Learning GL Levels 4-6 Test Book

SELF REFLECTION

Take some time to reflect on your review test experience. Although they may sometimes feel stressful, exams can also be valuable learning opportunities.

Your preparation

How confident did you feel going into the exam?

Did you prepare / revise for the test in any way?

Your performance

Did you understand and follow the instructions given for the exam? ☐ yes ☐ no

Did you have enough time to answer all the questions in the exam? ☐ yes ☐ no

Which topics were you most confident answering?

Which topics were you least confident answering?

What emotions did you feel during the exam?

What might you do differently next time?

In preparation for your next exam, write down one thing you will keep doing and one thing you will change for next time.

Keep	Change

Mock Paper A – VR

Read the instructions carefully.

1. This is a multiple-choice paper in which you have to mark your answer to each question on the separate answer sheet.
2. The paper contains a number of different types of question. Each question type starts with an explanation of what to do.
3. Some questions require more than one answer to be marked. Read the instructions carefully.
4. Draw a firm line clearly through the rectangle next to your answer like this ▬ . If you make a mistake, rub it out completely and put in your new answer.
5. You have **60 minutes to answer 80 questions.**
6. You may find some of the questions difficult. If you cannot do a question, do not waste time on it, but go on to the next questions. If you are not sure of an answer, choose the one you think is best.
7. Work as quickly and as carefully as you can.
8. Make sure you can see a clock.
9. Allocate enough time to check your answers at the end.

 © Explore Learning GL Levels 4-6 Test Book

In the questions below, move **one** letter from the word on the left to the word on the right, to create **two** new words. The letters **must not** be rearranged. Both new words must make sense. Choose the letter that moves.

1. greater father

A. g B. e C. a D. t E. r

2. swinging heat

A. w B. i C. n D. g E. n

3. cause bond

A. c B. a C. u D. s E. e

4. wheat shin

A. w B. h C. e D. a E. t

In the sentence below, one word in capitals has had **three consecutive letters taken out**. These three letters on their own make **one correctly spelt word**, without changing the order. Choose the three-letter word from the options below.

5. She was WING red wellington boots and a matching red hat.

A. ink B. eat C. has D. ear E. ash

6. The suitcase has a separate COMTMENT for valuable items.

A. par B. pat C. lip D. cap E. map

7. Some animals MIGE annually in search of food.

A. rip B. pat C. kit D. rat E. lap

Two words have had one letter removed and their remaining letters mixed up. The same letter has been removed from both words. Unscramble the letters and work out which letter is missing.

8. The team wedo the boat down the irev.

A. m B. s C. r D. n E. c

9. He oeipshd his aheter shoes until they shone.

A. g B. r C. u D. n E. l

10. The obcerb repaired the ehe on the broken boot.

A. m B. l C. h D. f E. r

In the questions below, find the number that continues the series in the most sensible way.

11. 12, 32, 44, 76, 120, ?

A. 196 B. 180 C. 201 D. 178 E. 191

12. -18, -36, -72, -144, -288, ?

A. -336 B. -497 C. -576 D. -675 E. -688

13. 16, 41, 66, 91, 116, ?

A. 140 B. 136 C. 143 D. 141 E. 139

14. 3, 15, 51, 159, 483, ?

A. 1,449 B. 1,398 C. 1,502 D. 1,450 E. 1,455

15. Sasha is double the age that Jasper was three years ago. Jasper is 8. Nala is four years younger than Sasha. Krish is four years older than Nala. Who is six years old?

A. Sasha B. Jasper C. Nala D. Krish E. Nobody

16. Isla, Hamza, Tara and Kamran are all friends from school. They went on a trip to the beach. They all found some beautiful shells to take home. Isla found two more than Hamza. Kamran found four fewer than Isla. Tara found the same amount as Isla. Hamza found 14. Who found fewer shells than Hamza?

A. Kamran B. Hamza C. Isla D. Tara E. Nobody

17. My watch is 12 minutes fast. My train, which should have arrived at 5:26 p.m., is eight minutes late. What time does my watch show when the train arrives?

A. 5:26pm B. 5:46pm C. 5:29pm D. 5:48pm E. 5:40pm

18. Sarah keeps three pet snakes. One snake eats two mice every seven days. How many mice will Sarah need to feed all her snakes for four weeks?

A. 21 B. 23 C. 14 D. 12 E. 24

Find the **two** words, one from each group, that are most similar in meaning. Select the **two** words from the options below.

19. (genuine, inclination, isolation) (repel, fake, sincere)

A. genuine X. repel

B. inclination Y. fake

C. isolation Z. sincere

20. (monotonous, modest, meticulous) (attentive, careless, aspiration)

A. monotonous X. attentive

B. modest Y. careless

C. meticulous Z. aspiration

21. (nostalgic, disdain, anxious) (sentimental, immediate, inhale)

A. nostalgic X. sentimental

B. disdain Y. immediate

C. anxious Z. inhale

22. (delirious, predilection, ponderous) (preference, dislike, compel)

A. delirious X. preference

B. predilection Y. dislike

C. ponderous Z. compel

Find the **two** words, one from each group, that are most opposite in meaning.

23. (narrative, compile, chaos) (dismantle, assemble, compose)

A. narrative X. dismantle

B. compile Y. assemble

C. chaos Z. compose

24. (virtuous, hinder, polite) (courteous, curt, insolent)

A. virtuous X. courteous

B. hinder Y. curt

C. polite Z. insolent

25. (release, tirade, emphasis) (attack, calm, liberate)

A. release X. attack

B. tirade Y. calm

C. emphasis Z. liberate

Find **two** words, **one** from each group, that together make one correctly spelt word, without changing the order of the letters. The word from the first group always comes first.

26. (goose, base, unit) (stand, ball, bat)

A. goose X. stand

B. base Y. ball

C. unit Z. bat

27. (pepper, spice, mill) (salt, table, mint)

A. pepper X. salt

B. spice Y. table

C. mill Z. mint

28. (straw, black, butter) (bread, scotch, post)

A. straw X. bread

B. black Y. scotch

C. butter Z. post

29. (hand, here, head) (line, circle, neck)

A. hand X. line

B. here Y. circle

C. head Z. neck

Find the **two** words, one from each group, that will complete the sentence in the best way.

30. smart is to (clothes, trams, interview) as time is to (emit, watch, travel)

A. clothes X. emit

B. trams Y. watch

C. interview Z. travel

31. peace is to (pace, waves, tranquil) as retract is to (confirm, withdraw, prolong)

A. pace X. confirm

B. waves Y. withdraw

C. tranquil Z. prolong

32. dolphin is to (pod, whale, fin) as giraffe is to (neck, shoots, tower)

A. pod X. neck

B. whale Y. shoots

C. fin Z. tower

Work out the correct word to complete the sentence. The word on the left in bold, is a clue. It rhymes with a synonym of the missing word, but not the word itself.

33. **sure** Made from solid iron, the gate was sure to _____ any bad weather.

A. survive B. break C. endure D. withdraw E. force

34. **fluff** The fabric varies in texture from _____ to fine.

A. silky B. soft C. fluffy D. rough E. coarse

35. **bloat** The mission is to transport medical supplies to _____ areas of the globe.

A. remote B. faint C. central D. isolated E. popular

There are three pairs of words. Complete the third pair so they have the same connection as the first two pairs.

36. (water, raw) (rides, sir) (taste, _____)

A. eats B. ate C. eat D. eaten E. east

37. (player, real) (flares, seal) (draped,_____)

A. dear B. dread C. pear D. deer E. read

38. (spoon, son) (beast, bat) (meant, _____)

A. met B. man C. mate D. men E. mat

Find the pair of letters that continues the series in the most sensible way. Choose one pair from the answers below.

A B C D E F G H I J K L M N O P Q R S T U V W X Y Z

39. PA, SC, XG, EM, NU, ?

A. ZC B. AE C. ZE D. YE E. YD

40. IB, KE, IC, KF, ID, ?

A. KG B. FC C. KB D. ID E. IB

41. KR, NU, SZ, ZG, IP, ?

A. UC B. SA C. TB D. DB E. TA

42. HB, JD, GA, IC, FZ, ?

A. HC B. IJ C. GY D. HB E. GA

A **four-letter word** is hidden at the **end** of one word and the **beginning** of the next word in the sentence. Find the pair of words that contains the hidden word.

43. This apple added a sweetness to the pie.

A. this apple B. apple added C. added a D. sweetness to E. the pie

44. They told their superhero fanatic, older brother about the film.

A. They told B. fanatic older C. older brother D. about the E. the film

45. Eva thought the hotel seemed a little rundown.

A. Eva thought B. thought the C. hotel seemed D. seemed a E. a little

The words below are a jumbled sentence with one extra word. Identify the superfluous word from the sentence.

46. spoonfuls two I tea like milk in my sugar of

A. in B. tea C. milk D. sugar E. two

47. looked I sights in area the researched best the

A. in B. sights C. area D. best E. looked

48. was mist dawn weather there an at eerie

A. was B. mist C. eerie D. weather E. dawn

The three words in the second group should go together in the same way as the three in the first group. Choose the missing word.

49. threat (either) winter / phrase (_____) custom

A. author B. assort C. aspect D. actors E. ashore

50. mobile (belong) single / fabric (_____) gather

A. breach B. breath C. bright D. crater E. beach

51. review (inside) fiends / filled (_____) street

A. lister B. litter C. filler D. letter E. relief

Three of the **five** words listed below are related in some way. Find the two words that do not go with these three.

52. (orange, fruit, red, yellow, banana)

A. orange B. fruit C. red D. yellow E. banana

53. (cheese, cow, farm, cream, milk)

A. cheese B. cow C. farm D. cream E. milk

54. (thriller, film, comedy, book, romance)

A. thriller B. film C. comedy D. book E. romance

There is an alphabet line to help you. Find the letters that will complete the sentence in the best way.

A B C D E F G H I J K L M N O P Q R S T U V W X Y Z

55. ST is to AN as UT is to ?

A. BN B. CN C. CO D. BN E. DM

56. ZF is to NK as WX is to ?

A. LC B. JD C. KB D. KC E. LB

57. XW is to EJ as ON is to ?

A. UA B. VA C. UZ D. ZA E. WA

58. SS is to UA as FF is to

A. HN B. GO C. IN D. GN E. HO

Find the number that will complete the sum correctly.

59. 13 × 7 = 8 × (____) + 11

A. 19 B. 12 C. 8 D. 14 E. 10

60. 156 ÷ 12 = 98 - 39 - (____)

A. 46 B. 48 C. 47 D. 42 E. 44

61. 12 × 9 + 2 = 11 × (____)

A. 15 B. 13 C. 12 D. 10 E. 11

There are two pairs of words. You must select a word from the options below that will go equally well with both pairs.

62. (cod, haddock) (drum, trombone)

A. cymbal B. bass C. tuna D. sea E. tuba

63. (promise, commitment) (catch, gain)

A. truth B. ball C. law D. contract E. throw

64. (rainforest, grassland) (abandon, leave)

A. place B. land C. mountains D. ocean E. desert

65. (activity, plan) (protrude, jut)

A. draw B. kit C. project D. rock E. aim

The three numbers in each group are related to each other in the same way as the other two groups. Find the number that completes the last group.

66. (3, [15] , 27) (1, [11] , 5) (2, [_] , 8)

A. 6 B. 4 C. 22 D. 10 E. 12

67. (3, [14], 4) (6, [24], 6) (8, [_], 5)

A. 26 B. 36 C. 24 D. 12 E. 40

68. (3, [20] , 7) (5, [4] , 1) (3, [_] , 2)

A. 1 B. 10 C. 12 D. 5 E. 6

In these questions, letters stand for numbers. Use the code to work out the answer to the calculation. Choose the correct letter as your answer.

69. **A = 5 B = 1 C = 8 D = 3 E = 6**

(C + D + B) ÷ 2 =

A. A B. B C. C D. D E. E

70. **A = 8 B = 3 C = 4 D = 2 E = 6**

Divide the product of CDE by A then subtract C.

A. A B. B C. C D. D E. E

71. **A = 32 B = 4 C = 8 D = 24 E = 12**

(C × E) ÷ B =

A. A B. B C. C D. D E. E

Find **one** letter that will complete the word in front of the brackets and begin the word after the brackets. The **same letter** must fit into both sets of brackets.

72. COM (___) ONE LIM (___) AND

A. E B. H C. T D. S E. B

73. TO (___) ARN JO (___) AWN

A. Y B. L C. T D. B E. F

74. SO (___) ISH CLA (___) ANT

A. D B. R C. F D. W E. P

A B C D E F G H I J K L M N O P Q R S T U V W X Y Z

75. If XQINKR means WOEFUL, what does GWPTUX mean?

A. FLURRY B. FULLER C. FUNNEL D. FUMBLE E. FUTILE

76. If the code for OCELOT is PEITEZ, what does DQSTUX mean?

A. COOLER B. CLOSER C. LOCKER D. CLOSET E. LOCKER

77. If OTXYJU means QUACKS, what does OTXGDT mean?

A. QUAKES B. QUAKED C. QUAKER D. QUAVER E. QUARKS

There are four words below and only three codes provided. Three of the four words are given in code. The codes are not written in the same order as the words.

78. What is the code for the word MOIST?

MIDST HOIST TIMES MISTY
87035 46735 87351

A. 86735 B. 46035 C. 87346 D. 68735 E. 87635

79. What is the code for the word HORDE?

HOARD HYDRO OTHER CHORD
35471 43018 42813

A. 34187 B. 35187 C. 42813 D. 43187 E. 43087

80. What is the code for the word CLOSE?

LOOSE SCOPE CHOSE SCORE
41076 20046 15046

A. 30741 B. 40636 C. 12046 D. 47201 E. 40547

END OF TEST

Mock Paper A VR – Answer Sheet

Candidate's Name:

School Name:

DATE OF TEST					
Day		Month		Year	

DATE OF BIRTH					
Day		Month		Year	

Please mark the boxes with a thin horizontal line like this ▬. Rub out mistakes thoroughly.

1 A B C D E	**2** A B C D E	**3** A B C D E	**4** A B C D E	**5** A B C D E
6 A B C D E	**7** A B C D E	**8** A B C D E	**9** A B C D E	**10** A B C D E
11 A B C D E	**12** A B C D E	**13** A B C D E	**14** A B C D E	**15** A B C D E
16 A B C D E	**17** A B C D E	**18** A B C D E	**19** A B C / X Y Z	**20** A B C / X Y Z
21 A B C / X Y Z	**22** A B C / X Y Z	**23** A B C / X Y Z	**24** A B C / X Y Z	

25		26		27		28	
A	X	A	X	A	X	A	X
B	Y	B	Y	B	Y	B	Y
C	Z	C	Z	C	Z	C	Z

29		30		31		32	
A	X	A	X	A	X	A	X
B	Y	B	Y	B	Y	B	Y
C	Z	C	Z	C	Z	C	Z

33	34	35	36	37
A	A	A	A	A
B	B	B	B	B
C	C	C	C	C
D	D	D	D	D
E	E	E	E	E

38	39	40	41	42
A	A	A	A	A
B	B	B	B	B
C	C	C	C	C
D	D	D	D	D
E	E	E	E	E

43	44	45	46	47
A	A	A	A	A
B	B	B	B	B
C	C	C	C	C
D	D	D	D	D
E	E	E	E	E

48	49	50	51	52
A	A	A	A	A
B	B	B	B	B
C	C	C	C	C
D	D	D	D	D
E	E	E	E	E

53	54	55	56	57
A	A	A	A	A
B	B	B	B	B
C	C	C	C	C
D	D	D	D	D
E	E	E	E	E

 © Explore Learning GL Levels 4-6 Test Book

58	59	60	61	62
A	A	A	A	A
B	B	B	B	B
C	C	C	C	C
D	D	D	D	D
E	E	E	E	E

63	64	65	66	67
A	A	A	A	A
B	B	B	B	B
C	C	C	C	C
D	D	D	D	D
E	E	E	E	E

68	69	70	71	72
A	A	A	A	A
B	B	B	B	B
C	C	C	C	C
D	D	D	D	D
E	E	E	E	E

73	74	75	76	77
A	A	A	A	A
B	B	B	B	B
C	C	C	C	C
D	D	D	D	D
E	E	E	E	E

78	79	80
A	A	A
B	B	B
C	C	C
D	D	D
E	E	E

SELF REFLECTION

Take some time to reflect on your review test experience. Although they may sometimes feel stressful, exams can also be valuable learning opportunities.

Your preparation

How confident did you feel going into the exam?

Did you prepare / revise for the test in any way?

_____

_____

Your performance

Did you understand and follow the instructions given for the exam? ☐ yes ☐ no

Did you have enough time to answer all the questions in the exam? ☐ yes ☐ no

Which topics were you most confident answering?

_____

_____

Which topics were you least confident answering?

_____

_____

What emotions did you feel during the exam?

_____

_____

What might you do differently next time?

In preparation for your next exam, write down one thing you will keep doing and one thing you will change for next time.

Keep	Change

 © Explore Learning GL Levels 4-6 Test Book

Mock Paper A – NVR

Read the instructions carefully.

1. This is a multiple-choice paper in which you have to mark your answer to each question on the separate answer sheet.
2. Draw a firm line clearly through the rectangle next to your answer like this ▬ . If you make a mistake, rub it out completely and put in your new answer.
3. There are four sections in this paper. These sections are timed separately. You will be told when to start, when to stop a section and when to move on to the next section. You will have **10 minutes to complete each section.**
4. The test lasts for **40 minutes in total**.
5. There are **80 questions in total**.
6. You may find some of the questions difficult. If you cannot do a question, do not waste time on it, but go on to the next questions. If you are not sure of an answer, choose the one you think is best.
7. Work as quickly and as carefully as you can.
8. Make sure you can see a clock.
9. Allocate enough time to check your answers at the end.

Section 1 – You have 10 minutes to complete this section of the test.

In the questions below, choose the figure that completes the sentence in the best way.

1.

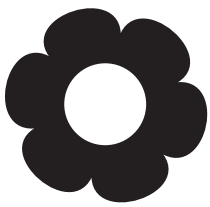

is to

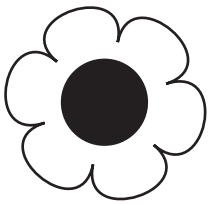

as

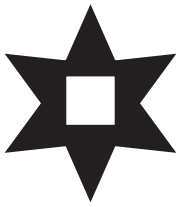

is to...

A.

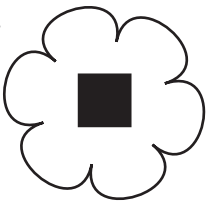

B.

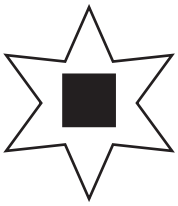

C.

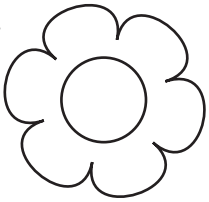

D.

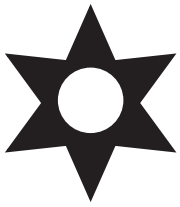

E.

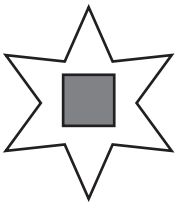

2.

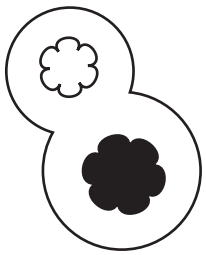

is to

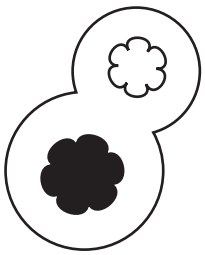

as

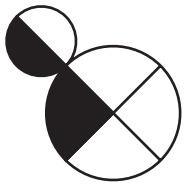

is to...

A.

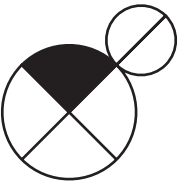

B.

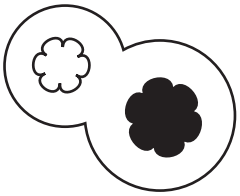

C.

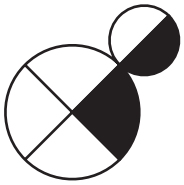

D.

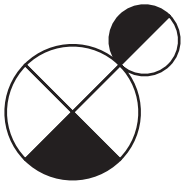

E.

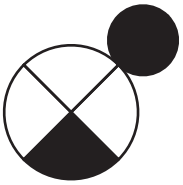

3.

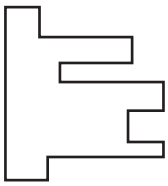

is to

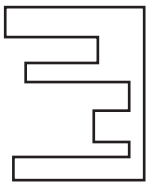

as

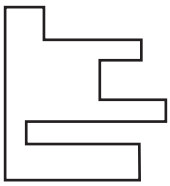

is to...

A.

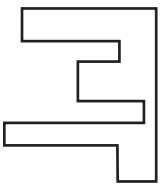

B.

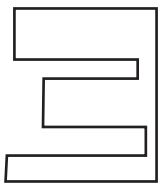

C.

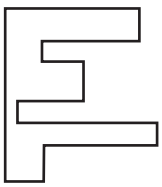

D.

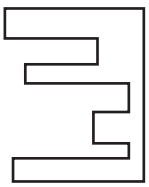

E.

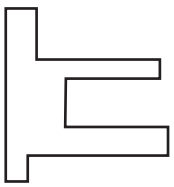

 © Explore Learning GL Levels 4-6 Test Book

4.

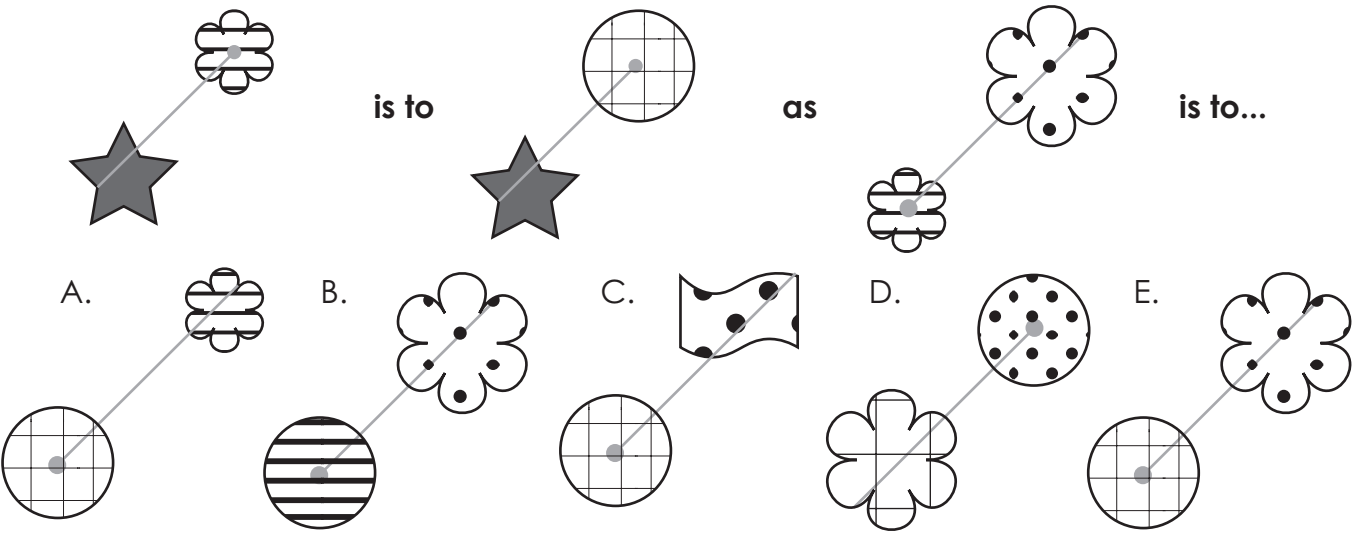
is to
as
is to...
A.
B.
C.
D.
E.

5.

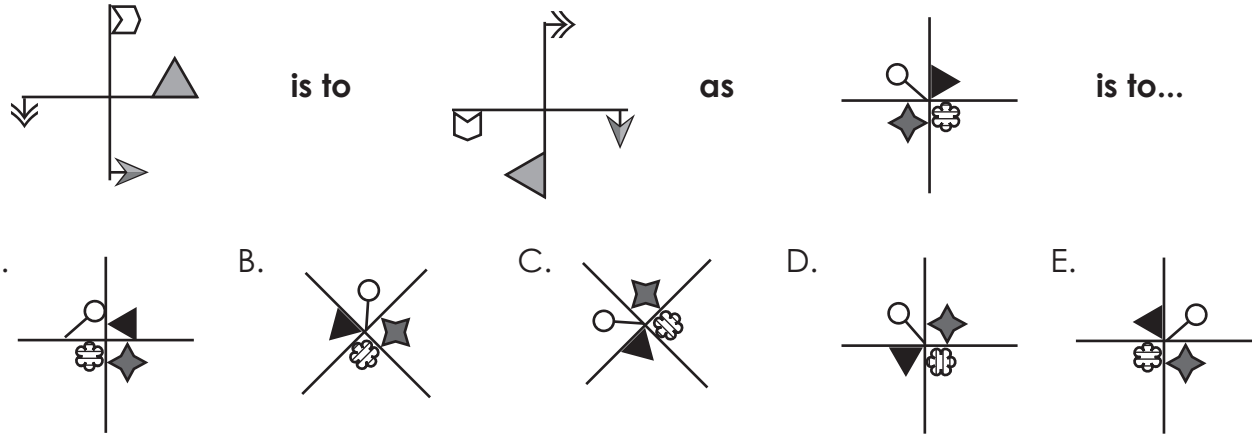
is to
as
is to...
A.
B.
C.
D.
E.

6.

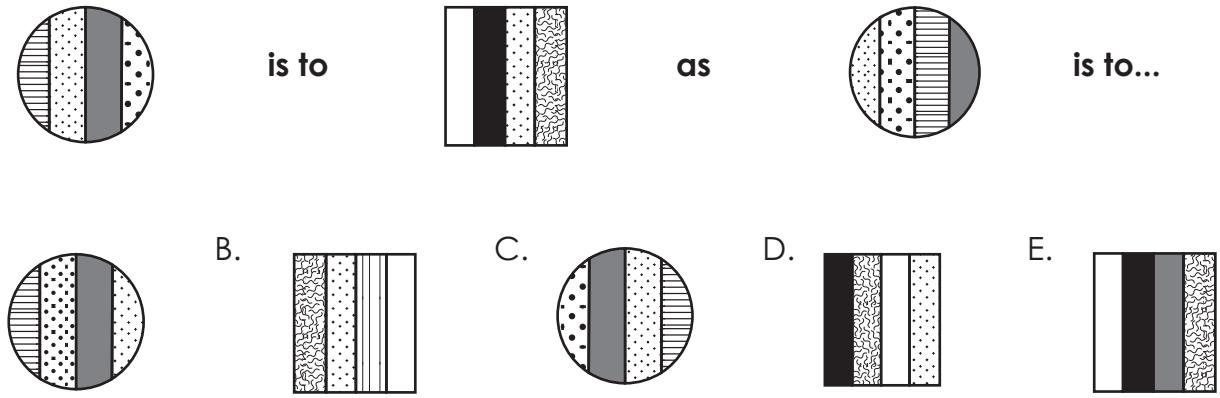
is to
as
is to...
A.
B.
C.
D.
E.

7.

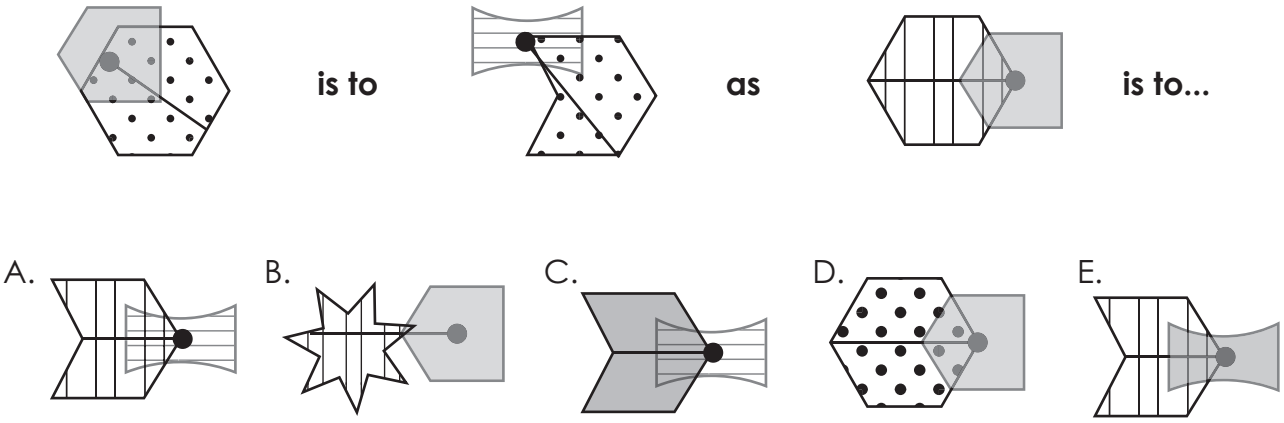
is to
as
is to...
A.
B.
C.
D.
E.

In the questions below, choose the figure that completes the series. Mark your answer on the answer sheet.

8.

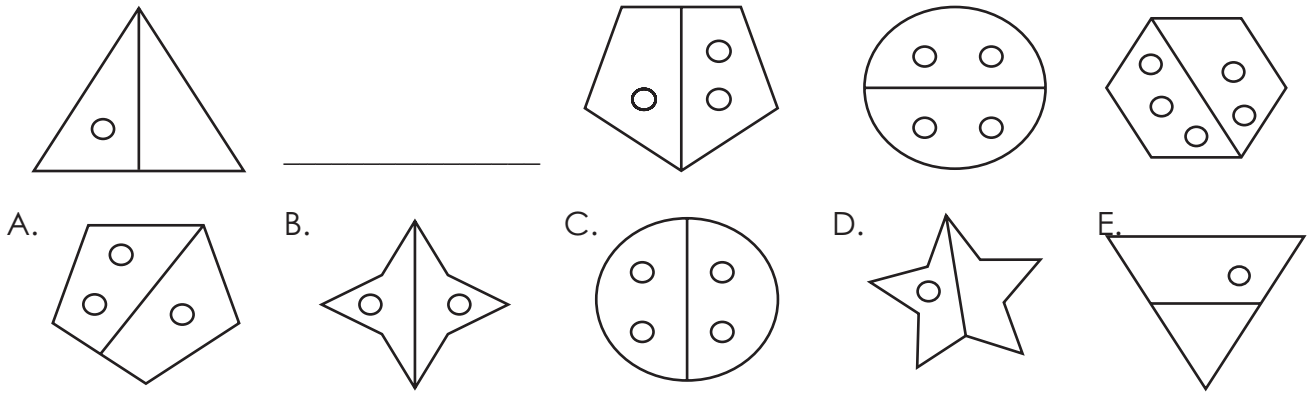

9.

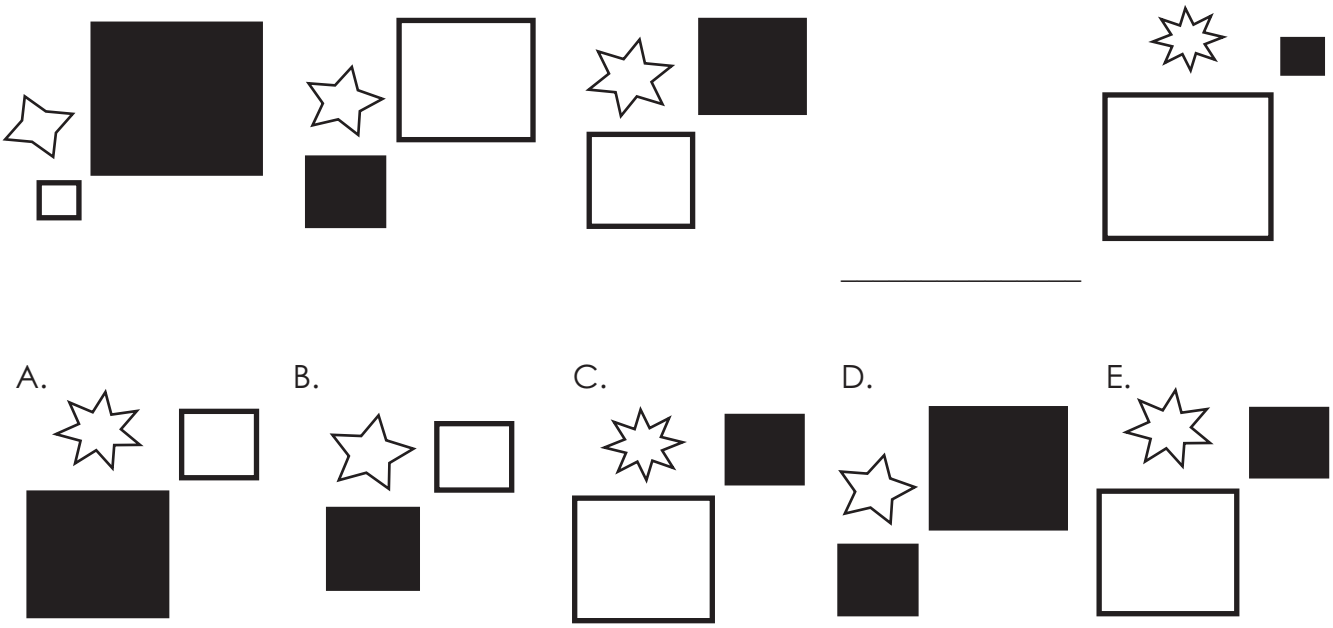

10.

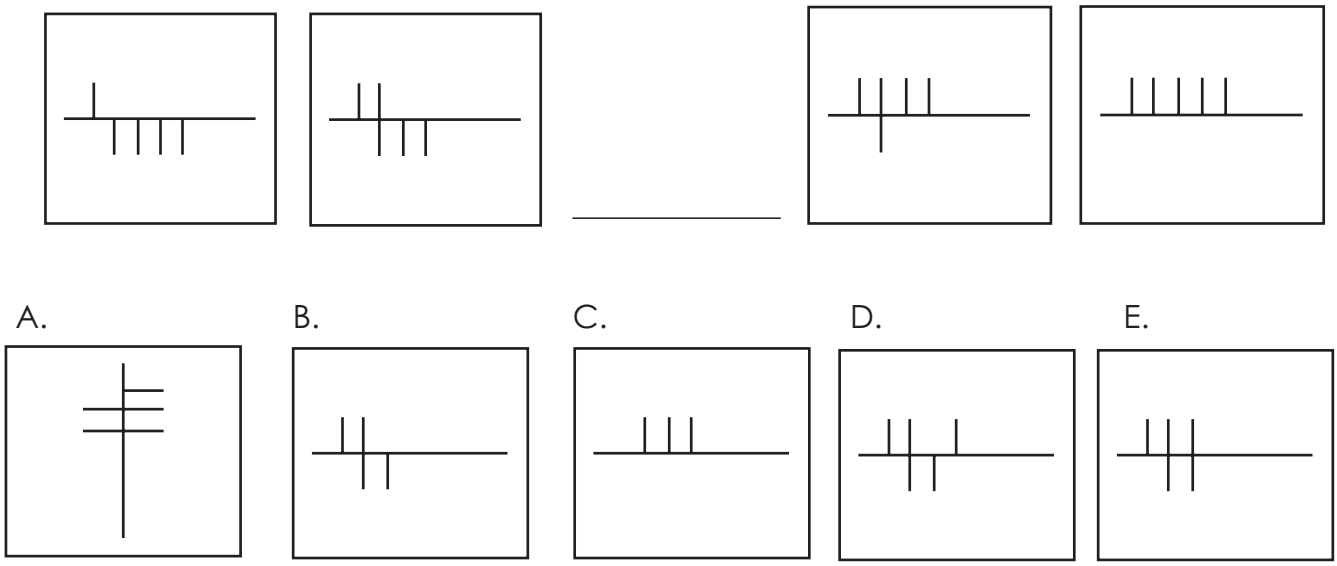

11.

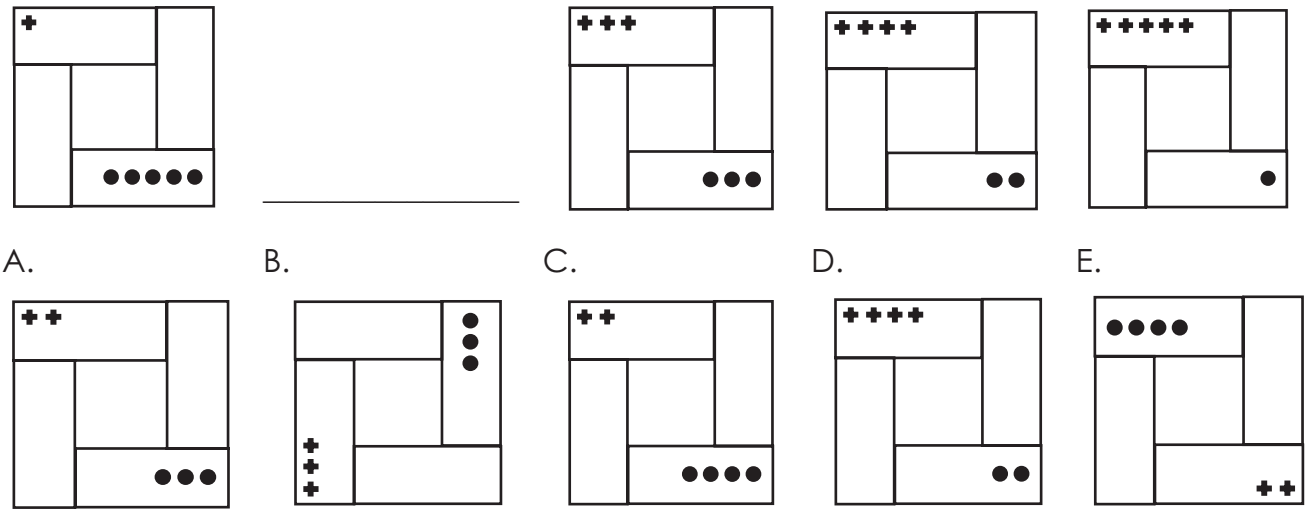

12.

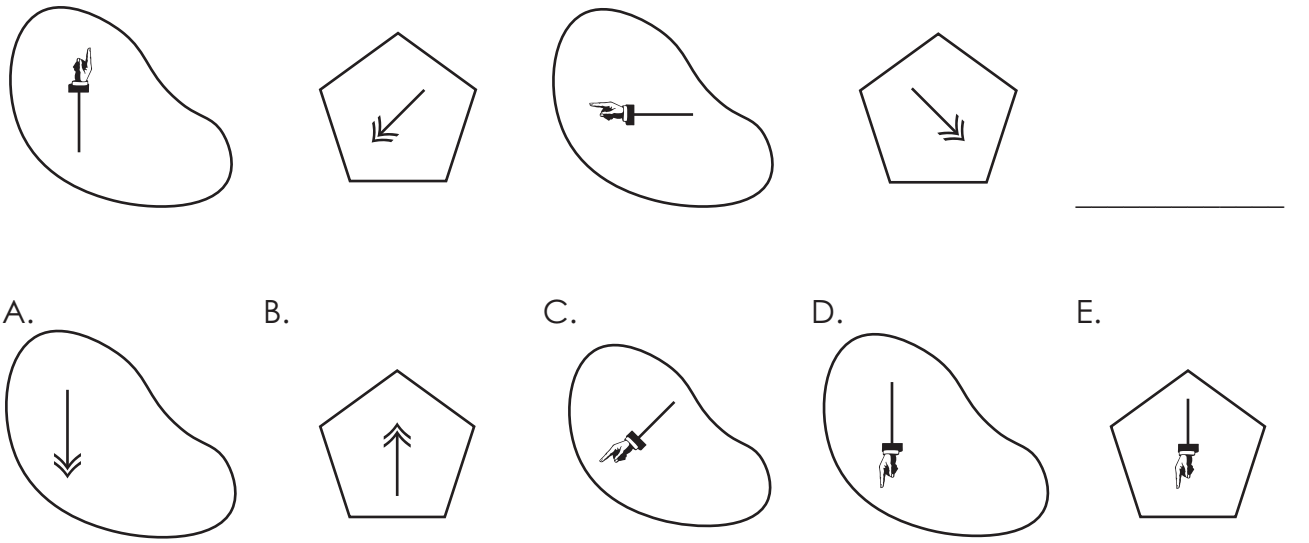

13.

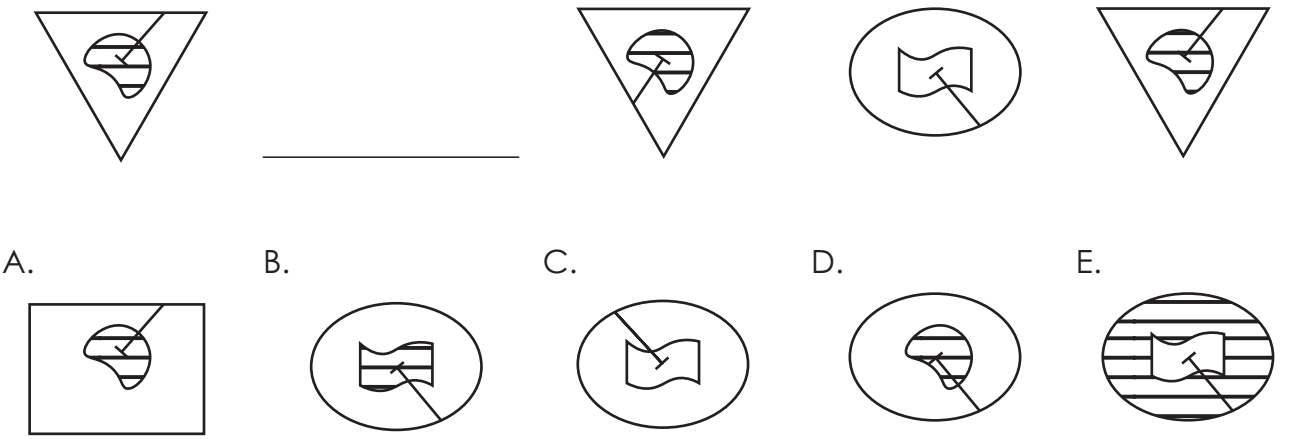

14.

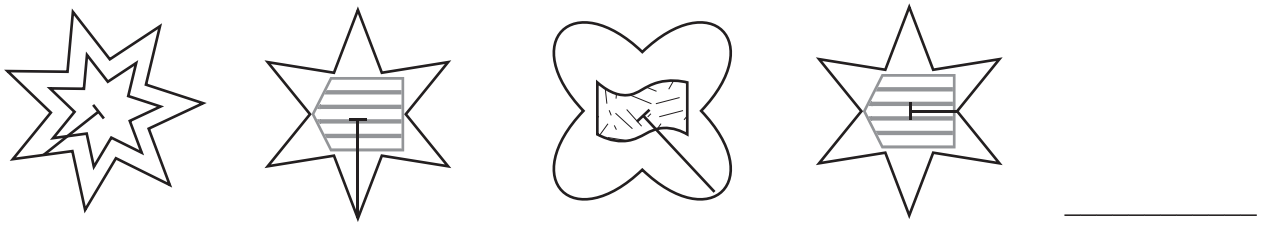

A. 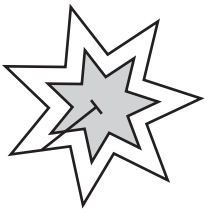

B. 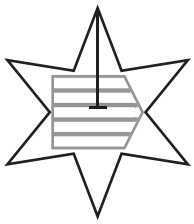

C. 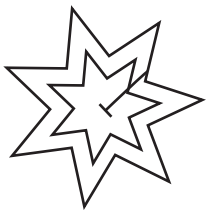

D. 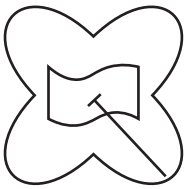

E. 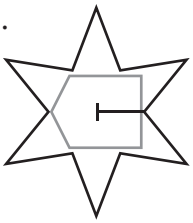

In the questions below, choose the figure that should fill the empty square. Mark your answer on the answer sheet.

15.

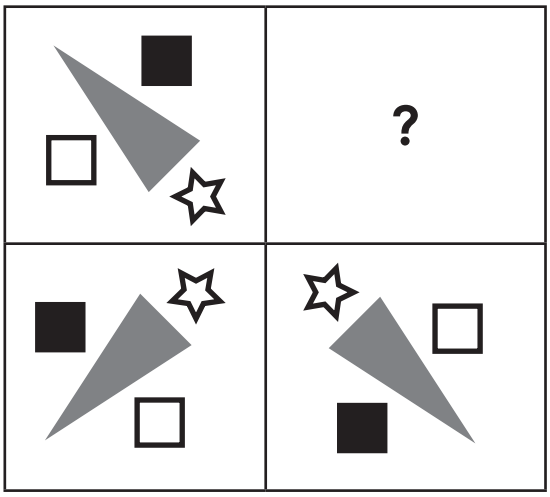

A. 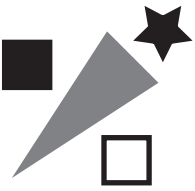

B. 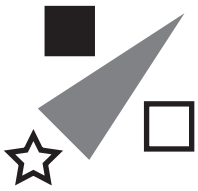

C. 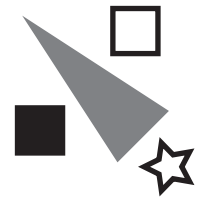

D. 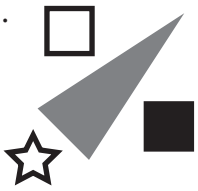

E. 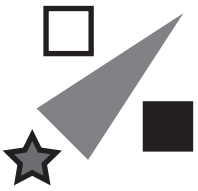

16.

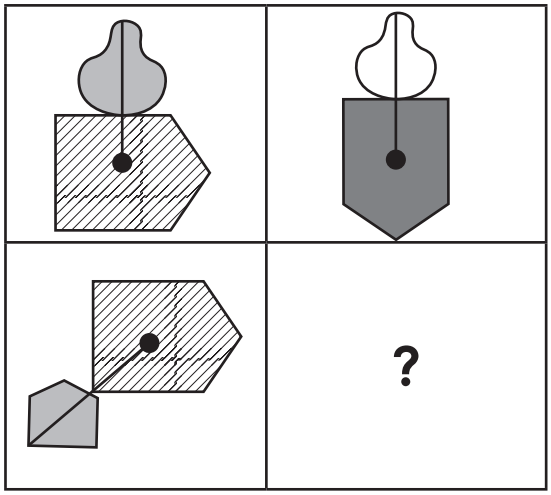

A. 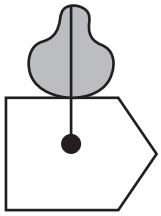

B. 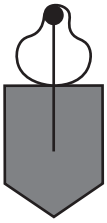

C. 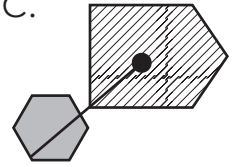

D. 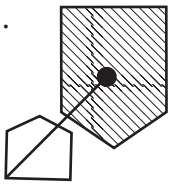

E. 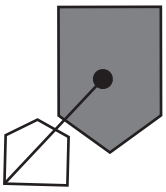

17.

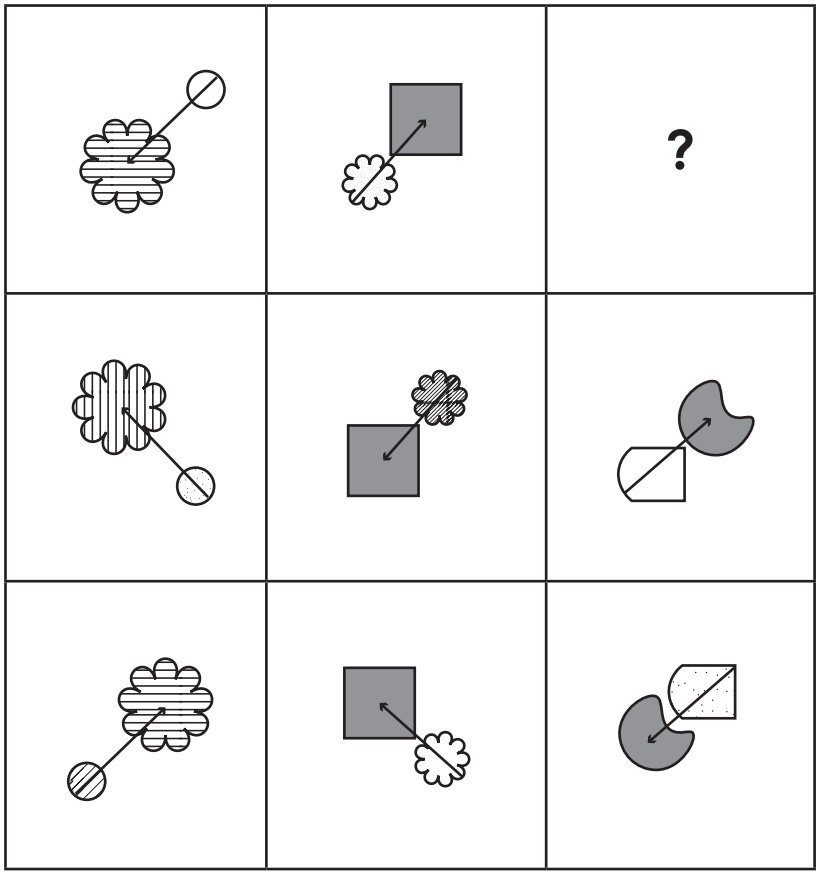

A. 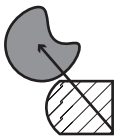

B. 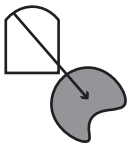

C. 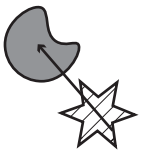

D. 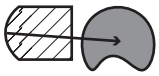

E. 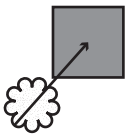

18.

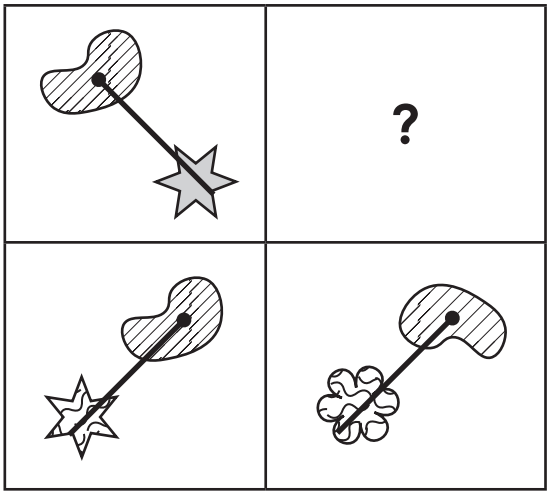

A. 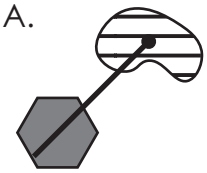

B. 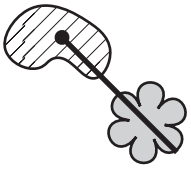

C. 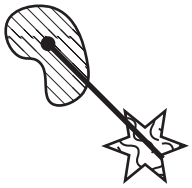

D. 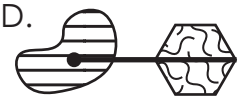

E. 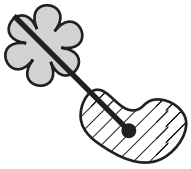

In the questions below, choose the figure that should fill the empty space. Mark your answer on the answer sheet.

19.

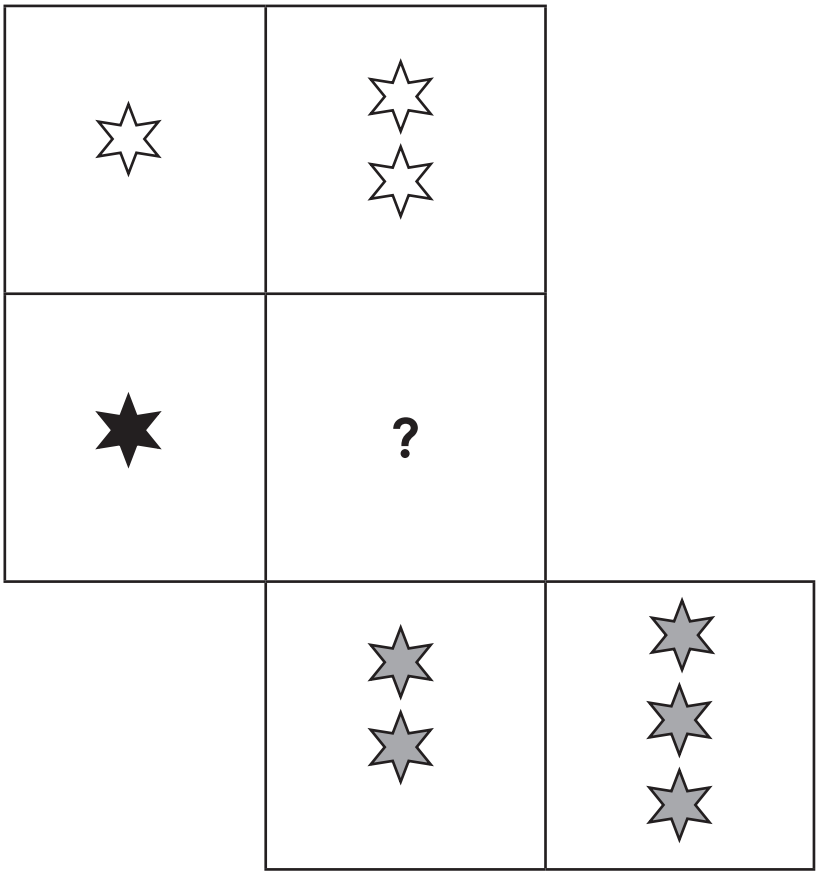

A. 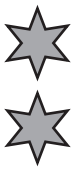

B. 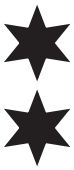

C. 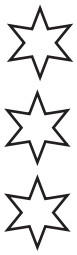

D. 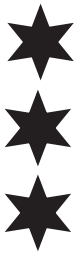

E. 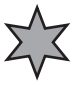

20.

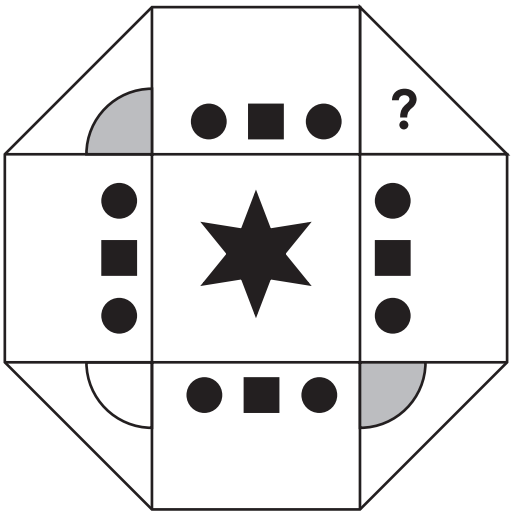

A. 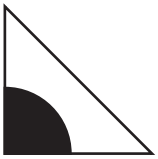

B. 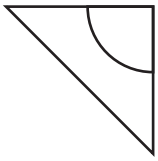

C. 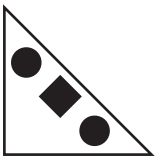

D. 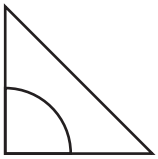

E. 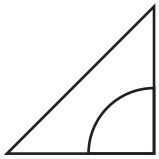

END OF SECTION 1

Section 2 – You have 10 minutes to complete this section

In the questions below, choose the missing code. Mark your answer on the answer sheet.

21.

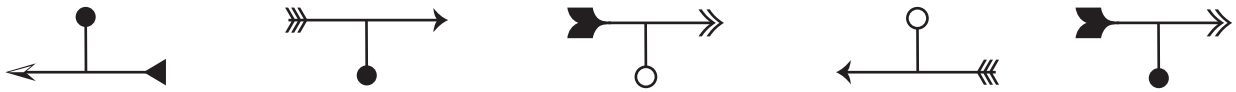

HT **PY** **LY** **PT** **?**

A. HT B. HY C. LY D. YH E. PH

22.

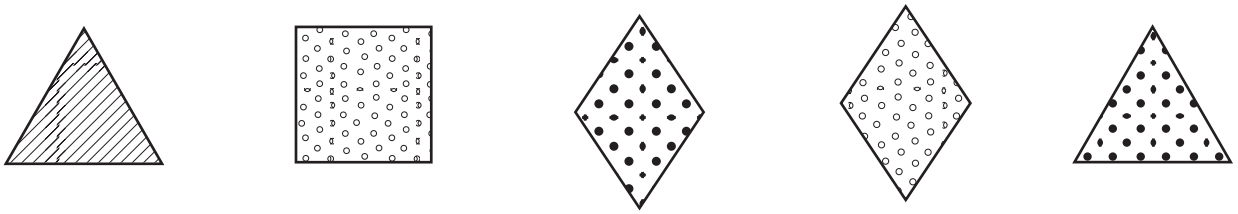

NJ **AR** **KX** **AX** **?**

A. KJ B. NX C. AR D. KR E. AJ

23.

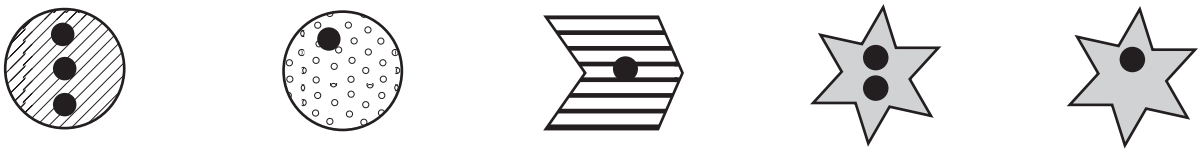

TYZ **BYA** **BWS** **UFV** **?**

A. BWZ B. TWS C. UWZ D. BFV E. BFS

24.

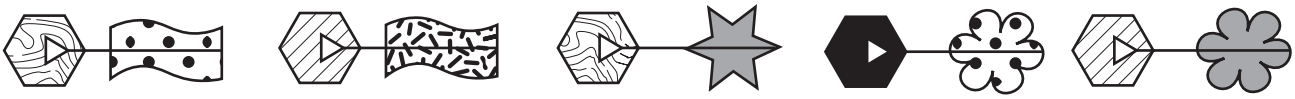

JRA **JCF** **EQA** **HRD** **?**

A. JCA B. HQF C. HRF D. ERF E. JQD

25.

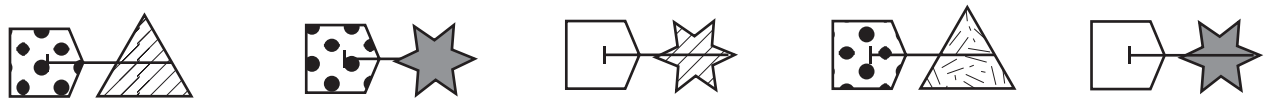

IAS **NES** **NAM** **IJS** **?**

A. IEM B. NAS C. IES D. NJM E. NEM

26.

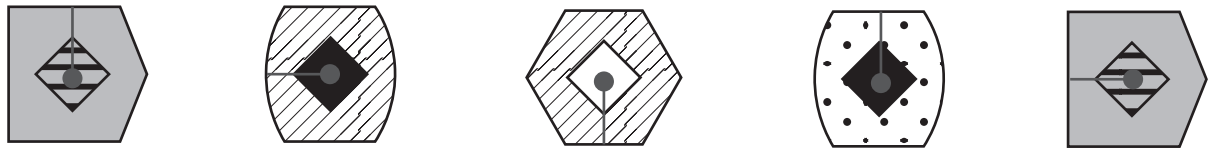

FDYT **OALG** **WARU** **OXLT** **?**

A. FALG B. ODYT C. FDYG D. WDYG E. OAYT

27.

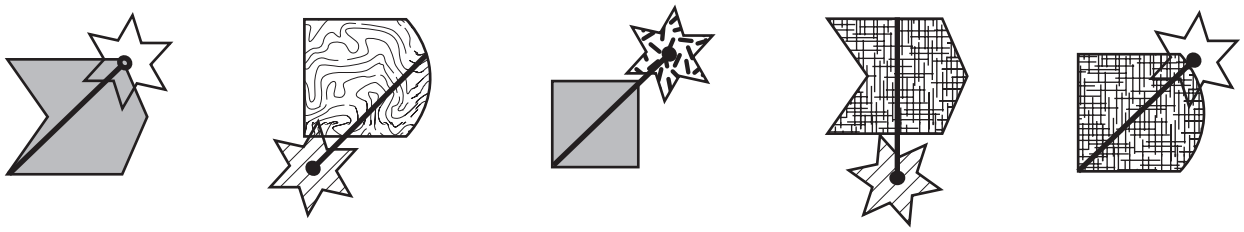

HPEL **SQTI** **ZPWL** **HFTB** **?**

A. SFEL B. HFTL C. ZFTB D. SFWL E. HFTB

In the questions below, choose the figure that is the odd one out. Mark your answer on the answer sheet.

28.

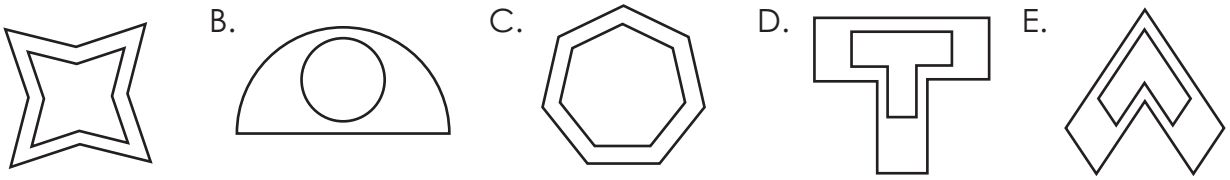

A. B. C. D. E.

29.

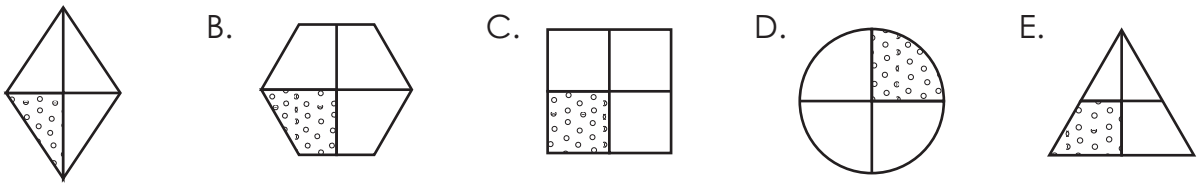

A. B. C. D. E.

30.

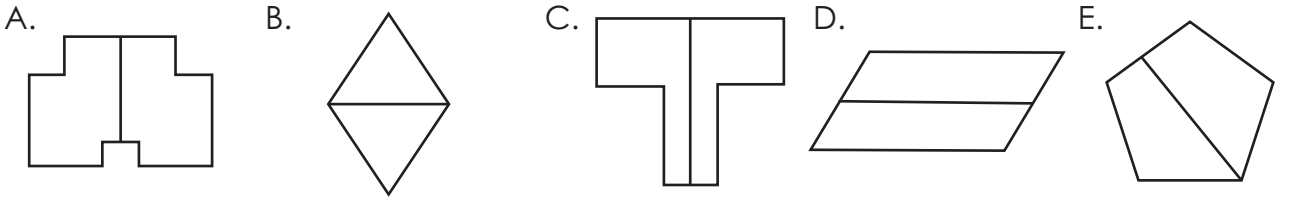

31.

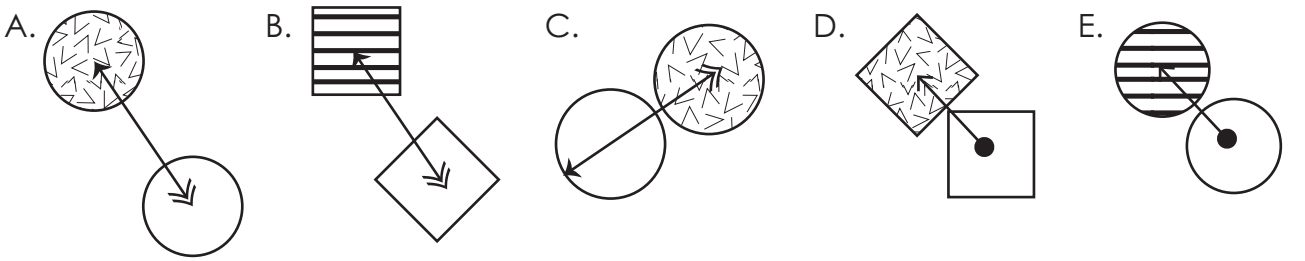

32.

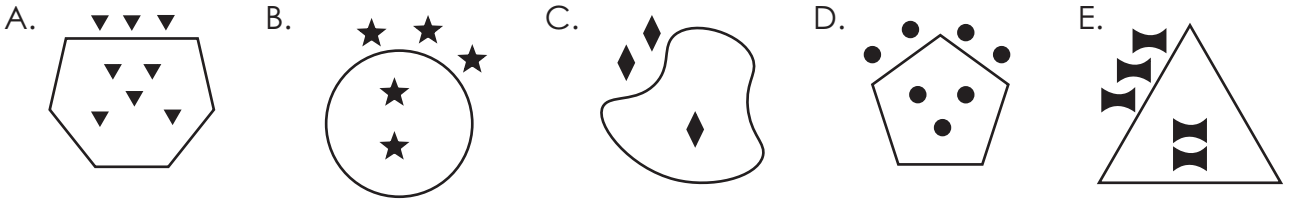

33.

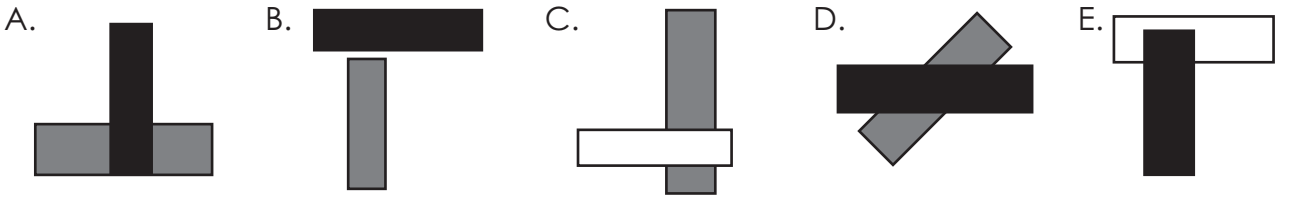

34.

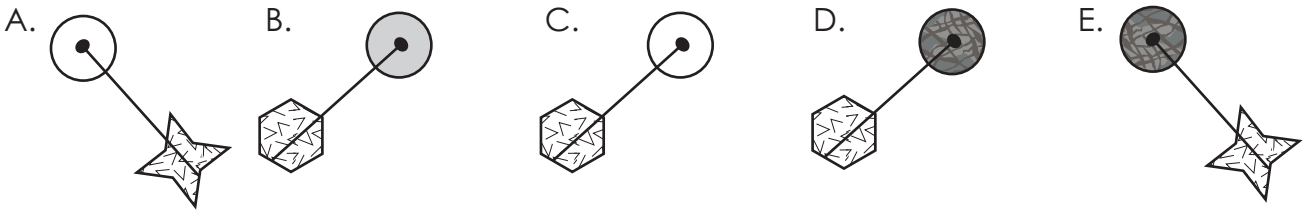

In the questions below, choose the answer option that is most similar to the figures in the question. Mark your answer on the answer sheet.

35.

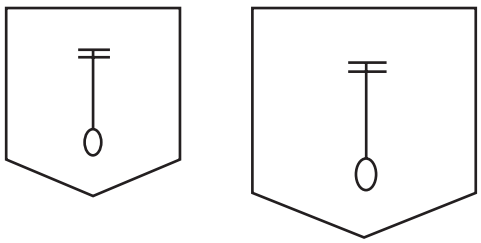

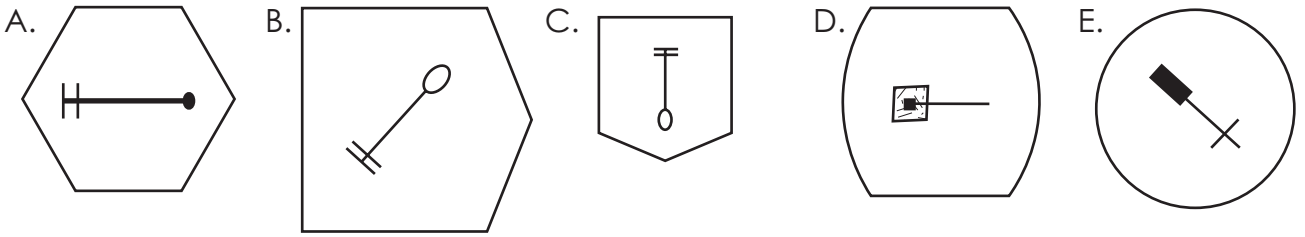

36.

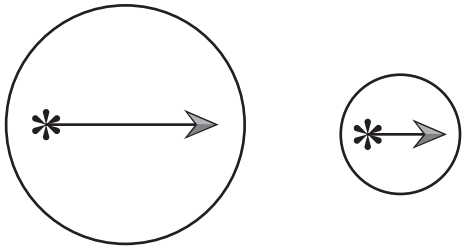

A. 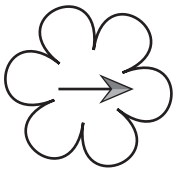

B. 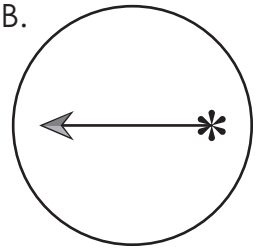

C. 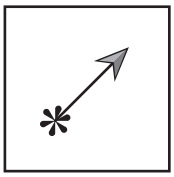

D. 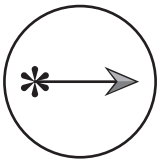

E. 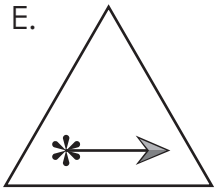

37.

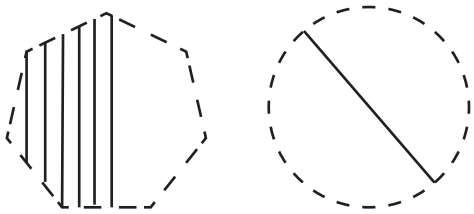

A. 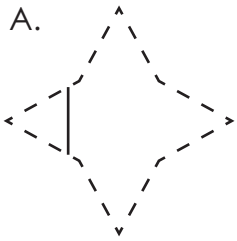

B. 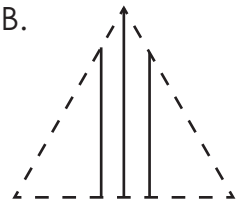

C. 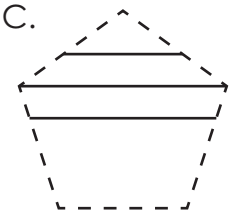

D. 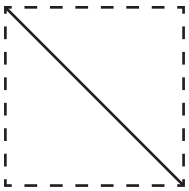

E. 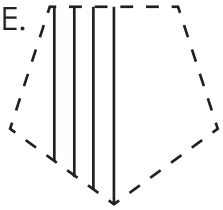

38.

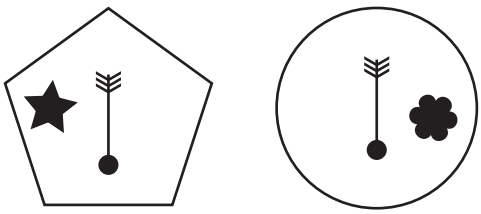

A. 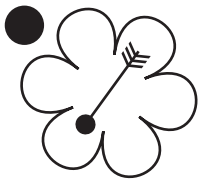

B. 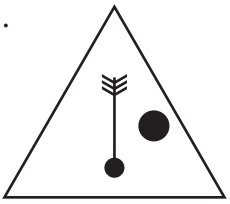

C. 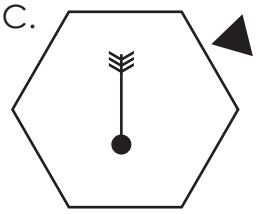

D. 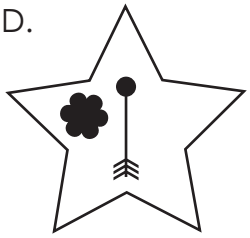

E. 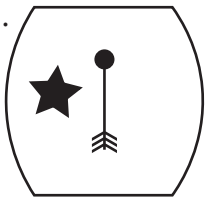

39.

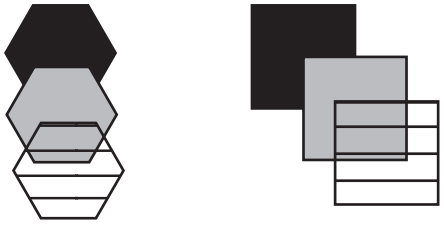

A. 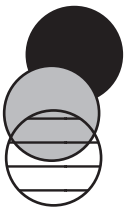

B. 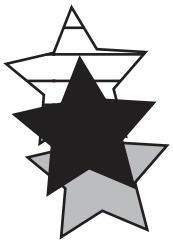

C. 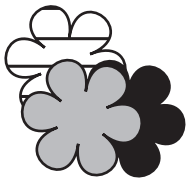

D. 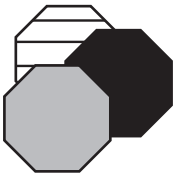

E. 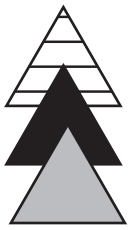

40.

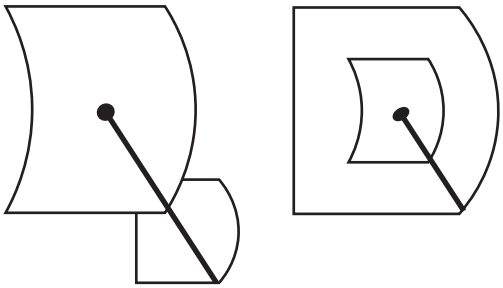

A. 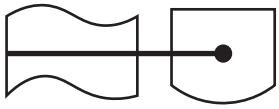

B. 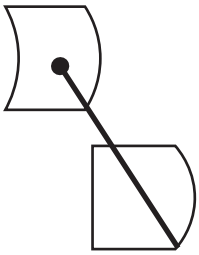

C. 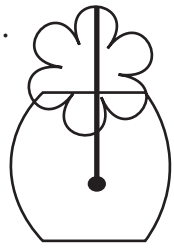

D. 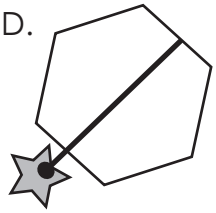

E. 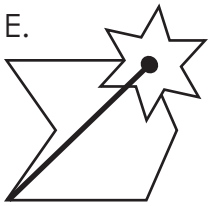

END OF SECTION 2

Section 3 – You have 10 minutes to complete this section.

In the questions below, look at the shape on the left. In which drawing on the right is it hidden? (Note: it is the same size and is facing the same direction.)

41.

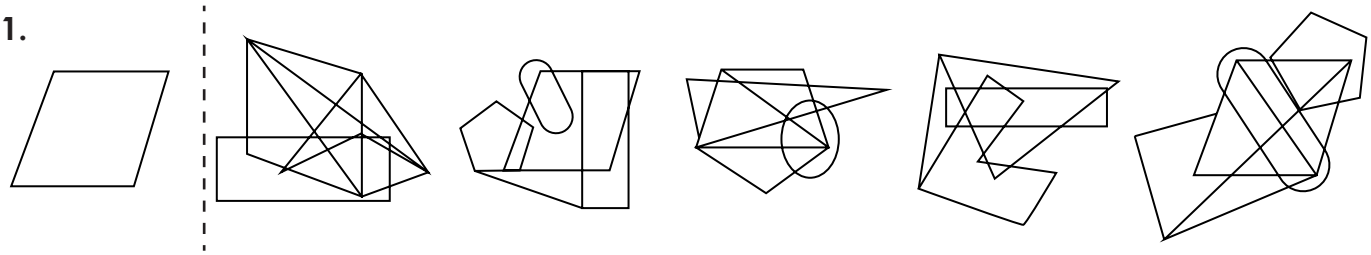

A B C D E

42.

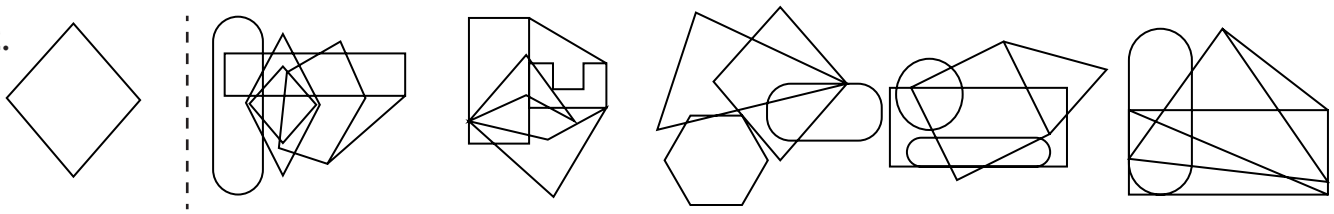

A B C D E

43.

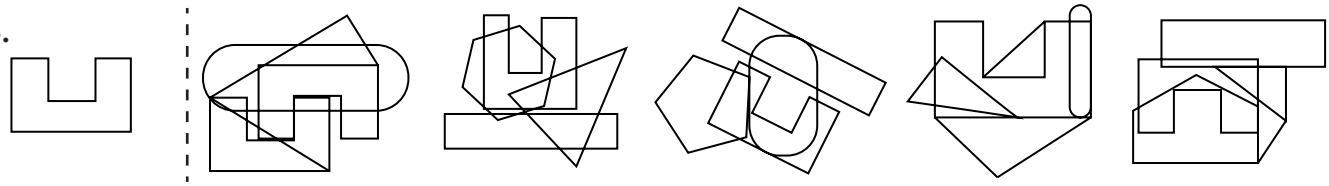

A B C D E

44.

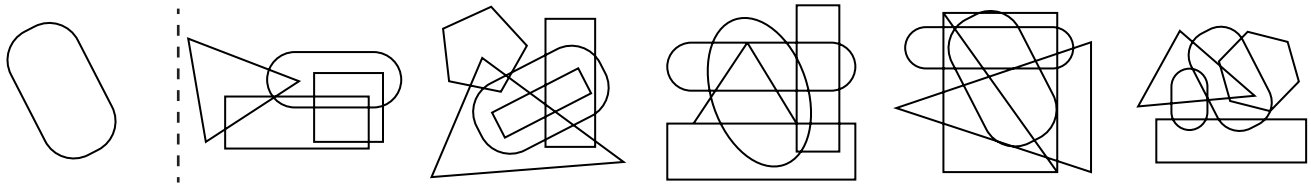

A B C D E

45.

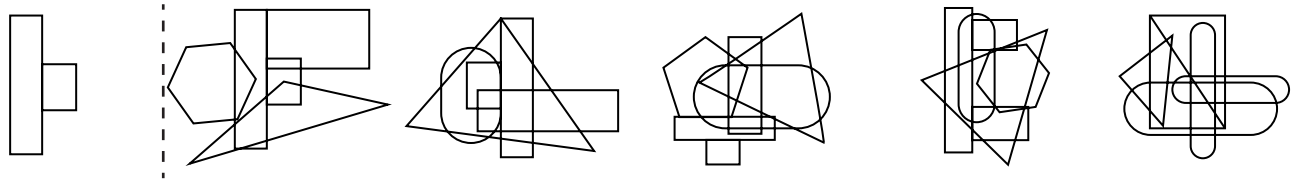

A B C D E

In the questions below, choose the answer option that combines the two figures. The figures may change position, but will not rotate.

46.

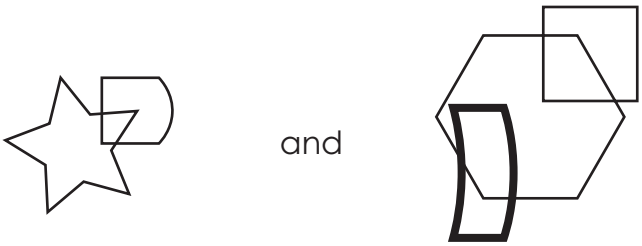

and

A.

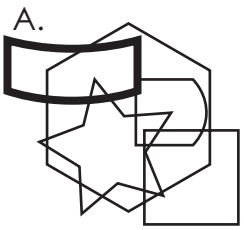

B.

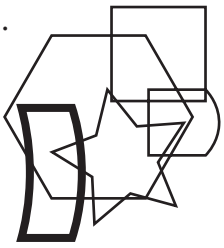

C.

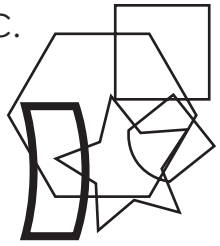

D.

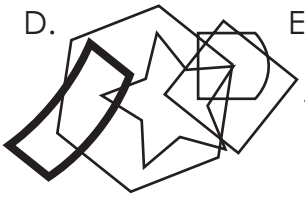

E.

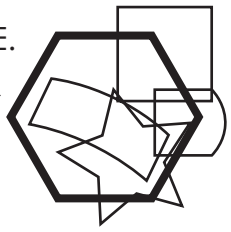

47.

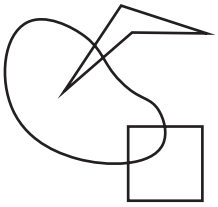

and

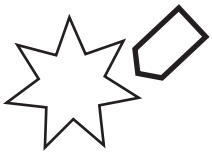

A. 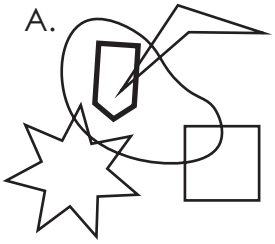

B. 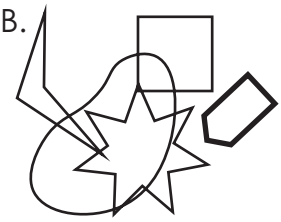

C. 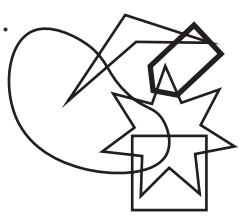

D. 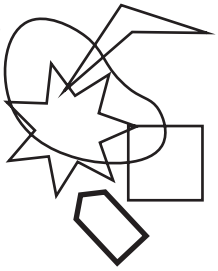

E. 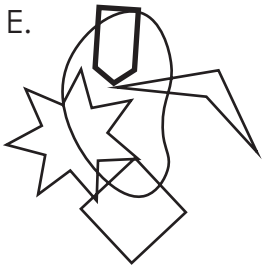

48.

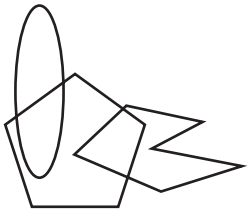

and

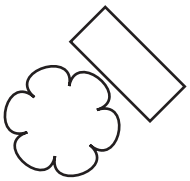

A. 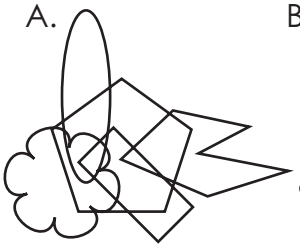

B. 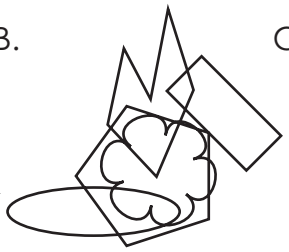

C. 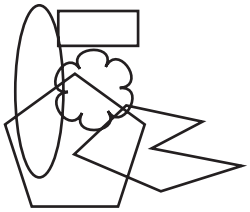

D. 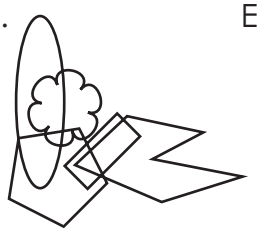

E. 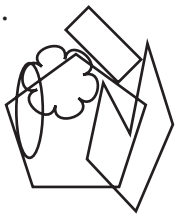

49.

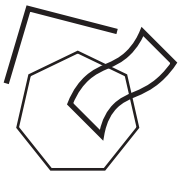

and

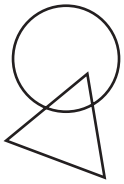

A. 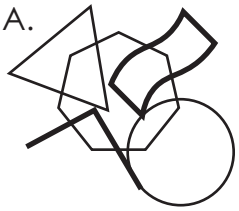

B. 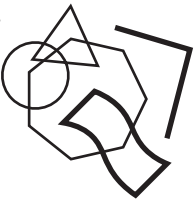

C. 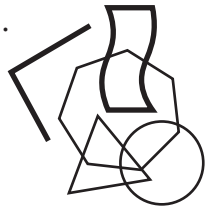

D. 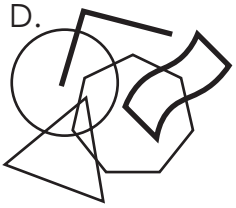

E. 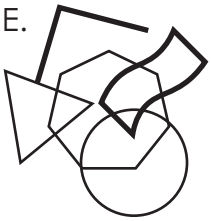

50.

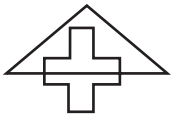

and

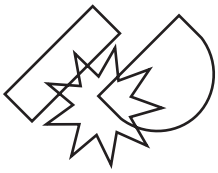

A. 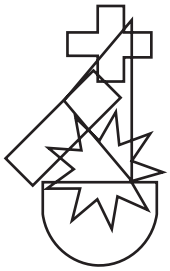

B. 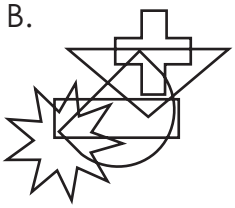

C. 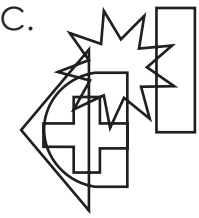

D. 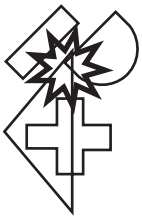

E. 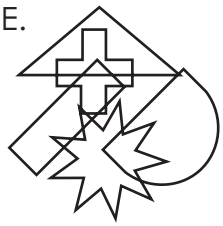

Which composite shape is created when all the shapes are joined by the corresponding letters?

51.

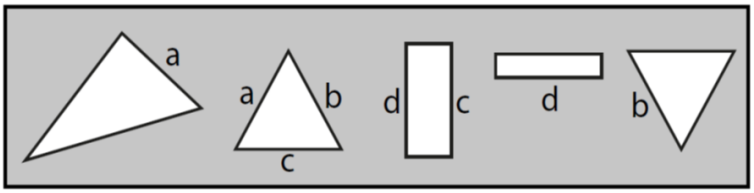

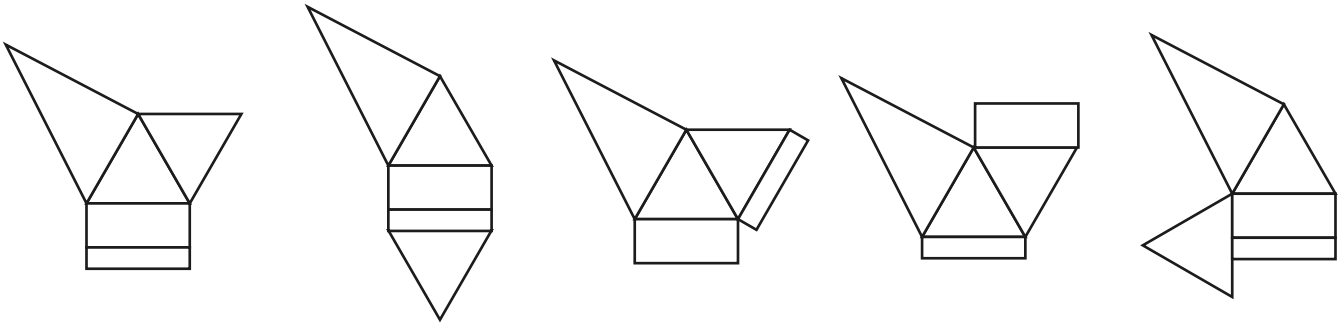

A B C D E

52.

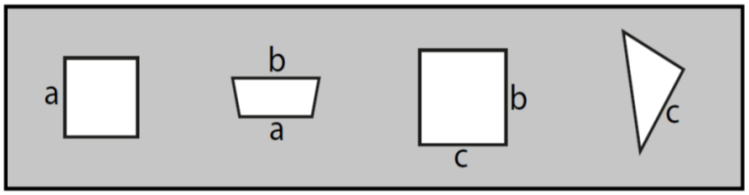

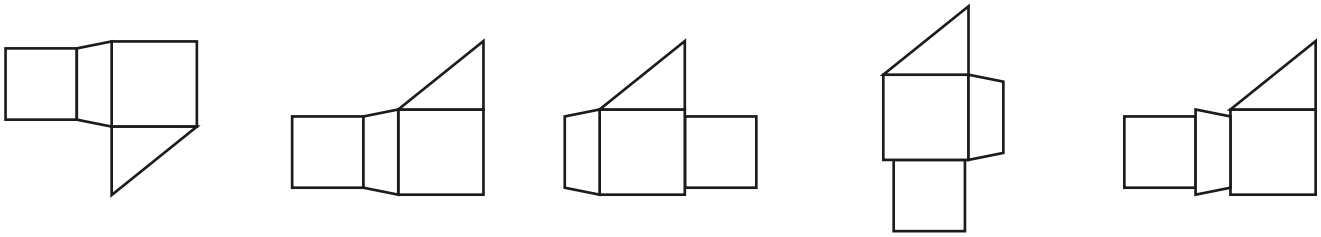

A B C D E

53.

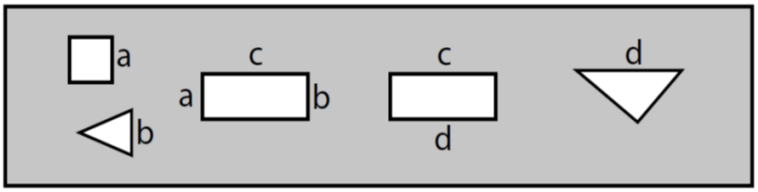

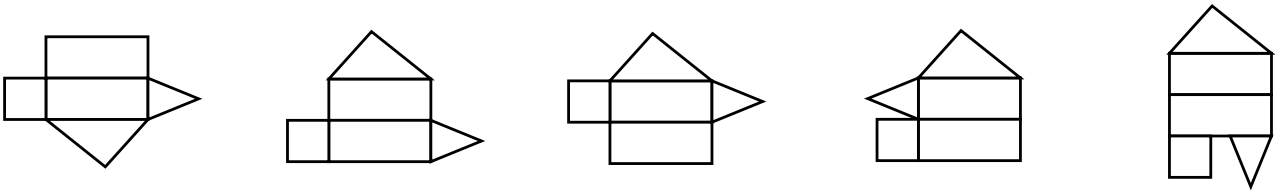

A B C D E

54.

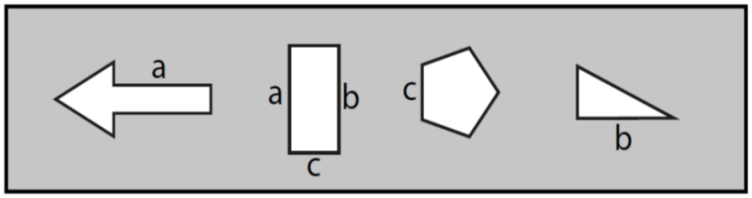

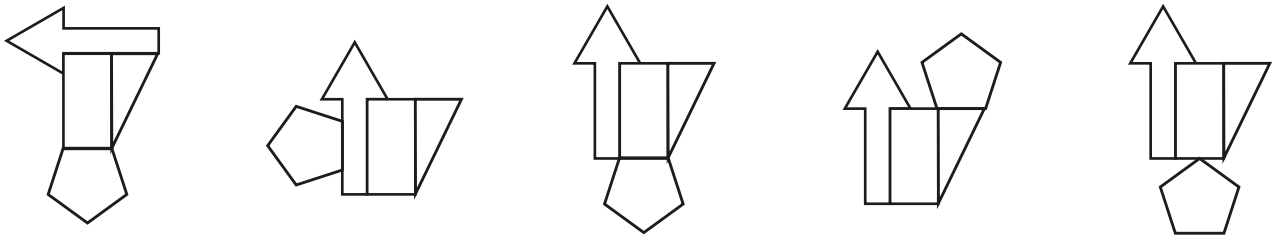

A B C D E

55.

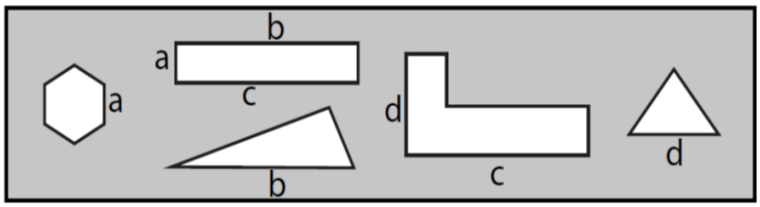

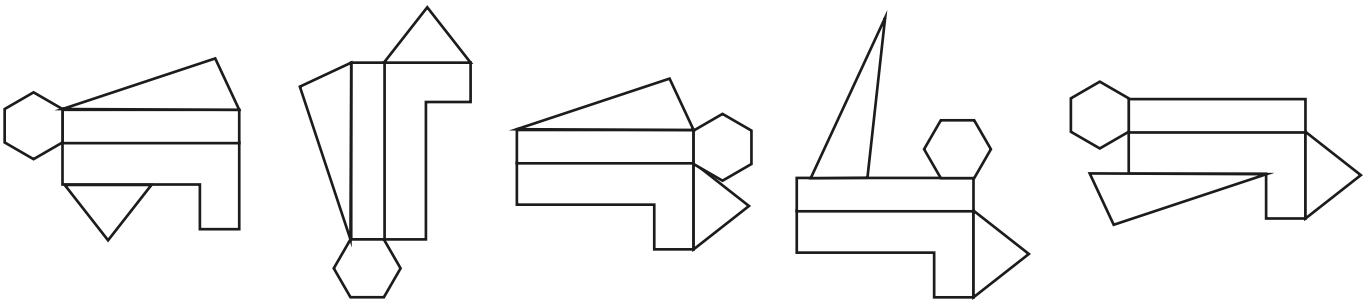

A B C D E

Which option is a plan view of the 3D shape on the left?

56.

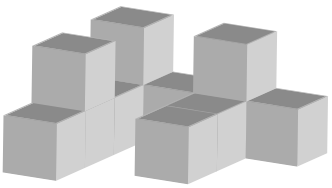

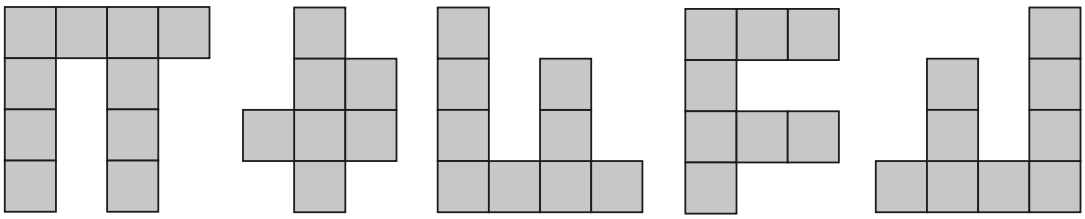

A B C D E

57.

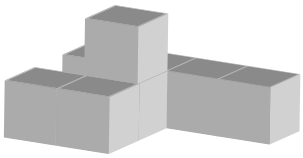

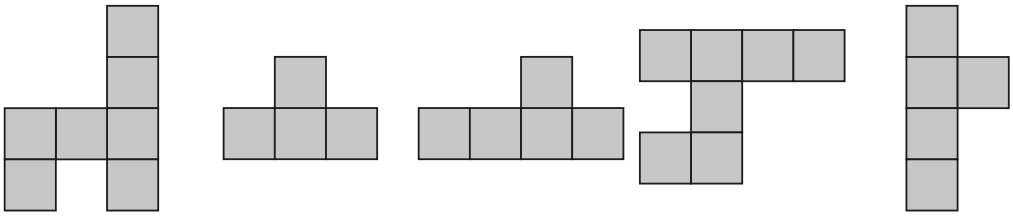

A B C D E

58.

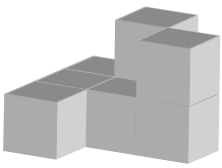

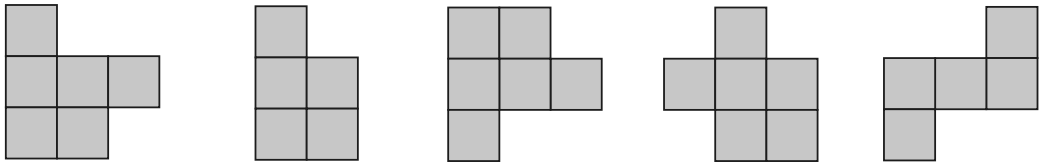

A B C D E

59.

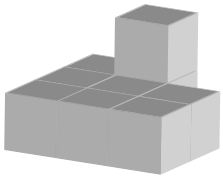

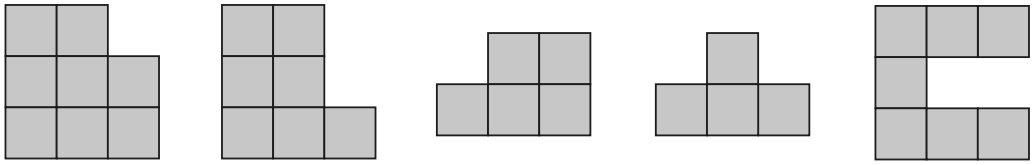

A B C D E

60.

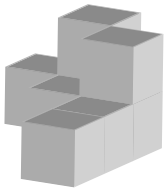

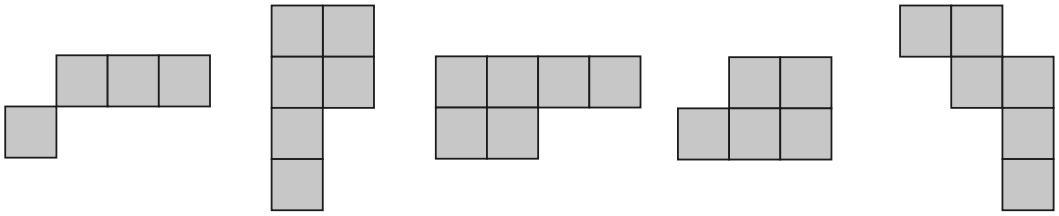

A B C D E

END OF SECTION 3

Section 4 – You have 10 minutes to complete this section

Look at the net on the left. Which cube matches the net?

61.

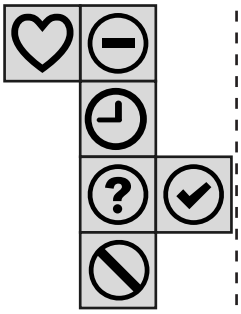

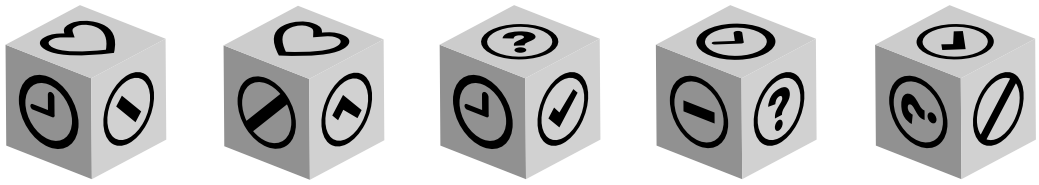

A B C D E

62.

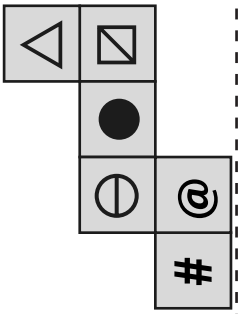

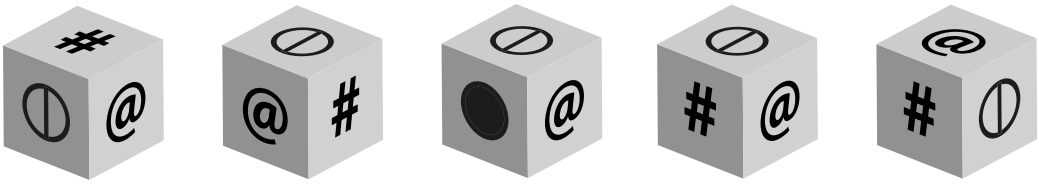

A B C D E

63.

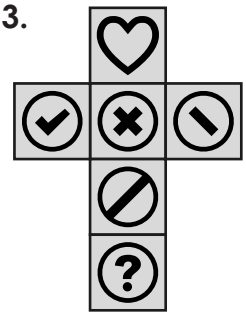

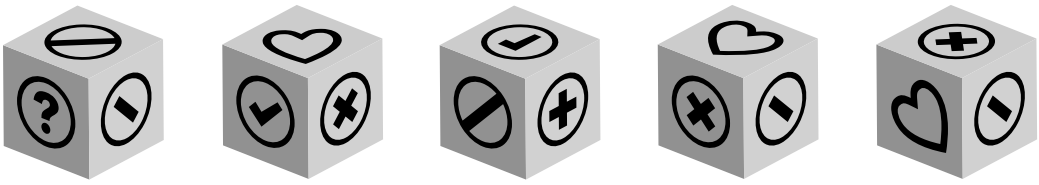

A B C D E

64.

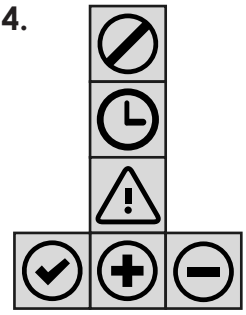

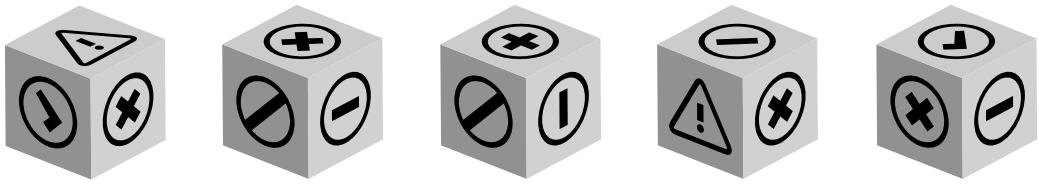

A B C D E

 © Explore Learning GL Levels 4-6 Test Book

65.

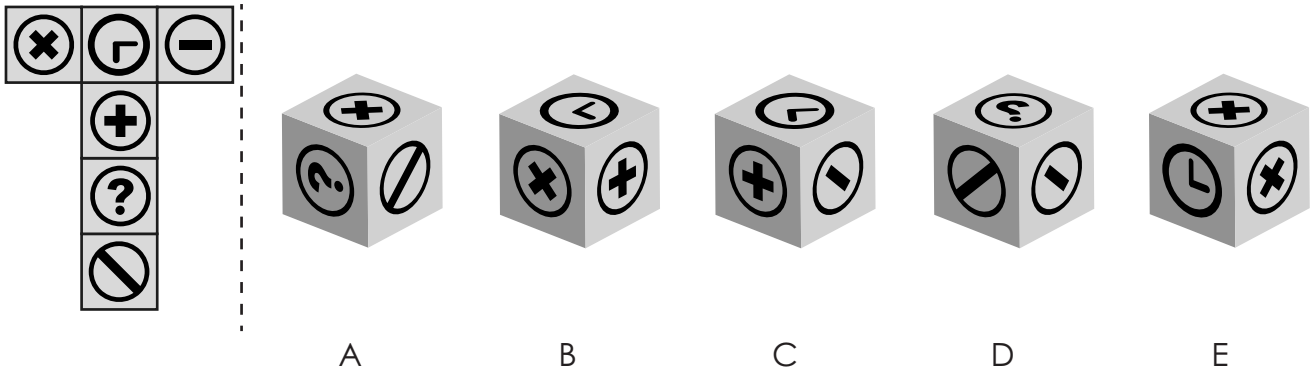

Look at the folded piece of paper with holes punched in it. Which option shows what the paper will look like when it is unfolded?

66.

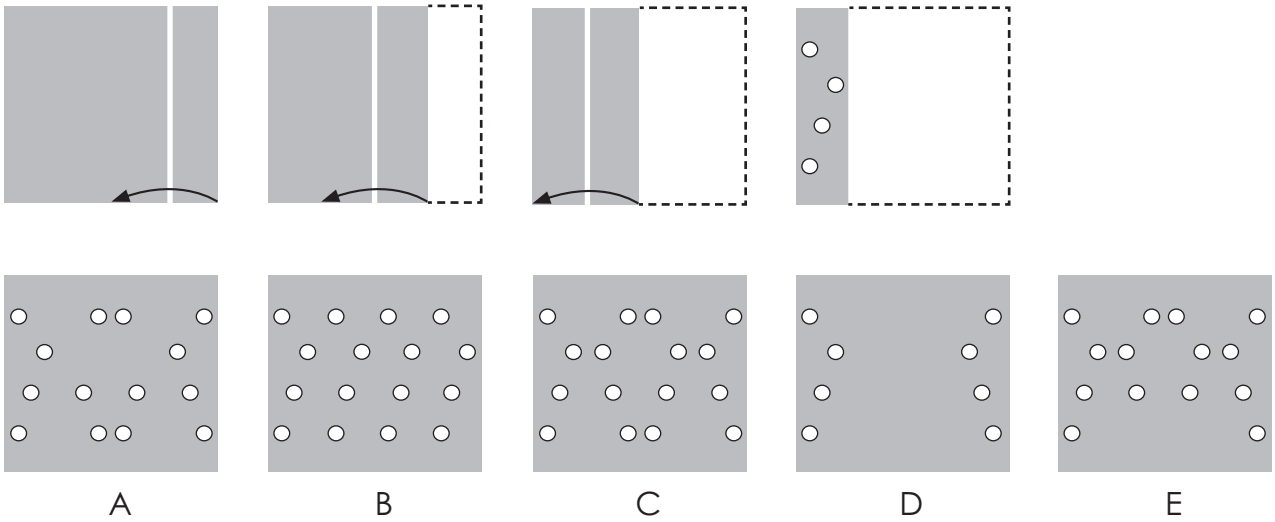

67.

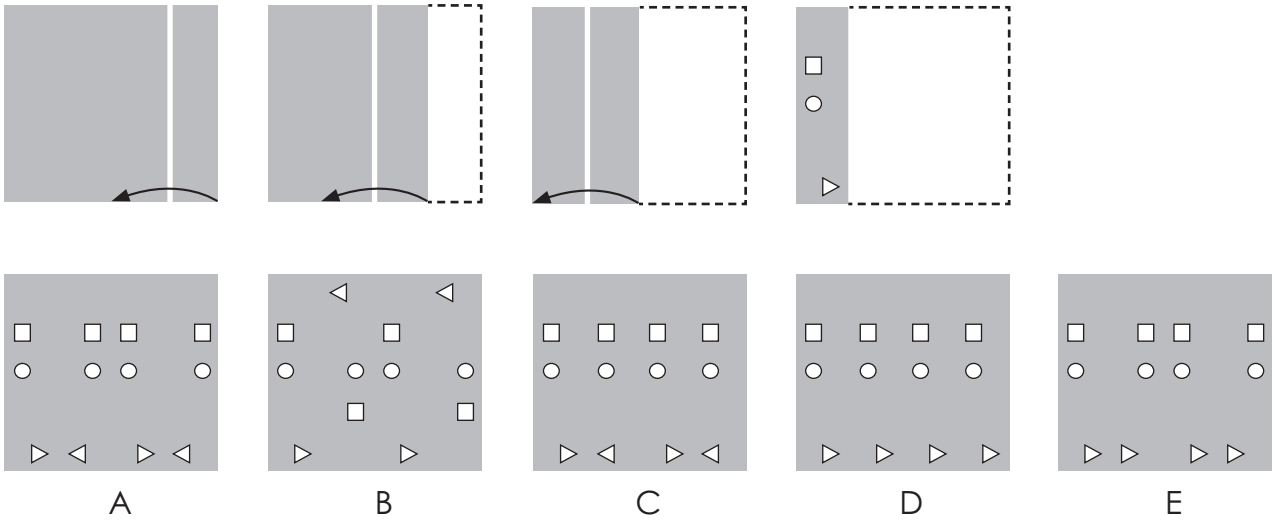

68.

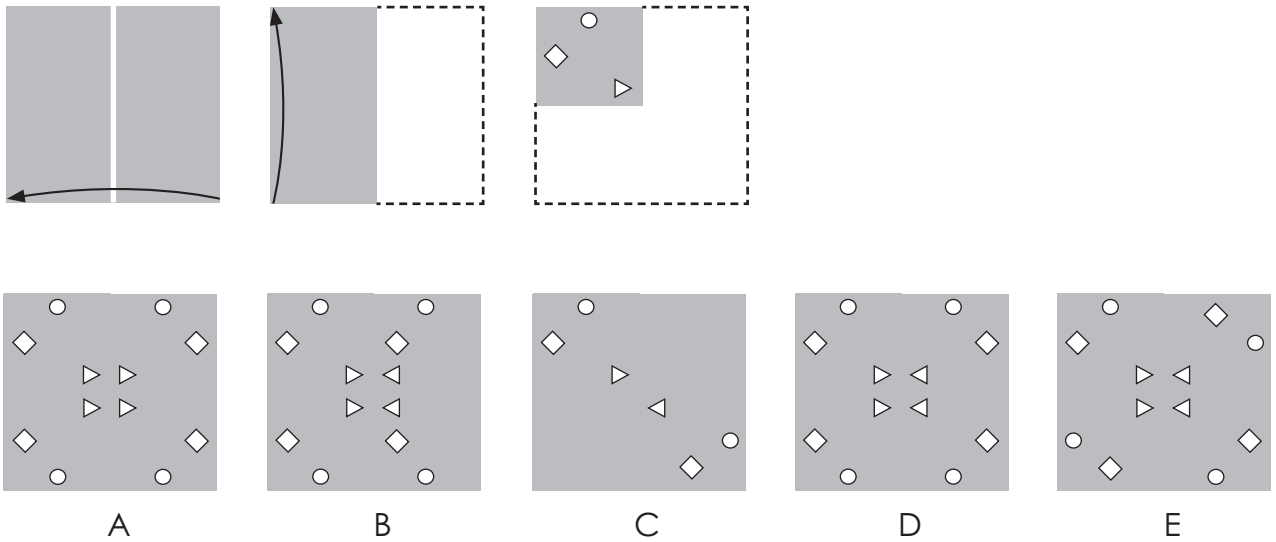

69.

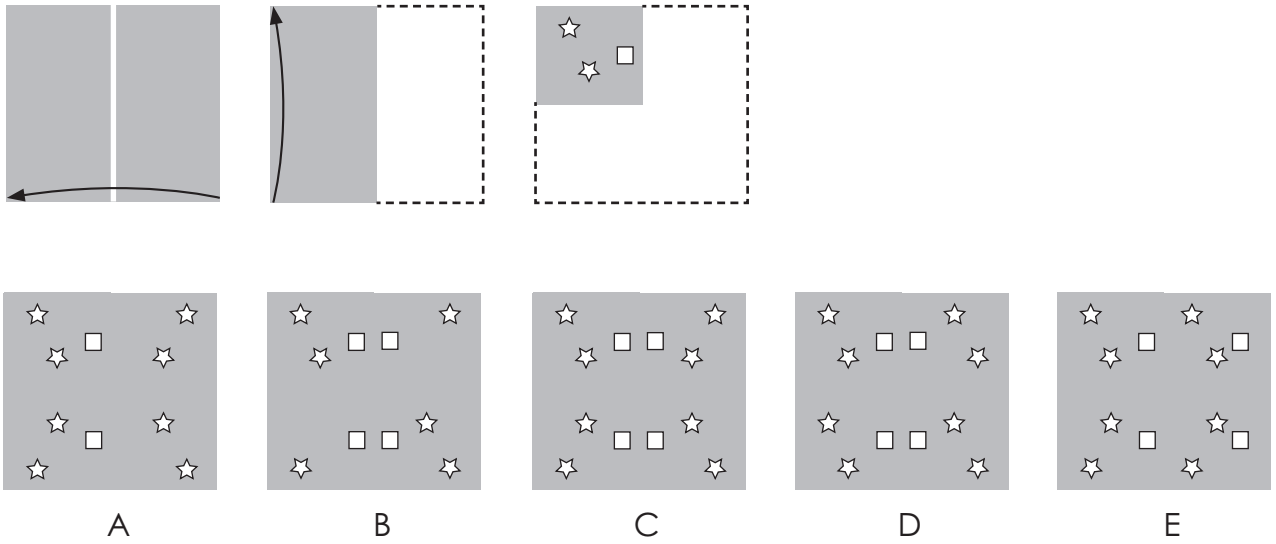

70.

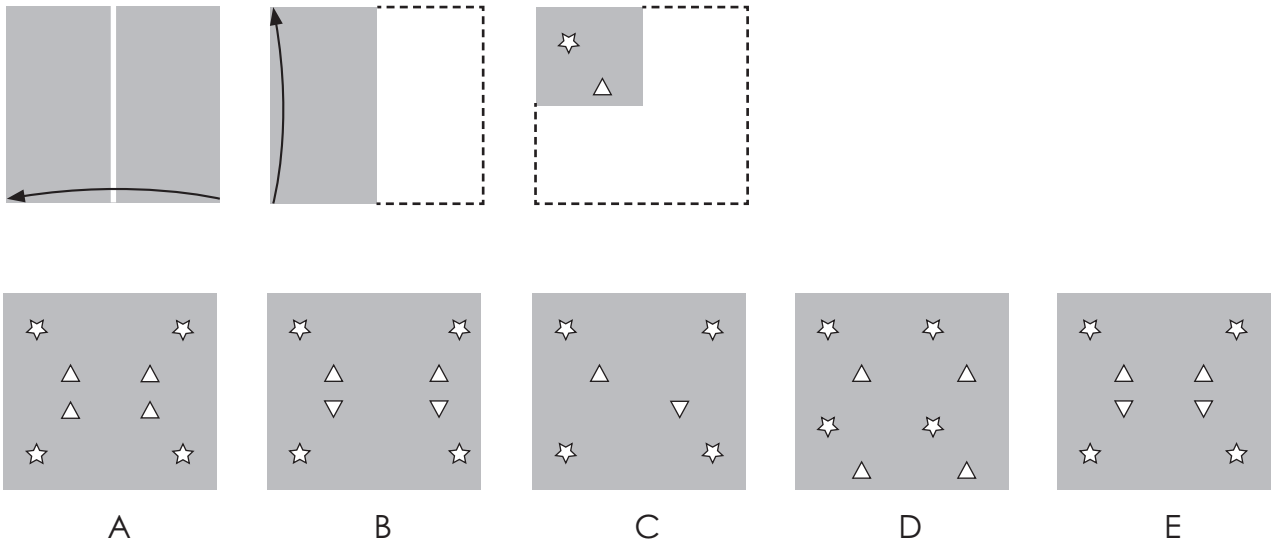

Look at the shape on the left. Identify the identical shape on the right.

71.

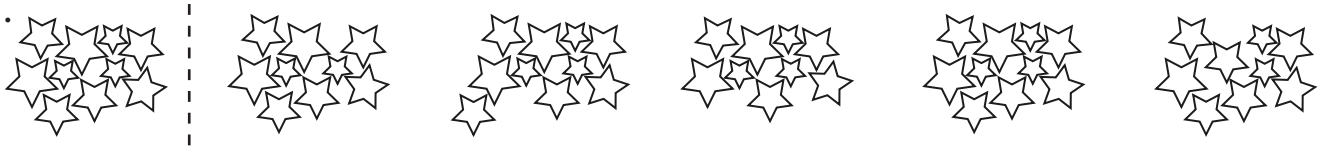

A B C D E

72.

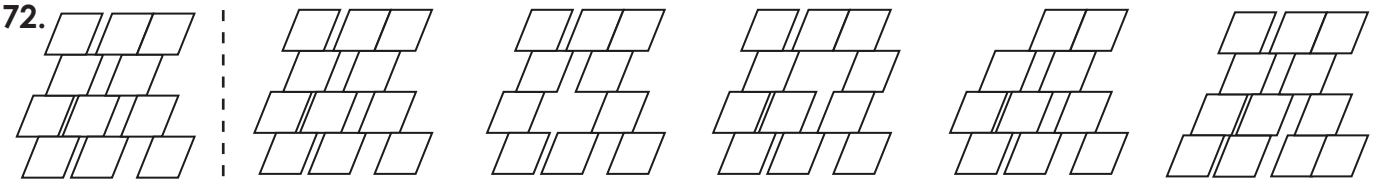

A B C D E

73.

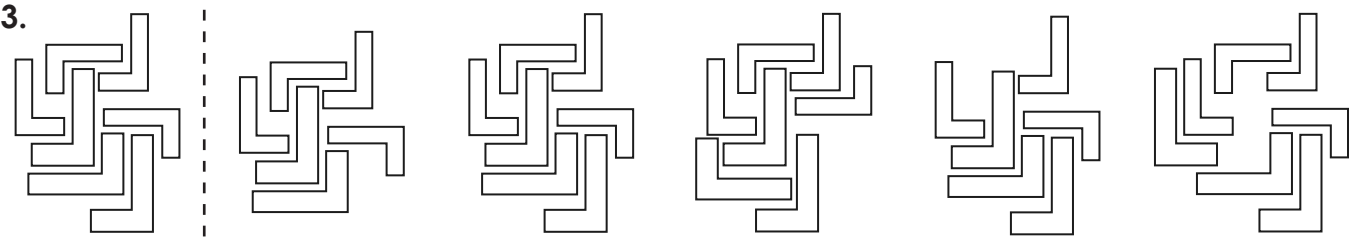

A B C D E

74.

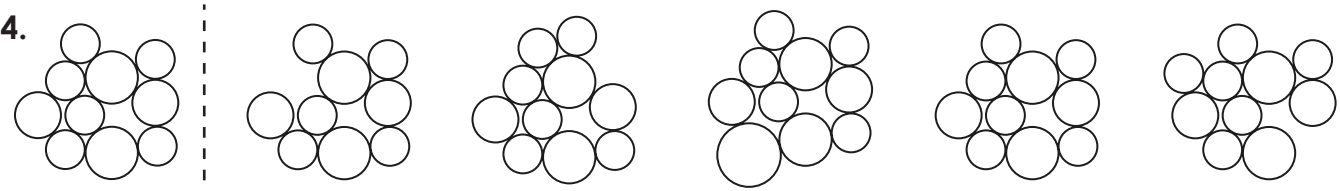

A B C D E

75.

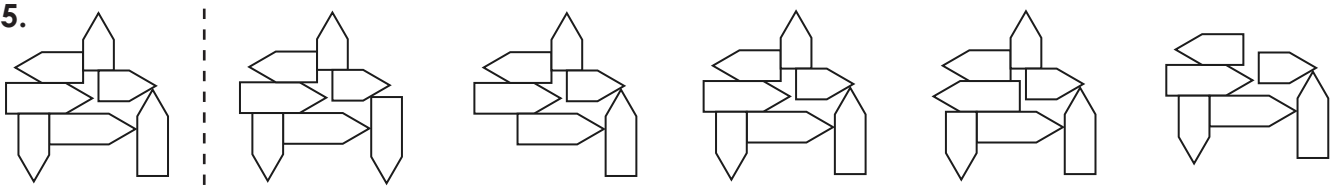

A B C D E

76.

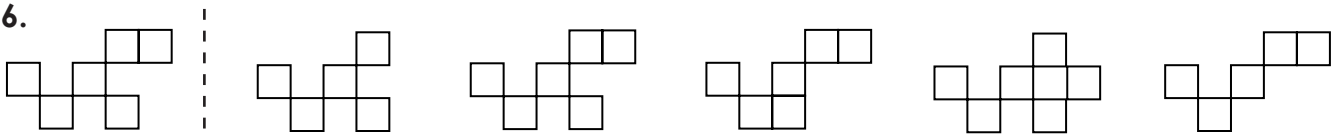

A B C D E

77.

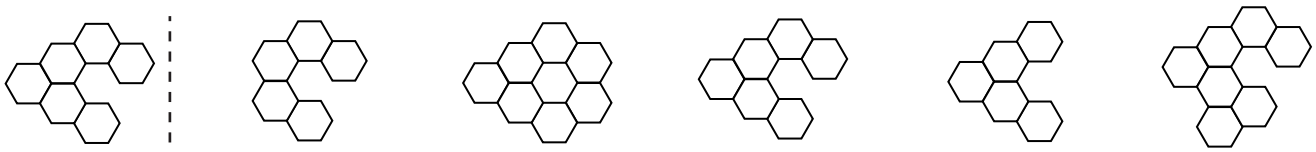

A B C D E

78.

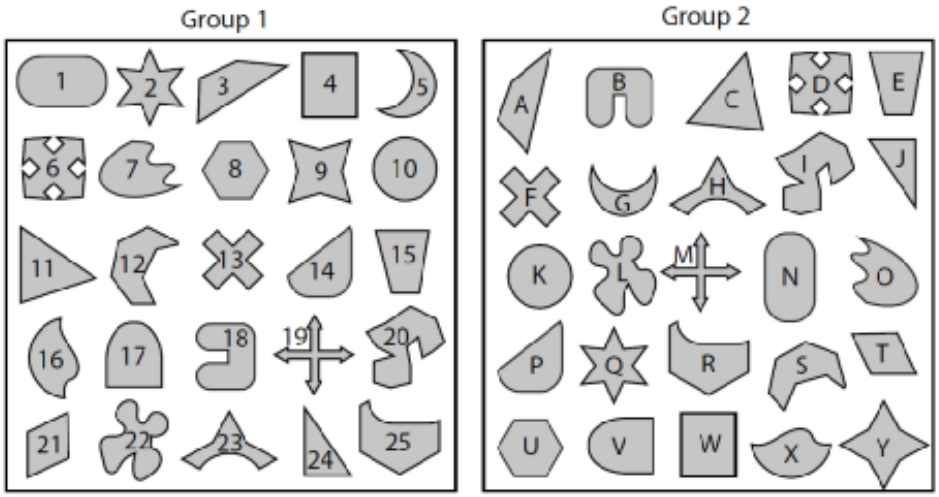

Which shape in Group 2 corresponds to shape number 18 from Group 1?

A. V B. D C. U D. B E. Y

79.

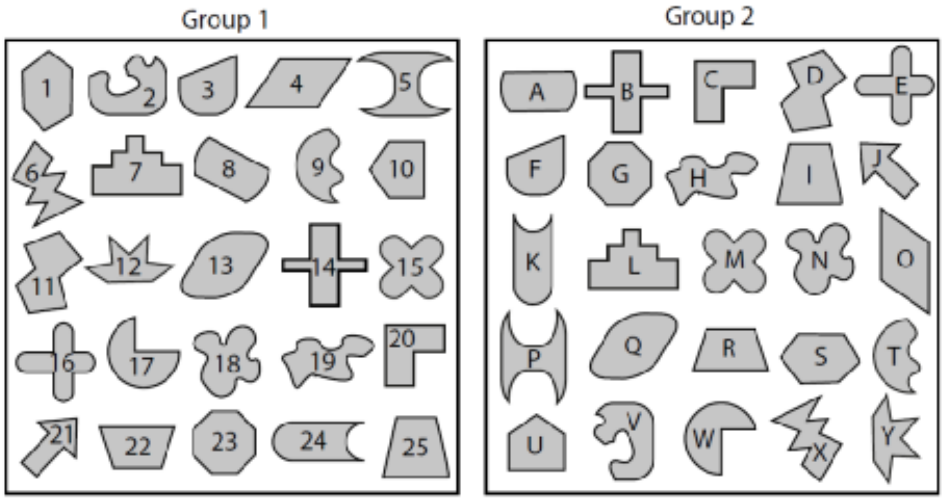

Which shape in Group 2 corresponds to shape number 21 from Group 1?

A. I B. J C. L D. X E. Y

80.

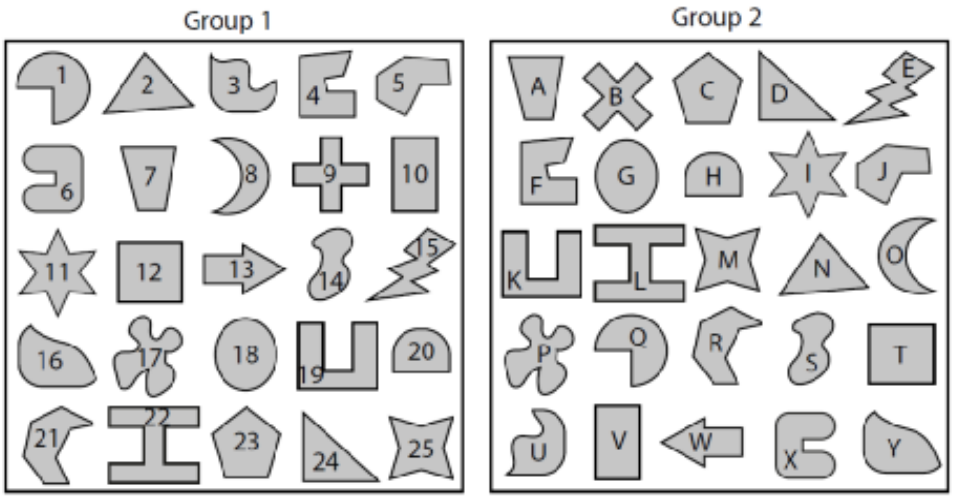

Which shape in Group 2 corresponds to shape number 22 from Group 1?

A. L B. F C. K D. X E. B

END OF SECTION 4

Mock Paper A NVR – Answer Sheet

Candidate's Name:

DATE OF TEST					
Day		Month		Year	

School Name:

DATE OF BIRTH					
Day		Month		Year	

Please mark the boxes with a thin horizontal line like this ▬. Rub out mistakes thoroughly.

Section 1

1 A B C D E	**2** A B C D E	**3** A B C D E	**4** A B C D E	**5** A B C D E	**6** A B C D E
7 A B C D E	**8** A B C D E	**9** A B C D E	**10** A B C D E	**11** A B C D E	**12** A B C D E
13 A B C D E	**14** A B C D E	**15** A B C D E	**16** A B C D E	**17** A B C D E	**18** A B C D E
19 A B C D E	**20** A B C D E				

Section 2

21 A B C D E	**22** A B C D E	**23** A B C D E	**24** A B C D E	**25** A B C D E	**26** A B C D E

27 A B C D E	**28** A B C D E	**29** A B C D E	**30** A B C D E	**31** A B C D E	**32** A B C D E
33 A B C D E	**34** A B C D E	**35** A B C D E	**36** A B C D E	**37** A B C D E	**38** A B C D E
39 A B C D E	**40** A B C D E				

Section 3

41 A B C D E	**42** A B C D E	**43** A B C D E	**44** A B C D E	**45** A B C D E	**46** A B C D E
47 A B C D E	**48** A B C D E	**49** A B C D E	**50** A B C D E	**51** A B C D E	**52** A B C D E
53 A B C D E	**54** A B C D E	**55** A B C D E	**56** A B C D E	**57** A B C D E	**58** A B C D E

 © Explore Learning GL Levels 4-6 Test Book

59	
A	
B	
C	
D	
E	

60	
A	
B	
C	
D	
E	

Section 4

61	
A	
B	
C	
D	
E	

62	
A	
B	
C	
D	
E	

63	
A	
B	
C	
D	
E	

64	
A	
B	
C	
D	
E	

65	
A	
B	
C	
D	
E	

66	
A	
B	
C	
D	
E	

67	
A	
B	
C	
D	
E	

68	
A	
B	
C	
D	
E	

69	
A	
B	
C	
D	
E	

70	
A	
B	
C	
D	
E	

71	
A	
B	
C	
D	
E	

72	
A	
B	
C	
D	
E	

73	
A	
B	
C	
D	
E	

74	
A	
B	
C	
D	
E	

75	
A	
B	
C	
D	
E	

76	
A	
B	
C	
D	
E	

77	
A	
B	
C	
D	
E	

78	
A	
B	
C	
D	
E	

79	
A	
B	
C	
D	
E	

80	
A	
B	
C	
D	
E	

SELF REFLECTION

Take some time to reflect on your review test experience. Although they may sometimes feel stressful, exams can also be valuable learning opportunities.

Your preparation

How confident did you feel going into the exam?

Did you prepare / revise for the test in any way?

Your performance

Did you understand and follow the instructions given for the exam? ☐ yes ☐ no

Did you have enough time to answer all the questions in the exam? ☐ yes ☐ no

Which topics were you most confident answering?

Which topics were you least confident answering?

What emotions did you feel during the exam?

What might you do differently next time?

In preparation for your next exam, write down one thing you will keep doing and one thing you will change for next time.

Keep	Change

 © Explore Learning GL Levels 4-6 Test Book

Mock Paper B – Maths

Read the instructions carefully.

1. This is a multiple-choice paper in which you have to mark your answer to each question on the separate answer sheet.
2. Draw a firm line clearly through the rectangle next to your answer like this ▬. If you make a mistake, rub it out completely and put in your new answer.
3. You will have **50 minutes to answer 50 questions.**
4. You may find some of the questions difficult. If you cannot do a question, do not waste time on it, but go on to the next questions. If you are not sure of an answer, choose the one you think is best.
5. Work as quickly and as carefully as you can.
6. Make sure you can see a clock.
7. Allocate enough time to check your answers at the end.

1. What is the value of 3 in 3,285,421?

A. 3,000,000 B. 300 C. 30,000 D. 300,000 E. 3,000

2. What is the highest common factor (HCF) of 30 and 40?

A. 20 B. 10 C. 40 D. 30 E. 15

3. Which shows $\frac{42}{5}$ as a mixed number?

A. $8\frac{1}{5}$ B. $7\frac{2}{5}$ C. $8\frac{3}{5}$ D. $8\frac{2}{5}$ E. $9\frac{3}{5}$

4. Which of these fractions has the lowest value?

A. $\frac{7}{8}$ B. $\frac{3}{4}$ C. $\frac{1}{4}$ D. $\frac{1}{2}$ E. $\frac{1}{8}$

5. 32 pints = ? gallons

A. 16 gallons B. 2 gallons C. 8 gallons D. 3.2 gallons E. 4 gallons

6.

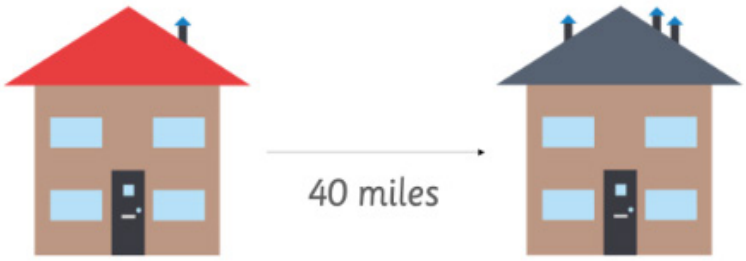

Using the conversion table, convert the distance between the two houses from miles to km.

miles	kilometres
5	8

A. 64 km B. 60 km C. 40 km D. 25 km E. 15 km

7. What is 1.3 l – 1 l?

A. 3l B. 300l C. 300ml D. 30ml E. 3ml

8. Round this number to the nearest whole number.

2.812

A. 2 B. 3 C. 4 D. 2.8 E. 5

9. If a coin is thrown 56 times, how many times is it likely to land on heads?

A. 28 B. 56 C. 30 D. 14 E. 20

10. Write $\frac{45}{75}$ as a percentage.

A. 60% B. 75% C. 45% D. 50% E. 30%

11. Write 28% as a fraction in its simplest form.

A. $\frac{1}{4}$ B. $\frac{7}{25}$ C. $\frac{14}{100}$ D. $\frac{2}{8}$ E. $\frac{1}{7}$

12. What is the missing prime factor of 40?

2 × 2 × 2 × ?

A. 4 B. 1 C. 3 D. 6 E. 5

13. There are 400 books in the school library and 160 of them are non-fiction. What percentage are fiction?

A. 60% B. 40% C. 30% D. 70% E. 50%

14. This tally chart shows the results of a poll in a magazine for dog lovers. It asked people to vote for their favourite breed.

What is the difference in the number of votes between Labrador and Alsatian?

Type of Dog	Number of people
Spaniel	𝍸 𝍸 𝍸 𝍸 𝍸 𝍸|
Poodle	|||
Labrador	𝍸 𝍸 𝍸 𝍸 𝍸 𝍸 𝍸 𝍸||
Alsatian	𝍸
Yorkshire Terrier	𝍸|||

A. 24 B. 37 C. 9 D. 52 E. 18

15. Here are the number of shells Darcey collected from the beach over a week. What is the median?

8, 9, 13, 8, 12, 13, 12

A. 11 B. 9 C. 12 D. 8 E. 10

16. What is the lowest common multiple of 6 and 9?

A. 18 B. 6 C. 3 D. 36 E. 54

17. Multiply 0.2 by 24.

A. 4.8 B. 4.08 C. 0.048 D. 0.48 E. 48

18. At a GP clinic two doctors can see eight patients in an hour. How many patients can four doctors see in 30 minutes?

A. 8 B. 10 C. 12 D. 6 E. 16

19. Paul bought a book from the book shop, which cost £6.23. How much change did Paul get back if he paid with a £20 note?

A. £13.07 B. £12.77 C. £6.17 D. £13.77 E. £10.00

20. A box contains 2 red pens, 3 blue pens and 4 black pens. A pen is picked at random. What is the probability of picking a black pen?

A. 0 B. $\frac{2}{9}$ C. $\frac{4}{9}$ D. $\frac{7}{9}$ E. 1

21. Ottoline threw a ball into the air three times. The first time she threw the ball 1.798 metres into the air. The second time she threw it 2.005 metres in the air and then the third time she threw it 1.998 metres into the air. What was the difference between her highest and lowest throw?

A. 0.270 metres B. 0.203 metres C. 0.204 metres D. 0.206 metres E. 0.207 metres

22. Find 28% of 200.

A. 55 B. 56 C. 57 D. 58 E. 59

23.

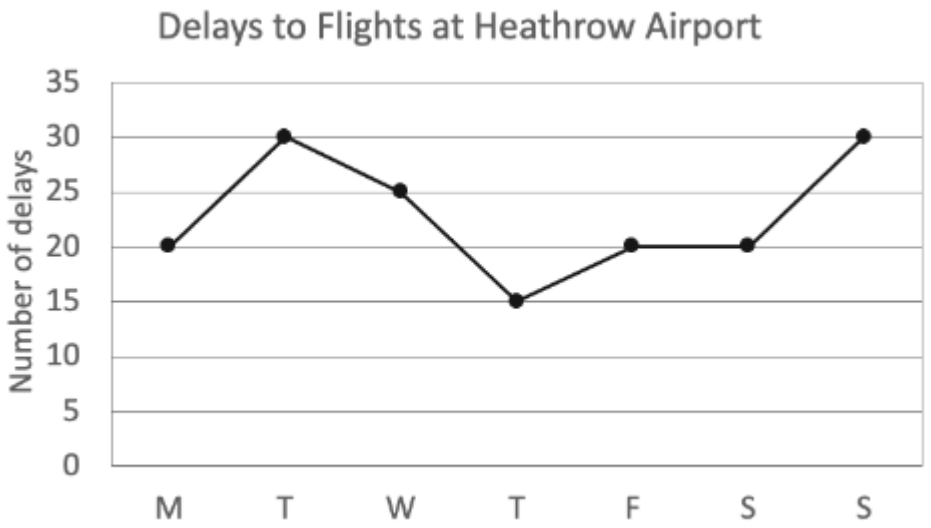

What is the difference between the highest and lowest number of delays?

A. 20 B. 15 C. 30 D. 25 E. 45

24.

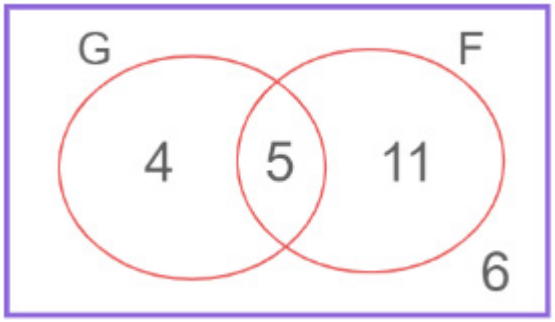

Some adults were asked which countries they have visited.

Here is a Venn diagram showing the situation. How many adults visited France?

G = Germany and F = France

A. 11 B. 4 C. 16 D. 7 E.9

25. A class of thirty students take a test. If five sixths of the class pass, how many students need to retake the test?

A. 30 B. 10 C. 15 D. 6 E. 5

26. If Fiona gets a full book of stickers for good behaviour from school, she will get a treat from her Mum. There are eight pages in a book and 20 stickers per page. If Fiona can earn a maximum of four stickers a day at school, what is the shortest amount of days at school before she can get her treat?

A. 20 days B. 160 days C. 100 days D. 40 days E. 80 days

27. The ratio of blue and black pens in the pen box is 3:4. There are 60 blue pens. How many black pens are there?

A. 60 B. 80 C. 20 D. 30 E. 40

28. Find the number that continues the sequence in the most sensible way.

222, ?, 112, 72, 42, 22

A. 162 B. 152 C. 142 D. 132 E. 122

29. Simplify the following expression:

2c + a - c

A. 2c + a B. c + a C. 2c + c D. c E. a

30. Which is the numeral for five million, four hundred thousand and one?

A. 5,004,001 B. 5,400,001 C. 540,001 D. 5,000,401 E. 54,001

31.

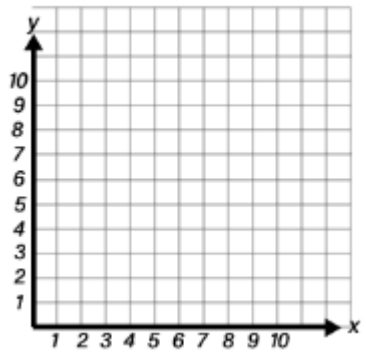

If a rectangle was drawn on the graph below and three of its vertices were (3,4), (8,4) and (3,7). What are the coordinates of the missing vertex?

A. (8, 8) B. (8, 7) C. (3, 8) D. (4, 8) E. (8, 3)

32.

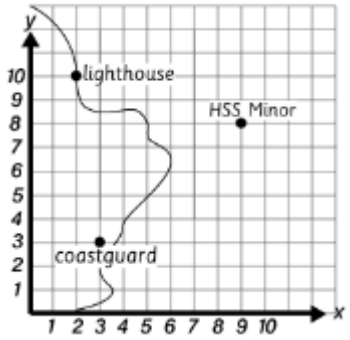

What are the coordinates of the HSS Minor?

A. (8, 8) B. (9, 8) C. (10, 8) D. (8, 9) E. (9, 7)

33. Find the number that continues the series in the most sensible way.

13, 15, 18, 22, 27, ?

A. 29 B. 32 C. 33 D. 30 E. 28

34. a = 4, b = 2 and c = 8

3a + 5b − c = ?

A. 14 B. 10 C. 16 D. 18 E. 12

35. A plastic container holds 1.7 litres and a bottle holds 1150ml. What is the difference in the capacity of the plastic container and the bottle?

A. 500ml B. 850ml C. 650ml D. 550ml E. 600ml

36. One small cube has a volume of $3cm^3$. If a larger cube is made up of 16 of the smaller cubes, what will the volume of the larger cube be?

A. $62cm^3$ B. $48cm^3$ C. $68cm^3$ D. $54cm^3$ E. $36cm^3$

37. Find the number that continues the sequence in the most sensible way.

2, 4, 12, 48, 240, ?

A. 960 B. 1440 C. 620 D. 790 E. 480

38.

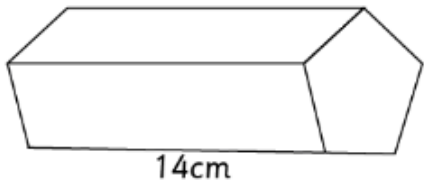

If this pentagonal prism has a length of 14cm and its pentagonal face has an area of 25cm², what is its volume?

A. 250cm³ B. 270cm³ C. 290cm³ D. 320cm³ E. 350cm³

39.

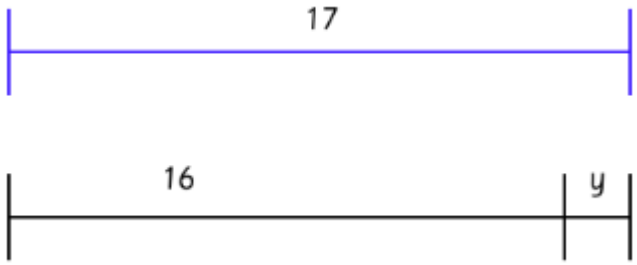

Write an equation that says that the length of the blue line on top is the same as the length of the black line at the bottom.

A. 17 + 16 = y B. 17 = 16 + y C. y + 17 = 16 D. 17 - y = 6 E. 6 + 1 = 7

40. Which of the following letters has no lines of symmetry?

A. T B. Q C. X D. O E. Y

41.

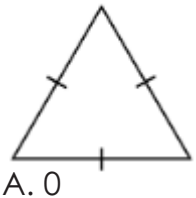

What is the order of rotational symmetry of this shape?

A. 0 B. 5 C. 3 D. 1 E. 2

42. My dad was born in MCMLXX. What year was he born?

A. 2000 B. 1970 C. 1963 D. 1982 E. 1980

43. Which of these is the next triangular number?

1, 3, 6, 10, 15, 21, ?

A. 26 B. 28 C. 36 D. 40 E. 45

44. What is the next square number?

25, 36, 49, ?

A. 64 B. 62 C. 58 D. 56 E. 52

45. What is the mean of this set of numbers?

22, 43, 17, 10, 9, 35, 11

A. 21 B. 15 C. 18 D. 10 E. 26

46. Suzie is 12 and Angela is 8. Their aunt gives them £60 to be shared in the ratio of their ages. How much will Angela get?

A. £8 B. £20 C. £36 D. £12 E. £24

47. Rachel drew a picture of the school playground using a scale of 1cm to 10m. On the plan the playground is 4cm long. What is the real length of the playground?

A. 20m B. 40cm C. 4m D. 40m E. 100cm

48. Here are the scores of a contest:

Contest Scores									
10,	11,	11,	12,	13,	14,	14,	14,	14,	15

What is the mode of these scores?

A. 14 B. 15 C. 12 D. 10 E. 11

49. Here is a coach timetable.

Explore Travel – coach timetable			
London	07:30	10:30	13:30
Chelmsford	09:02	12:05	15:06
Ipswich	10:18	13:20	16:25
Norwich	12:05	15:08	18:15

Sid is planning to catch the 13:30 coach from London to Ipswich.

The coach arrived in Ipswich 25 minutes late and it took Sid 12 minutes to reach his final destination.

At what time did Sid arrive? Give your answer using the 24-hour clock.

A. 17:20 B. 18:15 C. 15:45 D. 17:02 E. 16:25

50.

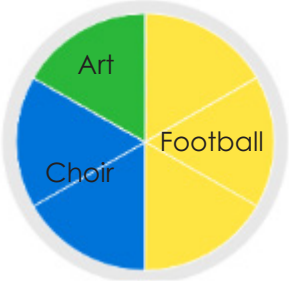

This pie chart shows the number of children who go to different after-school clubs on Mondays. Green is Art, Blue is Choir and Yellow is Football.

There are 24 children who go to Football club.

How many children go to Art club on Monday?

A. 9 B. 2 C. 4 D. 8 E. 6

End of Test

Mock Paper B Maths – Answer Sheet

Candidate's Name:

DATE OF TEST					
Day		Month		Year	

School Name:

DATE OF BIRTH					
Day		Month		Year	

Please mark the boxes with a thin horizontal line like this ▬. Rub out mistakes thoroughly.

1 A B C D E	**2** A B C D E	**3** A B C D E	**4** A B C D E	**5** A B C D E
6 A B C D E	**7** A B C D E	**8** A B C D E	**9** A B C D E	**10** A B C D E
11 A B C D E	**12** A B C D E	**13** A B C D E	**14** A B C D E	**15** A B C D E
16 A B C D E	**17** A B C D E	**18** A B C D E	**19** A B C D E	**20** A B C D E
21 A B C D E	**22** A B C D E	**23** A B C D E	**24** A B C D E	**25** A B C D E

26 A B C D E	**27** A B C D E	**28** A B C D E	**29** A B C D E	**30** A B C D E
31 A B C D E	**32** A B C D E	**33** A B C D E	**34** A B C D E	**35** A B C D E
36 A B C D E	**37** A B C D E	**38** A B C D E	**39** A B C D E	**40** A B C D E
41 A B C D E	**42** A B C D E	**43** A B C D E	**44** A B C D E	**45** A B C D E
46 A B C D E	**47** A B C D E	**48** A B C D E	**49** A B C D E	**50** A B C D E

Mock Paper B – English

Read the instructions carefully.

1. You have a passage to read and then answer some questions about it. You can look back at the passage to check your answers as many times as you want.
2. There are three sections of spelling, punctuation and grammar exercises to do.
3. This is a multiple-choice paper in which you have to mark your answer to each question on the separate answer sheet.
4. Draw a firm line clearly through the rectangle next to your answer like this ▬ . If you make a mistake, rub it out completely and put in your new answer.
5. You have **45 minutes to answer 56 questions.**
6. You may find some of the questions difficult. If you cannot do a question, do not waste time on it, but go on to the next questions. If you are not sure of an answer, choose the one you think is best.
7. Work as quickly and as carefully as you can.
8. Make sure you can see a clock.
9. Allocate enough time to check your answers at the end.

Read the extract from *Jo's Boys* by Louisa M. Alcott then answer the questions that follow.

This was the beginning of the summer holiday, and it was curious to see what a pleasant little stir Dan's and Emil's coming made in the quiet life of the studious community; for they seemed to bring a fresh breeze with them that enlivened everyone. Many of the collegians remained during vacation; and Plumfield and Parnassus did their best to make these days pleasant for them, since most came from distant States, were poor, and had few opportunities but this for culture or amusement. Emil was hail-fellow-well-met with men and maids, and went rollicking about in true sailor fashion; but Dan stood rather in awe of the 'fair girl-graduates', and was silent when among them, eyeing them as an eagle might a flock of doves. He got on better with the young men, and was their hero at once. Their admiration for his manly accomplishments did him good; because he felt his educational defects keenly, and often wondered if he could find anything in books to satisfy him as thoroughly as did the lessons he was learning from Nature's splendidly illustrated volume. In spite of his silence, the girls found out his good qualities, and regarded 'the Spaniard', as they named him, with great favour; for his black eyes were more eloquent than his tongue, and the kind creatures tried to show their friendly interests in many charming ways.

He saw this, and endeavoured to be worthy of it—curbing his free speech, toning down his rough manners, and watching the effect of all he said and did, anxious to make a good impression. The social atmosphere warmed his lonely heart, the culture excited him to do his best, and the changes which had taken place during his absence, both in himself and others, made the old home seem like a new world. After the life in California, it was sweet and restful to be here, with these familiar faces round him, helping him to forget much that he regretted, and to resolve to deserve more entirely the confidence of these good fellows, the respect of these innocent girls.

So there was riding, rowing, and picnicking by day, music, dancing, and plays by night; and everyone said there had not been so gay a vacation for years. Bess kept her promise, and let the dust gather on her beloved clay while she went pleasuring with her mates or studied music with her father, who rejoiced over the fresh roses in her cheeks and the laughter which chased away the dreamy look she used to wear. Josie quarrelled less with Ted; for Dan had a way of looking at her which quelled her instantly, and had almost as good an effect upon her rebellious cousin. But Octoo did even more for the lively youth, who found that her charms entirely eclipsed those of the bicycle which had been his heart's delight before. Early and late he rode this untiring beast, and began to gain flesh—to the great joy of his mother, who feared that her beanstalk was growing too fast for health.

Demi, finding business dull, solaced his leisure by photographing everybody he could induce to sit or stand to him, producing some excellent pictures among many failures; for he had a pretty taste in grouping, and endless patience. He might be said to view the world through the lens of his camera, and seemed to enjoy himself very much squinting at his fellow beings from under a bit of black cambric. Dan was a treasure to him; for he took well, and willingly posed in his Mexican costume, with horse and hound, and all wanted copies of these effective photographs. Bess, also, was a favourite sitter; and Demi received a prize at the Amateur Photographic Exhibition for one of his cousin with all her hair about her face, which rose from the cloud of white lace draping the shoulders. These were freely handed round by the proud artist; and one copy had a tender little history yet to be told.

Section 1

1. What was the impact of Dan's and Emil's arrival on the community during summer vacation?

A They brought a sense of calm and tranquillity.

B They caused disruption and chaos.

C They brought a fresh and lively atmosphere.

D They brought presents.

E They were largely ignored by the community.

2. Choose one alternative word for the word 'rejoiced', as used in the context of the text.

A cried

B loving

C delighted

D devastation

E pained

3. How did Emil behave among the students during the vacation?

A He was reserved and silent.

B He was rollicking and sociable.

C He kept to himself and avoided interactions.

D He was indifferent to the others.

E He was peaceful and kind.

4. How did Dan feel about the 'fair girl-graduates'?

A He felt comfortable and chatty among them.

B He admired them and was silent in their presence.

C He was indifferent and didn't notice them much.

D He was dismissive of their presence.

E He was uncomfortable and shy among them.

5. Why did Dan try to curb his free speech and tone down his rough manners?

A He was asked to do so by the community.

B He wanted to make a good impression on the others.

C He was trying to avoid attention.

D He was imitating Emil's behaviour.

E He was afraid he would be told off.

6. How did the social atmosphere affect Dan?

A It made him more reserved and distant.

B It warmed his lonely heart and excited him to do his best.

C It had no effect on him.

D It made him regret being there.

E It made him upset and he wanted to cry.

7. What hobby did Demi take up during the vacation?

A painting landscapes

B playing musical instruments

C photography

D horseback riding

E cookery

8. What is the below quote an example of?

'Plumfield and Parnassus did their best'

A alliteration

B an idiom

C personification

D a rhetorical question

E imagery

9. In paragraph three, what three things are said to be done in the day? Pick three.

A playing

B riding

C swimming

D rowing

E picnicking

10. Choose one alternative word for the word 'rebellious', as used in the context of the text.

A docile

B submissive

C excitable

D pretentious

E defiant

11. What time of year is this passage set?

A Spring

B Summer

C Autumn

D Winter

E We do not know.

12. In the below quote, which word is a proper noun?

'After the life in California, it was sweet and restful to be here…'

A sweet

B California

C here

D be

E After

13. Choose one alternative word for the word 'eclipsed', as used in the context of the text.

A outshone

B inshined

C created

D forgotten

E fought

14. Select the correct meaning of the word 'patience'.

A An act of resigning from a job or office.

B Allow oneself to enjoy the pleasure of.

C Having or showing a friendly, generous, and considerate nature.

D The ability to accept delay, suffering, or annoyance without complaining or becoming angry.

E Generous in giving to those in need.

15. How did the girls view Dan, and what nickname did they give him?

A They disliked him, and they called him 'The Outsider'.

B They regarded him with favour, and they named him 'The Spaniard'.

C They found him arrogant, and they called him 'The Lone Wolf'.

D They were indifferent and did not give him a nickname.

E They all loved him but did not give him a nickname.

16. Select the correct meaning of the word 'defects'.

A A shortcoming, imperfection or lack.

B A narrow space between two surfaces that have broken or been moved apart.

C An allotted place in an arrangement or scheme.

D Cause (someone) to deviate from an intended purpose.

E Prevent (someone) from concentrating on something.

17. For what did Demi receive a prize for at the Amateur Photographic Exhibition?

A A picture of landscapes.

B A picture of Josie.

C A picture of Dan.

D A picture of Bess.

E A picture of Ted's bicycle.

18. Why was Octoo important to Ted during the vacation?

A Octoo was Ted's favourite pet.

B Octoo had a calming influence on Ted.

C Octoo's charms eclipsed Ted's bicycle.

D Ted disliked Octoo.

E Ted only wanted to spend time with Octoo.

19. What did Josie and Ted quarrel less about during the vacation?

A Study habits.

B Dan's arrival.

C Josie's rebellious nature.

D Octoo's influence on Ted.

E Life in California.

20. Select the correct meaning of the word **'quelled'**.

A Subdue or silence (someone).

B Resolve or reach an agreement about (an argument or problem).

C Fasten (something) securely in a particular place or position.

D (Of lines) tend to meet at a point.

E Bring together or into contact so that a real or notional link is established.

Spelling Exercise

This exercise contains **spelling** mistakes. On each numbered line there is either **one** mistake or **no mistake**. Find the group of words with the mistake in it and mark its letter on your answer sheet. **If there is no mistake, mark N.**

21. Tyla went to the hairdresser to get her hair cut. She had two inchs taken off.

A	B	C	D	N

22. I needed to go to the library to save a few files that I need for school.

A	B	C	D	N

23. Four thiefs broke into my friend's house this weekend and took their necklace.

A	B	C	D	N

24. When I went to the dentist, the dentist said my tooths were very clean.

A	B	C	D	N

25. My friend Jerry likes to crack his nuckles and it makes a horrid noise!

A	B	C	D	N

26. Our downstairs toilet was overflowing so we had to call a plumber.

A	B	C	D	N

27. My dad enjoys reading the sports colum in the newspaper every Saturday.

A	B	C	D	N

28. Yara fougt for what she thought was right and went to the protest alone.

A	B	C	D	N

29. Chlorophyl is the substance that gives green plants their colour.

A	B	C	D	N

30. The dancers practised every day until they syncronised their movements.

A	B	C	D	N

31. The bees decided to have a mutiny against their queen.

A	B	C	D	N

Punctuation Exercise

In this exercise there are some mistakes in the use of **punctuation**. On each numbered line there is either **one** mistake or **no mistake**. Find the group of words with the mistake in it and mark its letter on your answer sheet. **If there is no mistake, mark N.**

32. After the movie, we went, to the nearby café for some snacks.

A	B	C	D	N

33. "Make a move—and fast!" said Gerry, who thought the monster was near.

A	B	C	D	N

34. The cat, who often causes trouble knocked over the vase.

A	B	C	D	N

35. He had many hobbies: such as painting, playing the guitar and hiking.

A	B	C	D	N

36. When I go to bed in the evening, I like to read a book to relax and unwind

A	B	C	D	N

37. It is important to keep your eye on the prize if you want to win?

A	B	C	D	N

38. Lets meet up for dinner next week because I'm going to be in town!

A	B	C	D	N

39. On the farm I visited, a gold ring dangled from a cow's nose.

A	B	C	D	N

40. Remember to bring the essentials for the trip: sunscreen and your passport.

A	B	C	D	N

 © Explore Learning GL Levels 4-6 Test Book

41. She wanted to buy the following items - eggs, milk, bread and cheese.

A	B	C	D	N

42. I wanted to go to the grocery store today. (It was closed for renovations).

A	B	C	D	N

43. For my snack, my brother packed me an apple some crisps and a drink.

A	B	C	D	N

Grammar Exercise

In this exercise, choose the correct word or short phrase to complete each sentence. Each sentence must make sense and use Standard English.

44. I wish I had _____ how cold it was going to be before coming.

A. know B. knew C. known D. now E. new

45. We _____ all going to watch the Christmas lights being turned on tonight.

A. where B. were C. wear D. we're E. was

46. Hopefully _____ are going to enjoy the swimming pool tomorrow.

A. their B. there C. they're D. they E. the

47. Queen Elizabeth II's _____ lasted from the industrial age to the Internet age.

A. rain B. ren C. wren D. rein E. reign

48. On Sports Day, Maya _____ the ball as far as she could!

A. through B. thorough C. threw D. throw E. throne

49. The day after my birthday, I used my money to _____ some toys.

A. buy B. bye C. by D. bi E. bide

50. Can you please go to the kitchen and _____ me a glass of squash?

A. pore B. pour C. paw D. poor E. pair

Identify the part of the sentence that contains the object.

51. They bought a new shiny laptop yesterday to use for studying.

A	B	C	D	N

52. My friend Freda placed her new book on the wooden table.

A	B	C	D	N

Identify the part of the sentence that contains an adverb.

53. The police officer told the person in the blue car to stop driving fast.

A	B	C	D	N

54. I need to drink my tea quite quickly as I have a train to catch.

A	B	C	D	N

Identify the part of the sentence that contains a pronoun.

55. Tom was working hard to complete a coding course, which he enjoyed a lot.

A	B	C	D	N

56. The boy tried on the shorts and looked at himself in the mirror.

A	B	C	D	N

END OF TEST

 © Explore Learning GL Levels 4-6 Test Book

Mock Paper B English – Answer Sheet

Candidate's Name:

DATE OF TEST					
Day		Month		Year	

School Name:

DATE OF BIRTH					
Day		Month		Year	

Please mark the boxes with a thin horizontal line like this ▬. Rub out mistakes thoroughly.

Section 1: Comprehension

1	**2**	**3**	**4**	**5**	
A	A	A	A	A	
B	B	B	B	B	
C	C	C	C	C	
D	D	D	D	D	
E	E	E	E	E	
6	**7**	**8**	**9**	**10**	
A	A	A	A	A	
B	B	B	B	B	
C	C	C	C	C	
D	D	D	D	D	
E	E	E	E	E	
11	**12**	**13**	**14**	**15**	
A	A	A	A	A	
B	B	B	B	B	
C	C	C	C	C	
D	D	D	D	D	
E	E	E	E	E	
16	**17**	**18**	**19**	**20**	
A	A	A	A	A	
B	B	B	B	B	
C	C	C	C	C	
D	D	D	D	D	
E	E	E	E	E	

Section 2: Spelling

21 A B C D N	**22** A B C D N	**23** A B C D N	**24** A B C D N	**25** A B C D N	**26** A B C D N
27 A B C D N	**28** A B C D N	**29** A B C D N	**30** A B C D N	**31** A B C D N	

Section 3: Punctuation

32 A B C D N	**33** A B C D N	**34** A B C D N	**35** A B C D N	**36** A B C D N	**37** A B C D N
38 A B C D N	**39** A B C D N	**40** A B C D N	**41** A B C D N	**42** A B C D N	**43** A B C D N

Section 3: Grammar

44 A B C D E	**45** A B C D E	**46** A B C D E	**47** A B C D E	**48** A B C D E	**49** A B C D E

 © Explore Learning GL Levels 4-6 Test Book

50	
A	
B	
C	
D	
E	

51	
A	
B	
C	
D	
N	

52	
A	
B	
C	
D	
N	

53	
A	
B	
C	
D	
N	

54	
A	
B	
C	
D	
N	

55	
A	
B	
C	
D	
N	

56	
A	
B	
C	
D	
N	

Mock Paper B – VR

Read the instructions carefully.

1. This is a multiple-choice paper in which you have to mark your answer to each question on the separate answer sheet.
2. The paper contains a number of different types of question. Each question type starts with an explanation of what to do.
3. Some questions require more than one answer to be marked. Read the instructions carefully.
4. Draw a firm line clearly through the rectangle next to your answer like this ▬ . If you make a mistake, rub it out completely and put in your new answer.
5. You have **60 minutes to answer 80 questions.**
6. You may find some of the questions difficult. If you cannot do a question, do not waste time on it, but go on to the next questions. If you are not sure of an answer, choose the one you think is best.
7. Work as quickly and as carefully as you can.
8. Make sure you can see a clock.
9. Allocate enough time to check your answers at the end.

 © Explore Learning GL Levels 4-6 Test Book

In the questions below, move **one** letter from the word on the left to the word on the right, to create **two** new words. The letters **must not** be rearranged. Both new words must make sense. Choose the letter that moves. **Mark your answer on the answer sheet.**

1. feast palm

A. f B. e C. a D. s E. t

2. wheat corn

A. w B. h C. e D. a E. t

3. court vice

A. c B. o C. u D. r E. t

4. clean plum

A. c B. l C. e D. a E. n

5. stage sock

A. s B. t C. a D. g E. e

6. abroad rise

A. a B. b C. r D. o E. d

7. mainly char

A. m B. a C. i D. n E. l

Find the pair of letters that continues the series in the most sensible way. Choose one pair from the answers below. **Mark your answer on the answer sheet.**

A B C D E F G H I J K L M N O P Q R S T U V W X Y Z

8. CD, RG, HK, YP, QV, ?

A. JC B. KD C. KC D. IC E. ID

9. TE, UG, WJ, ZN, DS, ?

A. JV B. IX C. PR D. IY E. CT

10. DB, FE, JJ, PQ, XZ, ?

A. JI B. HL C. HK D. IH E. KK

11. CI, OT, BF, PS, EG, ?

A. UV B. VT C. TV D. VU E. TU

12. ER, FS, GT, HU, IV, ?

A. KE B. JZ C. NI D. JW E. NP

13. VL, LW, CI, UV, NJ, ?

A. GX B. GW C. HW D. HY E. FX

14. YE, OO, FZ, XL, QY, ?

A. LM B. KN C. KM D. LL E. JN

Read the following information, then find the correct answer to the question and mark it on the answer sheet.

15. Miguel is at a baseball game at a large stadium. The stadium's total capacity is 50,000 seats. During this game, 65% of the stadium's seats are occupied by fans. How many seats are occupied by fans?

A. 35,000 B. 33,750 C. 32,500 D. 34,000 E. 32,000

16. Emily, Jack, Sarah and Liam participated in an art competition. They all painted beautiful pictures. Emily painted two more pictures than Jack. Liam painted three fewer pictures than Emily. Sarah painted the same number of pictures as Emily. Jack painted 10 pictures. Who painted fewer pictures than Jack?

A. Emily B. Jack C. Sarah D. Liam E. Nobody

17. Maya's watch is 7 minutes slow. Her appointment, which should have started at 15:45, is running 10 minutes late. What time does Maya's watch show when the appointment starts?

A. 15:55 B. 16:02 C. 15:42 D. 15:48 E. 15:28

Find the **two** words, one from each group, that are most similar in meaning. Select the **two** words from the options below. **Mark your answer on the answer sheet.**

18. (palatable, liked, odious) (abhorrent, sector, flavoured)

A. palatable X.abhorrent

B. liked Y. sector

C. odius Z. flavoured

19. (adroit, amateurish, industrial) (cooking, adept, revision)

A. adroit X. cooking

B. amateurish Y. adept

C. industrial Z. revision

20. (celebrate, melancholy, nostalgic) (happy, jovial, lugubrious)

A. celebrate X. happy

B. melancholy Y. jovial

C. nostalgic Z. lugubrious

21. (offensive, applause, courteous) (respectful, label, abhorrent)

A. offensive X. respectful

B. applause Y. label

C. courteous Z. abhorrent

22. (indulge, forgo, guile) (spoil, unemployed, condemn)

A. indulge X. spoil

B. forgo Y. unemployed

C. guile Z. condemn

23. (biblical, renounce, candour) (sincerity, chest, energetic)

A. biblical X. sincerity

B. renounce Y. chest

C. candour Z. energetic

24. (substantial, idle, obsession) (dynamic, vibrant, indolent)

A. substantial X. dynamic

B. idle Y. vibrant

C. obsession Z. indolent

Find **two** words, **one** from each group, that together make one correctly spelt word, without changing the order of the letters. The word from the first group always comes first. **Mark your answer on the answer sheet.**

25. (sing, via, short) (duct, lid, draw)

A. sing X. duct

B. via Y. lid

C. short Z. draw

26. (down, stag, unit) (mate, hood, play)

A. down X. mate

B. stag Y. hood

C. unit Z. play

27. (work, port, attain) (bidden, point, end)

A. work X. bidden

B. port Y. point

C. attain Z. end

28. (chess, nation, discord) (course, ant, path)

A. chess X. course

B. nation Y. ant

C. discord Z. path

29. (loath, liquid, phone) (ate, sand, show)

A. loath X. ate

B. liquid Y. sand

C. phone Z. show

30. (deter, had, new) (rent, unity, way)

A. deter X. rent

B. had Y. unity

C. new Z. way

31. (wrong, ball, addition) (yard, park, hard)

A. wrong X. yard

B. ball Y. park

C. addition Z. hard

In the sentence below, one word in capitals has had **three consecutive letters taken out**. These three letters on their own make **one correctly spelt word**, without changing the order. Choose the three-letter word from the options below. **Mark your answer on the answer sheet.**

32. The cosy blanket wrapped around her, gave her a feeling of MTH on the chilly night.

A. war B. tar C. spy D. top E. pry

33. Practising every day gave Mia an ADTAGE in the school spelling competition.

A. van B. oat C. ant D. ego E. ewe

34. After winning the game, Alex's friends all ran to him and EMBRD him with joy.

A. aim B. ant C. eat D. ace E. bet

35. A squirrel quickly ran up the tree and sat on a high BCH to eat its nut.

A. ran B. yet C. wit D. tap E. jug

36. The brave explorers set off on a long VOY across the ocean to discover new lands.

A. end B. ebb C. eat D. and E. age

37. During the video game, there was a GCH that made the character move in a funny way.

A. how B. lit C. bop D. you E. cut

38. The beautiful rainbow gave Lily the INSPIION to paint a colourful picture.

A. net B. hot C. rat D. lid E. hay

In the questions below, find the number that continues the series in the most sensible way. **Mark your answer on the answer sheet.**

39. 11, 45, 17, 39, 23, ?

A. 33 B. 29 C. 37 D. 41 E. 27

40. 2, 5, 4, 10, 16, 20, ?

A. 40 B. 38 C. 32 D. 256 E. 56

41. 11, 24, 14, 21, 17, ?

A. 18 B. 20 C. 15 D. 24 E. 21

42. 19, 23, 29, 31, 37, ?

A. 43 B. 39 C. 42 D. 44 E. 41

43. 8, 32, 12, 48, 28, ?

A. 28 B. 112 C. 8 D. 104 E. 96

44. -25, -13, -16, -4, -7, ?

A. -3 B. -8 C. 5 D. 3 E. 0

45. 6, 10, 15, 21, 28, ?

A. 36 B. 45 C. 34 D. 30 E. 35

A **four-letter word** is hidden at the **end** of one word and the **beginning** of the next word in the sentence. Find the pair of words that contains the hidden word. **Mark your answer on the answer sheet.**

46. Sarah felt proud when she solved the maths problem all by herself.

A. Sarah felt B. proud when C. she solved D. the maths E. by herself

47. Zara had a great idea to make a birdhouse for the back garden.

A. Zara had B. great idea C. to make D. a birdhouse E. the back

48. Somewhere in the park, there was a hidden treasure waiting to be discovered.

A. Somewhere in B. the park C. there was D. a hidden E. waiting to

49. The rocket soared high into the sky, leaving a trail of sparkles as it went.

A. The rocket B. soared high C. sky leaving D. of sparkles E. it went

50. The lizard that can change its colour to blend in with its surroundings is a chameleon.

A. lizard that B. can change C. colour to D. blend in E. with its

51. It's important to admit when you make a mistake so you can learn and do better next time.

A. It's important B. to admit C. you make D. mistake so E. do better

52. We added lemonade and ice to our drinks to cool us down on the hot day.

A. We added B. and ice C. our drinks D. us down E. hot day

In these question, letters stand for numbers. Use the code to work out the answer to the calculation. Choose the correct letter as your answer. **Mark your answer on the answer sheet.**

53. **A = 2 B = 24 C = 6 D = 12 E = 4**

(B × A) ÷ E =

A. A B. B C. C D. D E. E

54. **A = 26 B = 15 C = 4 D = 34 E = 12**

(B × C) - A =

A. A B. B C. C D. D E. E

55. **A = 3 B = 13 C = 8 D = 6 E = 12**

(C + A + B) ÷ 2 =

A. A B. B C. C D. D E. E

56. **A = 2 B = 4 C = 6 D = 8 E = 0**

Divide the product of ABC by D then subtract C.

A. A B. B C. C D. D E. E

57. **A = 7 B = 9 C = 5 D = 4 E = 11**

(A + D + B) ÷ C =

A. A B. B C. C D. D E. E

58. **A = 3 B = 1 C = 10 D = 6 E = 5**

(B × D × E) ÷ A =

A. A B. B C. C D. D E. E

59. **A = 21** **B = 3** **C = 6** **D = 4** **E = 17**

(C × D) + B - C =

A. A B. B C. C D. D E. E

In each question, there are two pairs of words. You must select a word from the options below that will go equally well with both pairs. **Mark your answer on the answer sheet.**

60. (settle, trade) (reduce, sink)

A. lesson B. agree C. contract D. lower E. stipulate

61. (rapid, short) (keen, clever)

A. smart B. quick C. agile D. cunning E. swift

62. (point, direct) (uncover, expose)

A. perform B. display C. lead D. show E. compass

63. (job, ability) (purchase, contract)

A. buy B. trade C. deal D. skill E. employ

64. (divide, share) (discrete, other)

A. slice B. detach C. distinct D. sever E. separate

65. (field, prairie) (obvious, apparent)

A. simple B. plain C. express D. meadow E. modest

66. (winning, head) (direct, show)

A. lead B. race C. commence D. ahead E. empower

67. (endure, persist) (conclusion, ending)

A. final B. last C. closing D. remain E. unveil

There is an alphabet line to help you. Find the letters that will complete the sentence in the best way. **Mark your answer on the answer sheet.**

A B C D E F G H I J K L M N O P Q R S T U V W X Y Z

68. SR is to DE as CB is to ?

A. MO B. NN C. NO D. MN E. ON

69. LM is to MA as WX is to ?

A. YK B. XL C. XK D. WM E. XM

70. OP is to PI as ST is to ?

A. UM B. TM C. SL D. SN E. UN

71. LK is to XG as CD is to ?

A. NA B. PZ C. OA D. PY E. OZ

72. GF is to TU as PO is to?

A. DE B. BE C. DD D. CD E. CC

73. LK is to TY as IH is to?

A. RU B. RW C. QV D. PV E. QW

74. JK is to QY as EF is to?

A. KS B. KU C. LT D. LS E. KT

Find **one** letter that will complete the word in front of the brackets and begin the word after the brackets. The **same letter** must fit into both sets of brackets. **Mark your answer on the answer sheet.**

75. HEA (___) ORE CLA (___) INT

A. P B. T C. D D. L E. M

76. FOR (___) UST CUR (___) ANGLE

A. B B. D C. L D. T E. M

77. SWA (___) OUT REA (___) ACK

A. L B. T C. P D. B E. R

78. SWA (___) UFF SLA (___) ARN

A. T B. M C. Y D. R E. B

79. SLA (___) INT HEA (___) END

A. L B. T C. P D. D E. M

80. HER (___) ASH CLA (___) ARE

A. S B. W C. B D. D E. M

End of Test

 © Explore Learning GL Levels 4-6 Test Book

Mock Paper B VR – Answer Sheet

Candidate's Name:

DATE OF TEST					
Day		Month		Year	

School Name:

DATE OF BIRTH					
Day		Month		Year	

Please mark the boxes with a thin horizontal line like this ▬. Rub out mistakes thoroughly.

1	**2**	**3**	**4**	**5**	**6**	**7**	**8**	**9**	**10**
A	A	A	A	A	A	A	A	A	A
B	B	B	B	B	B	B	B	B	B
C	C	C	C	C	C	C	C	C	C
D	D	D	D	D	D	D	D	D	D
E	E	E	E	E	E	E	E	E	E

11	**12**	**13**	**14**	**15**
A	A	A	A	A
B	B	B	B	B
C	C	C	C	C
D	D	D	D	D
E	E	E	E	E

16	**17**	**18**		**19**		**20**			
A	A	A	X	A	X	A	X		
B	B	B	Y	B	Y	B	Y		
C	C	C	Z	C	Z	C	Z		
D	D								
E	E								

21		**22**		**23**		**24**	
A	X	A	X	A	X	A	X
B	Y	B	Y	B	Y	B	Y
C	Z	C	Z	C	Z	C	Z

25		26		27		28	
A	X	A	X	A	X	A	X
B	Y	B	Y	B	Y	B	Y
C	Z	C	Z	C	Z	C	Z

29		30		31		32
A	X	A	X	A	X	A
B	Y	B	Y	B	Y	B
C	Z	C	Z	C	Z	C
						D
						E

33	34	35	36	37
A	A	A	A	A
B	B	B	B	B
C	C	C	C	C
D	D	D	D	D
E	E	E	E	E

38	39	40	41	42
A	A	A	A	A
B	B	B	B	B
C	C	C	C	C
D	D	D	D	D
E	E	E	E	E

43	44	45	46	47
A	A	A	A	A
B	B	B	B	B
C	C	C	C	C
D	D	D	D	D
E	E	E	E	E

48	49	50	51	52
A	A	A	A	A
B	B	B	B	B
C	C	C	C	C
D	D	D	D	D
E	E	E	E	E

53	54	55	56	57
A	A	A	A	A
B	B	B	B	B
C	C	C	C	C
D	D	D	D	D
E	E	E	E	E

 © Explore Learning GL Levels 4-6 Test Book

58	59	60	61	62
A	A	A	A	A
B	B	B	B	B
C	C	C	C	C
D	D	D	D	D
E	E	E	E	E

63	64	65	66	67
A	A	A	A	A
B	B	B	B	B
C	C	C	C	C
D	D	D	D	D
E	E	E	E	E

68	69	70	71	72
A	A	A	A	A
B	B	B	B	B
C	C	C	C	C
D	D	D	D	D
E	E	E	E	E

73	74	75	76	77
A	A	A	A	A
B	B	B	B	B
C	C	C	C	C
D	D	D	D	D
E	E	E	E	E

78	79	80
A	A	A
B	B	B
C	C	C
D	D	D
E	E	E

Mock Paper B – NVR

Read the instructions carefully.

1. This is a multiple-choice paper in which you have to mark your answer to each question on the separate answer sheet.
2. Draw a firm line clearly through the rectangle next to your answer like this ▬ . If you make a mistake, rub it out completely and put in your new answer.
3. There are four sections in this paper. These sections are timed separately. You will be told when to start a section, when to stop a section and when to move on to the next section. You will have **10 minutes to complete each section.**
4. The test lasts for **40 minutes in total**.
5. There are **80 questions in total**.
6. You may find some of the questions difficult. If you cannot do a question, do not waste time on it, but go on to the next questions. If you are not sure of an answer, choose the one you think is best.
7. Work as quickly and as carefully as you can.
8. Make sure you can see a clock.
9. Allocate enough time to check your answers at the end.

 © Explore Learning GL Levels 4-6 Test Book

Section 1 – You have 10 minutes to answer this section

In the questions below, choose the figure that is the odd one out. **Mark your answer on the answer sheet.**

1.

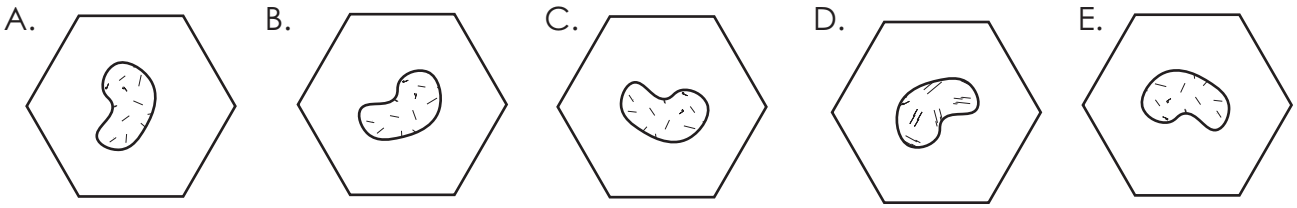

2.

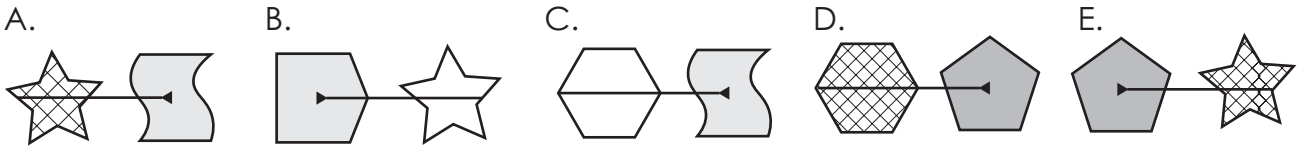

3.

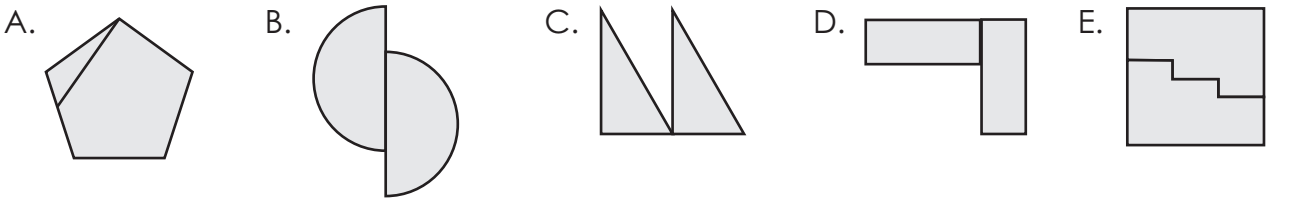

4.

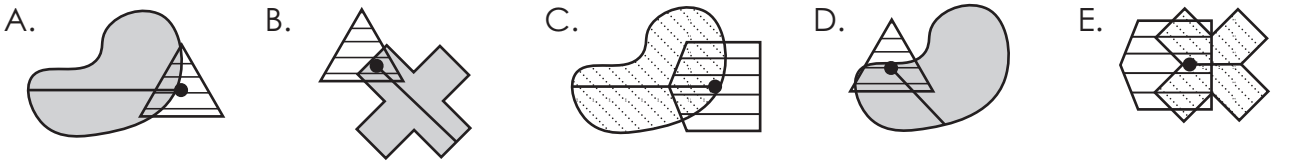

5.

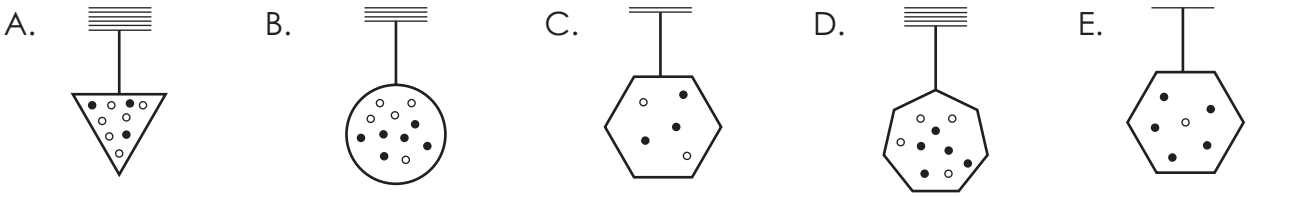

6.

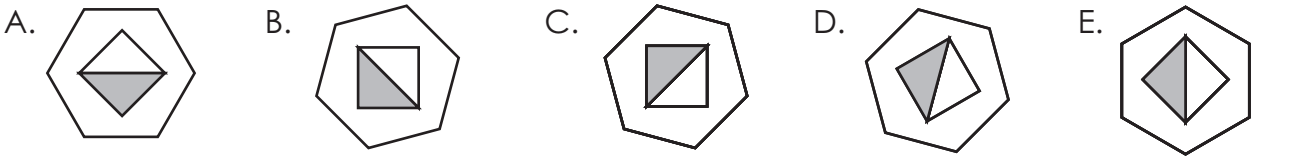

7.

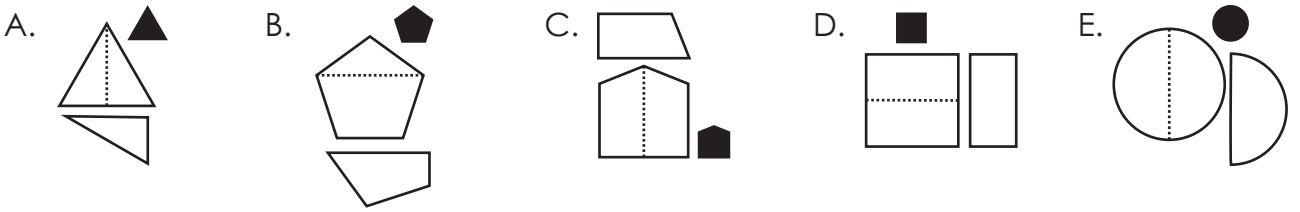

8. A. B. C. D. E.

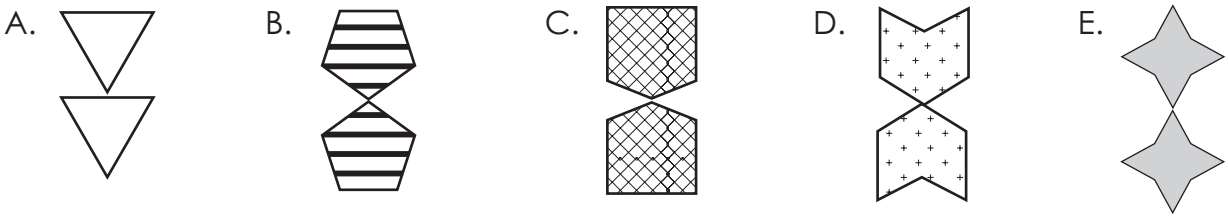

9. A. B. C. D. E.

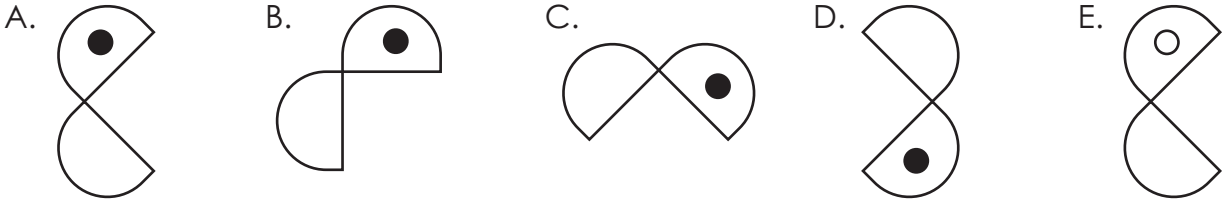

10. A. B. C. D. E.

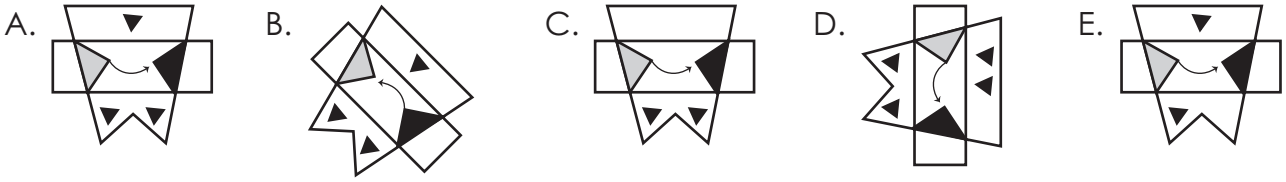

11. A. B. C. D. E.

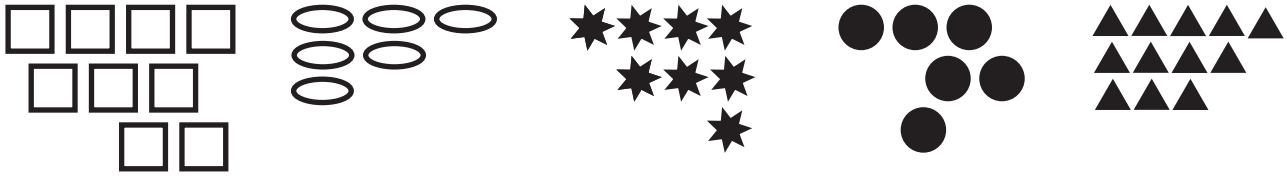

12. A. B. C. D. E.

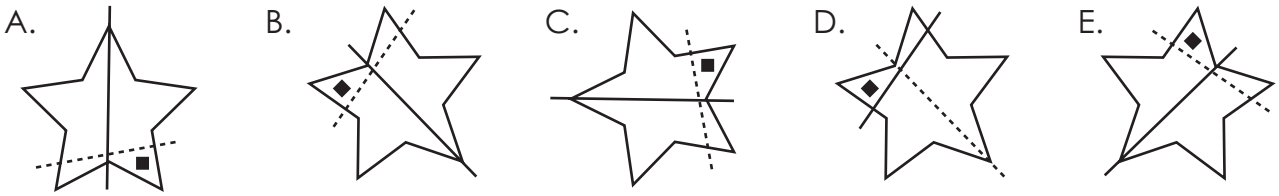

13. A. B. C. D. E.

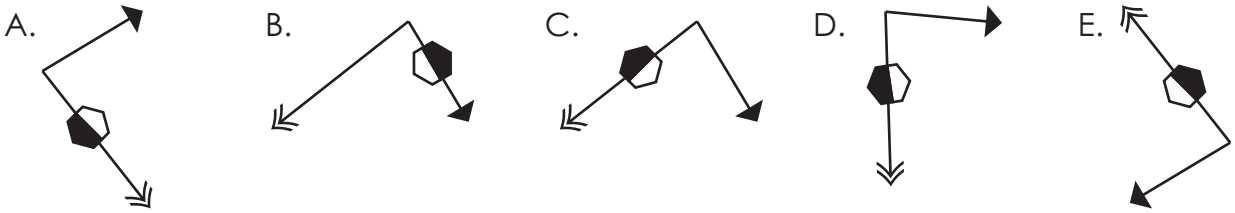

14. A. B. C. D. E.

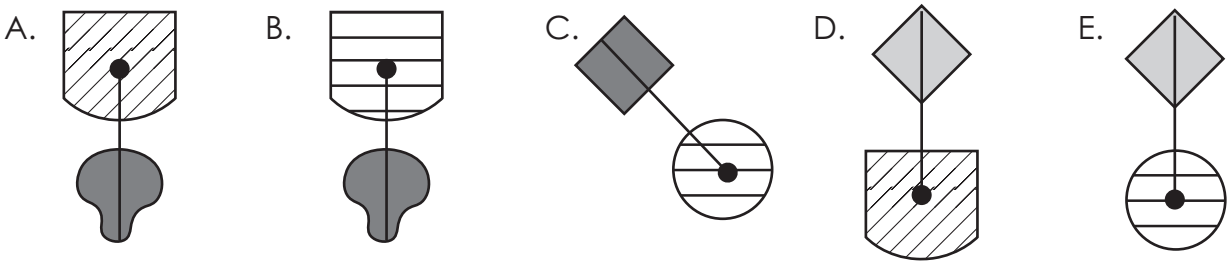

15. A. B. C. D. E.

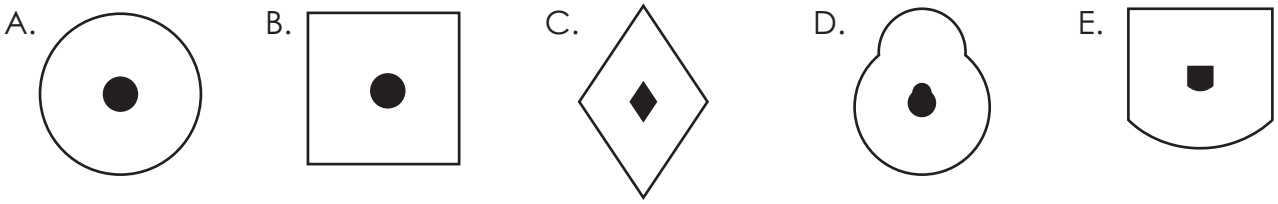

16. A. B. C. D. E.

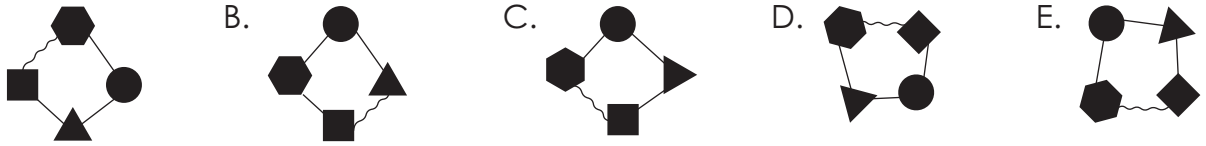

17. A. B. C. D. E.

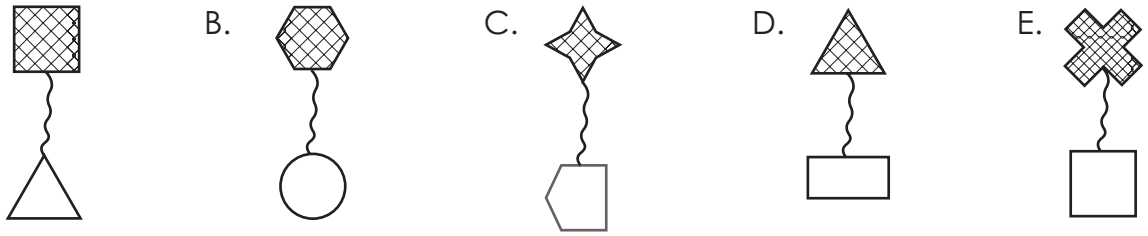

18. A. B. C. D. E.

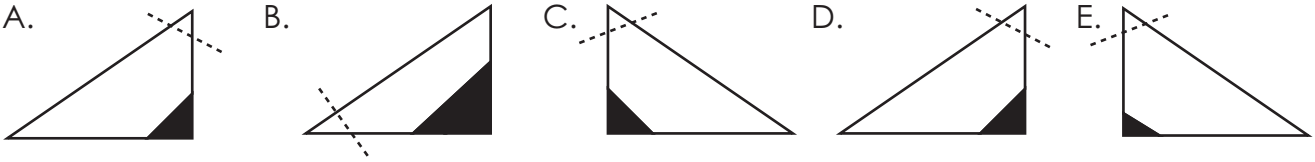

19. A. B. C. D. E.

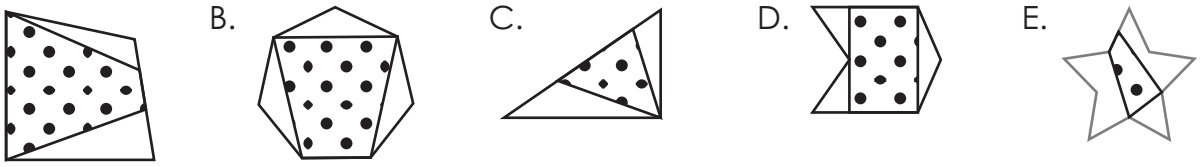

20.

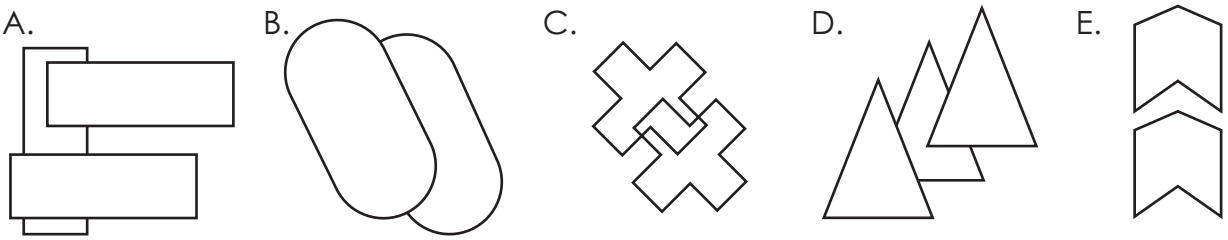

A. B. C. D. E.

End of Section 1
Turn over for Section 2

Section 2 – You have 10 minutes to complete this section

In the questions below, choose the missing code. **Mark your answer on the answer sheet.**

21.

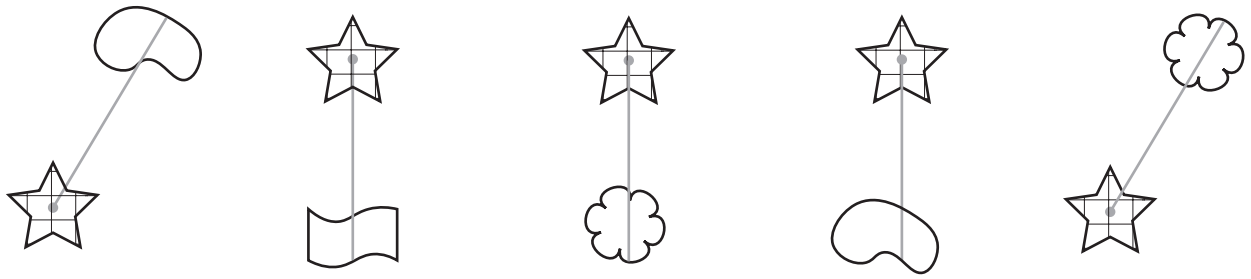

SW **TX** **UX** **SX** **?**

A. TW B. SW C. UW D. UX E. TX

22.

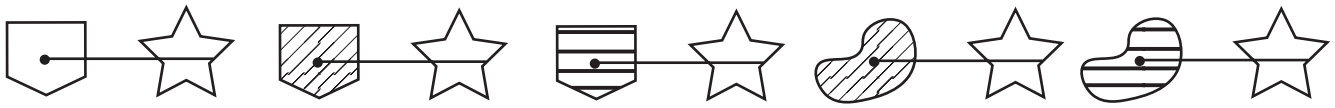

PH **PI** **PJ** **QI** **?**

A. PJ B. QJ C. QI D. PI E. QH

23.

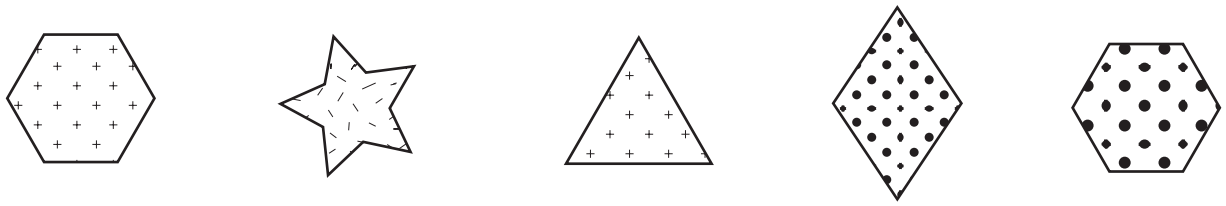

LF **JW** **LD** **RC** **?**

A. RF B. LC C. JD D. LF E. RD

24.

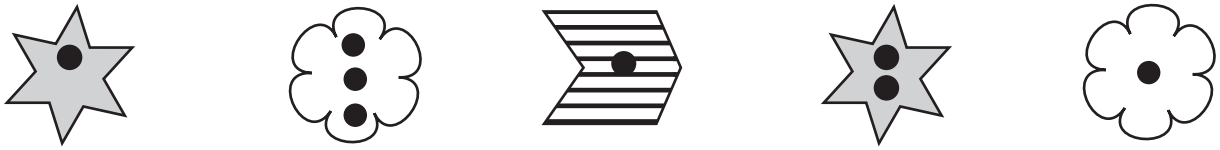

VSB **PXA** **VQJ** **KSB** **?**

A. KXA B. PSB C. VSA D. PXJ E. VXA

25.

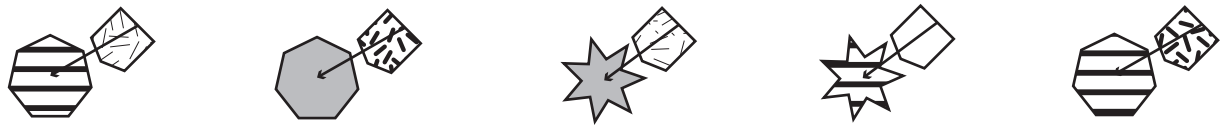

YCV	YFH	NCH	NBV	?

A. NCV B. YFV C. YCH D. NCV E. YCV

26.

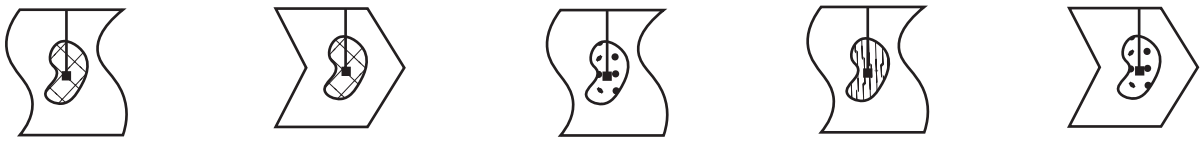

PG	QG	PK	PL	?

A. PK B. QG C. QK D. QL E. PG

27.

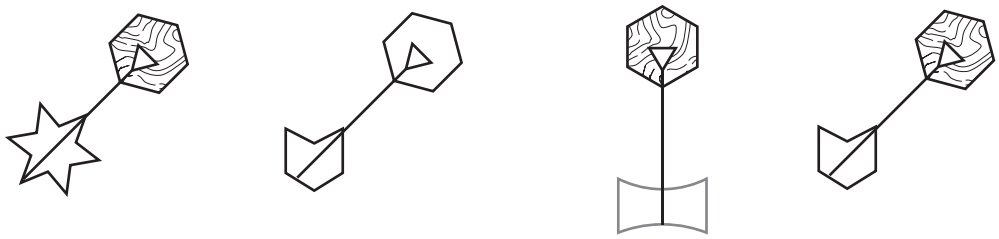

MUHP	NVIP	OVHQ	?

A. NUHP B. MVHP C. OUIP D. NUHQ E. MVHQ

28.

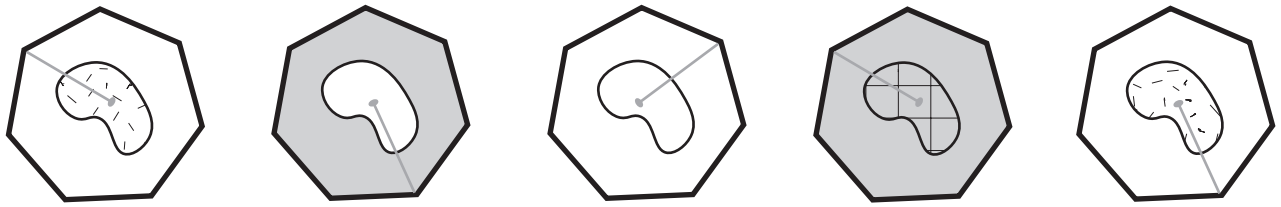

NXR	OYS	NYT	OZR	?

A. OYS B. OXS C. NXS D. NYR E. NZT

29.

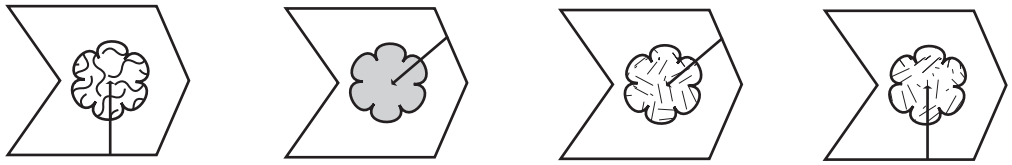

GT	EU	FU	?

A. ET B. GU C. GT D. FT E. FU

30.

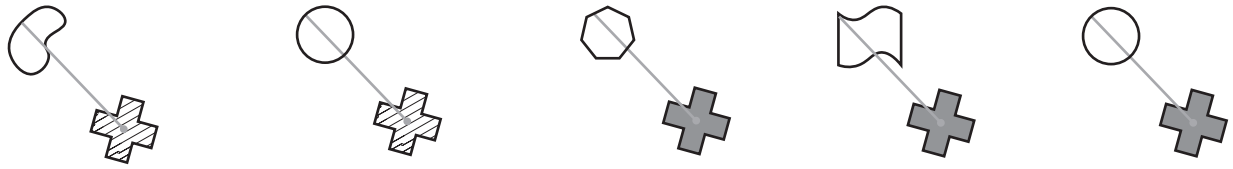

TI **MI** **NJ** **TJ** **?**

A. NI B. TI C. MJ D. MI E. TJ

31.

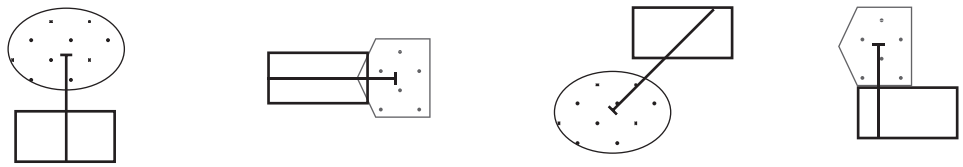

BI **CJ** **BK** **?**

A. CI B. JB C. CK D. CJ E. BK

32.

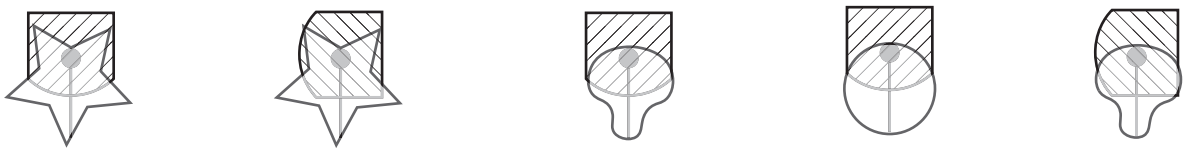

OD **OE** **PD** **QD** **?**

A. PD B. QE C. DQ D. PE E. EP

33.

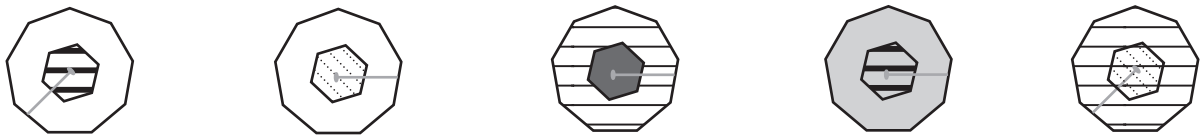

EWP **EXQ** **FYQ** **GWQ** **?**

A. EXP B. FXP C. FWP D. GWP E. GXQ

34.

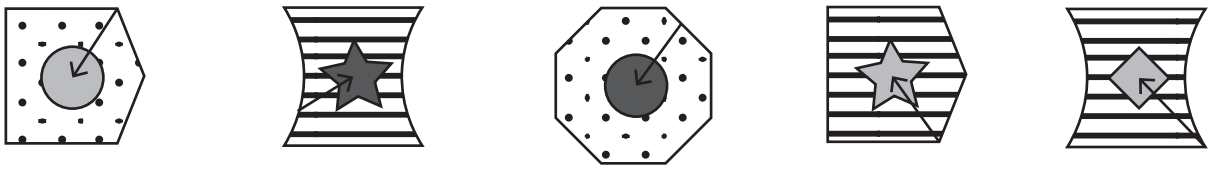

SCH **XBO** **VBH** **SCN** **?**

A. VXO B. SCO C. XBN D. XCN E. VBN

35.

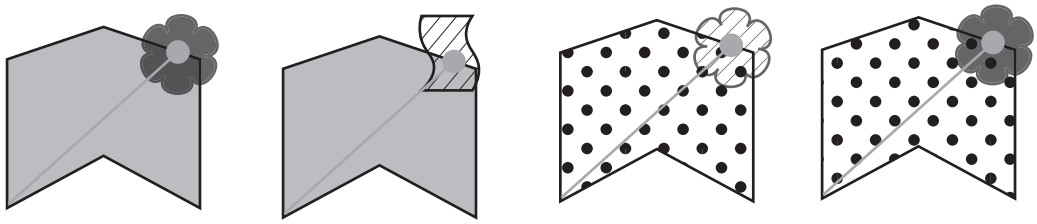

RAK **RBL** **SAL** **?**

A. SAB B. RAL C. SAK D. SAL E. RBK

36.

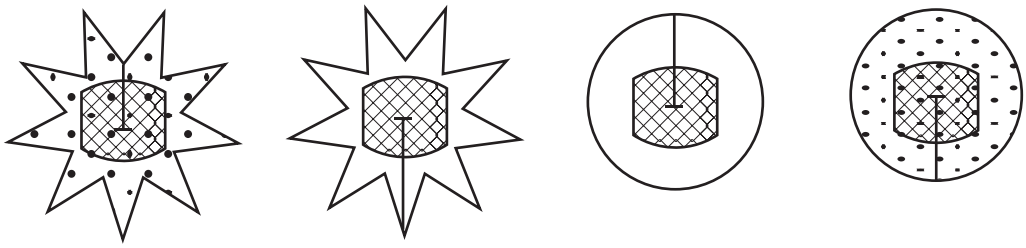

THX **TIY** **UIX** **?**

A. TIX B. UHX C. TXH D. TXY E. UHY

37.

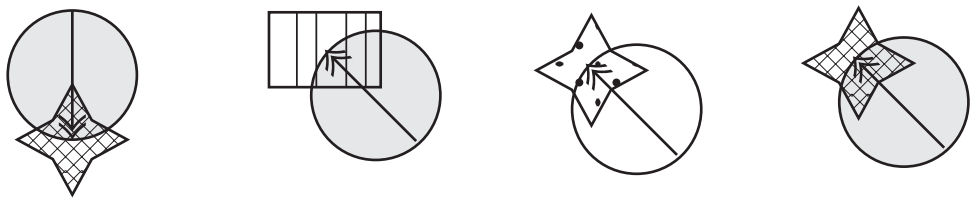

SJPG **SKQH** **TJRH** **?**

A. SJPH B. TJQH C. SKPH D. SJPG E. TJPH

38.

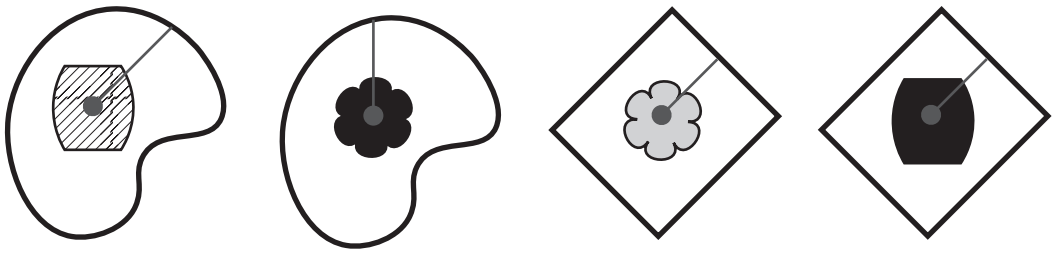

OAHU **OBIV** **PBJU** **?**

A. OAJU B. PAIU C. OBIV D. PAJV E. PBIU

39.

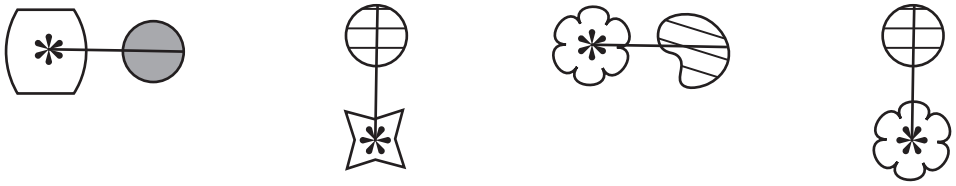

OAEX **OBFY** **PBGX** **?**

A. OAFX B. OBGY C. OAGY D. PAGX E. PBGY

40.

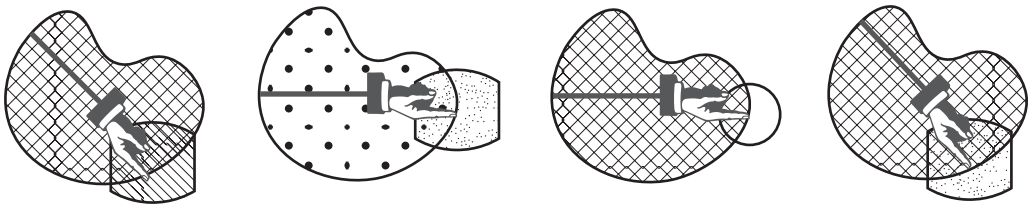

NQCW **OQDX** **NREX** **?**

A. OQCW B. NQEW C. NQDW D. OQDX E. NRDW

End of Section 2
Turn over for Section 3

 © Explore Learning GL Levels 4-6 Test Book

Section 3 – You have 10 minutes to complete this section

In the questions below, choose the figure that completes the series. **Mark your answer on the answer sheet.**

41.

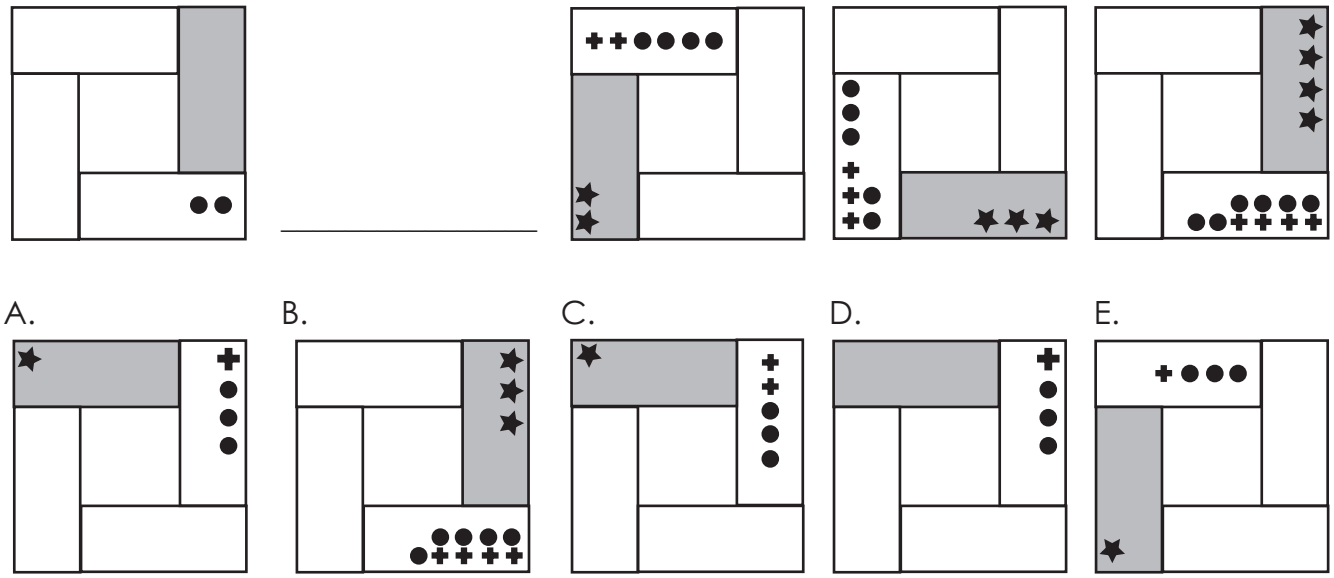

42.

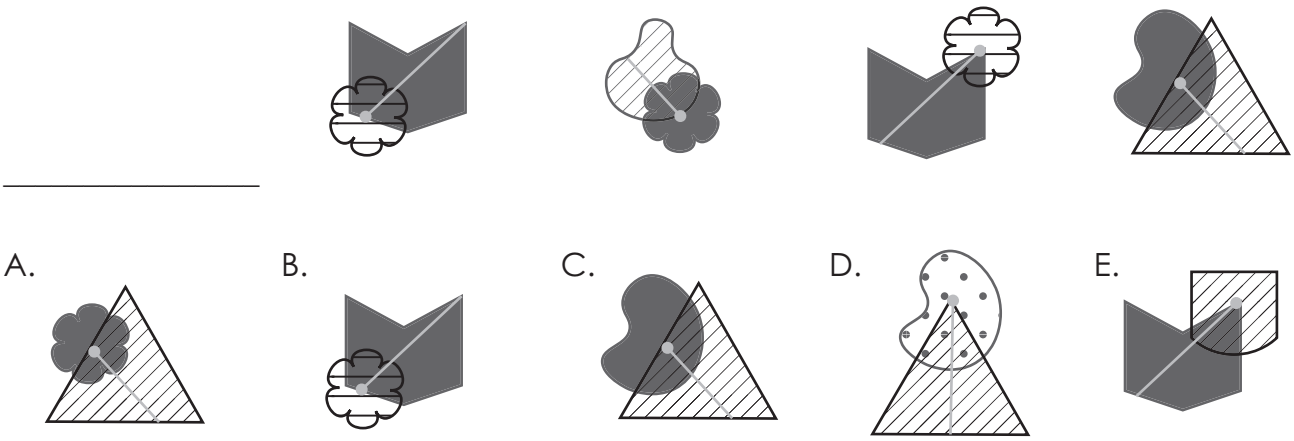

43.

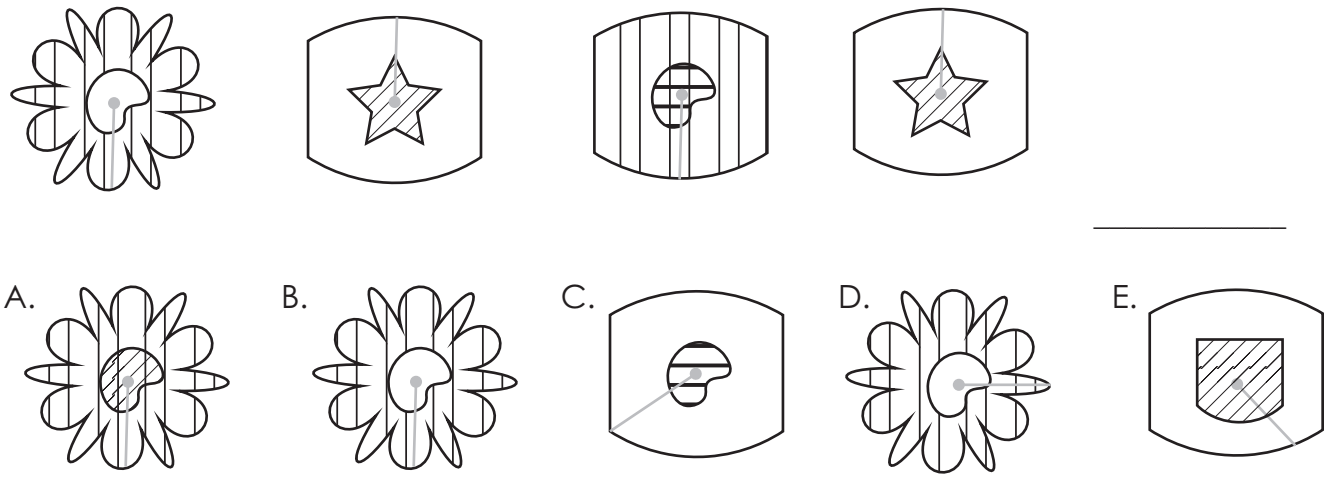

44.

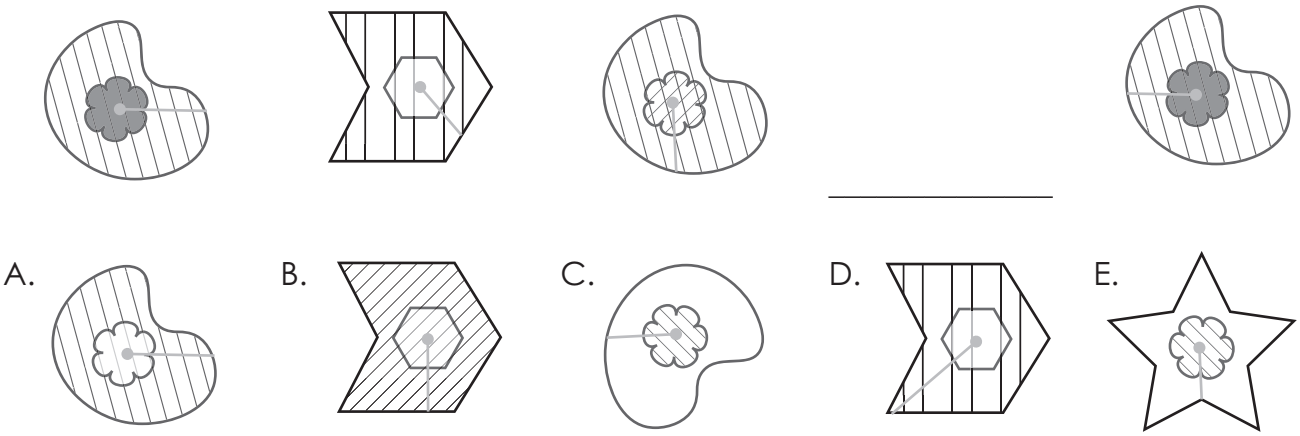

45.

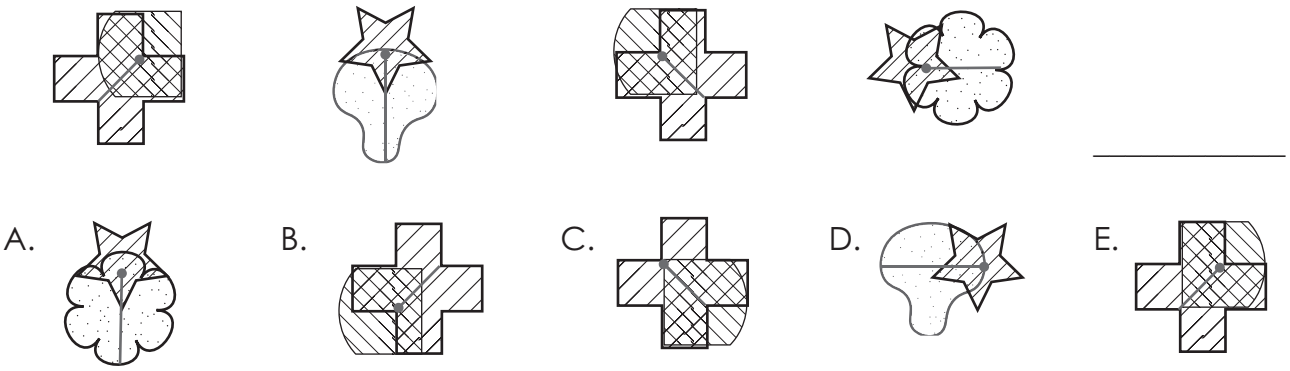

46.

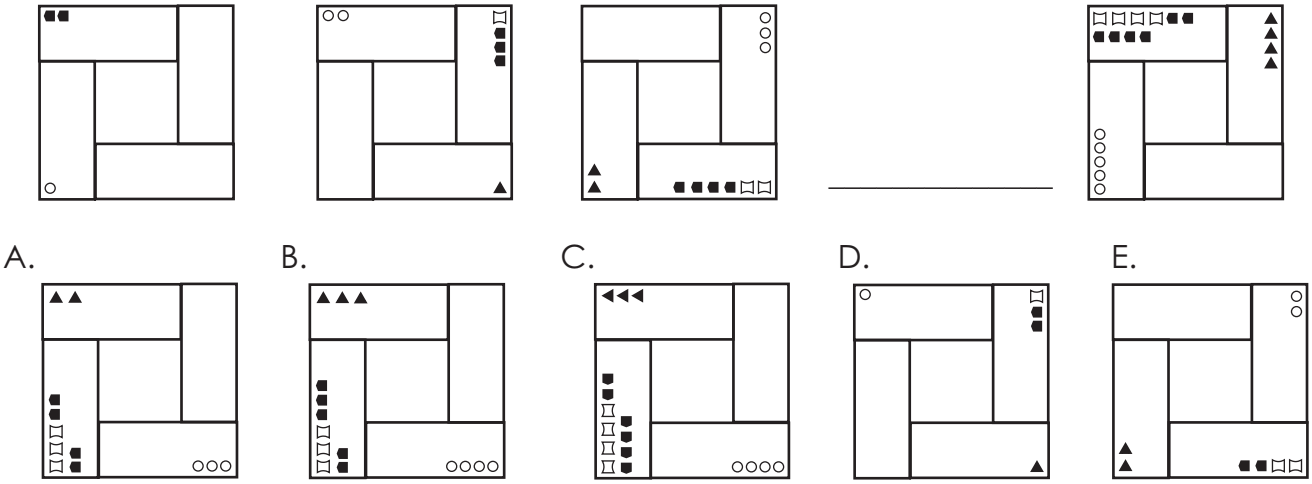

47.

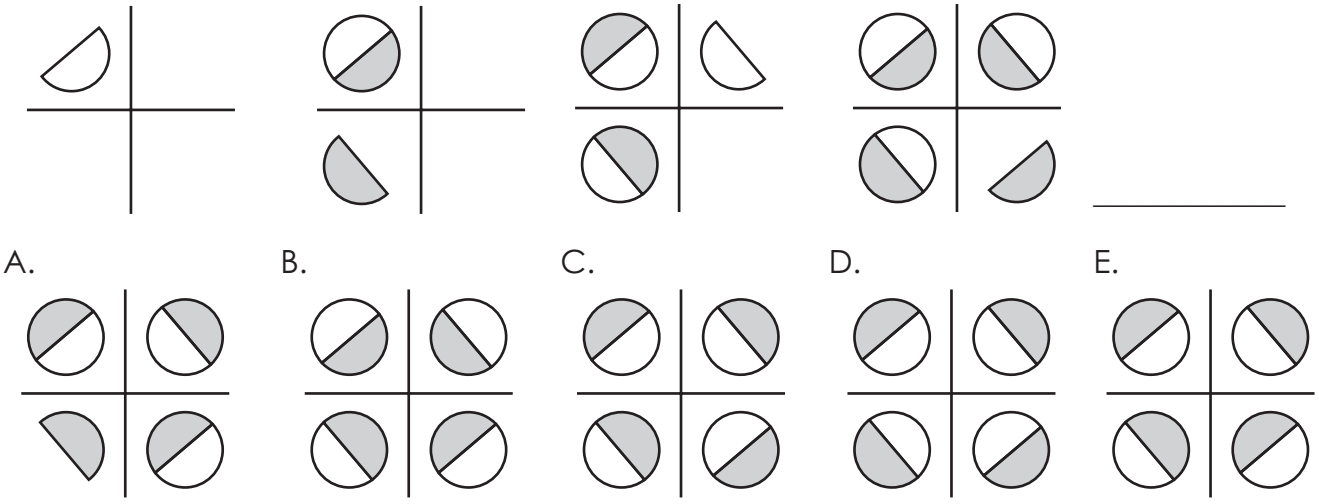

48.

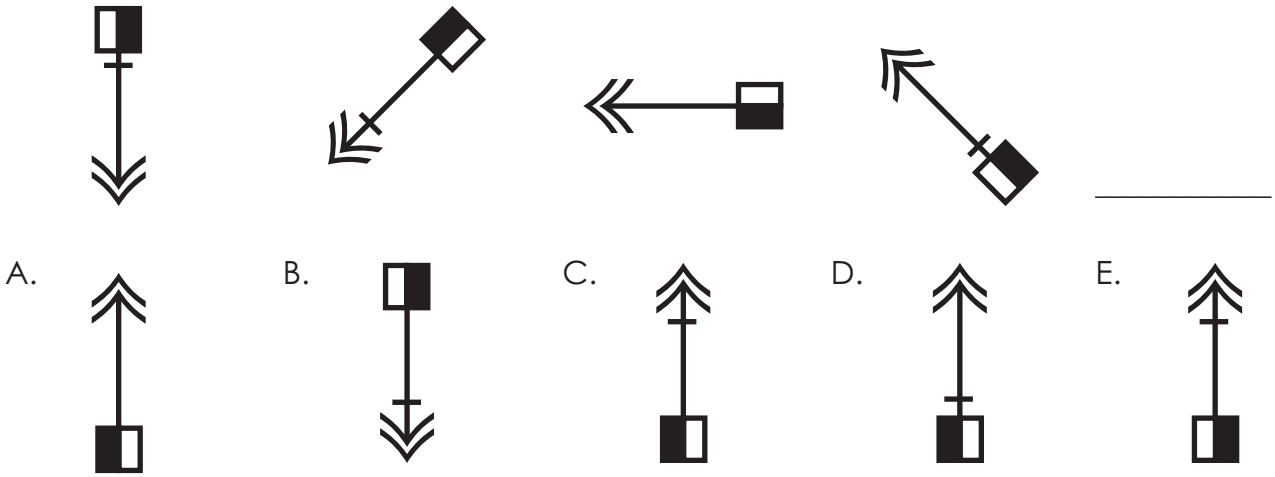

49.

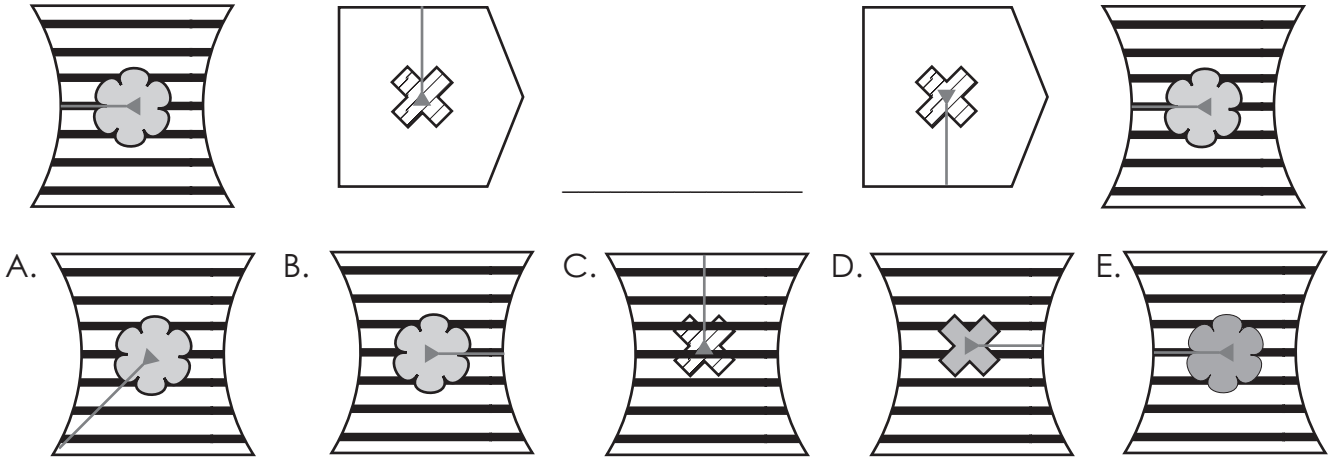

50.

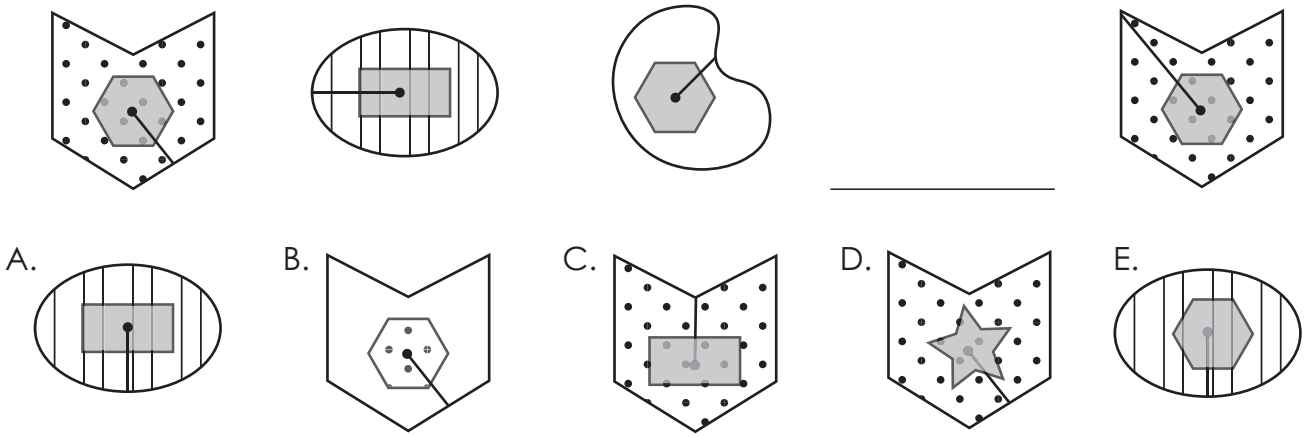

51.

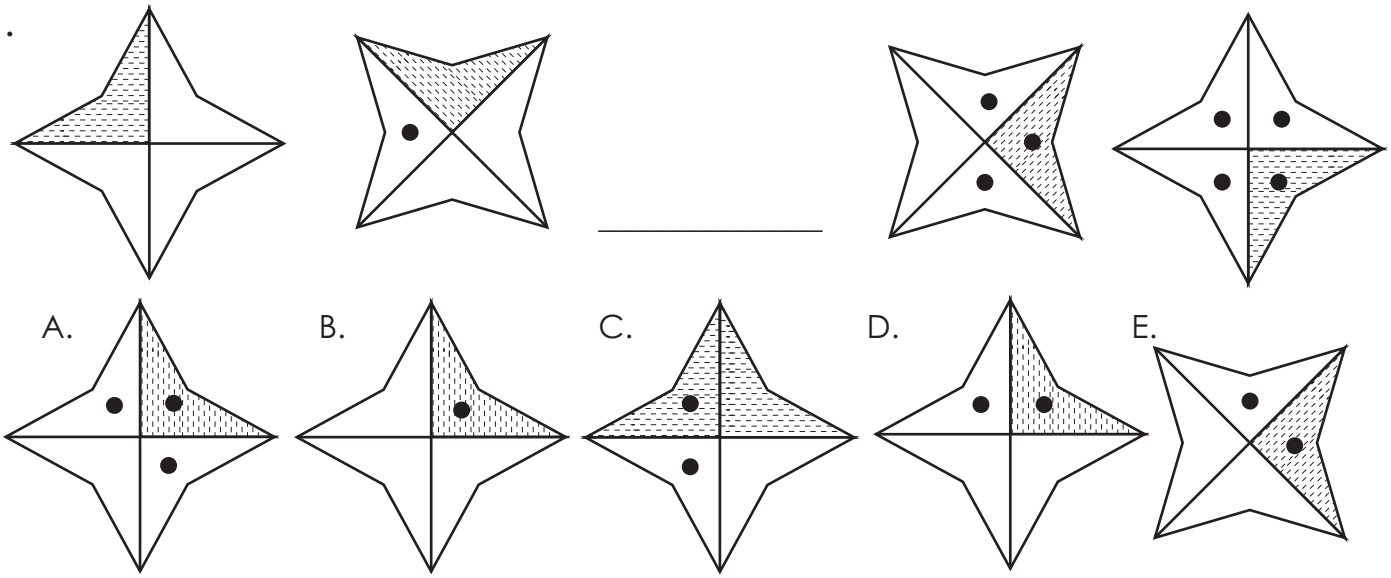

52.

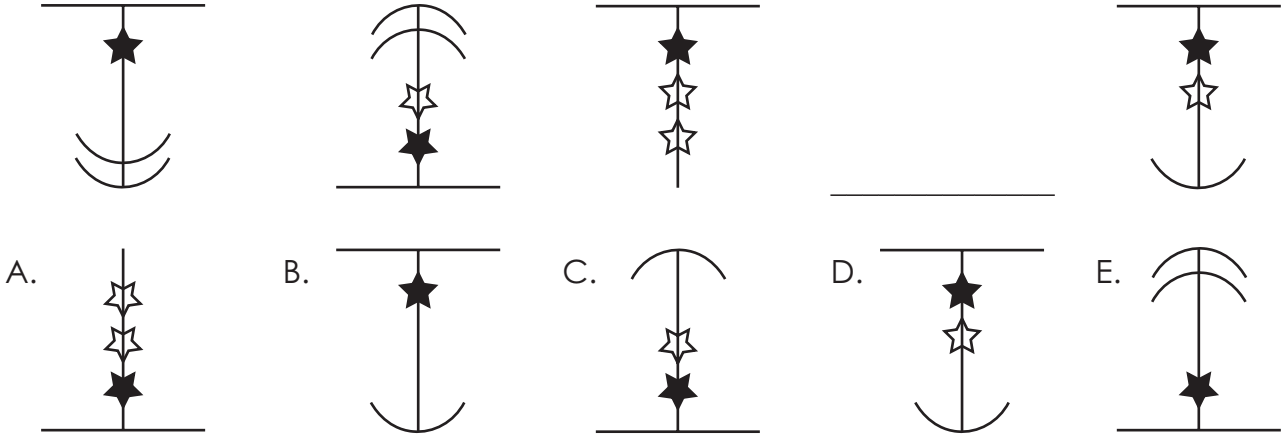

53.

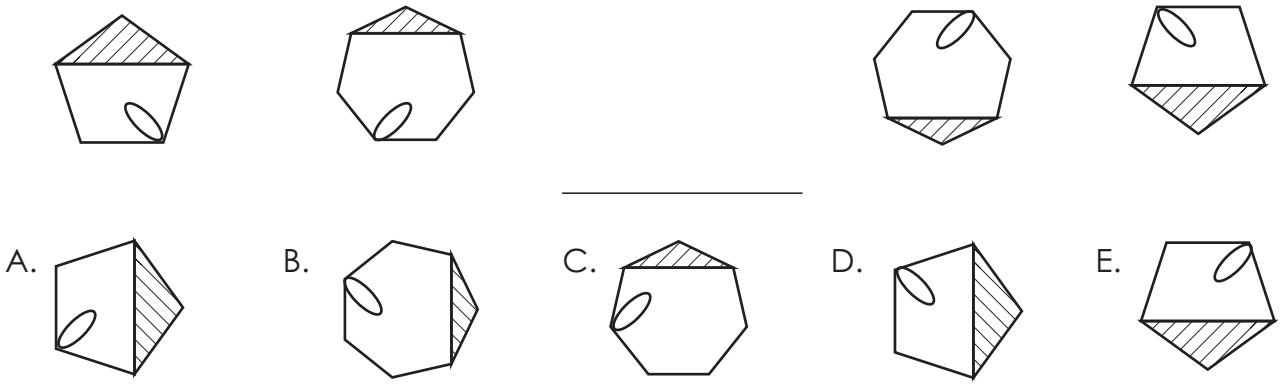

54.

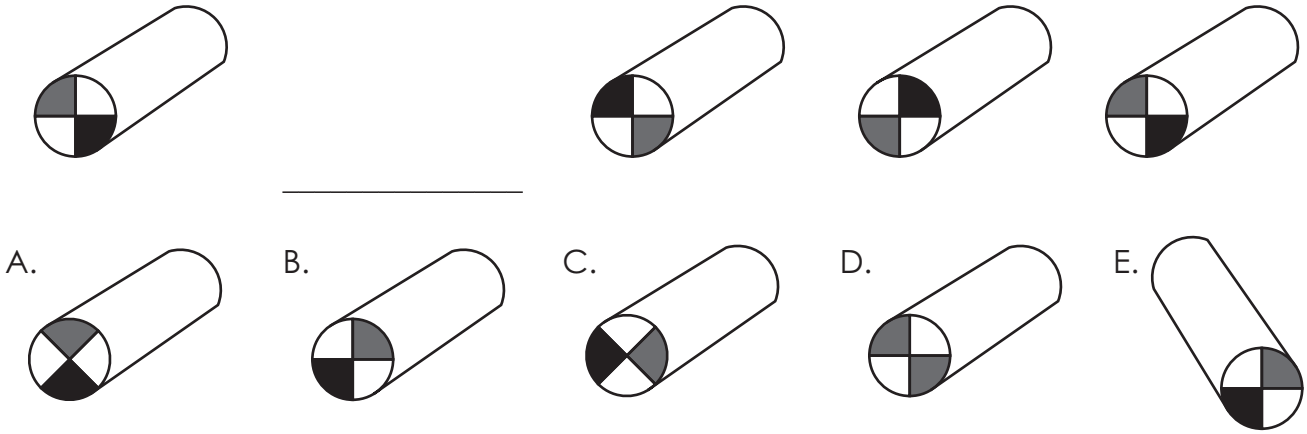

55.

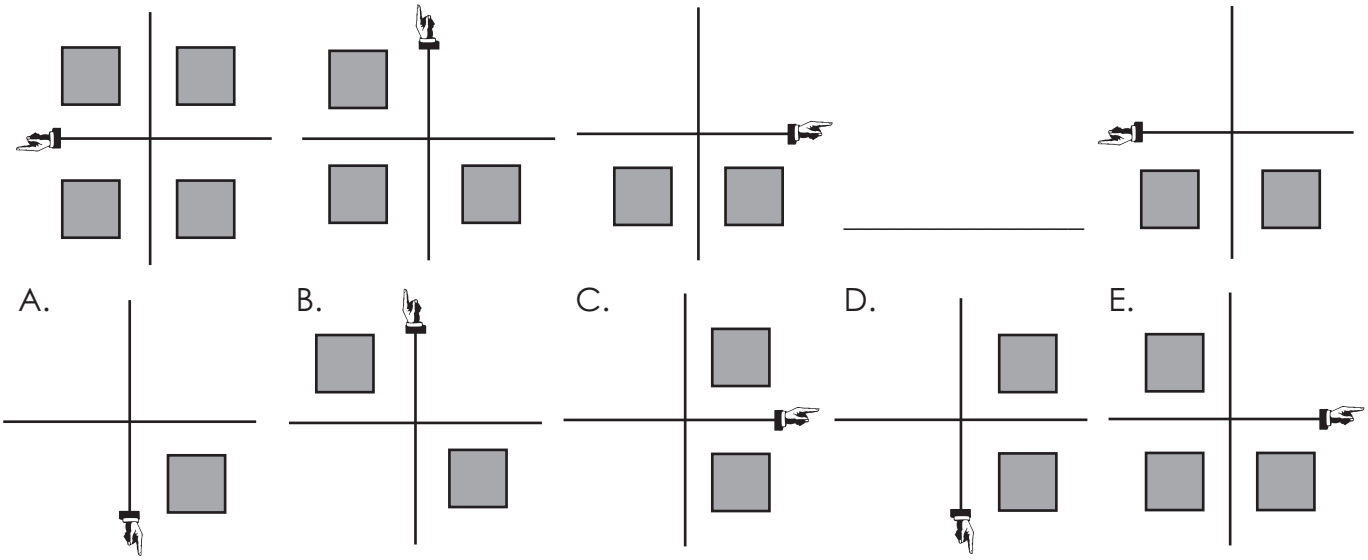

56.

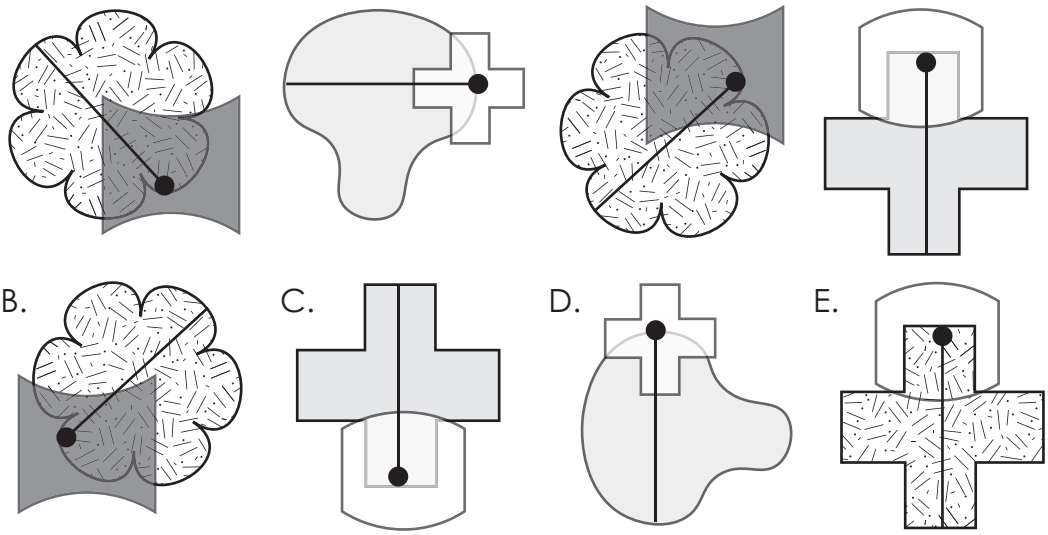

57.

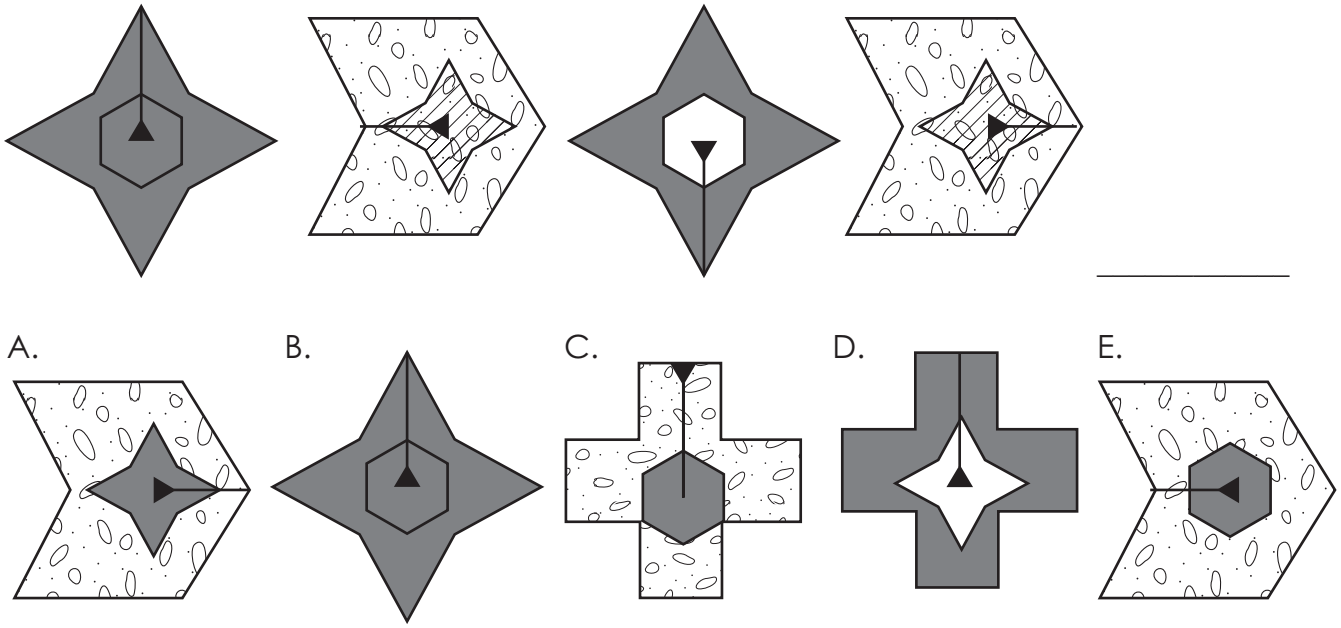

58.

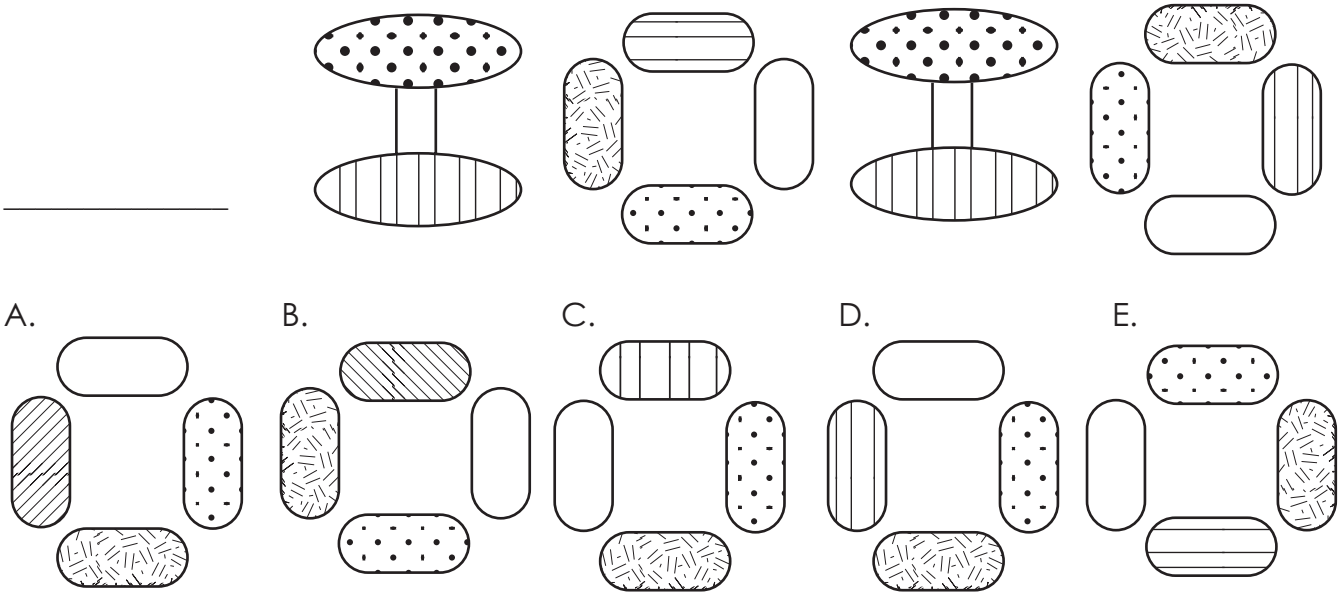

59.

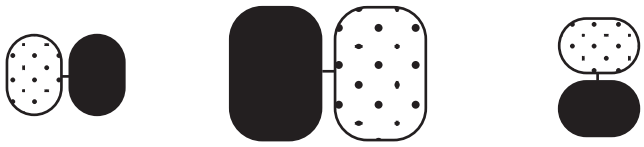

A. 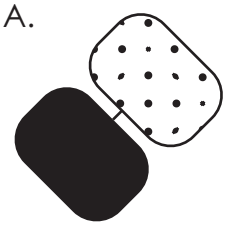

B. 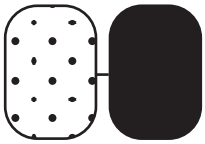

C. 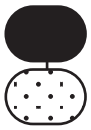

D. 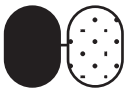

E.

60.

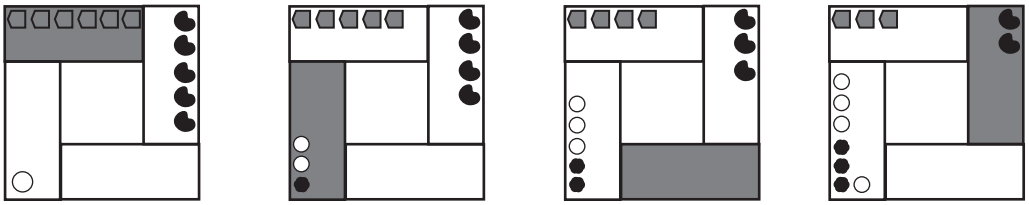

A. 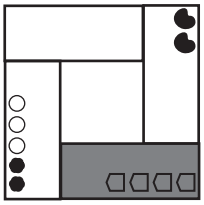

B. 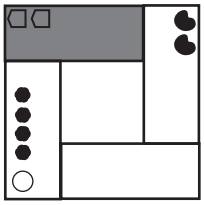

C. 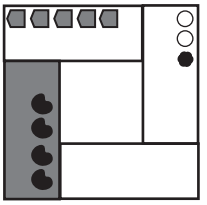

D. 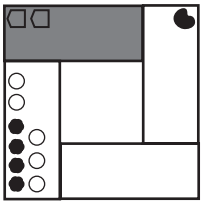

E.

End of Section 3
Turn over for Section 4

Section 4 – You have 10 minutes to complete this section

In the questions below, choose the answer option that is most similar to the figures in the question. **Mark your answer on the answer sheet.**

61.

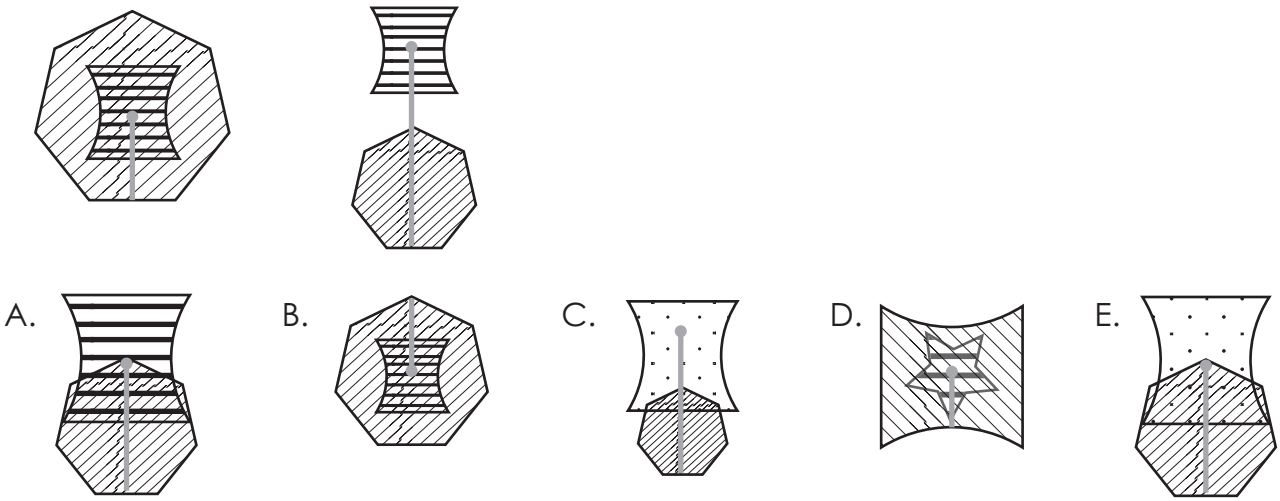

62.

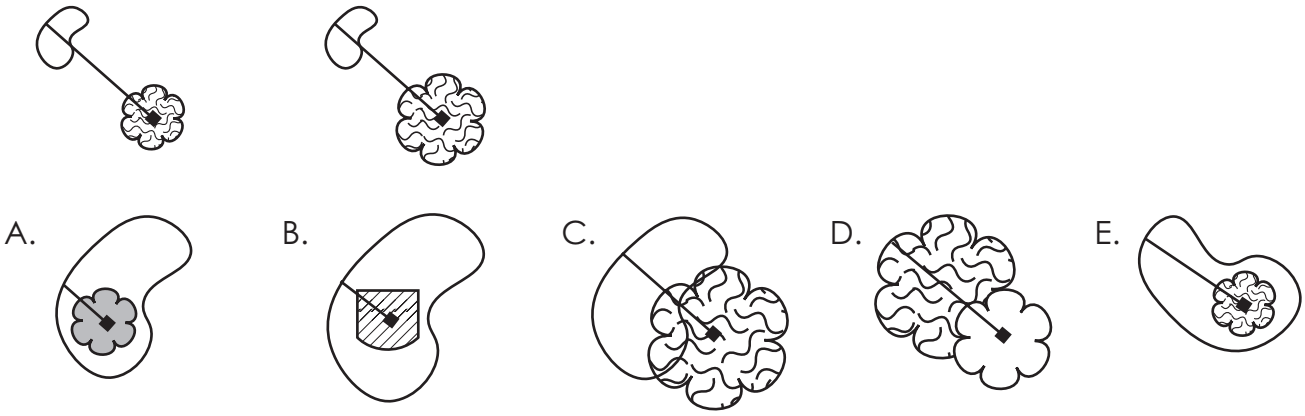

63.

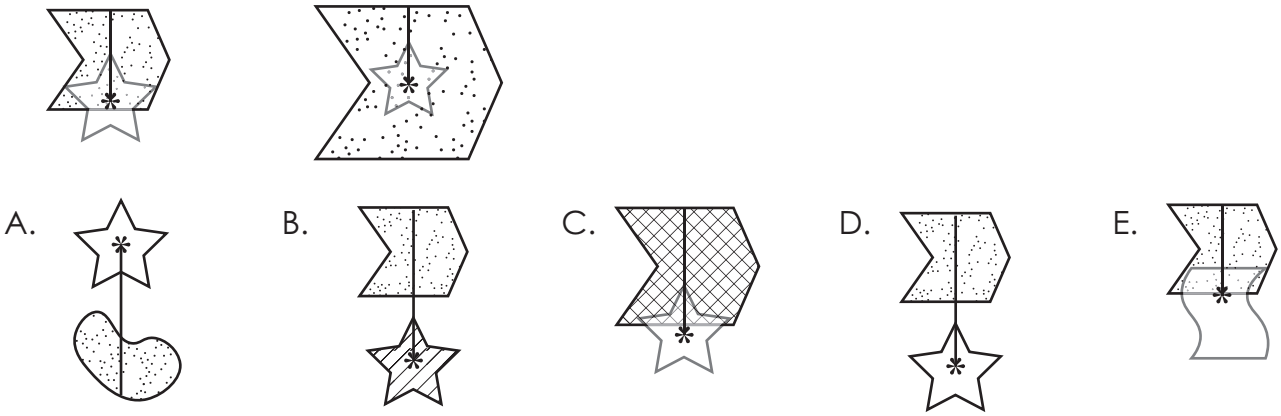

64.

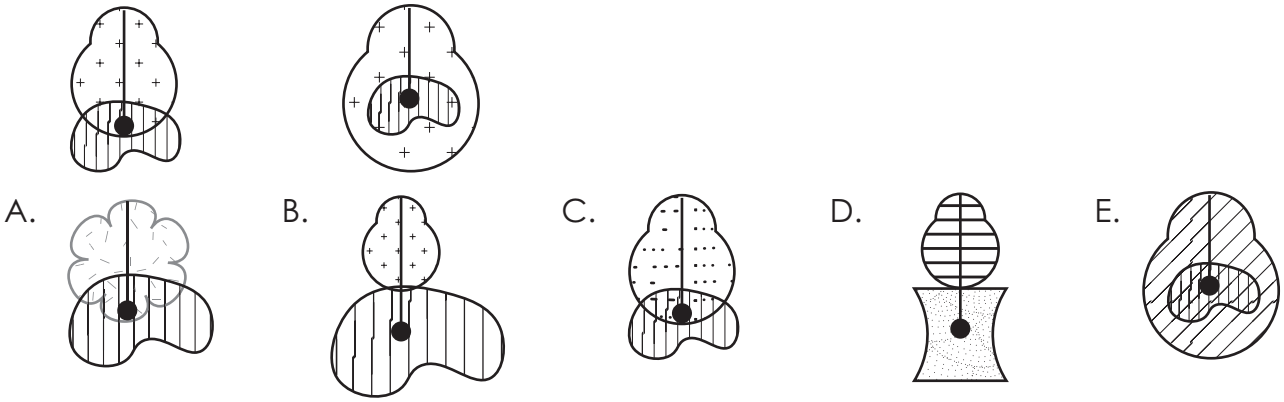

65.

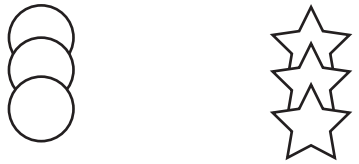

A. 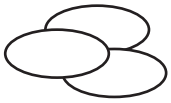

B. 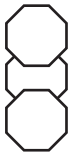

C. 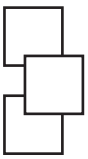

D. 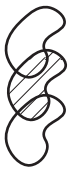

E. 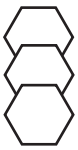

66.

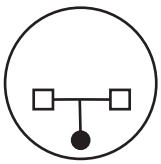

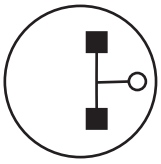

A. 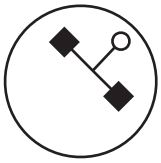

B. 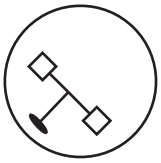

C. 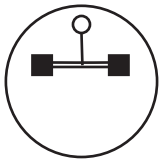

D. 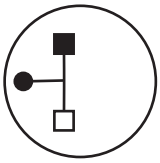

E. 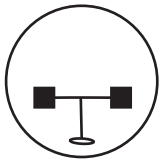

67.

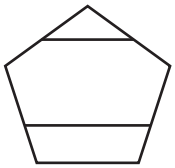

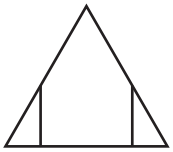

A. 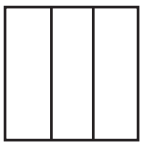

B. 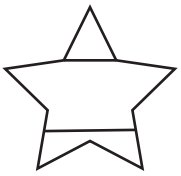

C. 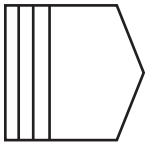

D. 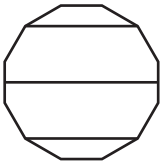

E. 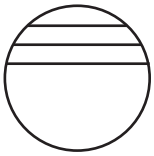

68.

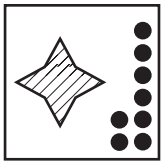

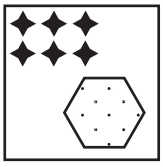

A. 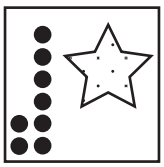

B. 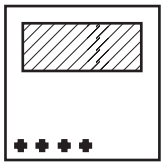

C. 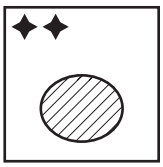

D. 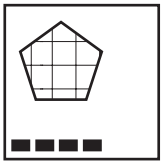

E. 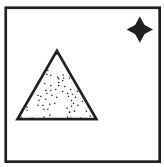

69.

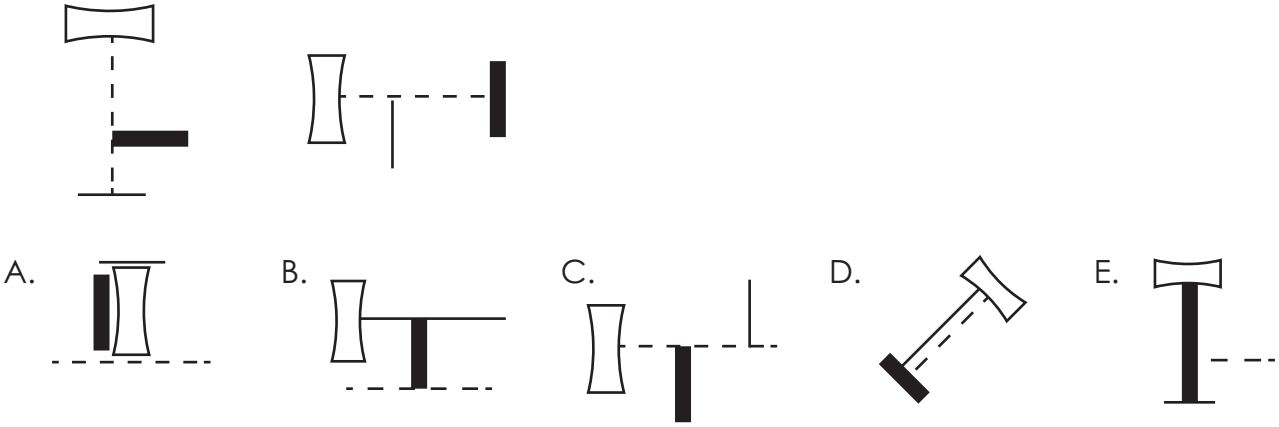

70.

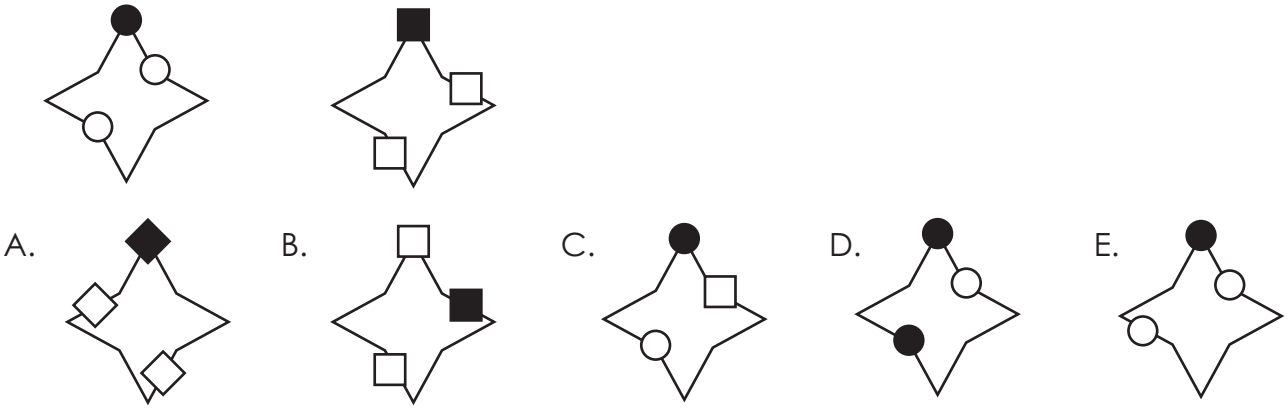

71.

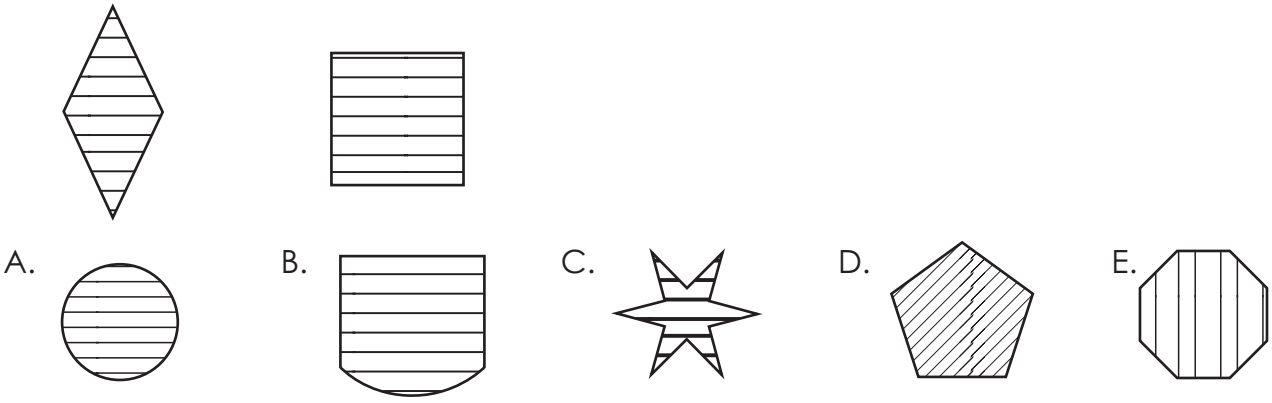

72.

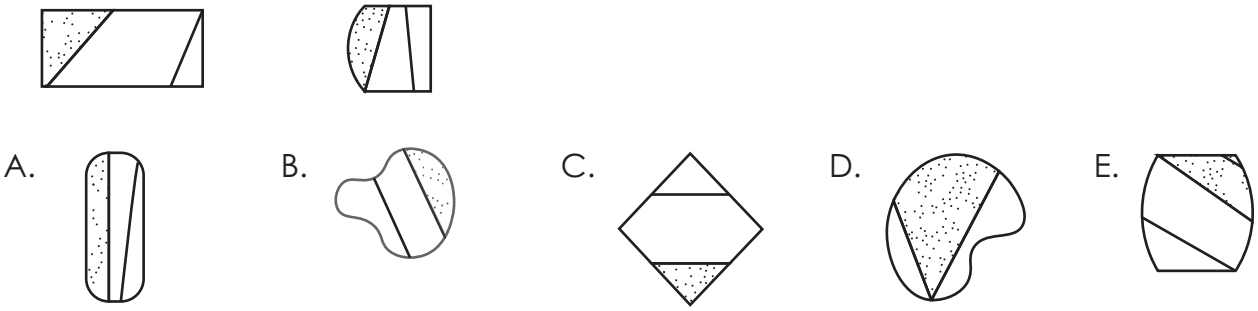

73.

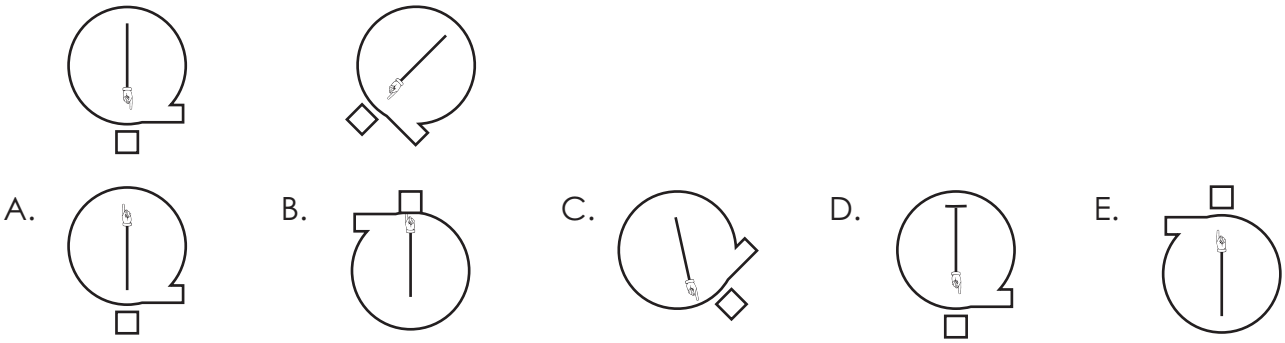

74.

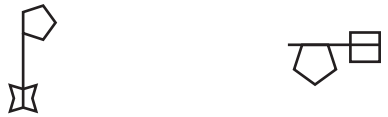

A. 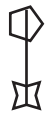

B. 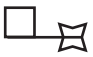

C. 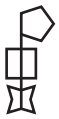

D. 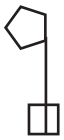

E. 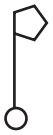

75.

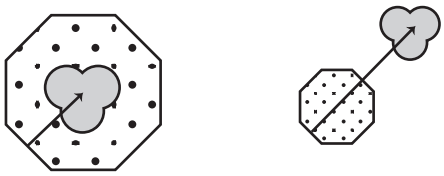

A. 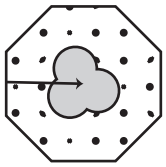

B. 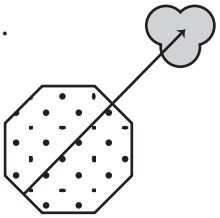

C. 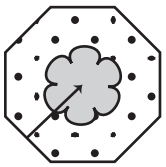

D. 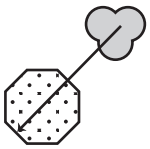

E. 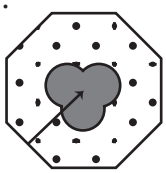

76.

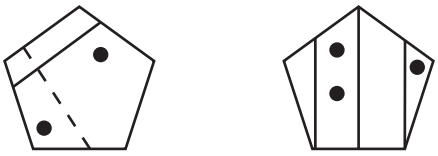

A. 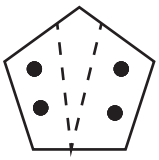

B. 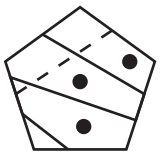

C. 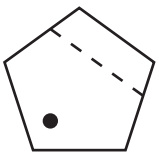

D. 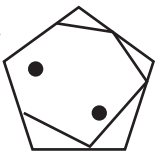

E. 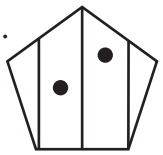

77.

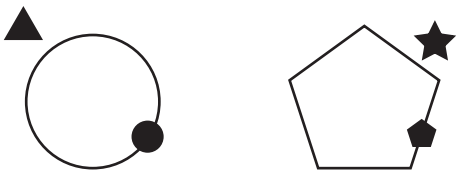

A. 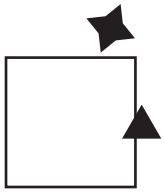

B. 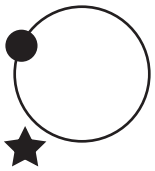

C. 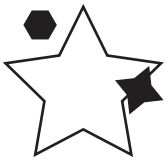

D. 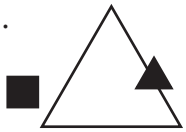

E. 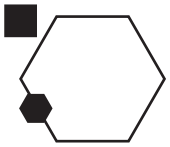

78.

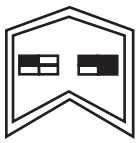

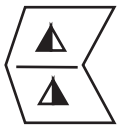

A. 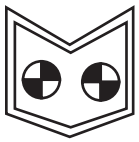

B. 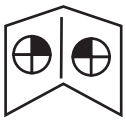

C. 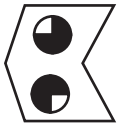

D. 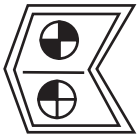

E. 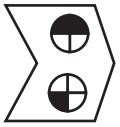

79.

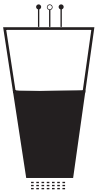

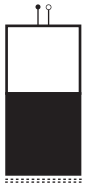

A. 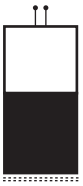

B. 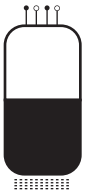

C. 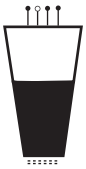

D. 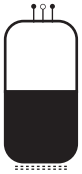

E. 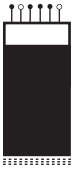

80.

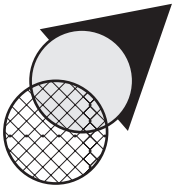

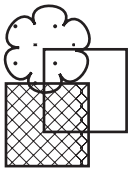

A. 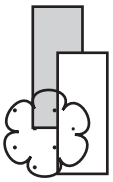

B. 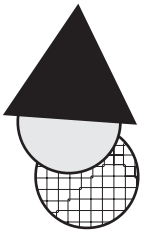

C. 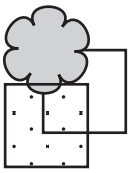

D. 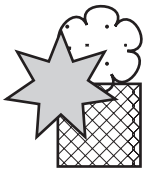

E. 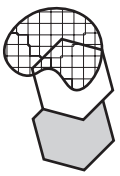

End of Section 4

 © Explore Learning GL Levels 4-6 Test Book

Mock Paper B NVR – Answer Sheet

Candidate's Name:

DATE OF TEST					
Day		Month		Year	

School Name:

DATE OF BIRTH					
Day		Month		Year	

Please mark the boxes with a thin horizontal line like this ▬. Rub out mistakes thoroughly.

Section 1

1 A B C D E	**2** A B C D E	**3** A B C D E	**4** A B C D E	**5** A B C D E	**6** A B C D E
7 A B C D E	**8** A B C D E	**9** A B C D E	**10** A B C D E	**11** A B C D E	**12** A B C D E
13 A B C D E	**14** A B C D E	**15** A B C D E	**16** A B C D E	**17** A B C D E	**18** A B C D E
19 A B C D E	**20** A B C D E				

Section 2

21 A B C D E	**22** A B C D E	**23** A B C D E	**24** A B C D E	**25** A B C D E	**26** A B C D E

27 A B C D E	**28** A B C D E	**29** A B C D E	**30** A B C D E	**31** A B C D E	**32** A B C D E
33 A B C D E	**34** A B C D E	**35** A B C D E	**36** A B C D E	**37** A B C D E	**38** A B C D E
39 A B C D E	**40** A B C D E				

Section 3

41 A B C D E	**42** A B C D E	**43** A B C D E	**44** A B C D E	**45** A B C D E	**46** A B C D E
47 A B C D E	**48** A B C D E	**49** A B C D E	**50** A B C D E	**51** A B C D E	**52** A B C D E
53 A B C D E	**54** A B C D E	**55** A B C D E	**56** A B C D E	**57** A B C D E	**58** A B C D E

 © Explore Learning GL Levels 4-6 Test Book

59	
A	
B	
C	
D	
E	

60	
A	
B	
C	
D	
E	

Section 4

61	
A	
B	
C	
D	
E	

62	
A	
B	
C	
D	
E	

63	
A	
B	
C	
D	
E	

64	
A	
B	
C	
D	
E	

65	
A	
B	
C	
D	
E	

66	
A	
B	
C	
D	
E	

67	
A	
B	
C	
D	
E	

68	
A	
B	
C	
D	
E	

69	
A	
B	
C	
D	
E	

70	
A	
B	
C	
D	
E	

71	
A	
B	
C	
D	
E	

72	
A	
B	
C	
D	
E	

73	
A	
B	
C	
D	
E	

74	
A	
B	
C	
D	
E	

75	
A	
B	
C	
D	
E	

76	
A	
B	
C	
D	
E	

77	
A	
B	
C	
D	
E	

78	
A	
B	
C	
D	
E	

79	
A	
B	
C	
D	
E	

80	
A	
B	
C	
D	
E	

SPELLING LOG

Record any new spellings that you wish to practise in the table below.

Word	Sentence (word in context)

 © Explore Learning GL Levels 4-6 Test Book

Explore LEARNING

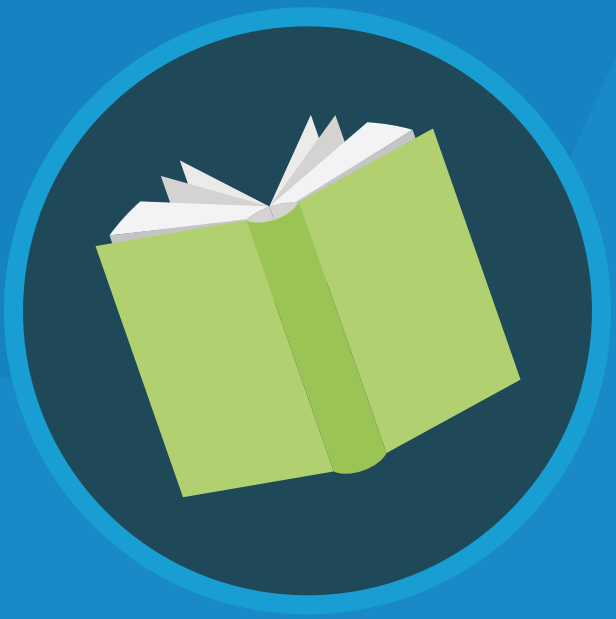

1ELLPS10296