Mock Paper C

Read the instructions carefully.

1. This paper assesses maths and English.
2. Section 1 – **The Practice Test**
   - 5 English questions
   - 5 maths questions
   - Designed to help you settle before the main test begins.
   - Practice test questions are not assessed.
3. Section 2 – **English Main Test**
   - 28 questions (Q1-Q28)
   - Punctuation exercise (5 multiple-choice questions)
   - Grammar exercise (5 multiple-choice questions)
   - Spelling exercise (5 multiple-choice questions)
   - English comprehension (Q16-Q22 multiple-choice. Q23-Q28 free response)
4. Section 3 – **Maths Main Test**
   - 28 questions (Q29-Q56)
   - Q29-Q50 multiple choice. Q51-Q56 free response.
5. You have **60 minutes to answer the 56 questions.**
6. Record all answers on the answer sheets provided.

English – Practice Test

In this question there is either **one** punctuation mistake or **no** punctuation mistake. Find the group of words with the mistake in it and mark its letter on your answer sheet. **If there is no mistake, mark N.**

P1. "Remember to bring your homework" the teacher reminded the class.

A	B	C	D

In this question you have to choose the **best** word to complete the sentence, so that it makes sense and is written in correct English. Choose the **best** answer and mark its letter on your answer sheet.

P2. The students _____ excited to see their friends again after the long summer break

A. we're B. were C. where D. was E. will

In this question there is either **one** spelling mistake or **no** spelling mistake. Find the group of words with the mistake in it and mark its letter on your answer sheet. **If there is no mistake, mark N.**

P3. The hotel can accomodate up to 200 guests for the conference.

A	B	C	D

Read this passage to yourself.

<u>The Importance of Conservation and Wildlife Protection</u>

Conservation and wildlife protection play a vital role in maintaining the balance of our planet's ecosystems. Each species, from the smallest insect to the largest mammal, has a unique role in the environment, contributing to the health of forests, oceans, and deserts. Protecting endangered species helps to ensure biodiversity, which is essential for a stable and resilient ecosystem. Wildlife conservation efforts, like creating protected habitats, reducing pollution, and supporting breeding programs, also benefit humans by preserving clean air, water, and natural resources. Organizations such as the World Wildlife Fund (WWF) work globally to raise awareness and take action to protect vulnerable species. By conserving wildlife, we are not only helping animals but also protecting the resources necessary for human survival and the beauty of nature for future generations to enjoy.

 © Explore Learning Transfer Test Mock C

Answer this question. Choose one answer from the options below and mark its letter on your answer sheet.

P4. Why is biodiversity important according to the passage?

A. Biodiversity is essential for contributing to the health of forests.

B. Biodiversity is essential for raising awareness to protect vulnerable species.

C. Biodiversity is essential for a stable and resilient ecosystem.

D. Biodiversity is essential for maintaining the balance of our planet's ecosystems.

E. Biodiversity is essential for human survival.

For this question, you have to write your answer in the box provided on your answer sheet (box P5).

P5. According to the text, what does WWF stand for?

 © Explore Learning Transfer Test Mock C

Maths – Practice Test

P6. A rectangle has a length of 12cm and a width of 5cm. What is the perimeter of the rectangle?

A. 34cm B. 30cm C. 24cm D. 17cm E. 60cm

P7. A coat originally costs £80. It is on sale with a 15% discount. What is the sale price of the coat?

A. £20 B. £12 C. £50 D. £68 E. £70

P8. Here is a train timetable.

Train Timetable			
Edinburgh	07:00	08:30	10:00
Newcastle	08:44	10:15	11:45
Doncaster	10:18	11:47	13:18
King's Cross	11:55	13:25	14:19

Rosie is planning to catch the 10:18 train from Doncaster.

She would like to be 15 minutes early and the walk to the station will take 20 minutes.

What time should she set off walking to the railway station?

A. 10:15 B. 09:43 C. 10:03 D. 09:52 E. 10:00

P9. If a recipe uses ingredients in the ratio of 2:3, how much of ingredient B is needed if you have 10 units of ingredient A?

A. 5 units B. 10 units C. 12 units D. 15 units E. 20 units

For this question, you have to write your answer in the box provided on your answer sheet (box P10).

P10. The ages of five children are 8, 10, 12, 14, and 16. Calulate the mean of their age?

 © Explore Learning Transfer Test Mock C

English – Main Test

In this exercise there are some mistakes with **punctuation** or use of **capital letters**. On each numbered line there is either **one** mistake or **no** mistake. Find the group of words with the mistake in it and **mark its letter on your answer sheet. If there is no mistake, mark N.**

Punctuation Exercise

1. Theyre planning to go on a trip next weekend if the weather is nice.

A	B	C	D

2. Sarah asked, "Are you coming to the party tonight?"

A	B	C	D

3. We need to pack towels, wellies, buckets, and spades.

A	B	C	D

4. She was excited about her job; she would be working as a graphic designer.

A	B	C	D

5. Would you like to join us for dinner tonight!

A	B	C	D

Grammar Exercise

In this exercise you have to choose the **best** word to complete the sentence, so that it makes sense and is written in correct English. Choose the **best** answer and mark its letter on your answer sheet.

6. I don't _____ the answer to the question, so I'll need to look it up.

A. no B. now C. know D. known E. knowing

 © Explore Learning Transfer Test Mock C

7. _____ going to rain tomorrow, so don't forget to bring your umbrella.

A. It B. It's C. Its D. Is E. I'is

8. Can you tell me _____ the nearest bus stop is?

A. were B. we're C. was D. will E. where

9. The elephants are the _____ animals at the zoo.

A. big B. bigger C. biggest D. most big E. mostest big

10. The children packed _____ lunchboxes with sandwiches, fruit, and snacks for the field trip.

A. they B. theyre C. they're D. their E. its

Spelling Exercise

In this exercise there are some **spelling** mistakes. On each numbered line there is either **one** mistake or **no** mistake. Find the group of words with the mistake in it and **mark its letter on your answer sheet. If there is no mistake, mark N.**

11. You should always where a helmet when riding a bicycle to stay safe.

A	B	C	D

12. My favourite restaurant in town serves the most delishous pasta.

A	B	C	D

13. She received a beautiful surprise gift for her birthday.

A	B	C	D

14. The teacher asked the students to discribe their summer holidays.

A	B	C	D

15. We need to seperate the recyclables from the household waste.

A	B	C	D

The extract below is from *Black Beauty* by Anna Sewell.
Read the extract carefully and then answer the questions that follow.

The first place that I can well remember was a large pleasant meadow with a pond of clear water in it. Some shady trees leaned over it, and rushes and water-lilies grew at the deep end. Over the hedge on one side we looked into a ploughed field, and on the other we looked over a gate at our master's house, which stood by the roadside; at the top of the meadow was a grove of fir trees, and at the bottom a running brook overhung by a steep bank.

While I was young I lived upon my mother's milk, as I could not eat grass. In the daytime I ran by her side, and at night I lay down close by her. When it was hot we used to stand by the pond in the shade of the trees, and when it was cold we had a nice warm shed near the grove.

As soon as I was old enough to eat grass my mother used to go out to work in the daytime, and come back in the evening.

There were six young colts in the meadow besides me; they were older than I was; some were nearly as large as grown-up horses. I used to run with them, and had great fun; we used to gallop all together round and round the field as hard as we could go. Sometimes we had rather rough play, for they would frequently bite and kick as well as gallop.

One day, when there was a good deal of kicking, my mother whinnied to me to come to her, and then she said:

"I wish you to pay attention to what I am going to say to you. The colts who live here are very good colts, but they are cart-horse colts, and of course they have not learned manners. You have been well-bred and well-born; your father has a great name in these parts, and your grandfather won the cup two years at the Newmarket races; your grandmother had the sweetest temper of any horse I ever knew, and I think you have never seen me kick or bite. I hope you will grow up gentle and good, and never learn bad ways; do your work with a good will, lift your feet up well when you trot, and never bite or kick even in play."

I have never forgotten my mother's advice; I knew she was a wise old horse, and our master thought a great deal of her. Her name was Duchess, but he often called her Pet.

Our master was a good, kind man. He gave us good food, good lodging, and kind words; he spoke as kindly to us as he did to his little children. We were all fond of him, and my mother loved him very much. When she saw him at the gate she would neigh with joy, and trot up to him. He would pat and stroke her and say, "Well, old Pet, and how is your little Darkie?" I was a dull black, so he called me Darkie; then he would give me a piece of bread, which was very good, and sometimes he brought a carrot for my mother. All the horses would come to him, but I think we were his favourites. My mother always took him to the town on a market day in a light gig.

 © Explore Learning Transfer Test Mock C

There was a ploughboy, Dick, who sometimes came into our field to pluck blackberries from the hedge. When he had eaten all he wanted he would have what he called fun with the colts, throwing stones and sticks at them to make them gallop. We did not much mind him, for we could gallop off; but sometimes a stone would hit and hurt us.

One day he was at this game, and did not know that the master was in the next field; but he was there, watching what was going on; over the hedge he jumped in a snap, and catching Dick by the arm, he gave him such a box on the ear as made him roar with the pain and surprise. As soon as we saw the master we trotted up nearer to see what went on.

"Bad boy!" he said, "bad boy! to chase the colts. This is not the first time, nor the second, but it shall be the last. There—take your money and go home; I shall not want you on my farm again." So we never saw Dick any more. Old Daniel, the man who looked after the horses, was just as gentle as our master, so we were well off.

 © Explore Learning Transfer Test Mock C

16. Where was the first place the narrator remembers?

A A grove of fir trees.

B The pond in the shade of the trees.

C A large pleasant meadow with a pond of clear water in it.

D His master's house.

E A running brook overhung by a steep bank.

17. Choose a synonym for the word 'pleasant'. (line 1)

A pleasing

B disagreeable

C perfect

D vast

E extraordinary

18. Where is the master's house?

A by the brook

B over the gate

C by the roadside

D top of the meadow

E in a field

19. When they were young, where did Black Beauty go when it was cold?

A into the field

B in a shed

C under some trees

D by the pond

E to the meadow

 © Explore Learning Transfer Test Mock C

20. What advice did Black Beauty's mother give him? Choose the best summary.

A Use your temper well and never in play.

B Avoid the master and all other colts.

C Eat plenty of grass and grow up big and strong

D Be gentle and good and never learn bad ways.

E To bite and kick only when playing.

21. What is the name of Black Beauty's mother?

A Pet

B Beauty

C Queen

D Princess

E Duchess

22. How does Black Beauty's mother feel about their master?

A She was afraid of him.

B She was indifferent to him.

C She disliked him.

D She loved him very much.

E She ignored him.

For these questions you have to **write your answers**, neatly, in the boxes provided on your answer sheet.

23. 'As soon as we saw the master we trotted up nearer to see what went on.' Which word is an adverb in the above sentence?

24. How does Black Beauty feel about his mother?

 © Explore Learning Transfer Test Mock C

25. How many young colts were there in the meadow besides the narrator?

26. 'Old Daniel, the man who looked after the horses, was just as gentle as our master, so we were well off.'

Which word is a proper noun in the sentence above?

27. State **TWO** things that Master gave to the colts.

28. 'Sometimes we had rather rough play, for they would frequently bite and kick as well as gallop.'

Which word is an adjective in the sentence above?

Please go on to the next page >>>

 © Explore Learning Transfer Test Mock C

Maths – Main Test

In the questions 1-5, choose the number that will complete the equations correctly.

29. (5 + 3) × _____ = 32

A. 2 B. 4 C. 3 D. 1 E. 5

30. 236 − (24 + 12) × ¼ = ½ × _____

A. 50 B. 75 C. 80 D. 100 E. 110

31. 4 ÷ ⅔ = 2^2 + _____

A. 2 B. 3 C. 4 D. 5 E. 6

32. 10^2 − (24 + _____) = (25 + 17) ÷ 3

A. 14 B. 42 C. 62 D. 12 E. 56

33. (¾ + 0.5) × 8 = _____ ÷ 10

A. 10 B. 110 C. 200 D. 70 E. 100

34. **Let A = 6 and C = 10.**

If $A^2 + B^2 = C^2$, what is the value of B?

A. 8 B. 7 C. 6 D. 5 E. 4

35. What is 16% as a fraction in its simplest form?

A. 16/100 B. 8/50 C. 4/25 D. ¼ E. 4/40

36. A coin is thrown 24 times. How many times is it likely to land on tails?

A. 12 B. 48 C. 24 D. 6 E. 20

37.

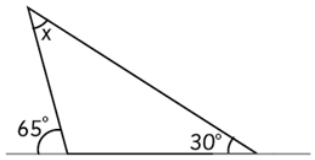

If angle x is 125 degrees, how big is the remaining angle inside the triangle?

A. 180° B. 30° C. 205° D. 25° E. 100°

 © Explore Learning Transfer Test Mock C

38. A rectangle has a perimeter of 26cm. Its length is 6cm. What is its width?

A. 8cm B. 7cm C. 6cm D. 5cm E. 4cm

39. Breeda splits 2.7kg of sweets into 100 bags. How much does each bag weigh?

A. 0.27g B. 70g C. 20g D. 27g E. 1.27g

The timetable below shows departure times, duration and prices for boat trips running daily from the St Ives harbour.

Questions 12-15 relate to the information below.

Departure time	Duration	Price (Adults)	Price (Children)
10:00 AM	1 hour	£15	£10
12:00 PM	1.5 hours	£20	£15
2:00 PM	2 hours	£25	£20
4:00 PM	1 hour	£15	£10

40. If a family of 2 adults and 3 children take the boat trip at 12:00 PM, what will be the total cost for the trip?

A. £70 B. £110 C. £60 D. £85 E. £75

41. The 1-hour boat trip is an 8km tour around the coast. If the 1.5-hour boat travels at the same speed, how many km is the total journey?

A. 10km B. 11km C. 12km D. 13km E. 14km

42. Compare the price of a 1-hour trip at 10:00 AM with a 1.5-hour trip at 12:00 PM for an adult and a child. How much more does it cost for each person on the longer trip?

A. £2.50 B. £5 C. £2.00 D. £5.50 E. £3.00

43. If the ratio of adults to children on the 4:00 PM boat trip is 3:2, and the total number of tickets sold is 20, how many tickets were bought by adults?

A. 9 B. 10 C. 11 D. 12 E. 13

44. Jagga plays a board game with friends and it takes 174 minutes. Roughly how many hours did it last?

A. 3 B. 4 C. 5 D. 6 E. 7

 © Explore Learning Transfer Test Mock C

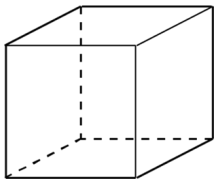

Use the cube below to answer questions 17-19.

45. How many faces does this cube have?

A. 2 B. 3 C. 4 D. 5 E. 6

46. How many vertices does this cube have?

A. 2 B. 4 C. 6 D. 8 E. 10

47. How many edges does this cube have?

A. 10 B. 12 C. 8 D. 6 E. 4

48. Emma is baking cookies. She uses 2.25 cups of flour for one batch of cookies. How many cups of flour does she need for 4 batches?

A. 9 B. 10 C. 11 D. 12 E. 13

49. If each batch makes 12 cookies, how many cookies will Emma have after baking 6 batches?

A. 36 B. 72 C. 42 D. 56 E. 70

50. After making 6 batches, Emma gives ⅔ of the cookies to her friends. How many cookies is she left with?

A. 48 B. 12 C. 6 D. 24 E. 36

51. Honey got 12 out of 48 on a history test. What percentage did Honey get?

52. The pool holds approximately 120,000 litres of water. The ratio of pool cleaning solution to the total volume of the pool is 1:240. How much pool cleaning solution needs to be added to the whole pool?

53. A toy store is having a sale. A toy car originally costs £30, but there is a 15% discount. What is the sale price of the toy car?

54. If a customer buys 3 toy cars at the sale price, what is the total cost?

55. A toy robot is reduced in the sale from £50 to £35. What is the percentage decrease in price?

56. Tom is saving money to buy a bicycle. He saves £15 each week. How much will he save in 10 weeks?

End of test

 © Explore Learning Transfer Test Mock C

Mock Paper C – Answer Sheet

Candidate's Name:

DATE OF TEST					
Day		Month		Year	

School Name:

DATE OF BIRTH					
Day		Month		Year	

Please mark the boxes with a thin horizontal line like this ▬. Rub out mistakes thoroughly.

English – Practice Test

P1		P2		P3		P4		P5
A		A		A		A		
B		B		B		B		
C		C		C		C		
D		D		D		D		
N		E		N		E		

Maths – Practice Test

P6		P7		P8	
A -	34cm	A -	£20	A -	10:15
B -	30cm	B -	£12	B -	09:43
C -	24cm	C -	£50	C -	10:03
D -	17cm	D -	£68	D -	09:52
E -	60cm	E -	£70	E -	10:00

P9	P10

English – Main Test

1	2	3	4	5
A	A	A	A	A
B	B	B	B	B
C	C	C	C	C
D	D	D	D	D
N	N	N	N	N

 © Explore Learning Transfer Test Mock C

6	7	8	9	10
A	A	A	A	A
B	B	B	B	B
C	C	C	C	C
D	D	D	D	D
E	E	E	E	E

11	12	13	14	15
A	A	A	A	A
B	B	B	B	B
C	C	C	C	C
D	D	D	D	D
N	N	N	N	N

English – Comprehension

16	17	18	19	20
A	A	A	A	A
B	B	B	B	B
C	C	C	C	C
D	D	D	D	D
E	E	E	E	E

21	22
A	A
B	B
C	C
D	D
E	E

23	24	25

26	27	28

 © Explore Learning Transfer Test Mock C

29	
A -	2
B -	4
C -	3
D -	1
E -	5

30	
A -	50
B -	75
C -	80
D -	100
E -	110

31	
A -	2
B -	3
C -	4
D -	5
E -	6

32	
A -	14
B -	42
C -	62
D -	12
E -	56

33	
A -	10
B -	110
C -	200
D -	70
E -	100

34	
A -	8
B -	7
C -	6
D -	5
E -	4

35	
A -	16/100
B -	8/50
C -	4/25
D -	1/4
E -	4/40

36	
A -	12
B -	48
C -	24
D -	6
E -	20

37	
A -	180°
B -	30°
C -	205°
D -	25°
E -	100°

38	
A -	8cm
B -	7cm
C -	6cm
D -	5cm
E -	4cm

39	
A -	0.27g
B -	70g
C -	20g
D -	27g
E -	1.27g

40	
A -	£70
B -	£110
C -	£60
D -	£85
E -	£75

41	
A -	10km
B -	11km
C -	12km
D -	13km
E -	14km

42	
A -	£2.50
B -	£5.00
C -	£2.00
D -	£5.50
E -	£3.00

43	
A -	9
B -	10
C -	11
D -	12
E -	13

44	
A -	3
B -	4
C -	5
D -	6
E -	7

45	
A -	2
B -	3
C -	4
D -	5
E -	6

46	
A -	2
B -	4
C -	6
D -	8
E -	10

47	
A -	10
B -	12
C -	8
D -	6
E -	4

48	
A -	9
B -	10
C -	11
D -	12
E -	13

49	
A -	36
B -	72
C -	42
D -	56
E -	70

50	
A -	48
B -	12
C -	6
D -	24
E -	36

 © Explore Learning Transfer Test Mock C

51

%

52

53

£

54

£

55

%

56

£

 © Explore Learning Transfer Test Mock C