CODEBREAKER!

AARDMAN CHICKEN RUN DAWN OF THE NUGGET

twinkl

Can you crack the code?

Solve the calculations, then match the answers to the right letters to break the code and reveal the message about the chickens.

A	B	C	D	E	F	G	H	I	J	K	L	M
26	15	18	6	20	22	4	5	34	23	11	1	9

N	O	P	Q	R	S	T	U	V	W	X	Y	Z
7	32	8	30	39	17	12	21	2	10	35	3	40

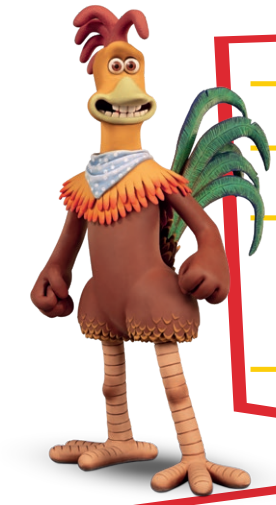

	Answer	Letter
8 + 4		
16 − 11		
Count back. Which number comes next? 26 24 22 _____		
Half of 6		

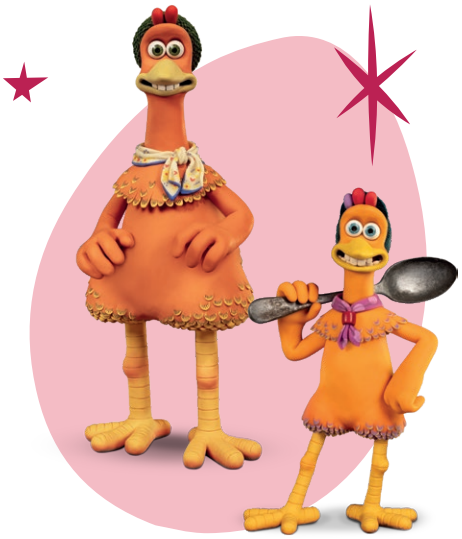

	Answer	Letter
19 + _____ = 24		
Write the total: 2 tens + 6 ones		
20 − 8		
Which number is even? 7 11 15 18		
10 ÷ 2		
11 + 9		
How many tens in 60?		

NETFLIX

Twinkl Quality Standard Approved.

CODEBREAKER

AARDMAN CHICKEN RUN DAWN OF THE NUGGET

twinkl

A	B	C	D	E	F	G	H	I	J	K	L	M
26	15	18	6	20	22	4	5	34	23	11	1	9

N	O	P	Q	R	S	T	U	V	W	X	Y	Z
7	32	8	30	39	17	12	21	2	10	35	3	40

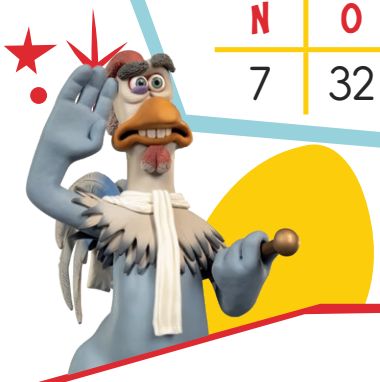

	Answer	Letter
1 more than 25		

	Answer	Letter
5 + 7 + ____ = 16		
Write the missing number from the number line. 35 37 ☐ 41 43		
Double 10		
22 + 4		
Write the next even number after 10.		

	Answer	Letter
4 groups of 2		
¼ of 4		
31 – 5		
Count the rats. 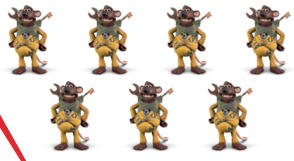		

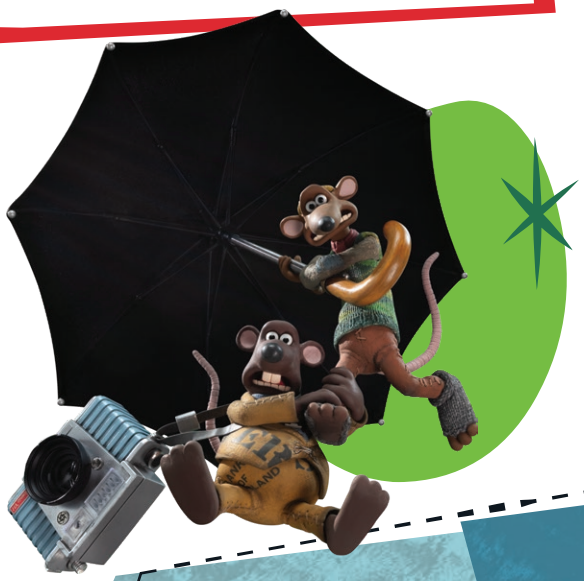

NETFLIX

Twinkl Quality Standard Approved.

CODEBREAKER ANSWERS

AARDMAN CHICKEN RUN DAWN OF THE NUGGET

twinkl

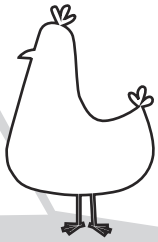

A	B	C	D	E	F	G	H	I	J	K	L	M
26	15	18	6	20	22	4	5	34	23	11	1	9

N	O	P	Q	R	S	T	U	V	W	X	Y	Z
7	32	8	30	39	17	12	21	2	10	35	3	40

	Answer	Letter
8 + 4	12	T
16 – 11	5	H
Count back. Which number comes next? 26 24 22 _____	20	E
Half of 6.	3	Y

	Answer	Letter
19 + _____ = 24	5	H
Write the total: 2 tens + 6 ones	26	A
20 – 8	12	T
Which number is even? 7 11 15 18	18	C
10 ÷ 2	5	H
11 + 9	20	E
How many tens in 60?	6	D

NETFLIX

Twinkl Quality Standard Approved.

A	B	C	D	E	F	G	H	I	J	K	L	M
26	15	18	6	20	22	4	5	34	23	11	1	9

N	O	P	Q	R	S	T	U	V	W	X	Y	Z
7	32	8	30	39	17	12	21	2	10	35	3	40

	Answer	Letter
1 more than 25	**26**	**A**

	Answer	Letter
5 + 7 + ____ = 16	**4**	**G**
Write the missing number from the number line. 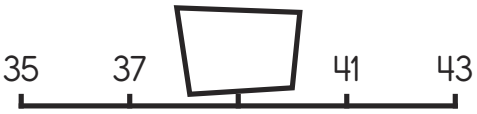	**39**	**R**
Double 10	**20**	**E**
22 + 4	**26**	**A**
Write the next even number after 10.	**12**	**T**

	Answer	Letter
4 groups of 2	**8**	**P**
¼ of 4	**1**	**L**
31 – 5	**26**	**A**
Count the rats. 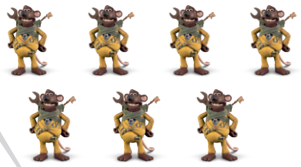	**7**	**N**

Twinkl Quality Standard Approved.